


Тема: «Трезвучие».

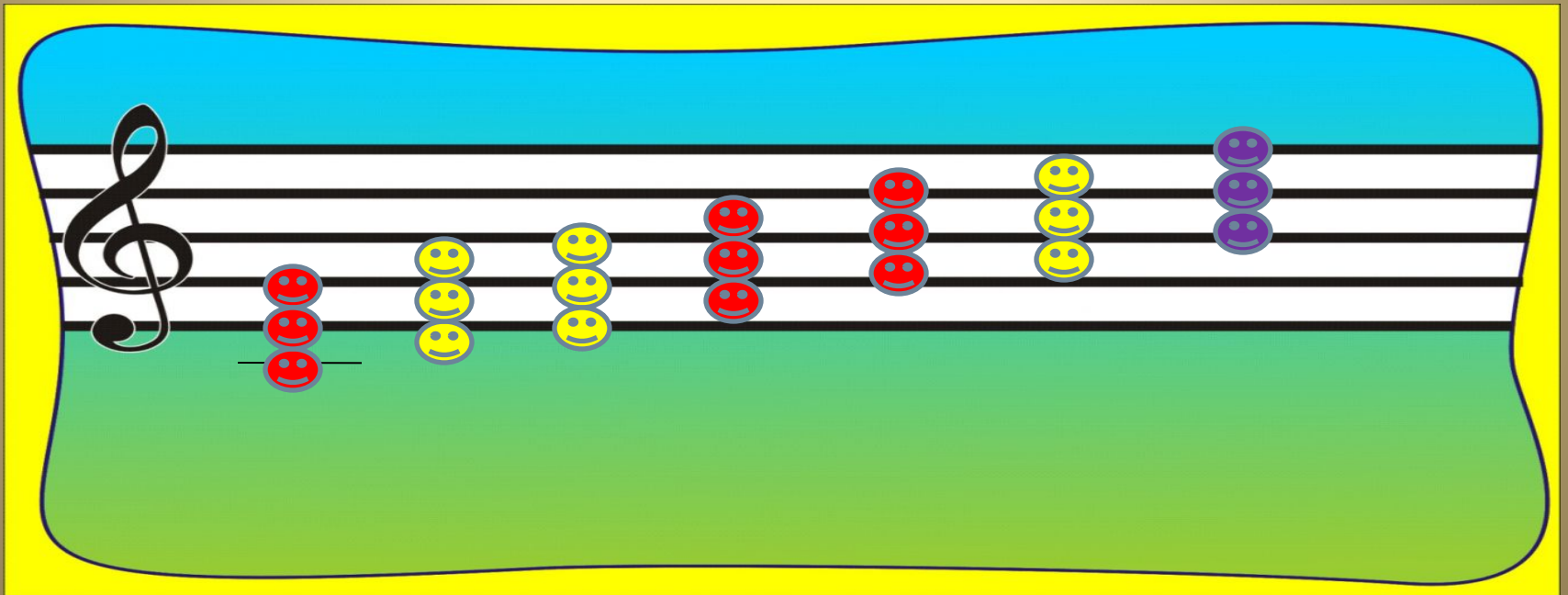
# Четыре вида трезвучий.»

by  
Brenda

подготовила:  
преподаватель  
МКУ ДО «ДШИ»  
Локомотивного г.о.  
Зозуля Г.В



**Вспомним, из каких интервалов  
состоит трезвучие?**

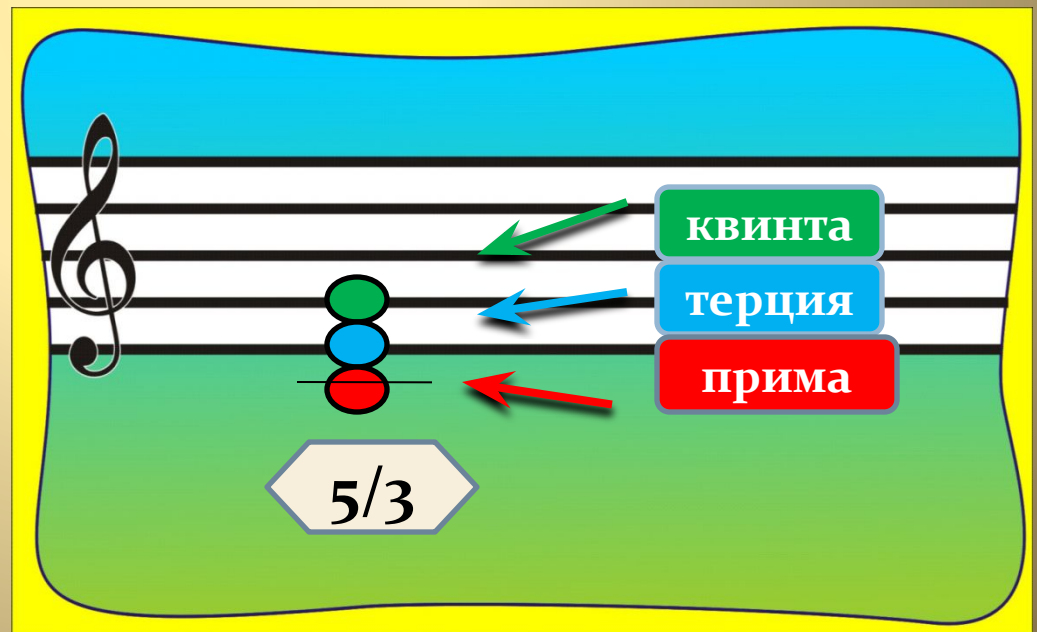
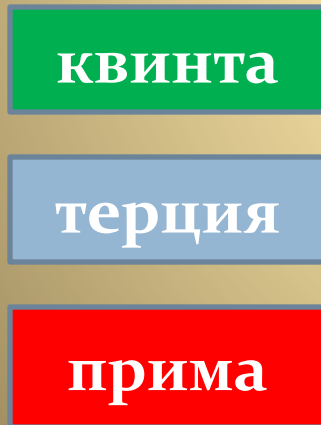


Звуки трезвучия имеют свои названия.

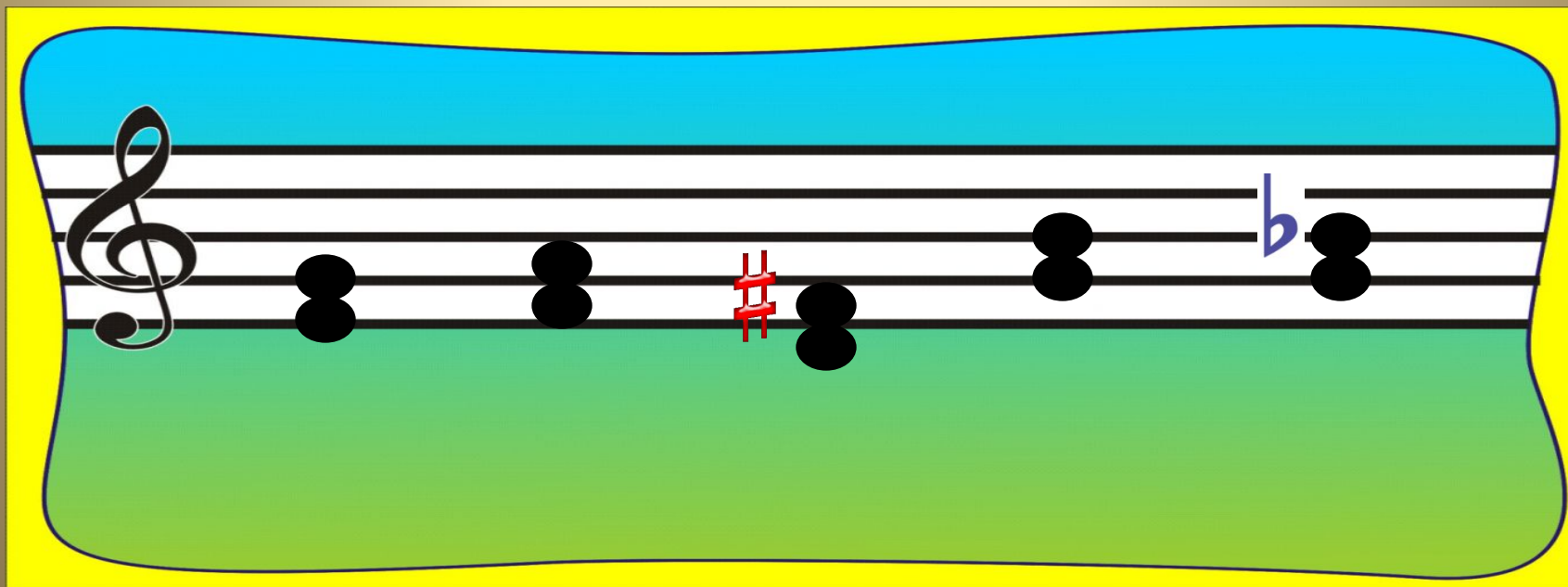
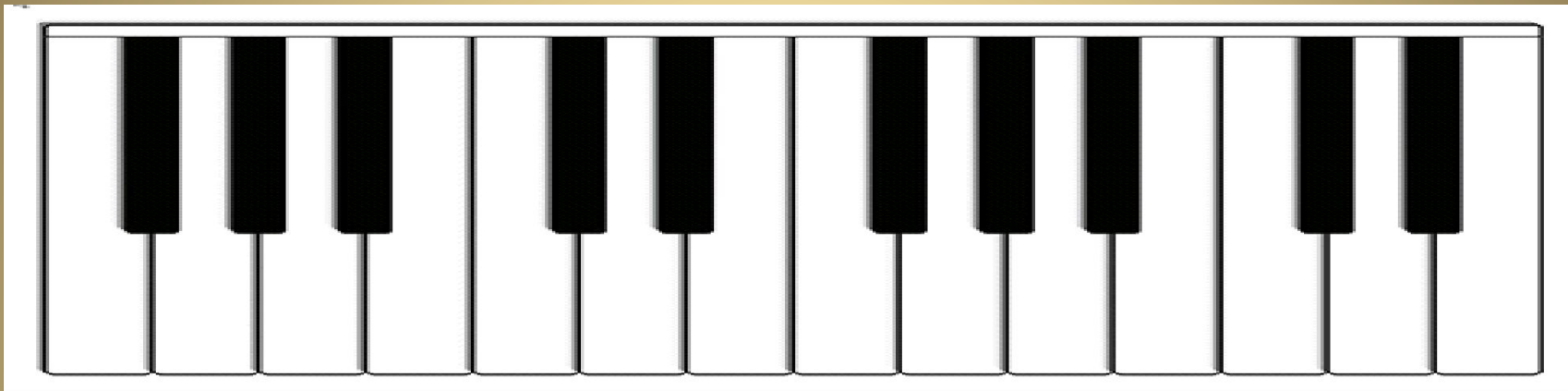
Основной звук, на котором строится трезвучие, называется "примой".

Средний звук называется - "терцией".

Верхний звук называется - "квинтой".



# Какие виды терций бывают ?



# Мажорное

$B_{5/3}$

= бз+Мз

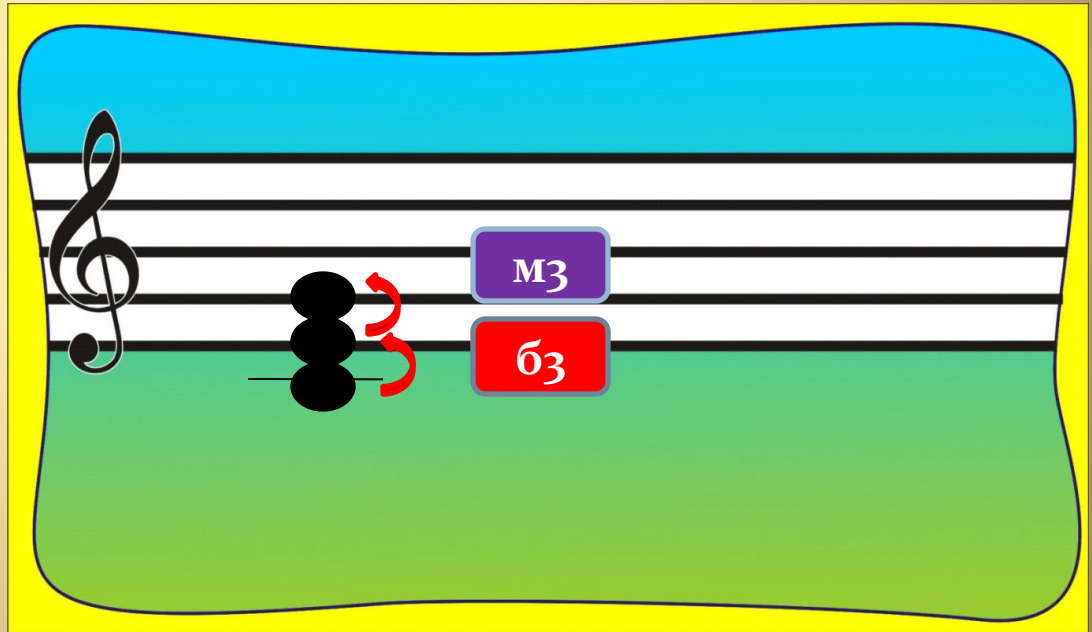
СОЛЬ

МИ

ДО

Мз

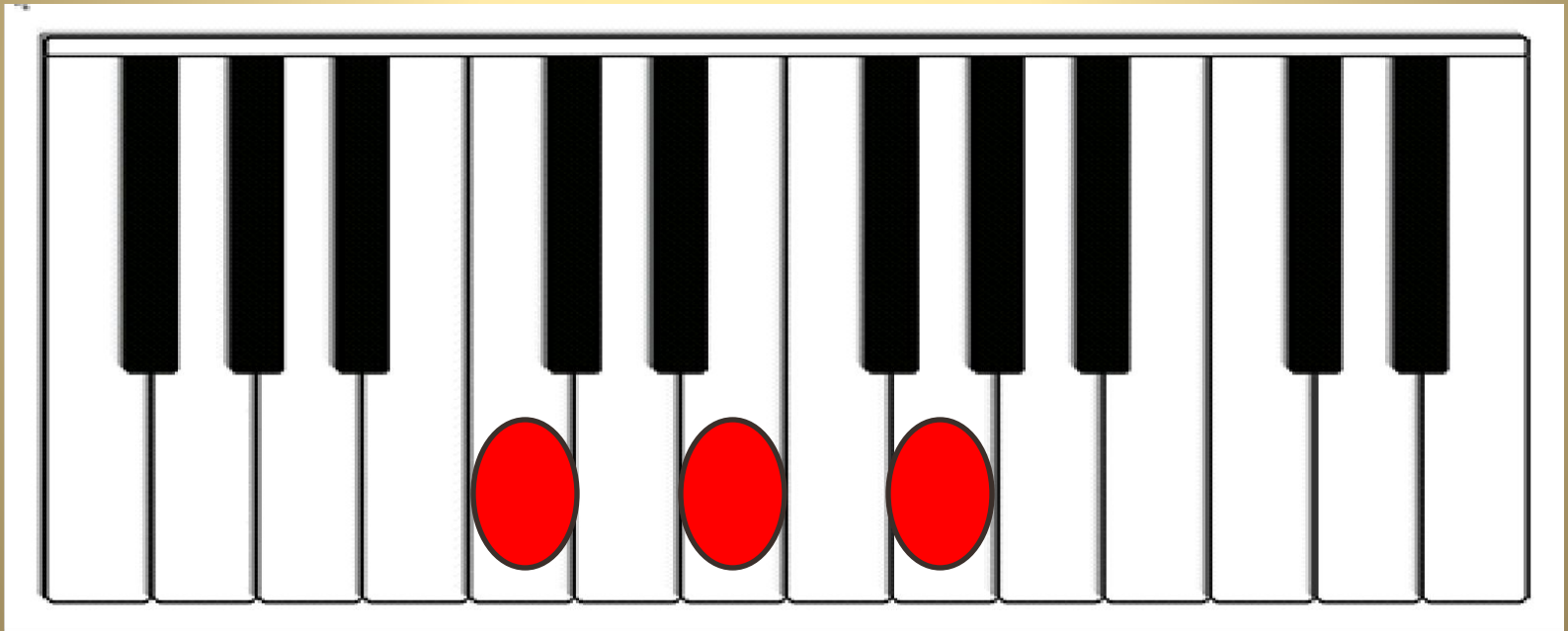
бз



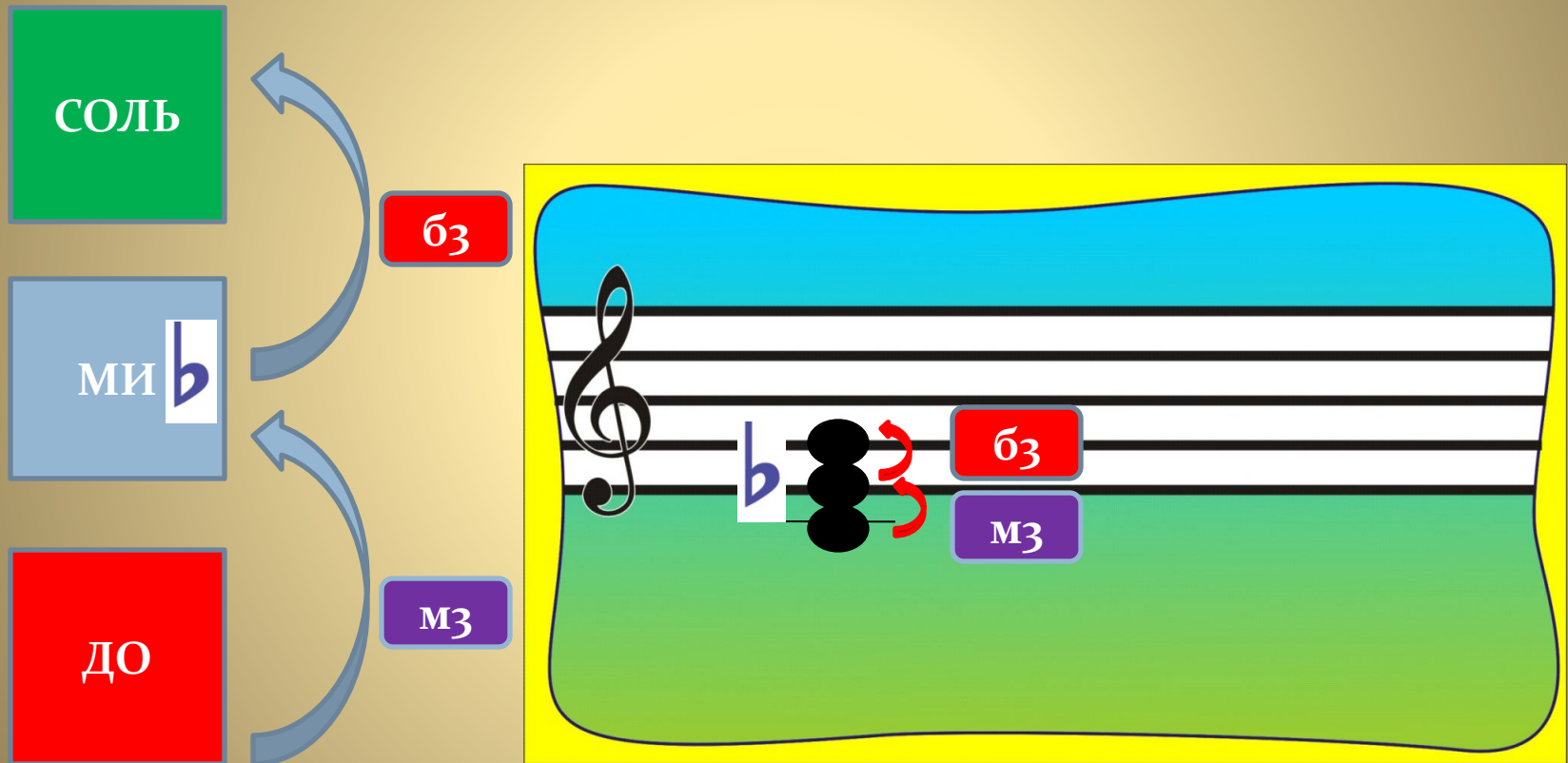
Мажорное

**Б<sub>5</sub>/3**

= б<sub>3</sub>+М<sub>3</sub>



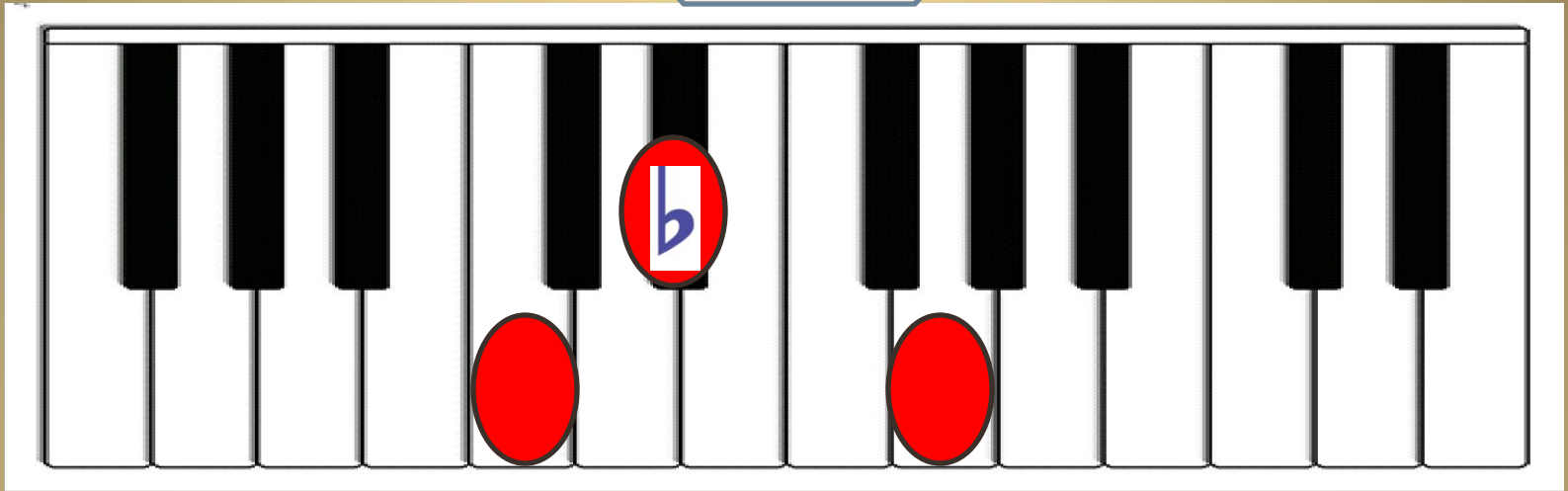
Минорное  $M_{5/3}$  =  $M_3 + б_3$



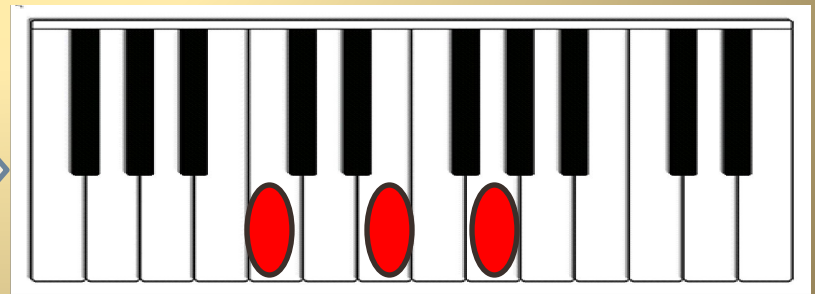
Минорное

$M_{5/3}$

=  $M_3 + \flat_3$

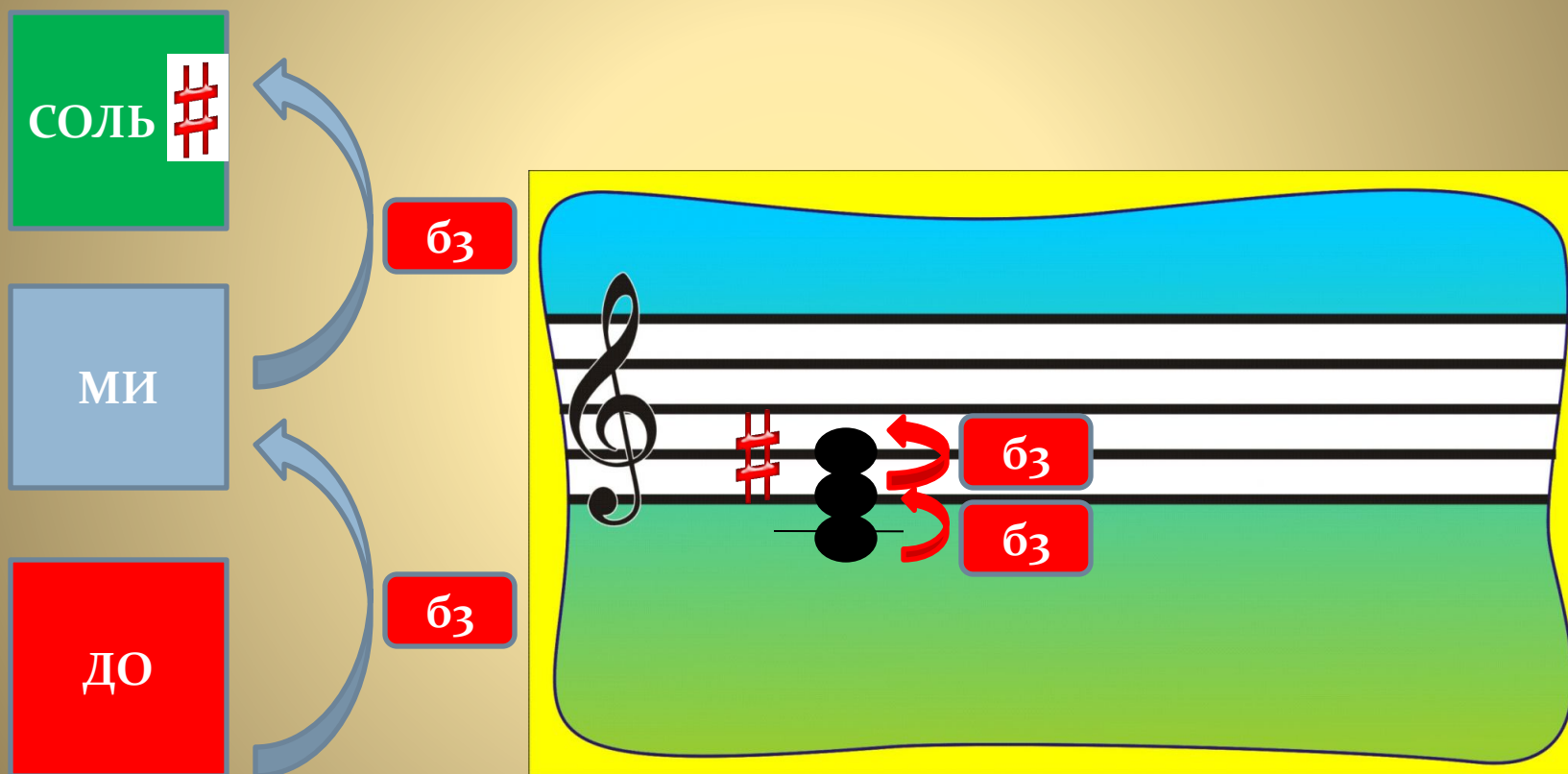


$B_{5/3}$






Увеличенное  $УВ_{5/3}$  = бз+бз

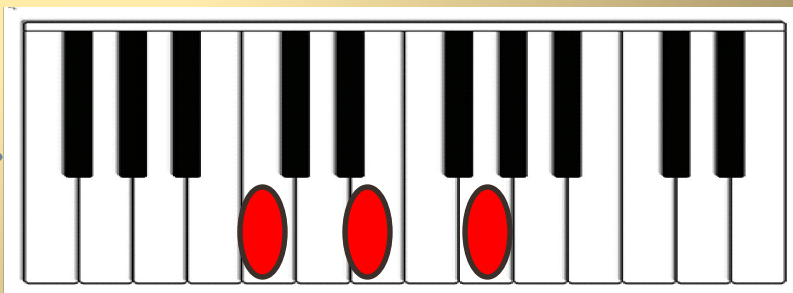


б3+б3

УВ5/3



Б5/3



# Уменьшённое

$У_{M5/3}$

=  $M3+M3$

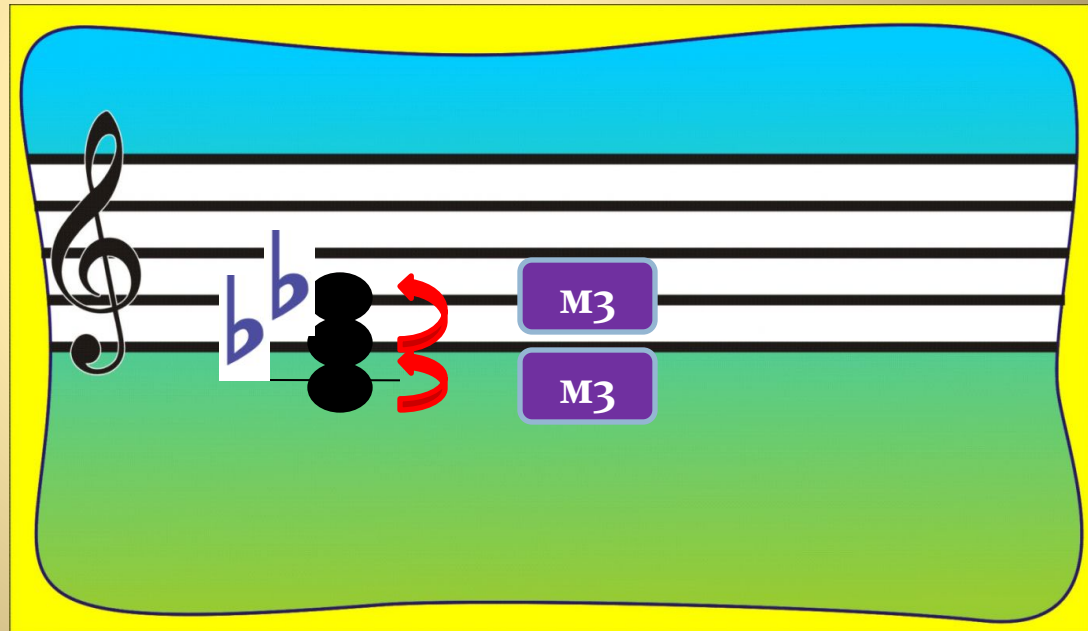
СОЛЬ 

МИ 

ДО

$M3$

$M3$

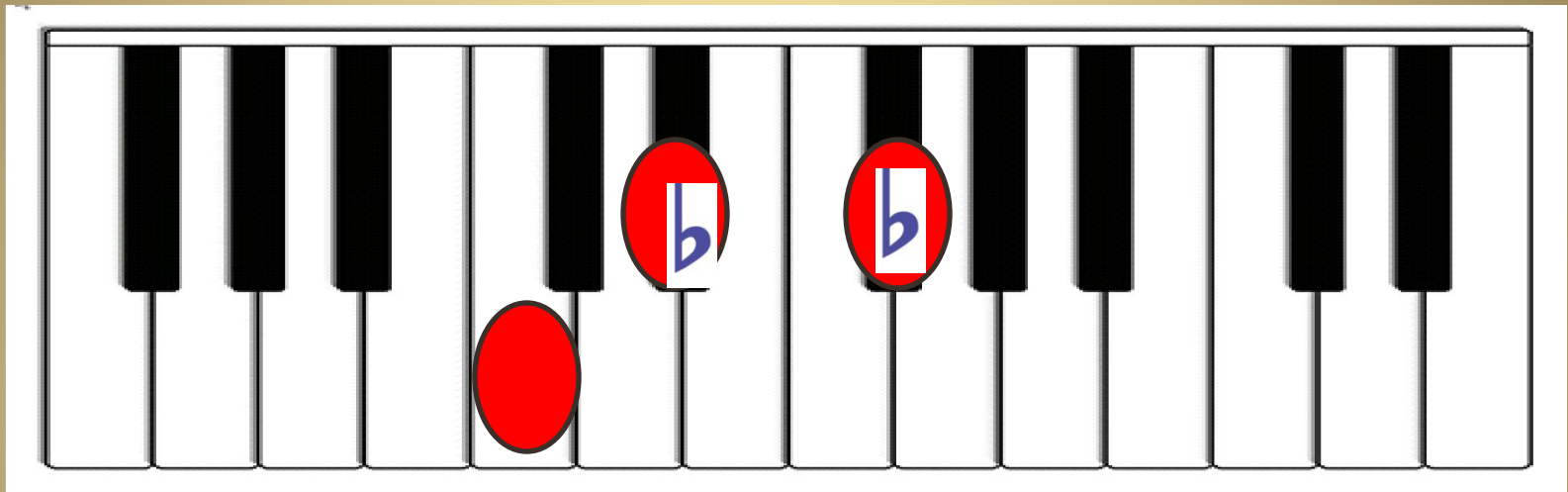


# Уменьшённое

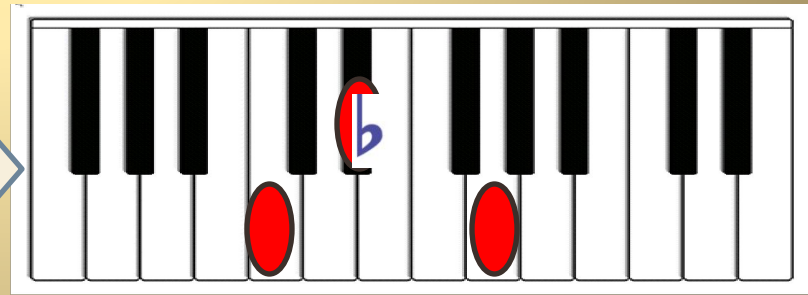
=

M3+M3

УM5/3



M5/3




# Четыре вида трезвучий

Название трезвучий	Обозначение трезвучий	Интервальный состав трезвучий
мажорное	<b>Б</b> $5/3$	<b>б.3 + м.3</b>
минорное	<b>М</b> $5/3$	<b>м.3 + б.3</b>
увеличенное	<b>УВ</b> $5/3$	<b>б.3 + б.3</b>
уменьшенное	<b>УМ</b> $5/3$	<b>м.3 + м.3</b>


**Б<sub>5/3</sub>**





**М<sub>5/3</sub>**



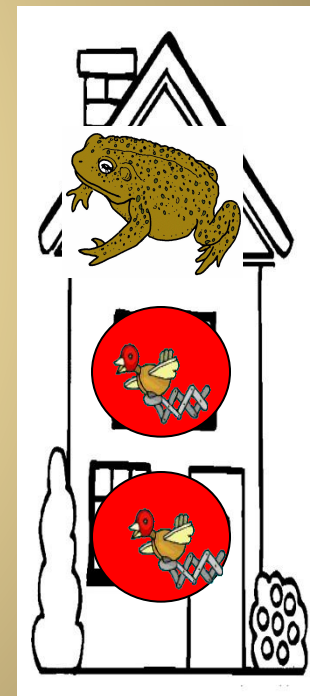



**УМ<sub>5/3</sub>**



**УВ<sub>5/3</sub>**



**Задание : заселить кукушек  
в Теремки, используя карточки синего и красного  
цветов.**



# Практическое задание

от предложенных нот построить **Б 5/3**

A musical staff with a treble clef on the left. The staff consists of five horizontal lines. The background of the staff is divided into three horizontal bands: a light blue band at the top, a white band in the middle, and a light green band at the bottom. The staff contains four groups of notes, each corresponding to a chord. Each group consists of a blue square with a white question mark on the top line and a red square with a white question mark on the second line. Below the staff, there are four black dots on the bottom line, each aligned with one of the groups of notes above. The entire staff is enclosed in a yellow border.



# Практическое задание

от предложенных нот построить  $M$   
5/3

A musical staff with a treble clef on the left. The staff is divided into four measures. Each measure contains two notes: a red square note with a question mark and a blue square note with a question mark. The notes are positioned on the staff lines as follows:

- Measure 1: Red note on the second line, blue note on the first line.
- Measure 2: Red note on the second space, blue note on the first space.
- Measure 3: Red note on the third line, blue note on the second line.
- Measure 4: Red note on the fourth space, blue note on the third space.

The background of the staff is light blue, and the area below the staff is light green.

# Практическое задание

от предложенных нот построить

**УМ** 5/3

A musical staff with a treble clef is shown on a yellow background. The staff is divided into two horizontal sections: a light blue top section and a light green bottom section. The staff consists of five lines. On the left, a treble clef is positioned. The staff contains several notes and question marks:

- On the first line (top line), there are four blue square boxes, each containing a white question mark, positioned at the first, second, third, and fourth lines.
- On the second line, there are two blue square boxes, each containing a white question mark, positioned at the first and second lines.
- On the third line, there are two blue square boxes, each containing a white question mark, positioned at the first and second lines.
- On the fourth line, there are two blue square boxes, each containing a white question mark, positioned at the first and second lines.
- On the fifth line (bottom line), there are two black circular notes, positioned at the first and second lines.

# Практическое задание

от предложенных нот построить

## Ув $5/3$

A musical staff with a treble clef is shown on a yellow background. The staff has five lines. The background is divided into a blue upper half and a green lower half. The notes are as follows:

- Measure 1: A whole note on the bottom line (F4), a whole note on the second line (A4), and a whole note on the second space (B4).
- Measure 2: A whole note on the second space (B4), a whole note on the second line (A4), and a whole note on the bottom line (F4).
- Measure 3: A whole note on the second space (B4), a whole note on the second line (A4), and a whole note on the bottom line (F4).
- Measure 4: A whole note on the top line (C5), a whole note on the second space (B4), and a whole note on the bottom line (F4).

Each of the six whole notes is represented by a red square with a white question mark inside. The notes on the bottom line are represented by black dots.



**СПАСИБО ЗА  
РАБОТУ!**

