# What time

Click to play

# What time is it?

It´s half past one.

It´s three o´clock.

It´s a quarter past one.

Next

# What time is it?

It´s half past one.

It´s a quarter past one.

It´s ten past three

Next

# What time is it?

It´s half past six.

It´s a quarter past one.

It´s a quarter to six

Next

# What time is it?

It´s half past five.

It´s half past one.

It´s twenty to two.

Next

# What time is it?

It´s twenty past ten.

It´s twenty to one.

It´s twenty past two.

Next

# What time is it?

It´s five o´clock.

It´s midday.

It´s twenty past two.

Next

# What time is it?

It´s five to six.

It´s  ten to three.

It´s twenty past two.

Next

# What time is it?

It´s four o´clock.

It´s twenty five to eleven.

It´s twenty past two.

Next

# What time is it?

It´s half past one

It´s  six o´clock.

It´s seven o´clock

Play again!