Устный счёт

«Сложение и вычитание десятичных дробей»

**Автор: Шайдулина Раиса Маратовна,
учитель математики МКОУ Дудкинской СОШ
Кимовского района
Тульской области**

Найди правильный ответ и запусти в небо воздушный шар.
Удачи!

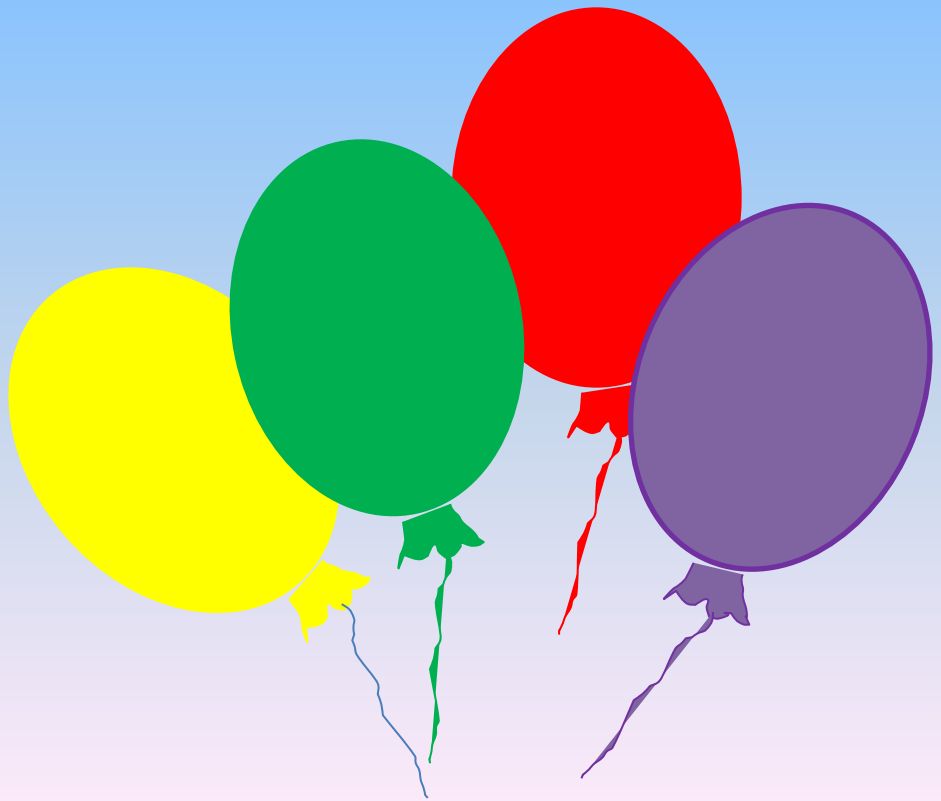

1	2	3	4	5
6	7	8	9	10
11	12	13	14	15
16	17	18	19	20
21	22	23	24	25
26	27	28	29	30

3,6 + 0,8

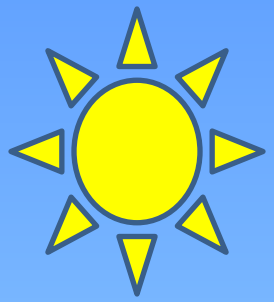

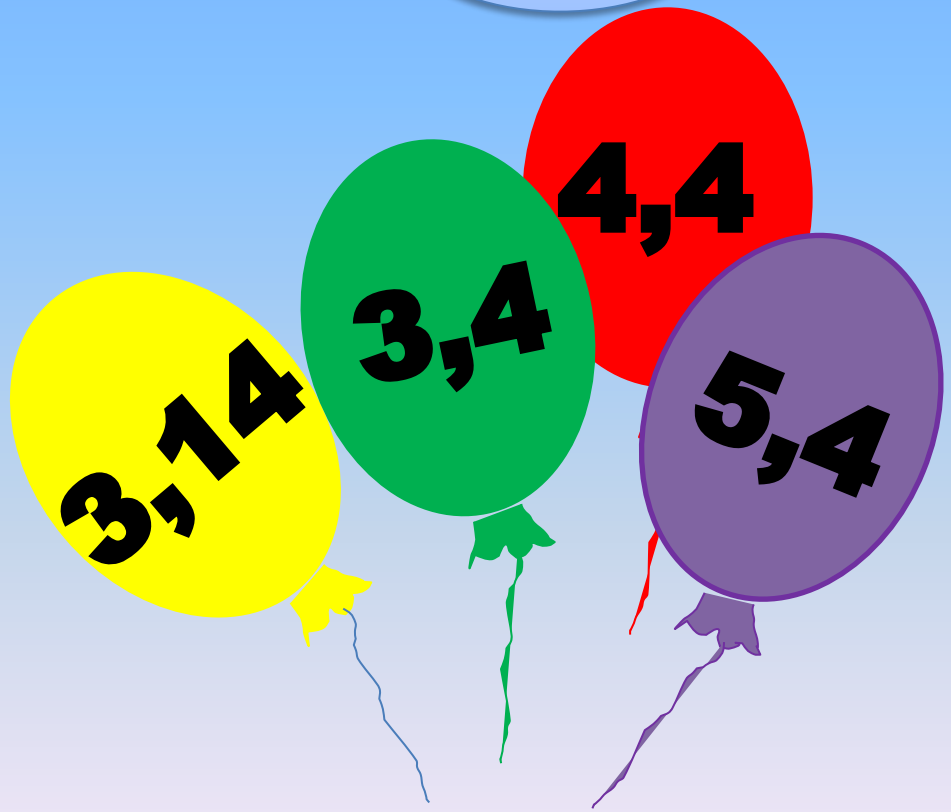

3 + 0,24

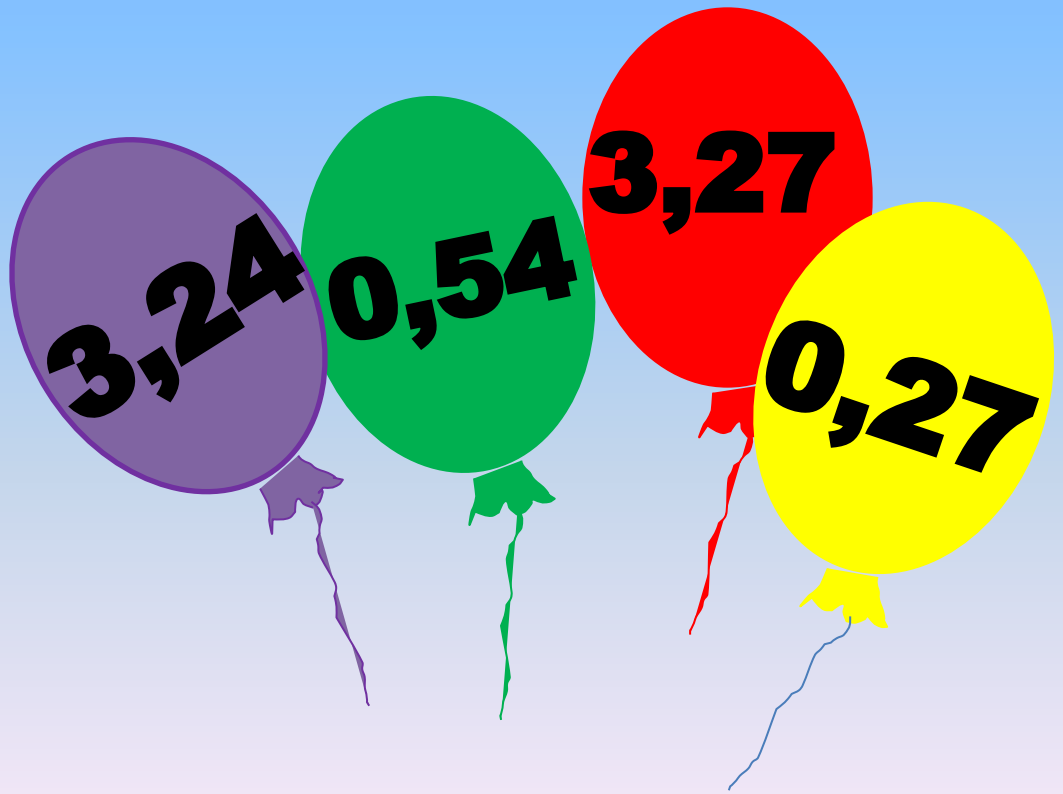

2 - 0,6

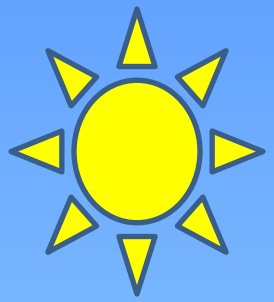

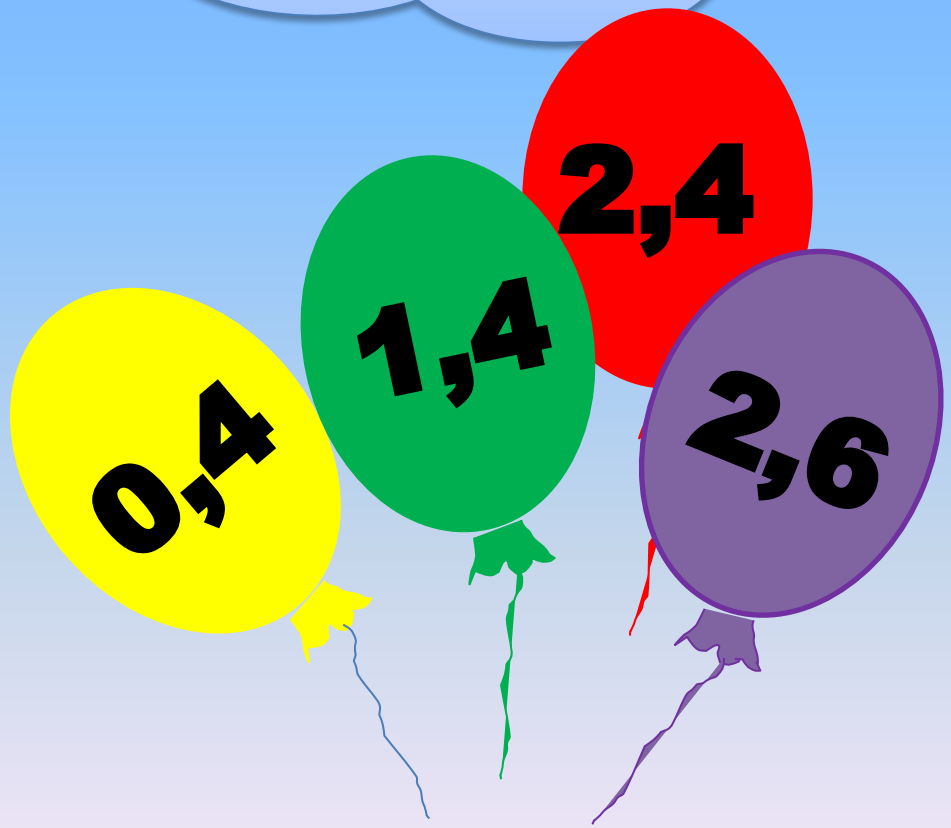

0,57 + 0,3

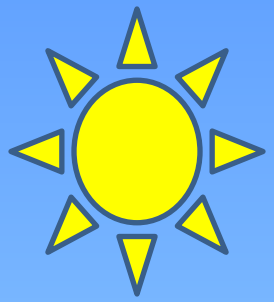

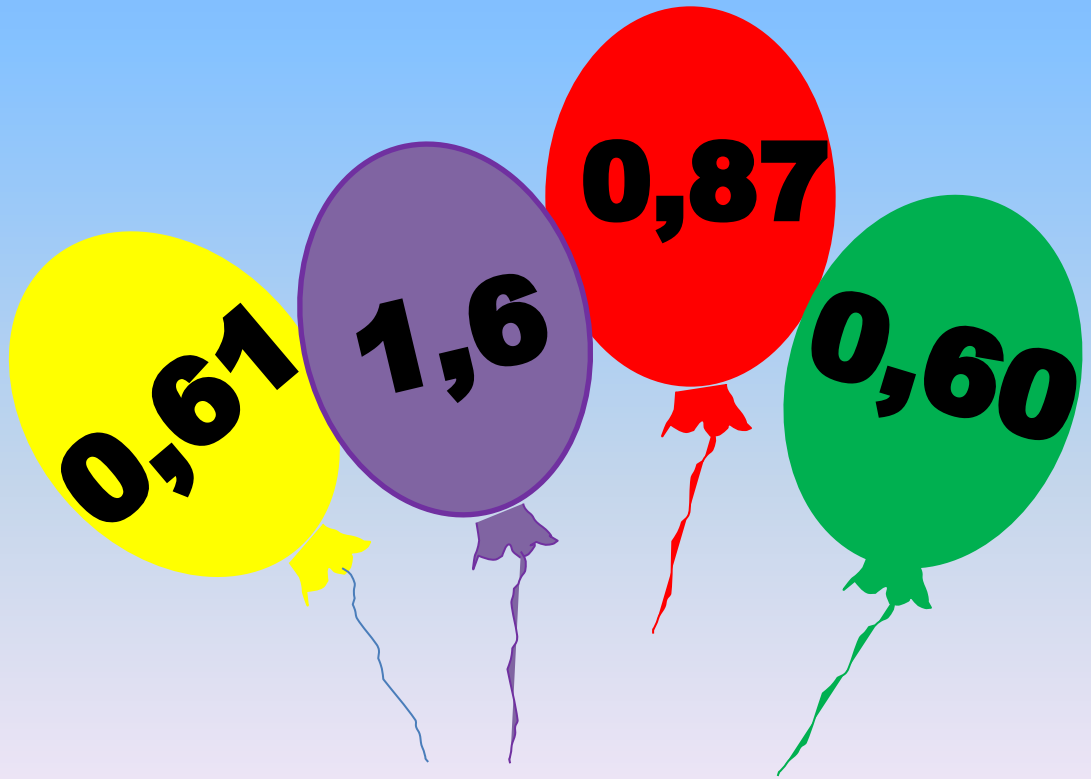

1,74 + 3,2

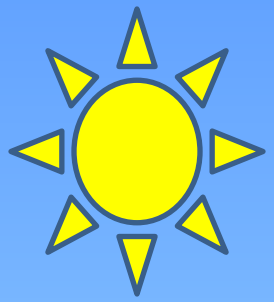

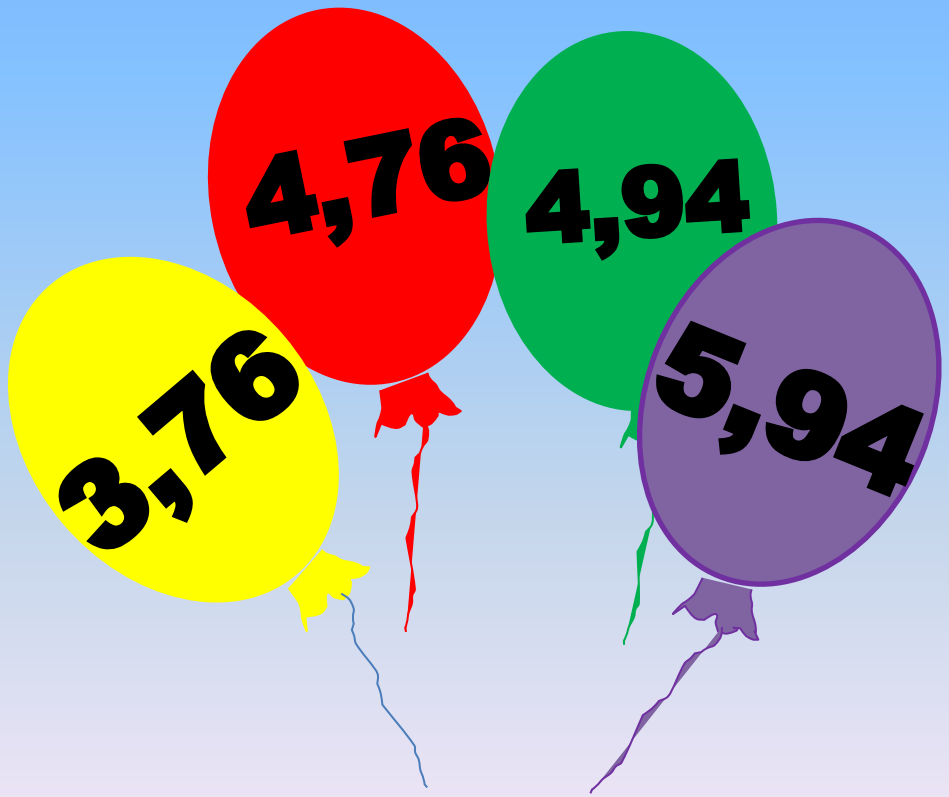

5,8 - 1,9

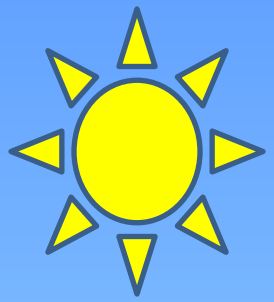

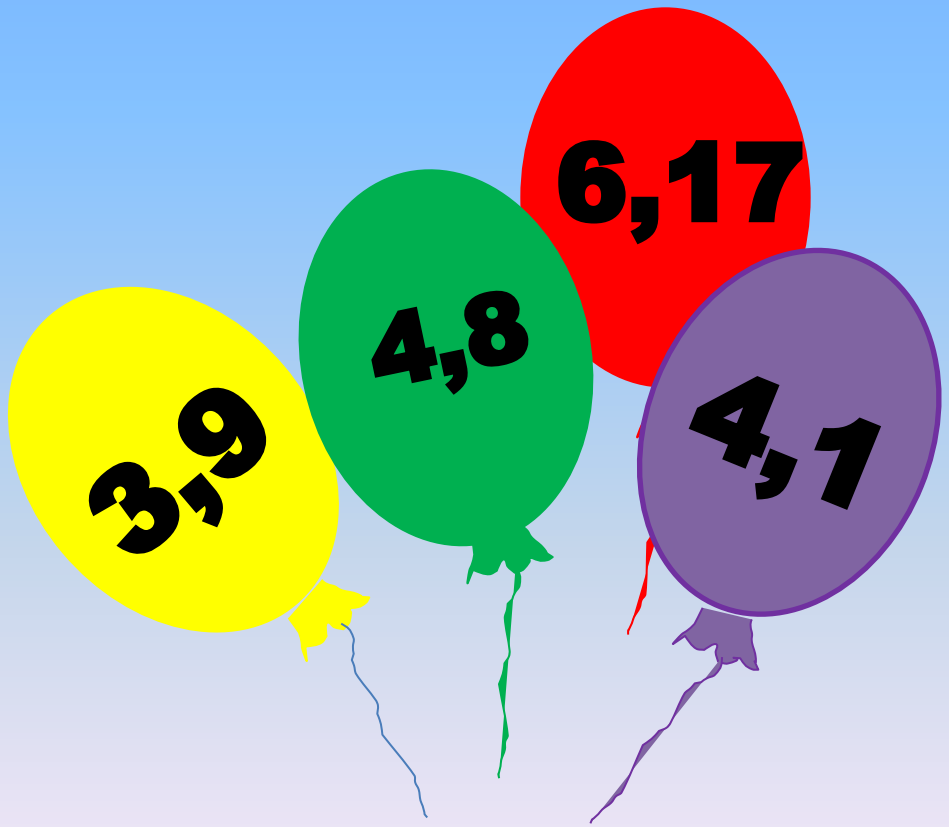

4,9 + 6,3

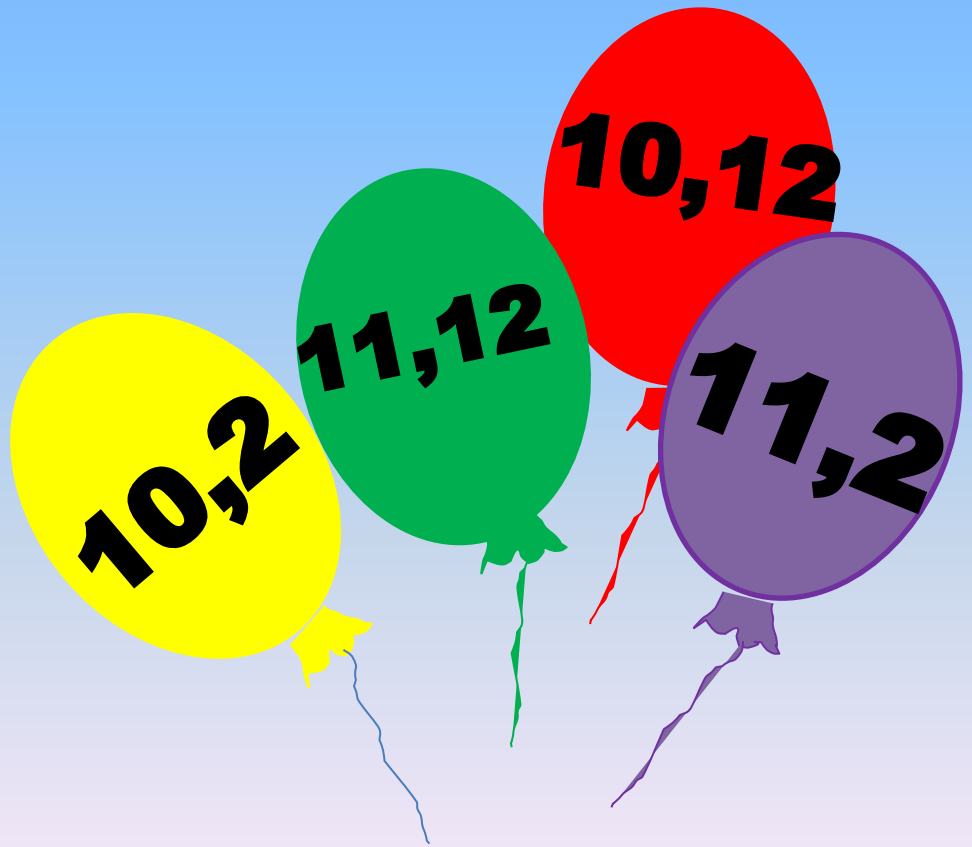

2,16 + 1,14

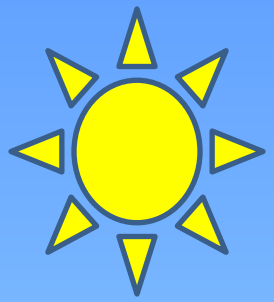

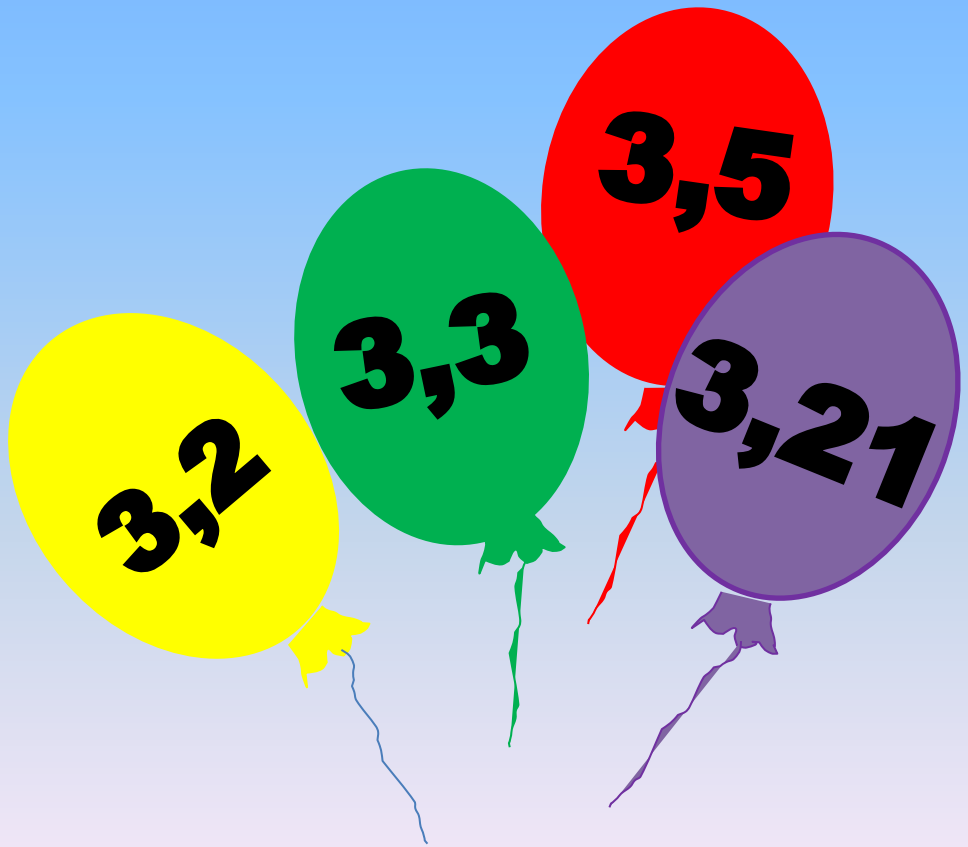

5,23 - 1,2

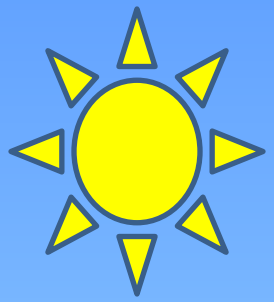

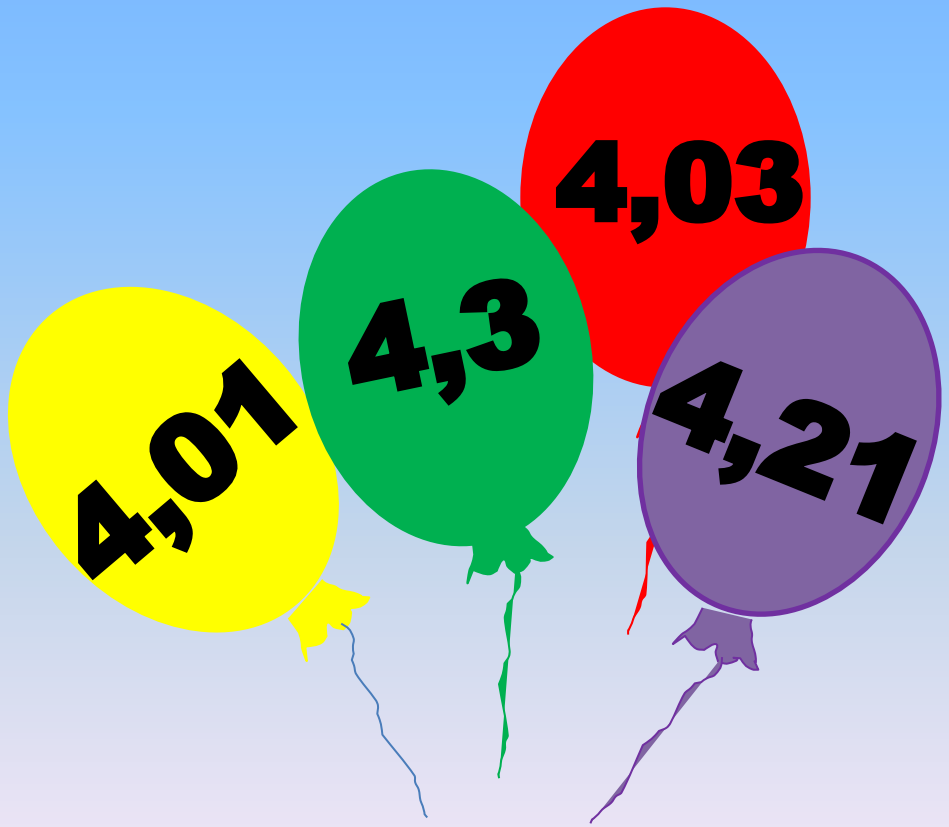

0,97 - 0,7

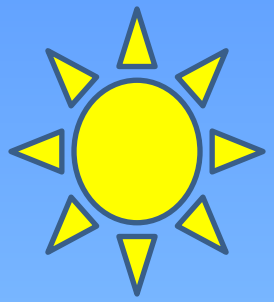

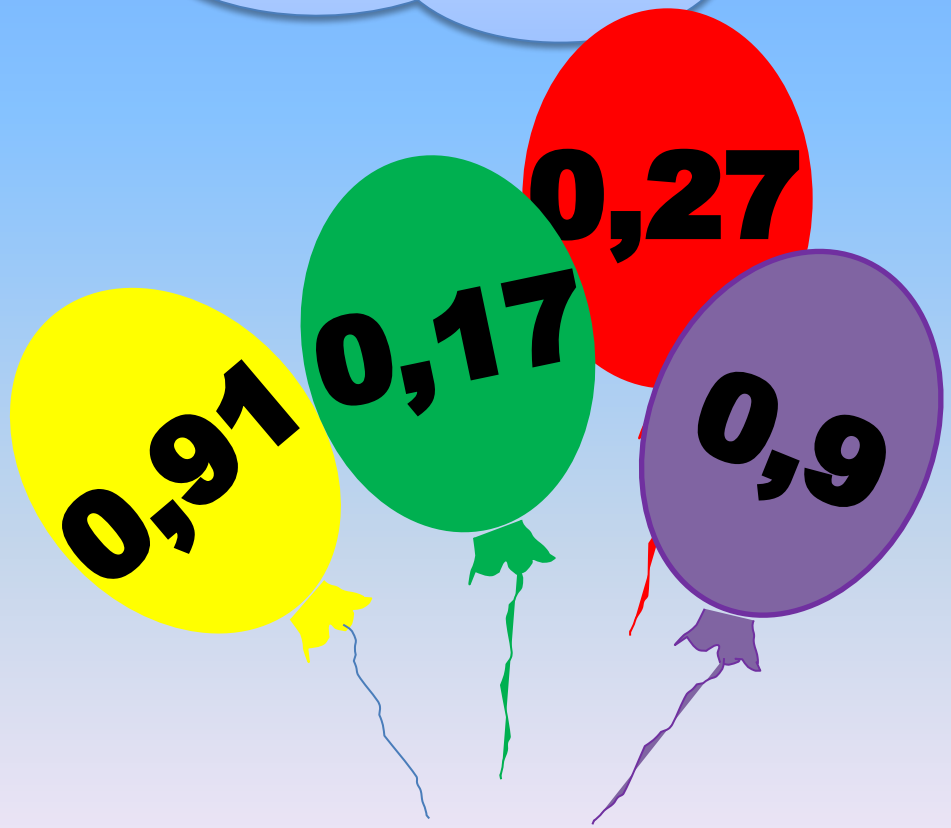

5,7 + 0,13

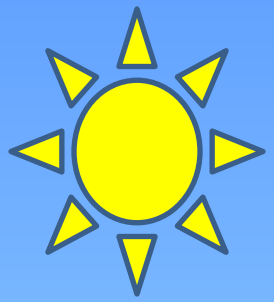

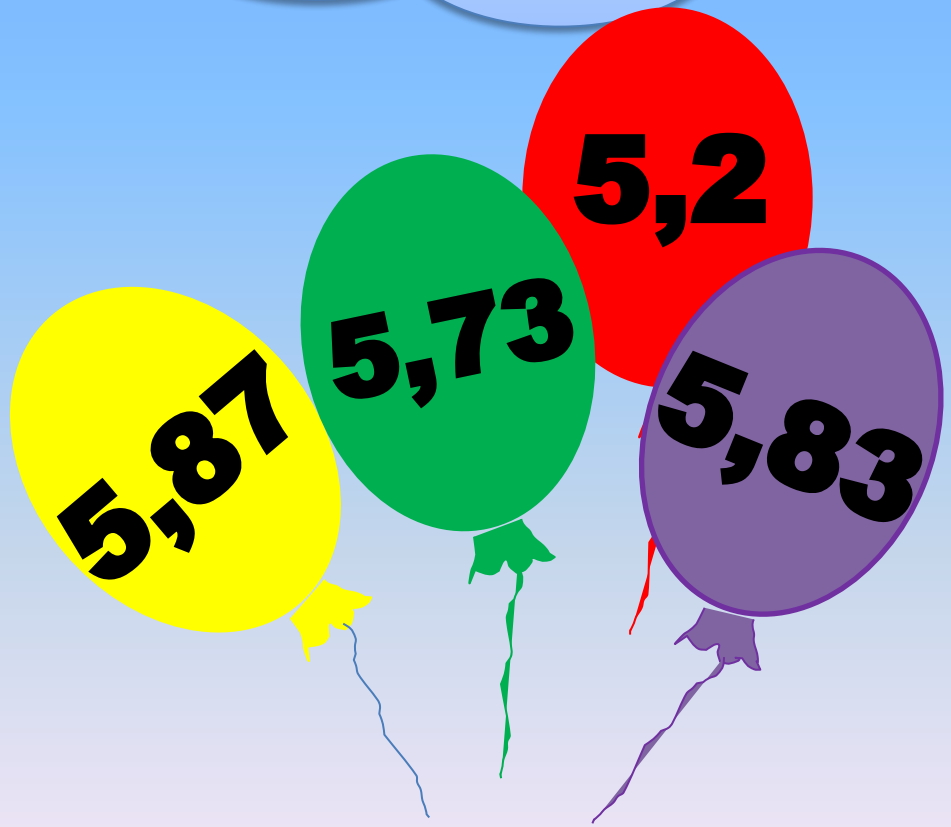

7 – 4,4

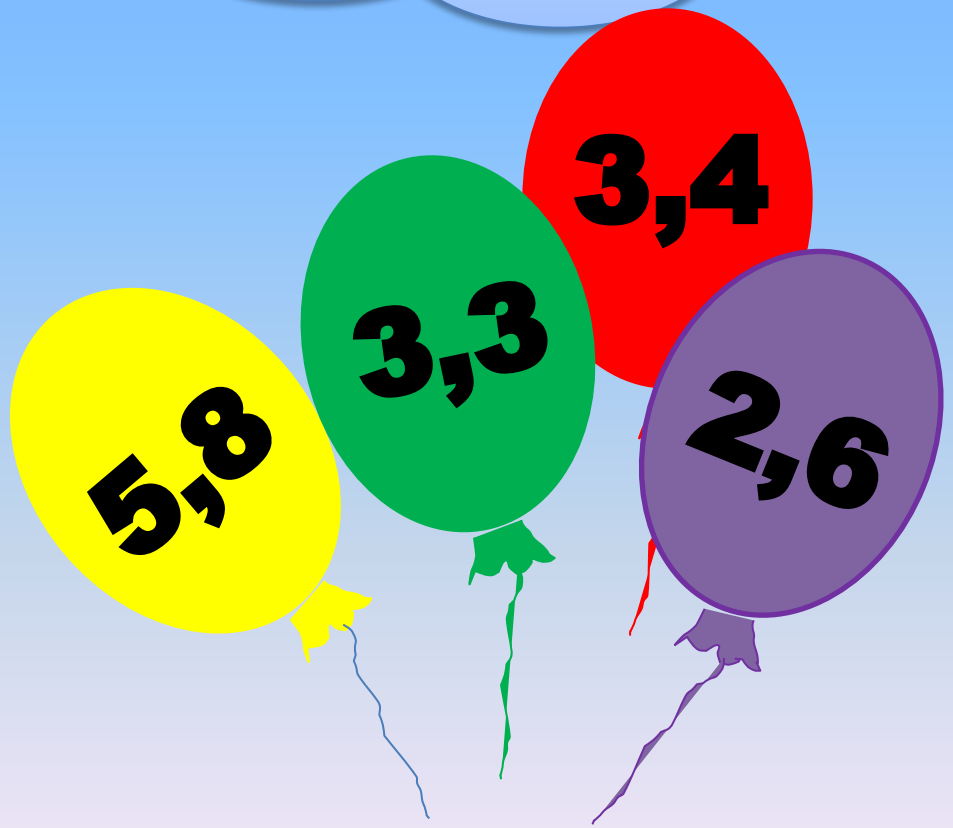

10,9 – 1

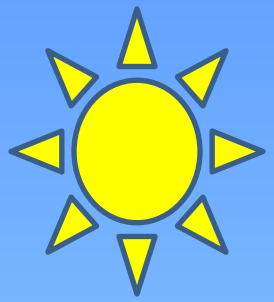

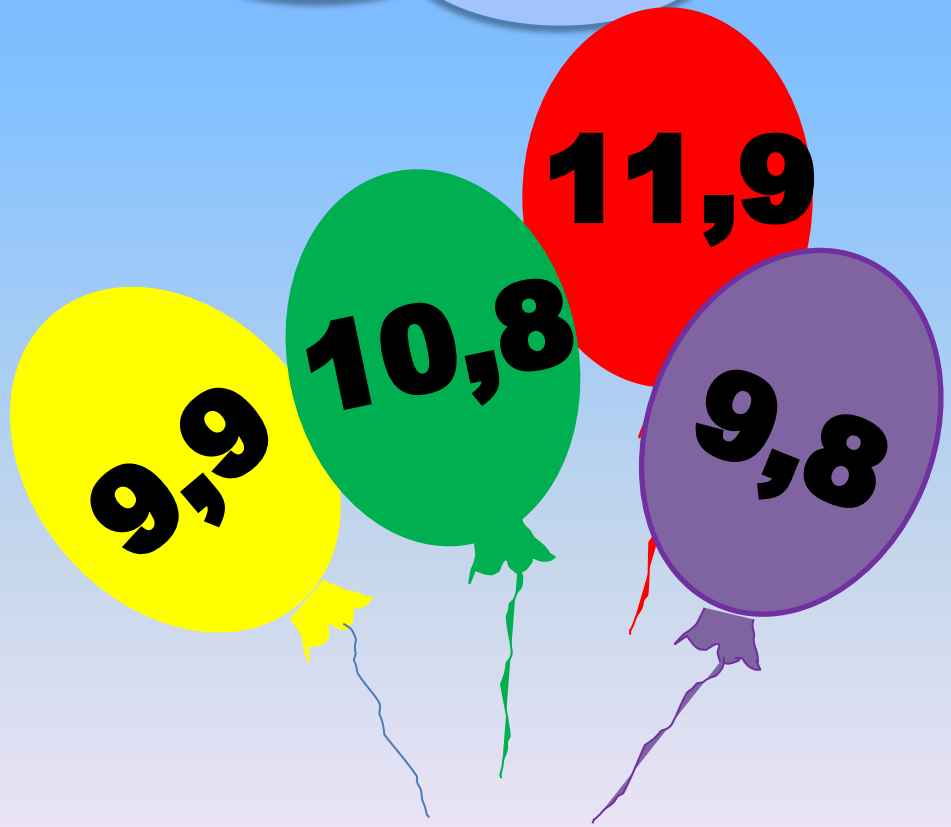

7,6 + 1,8

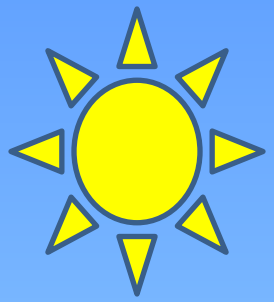

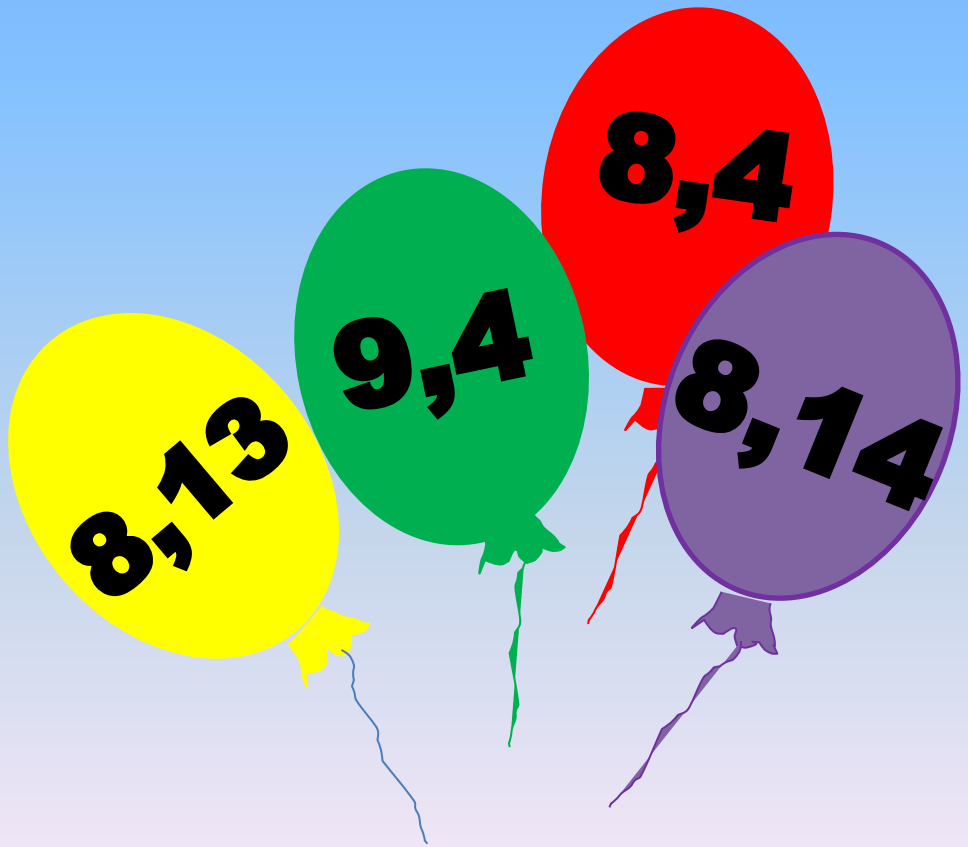

$$3 - 0{,}7$$

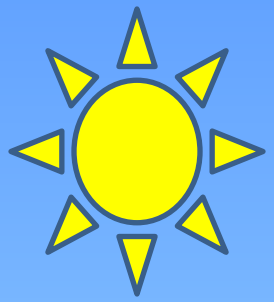

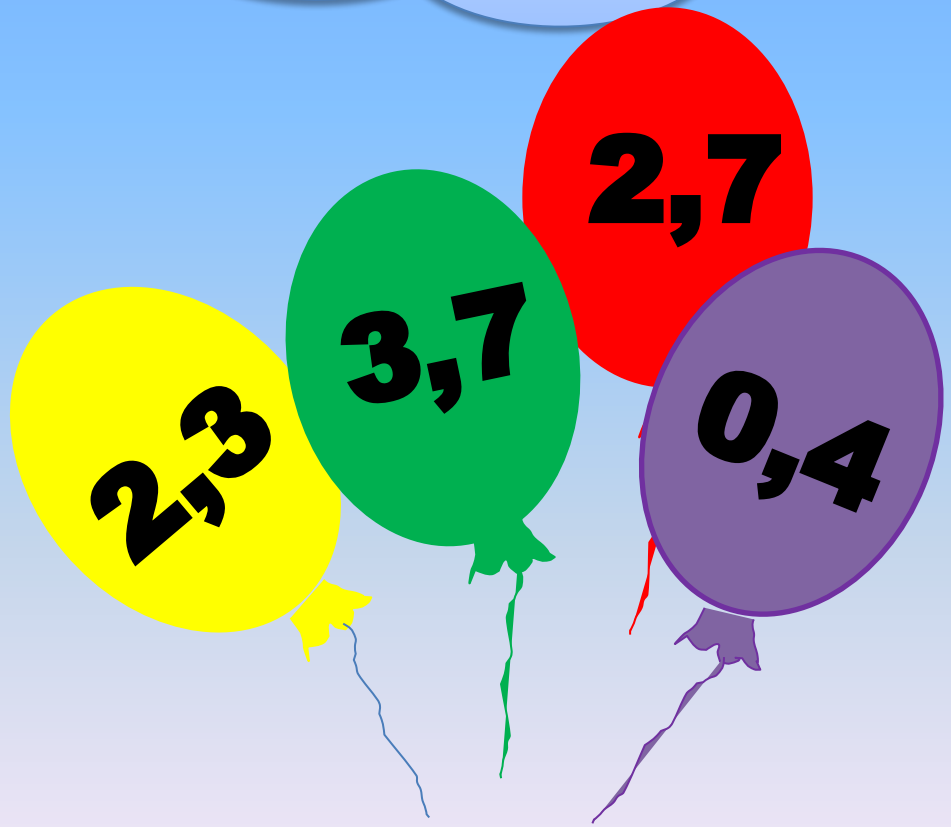

30 + 4,5

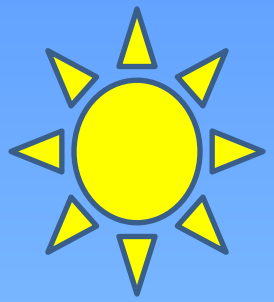

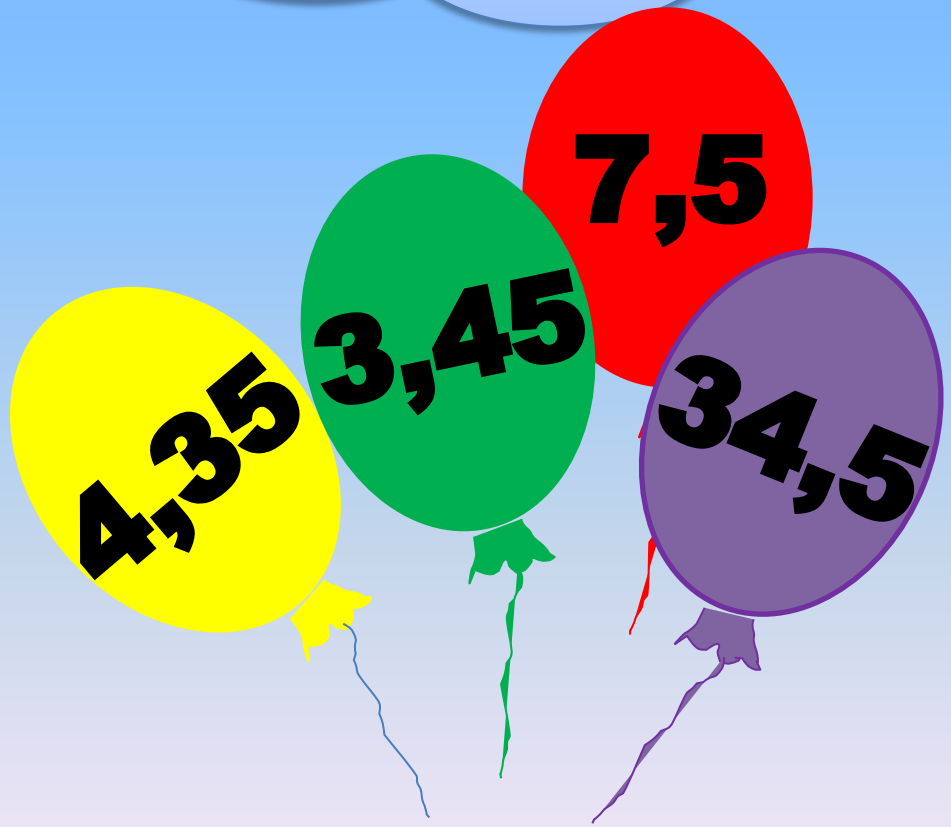

2 -

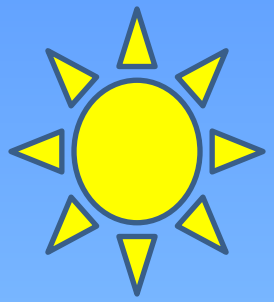

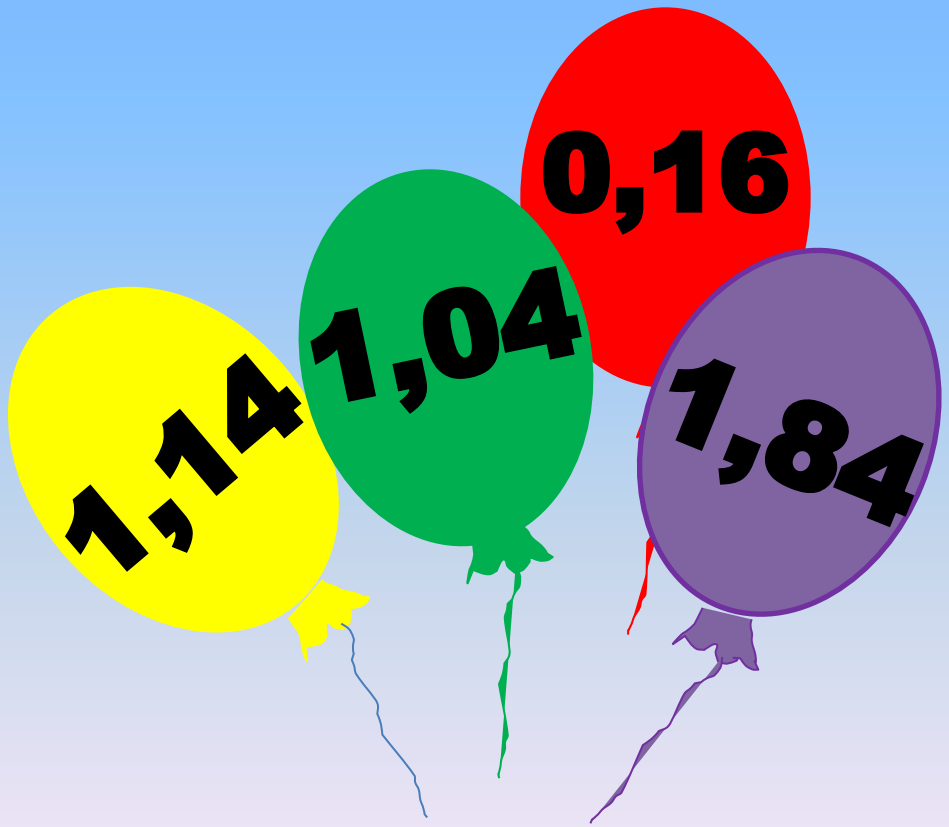

1,84

4,8 + 7

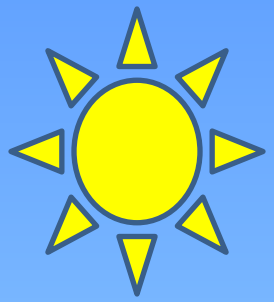

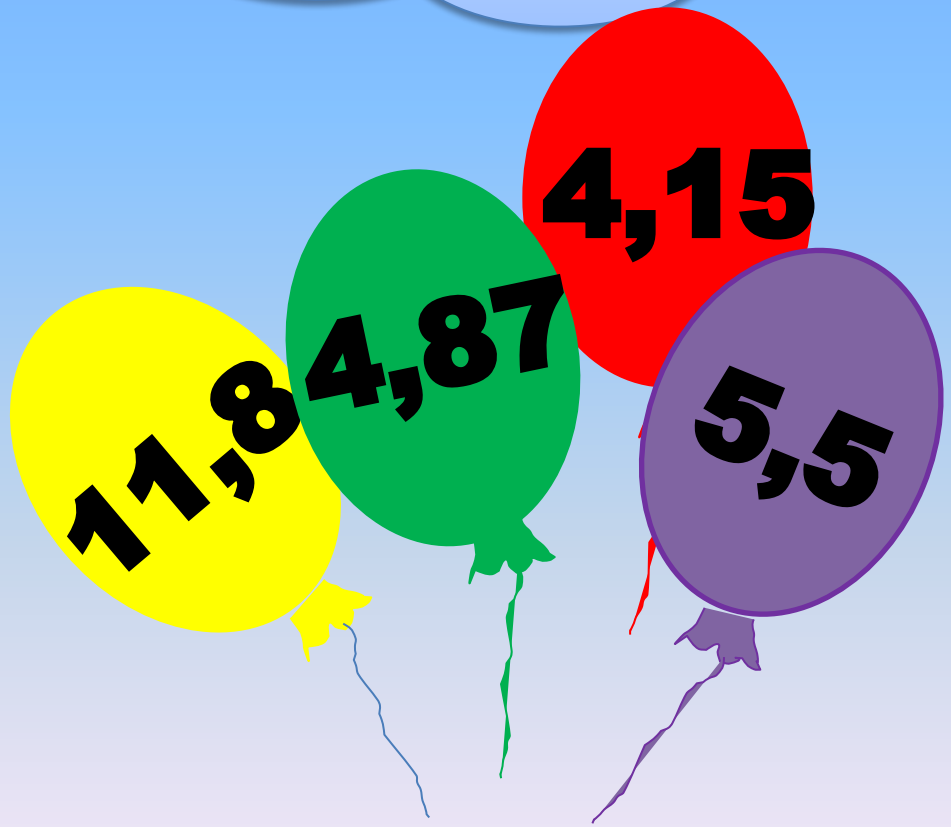

2,7 + 0,05

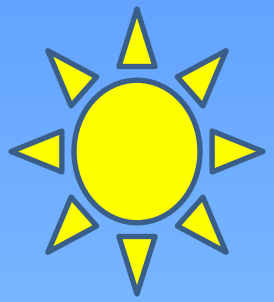

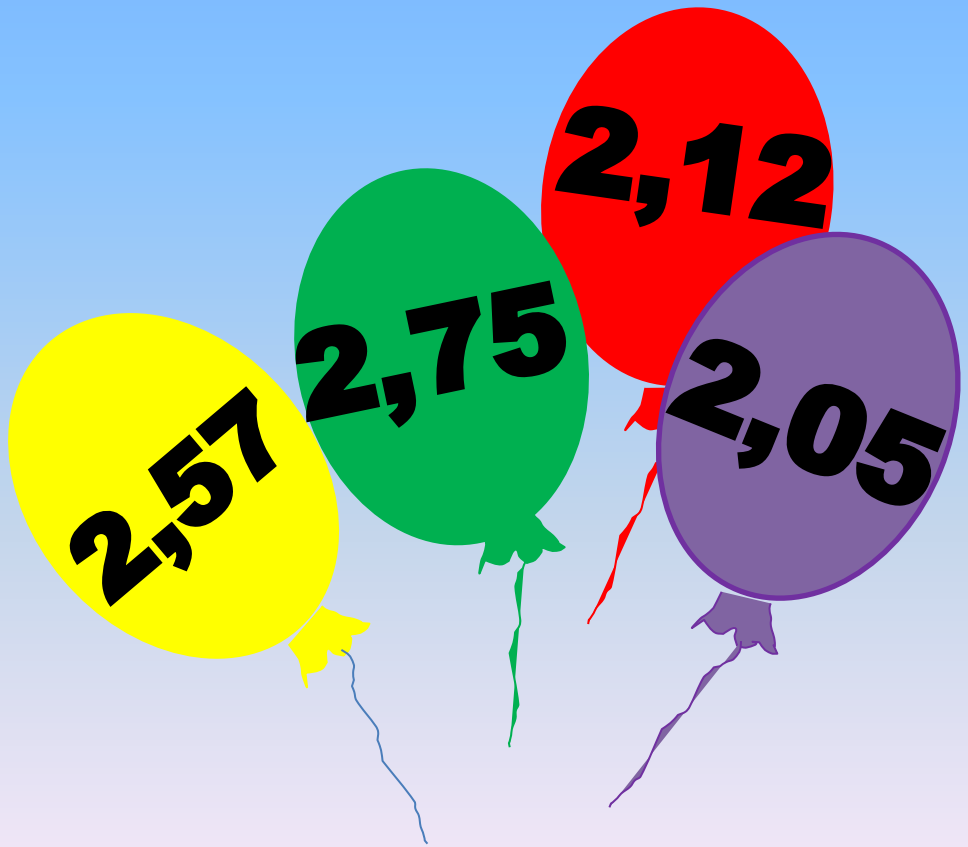

20 – 0,5

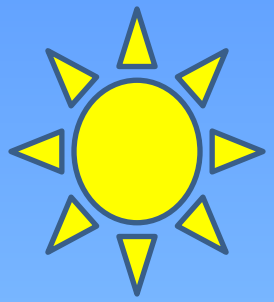

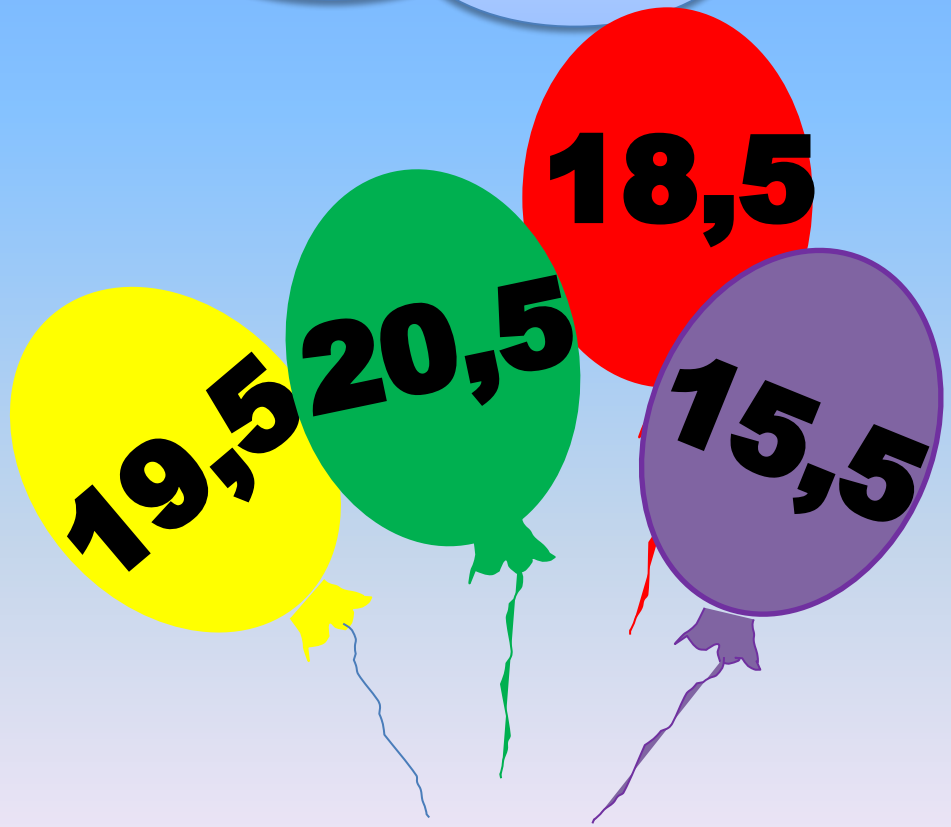

7,45 - 1,45

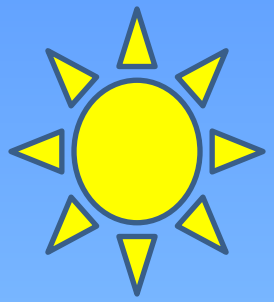

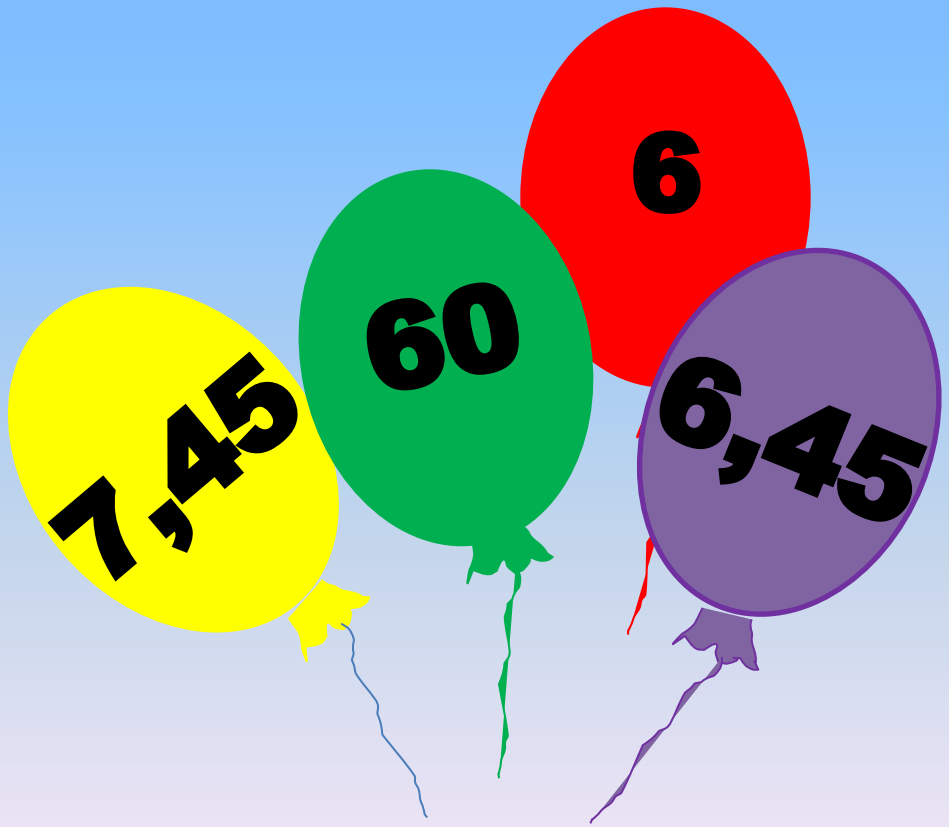

5,3 + 7,8

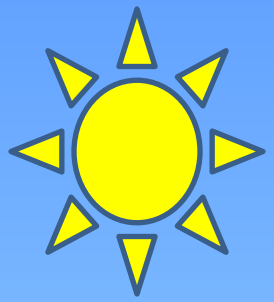

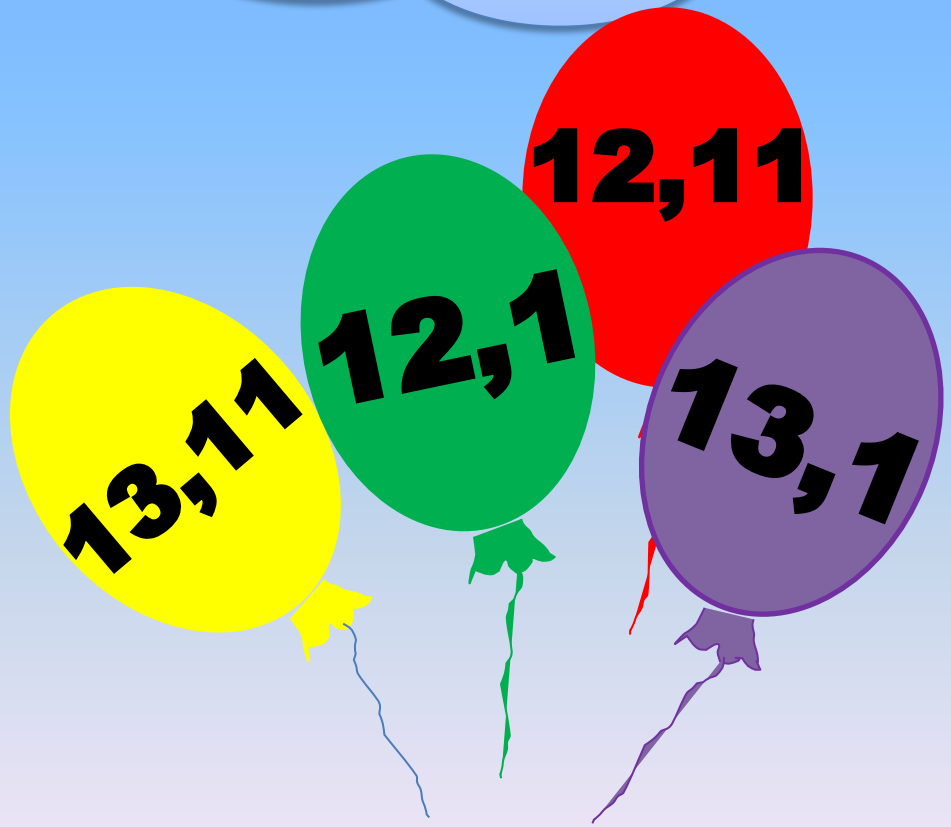

33 - 2,3

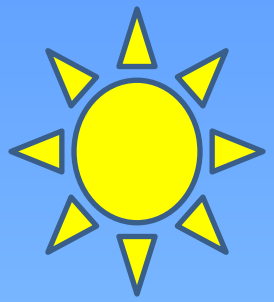

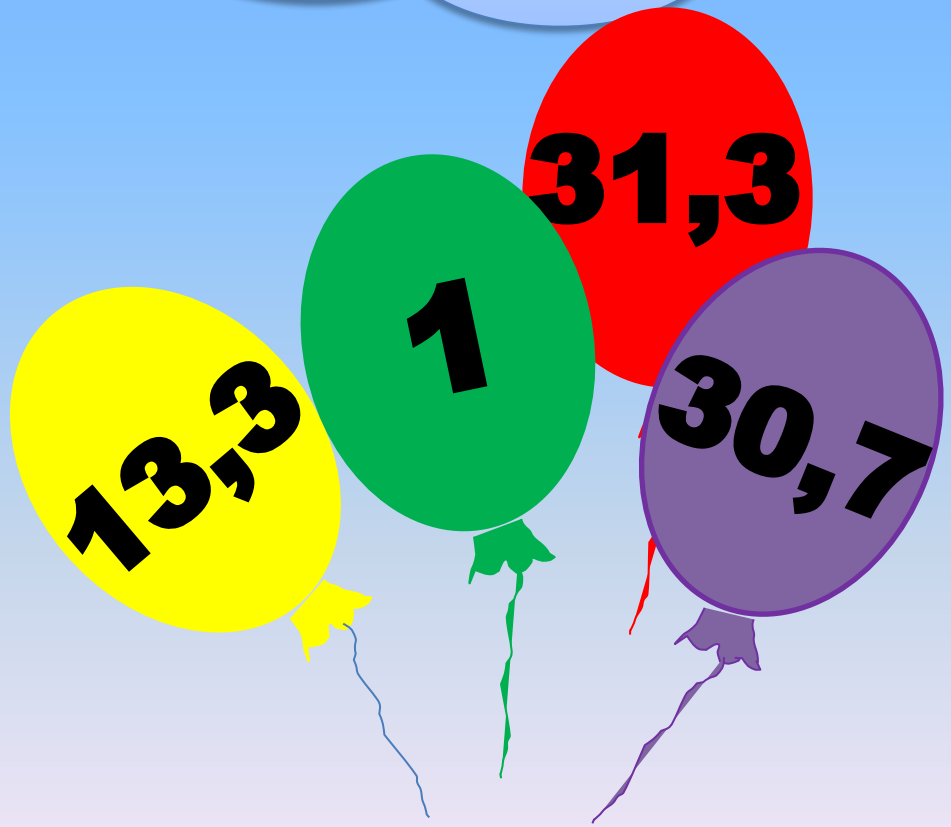

9 +1,03

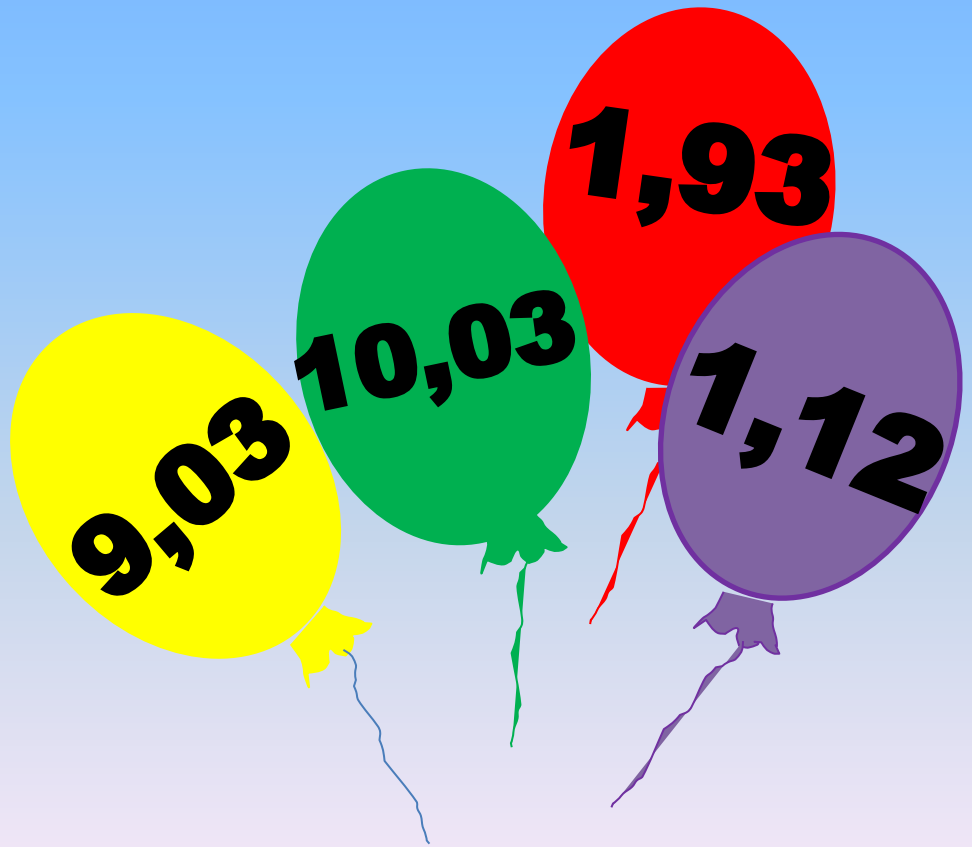

(13,45-0,8)-12,45

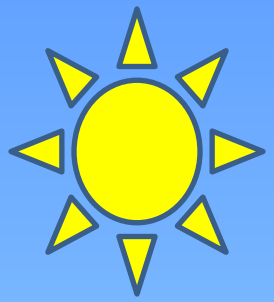

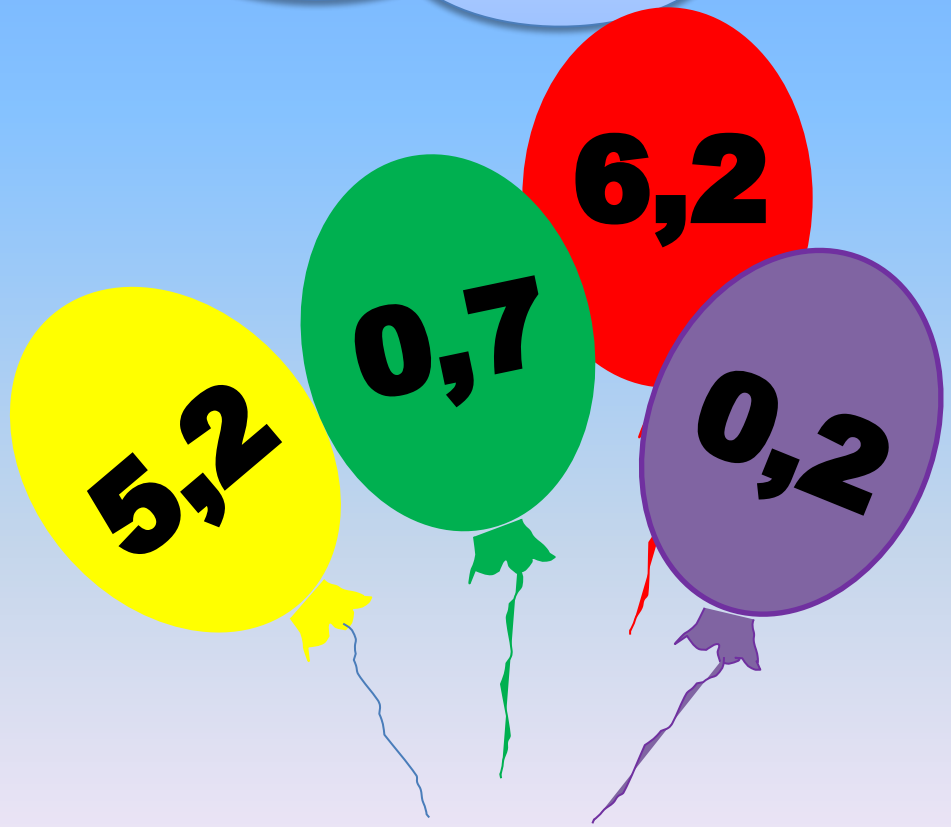

65,3+(34,7+7,1)

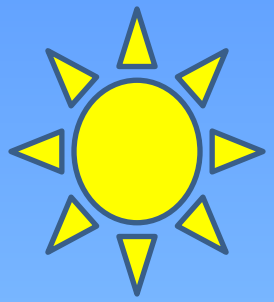

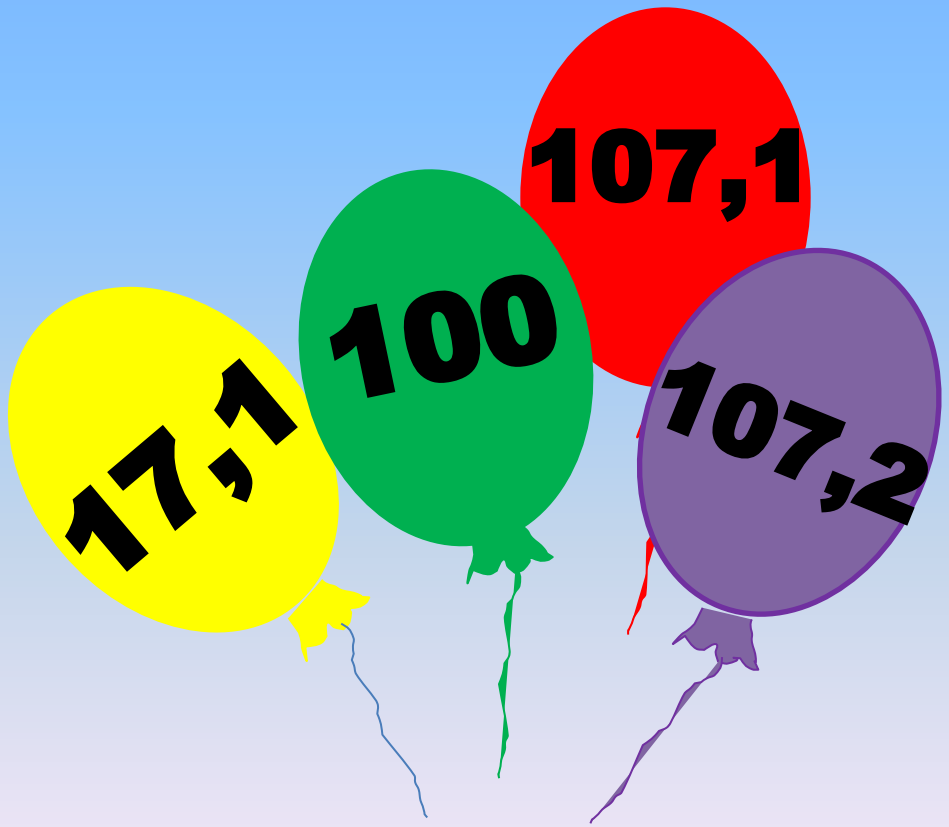

14,8-5,2-3,8

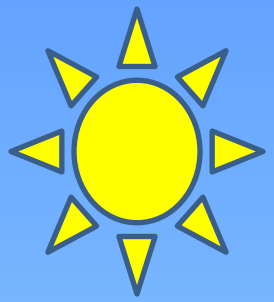

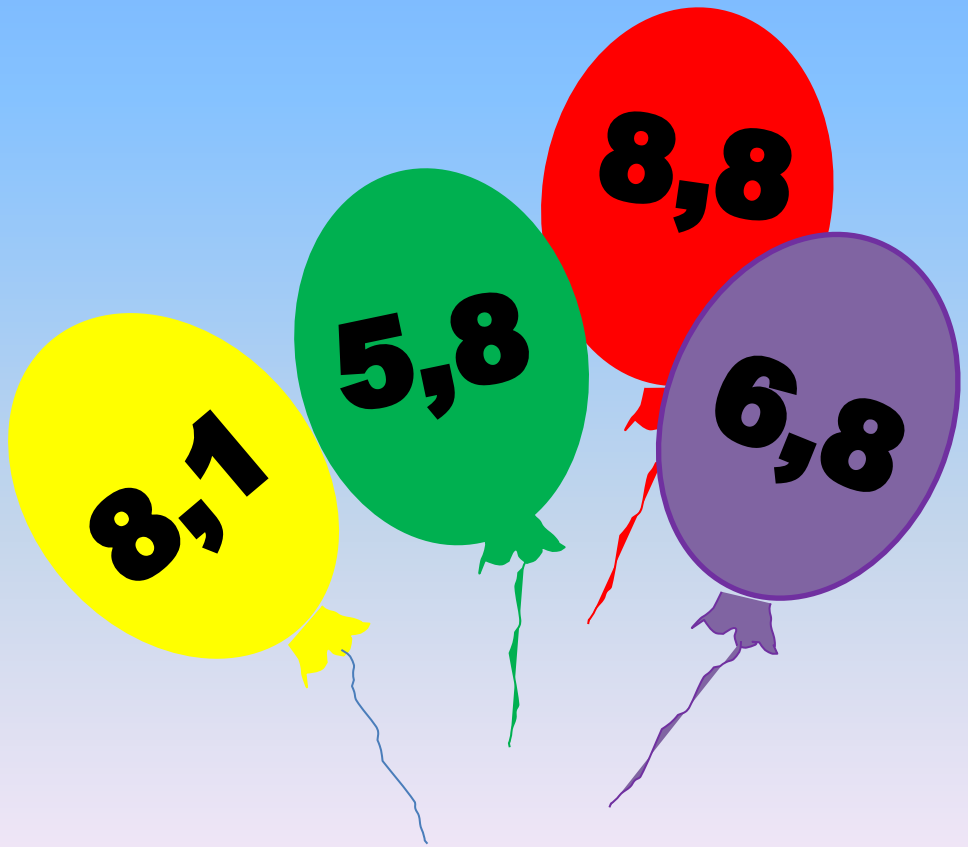

3,7+5,2+6,3

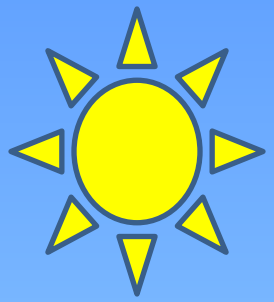

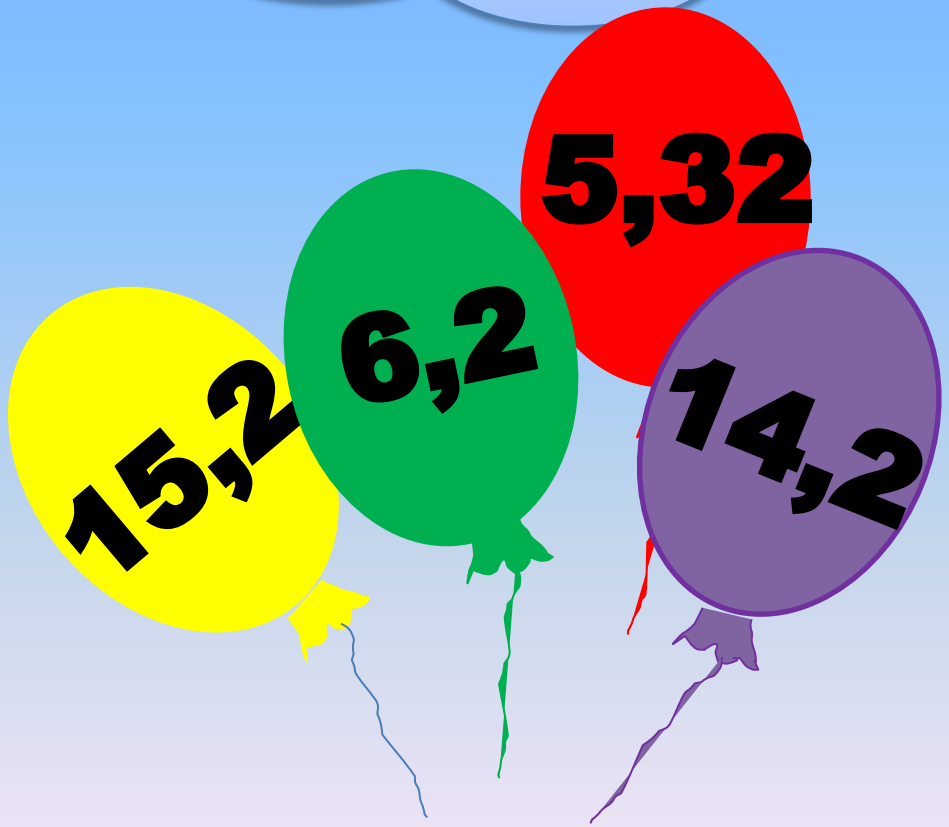

6,5+9,6-2,5

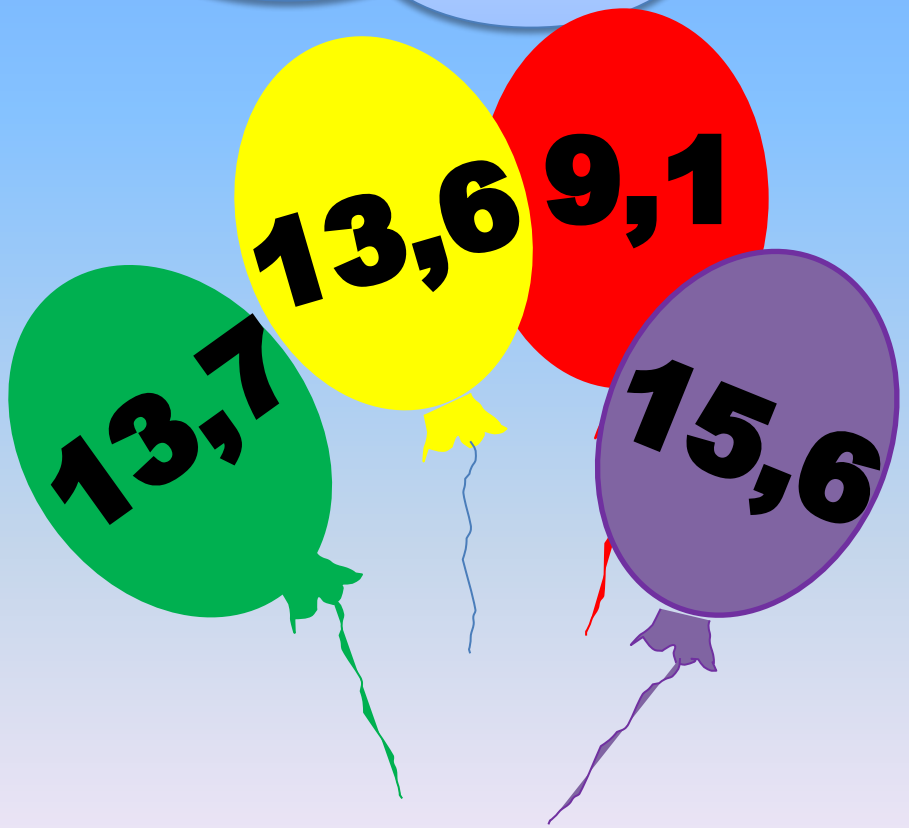

3,8+7,4-3,4

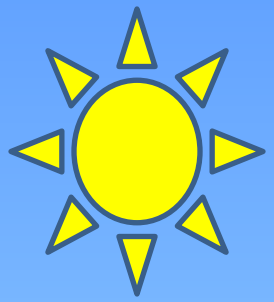

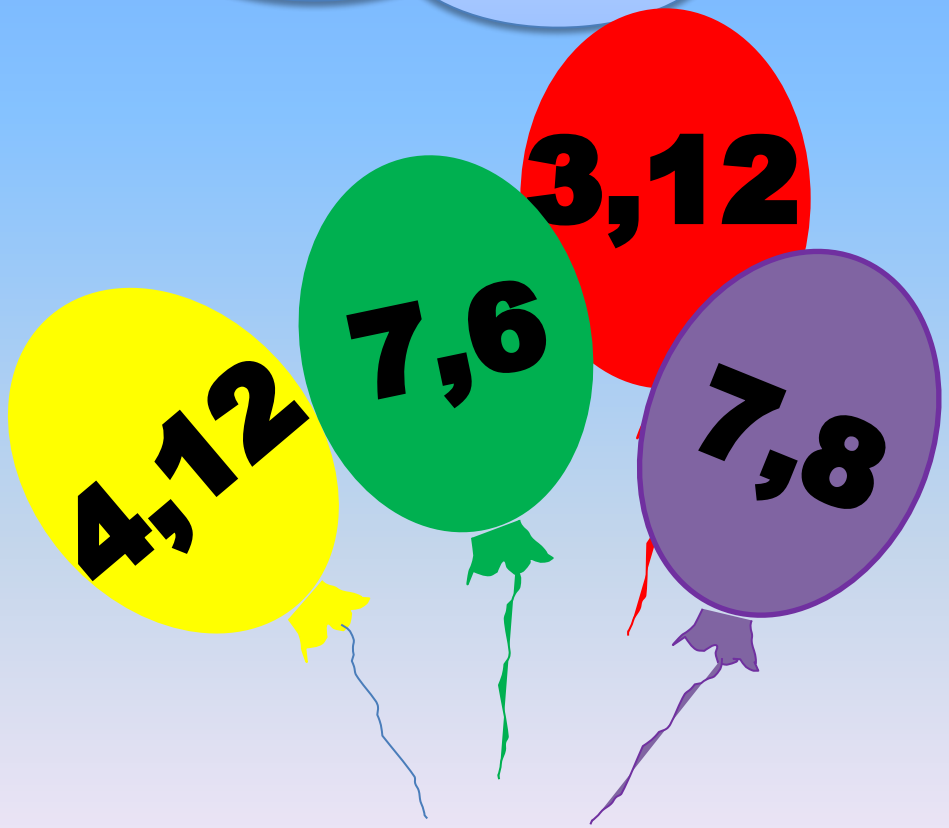

Оформление слайдов:
использование автофигур

Литература:

Учебник математики 5 класс Н.Я. Виленкин, В.И. Жохов

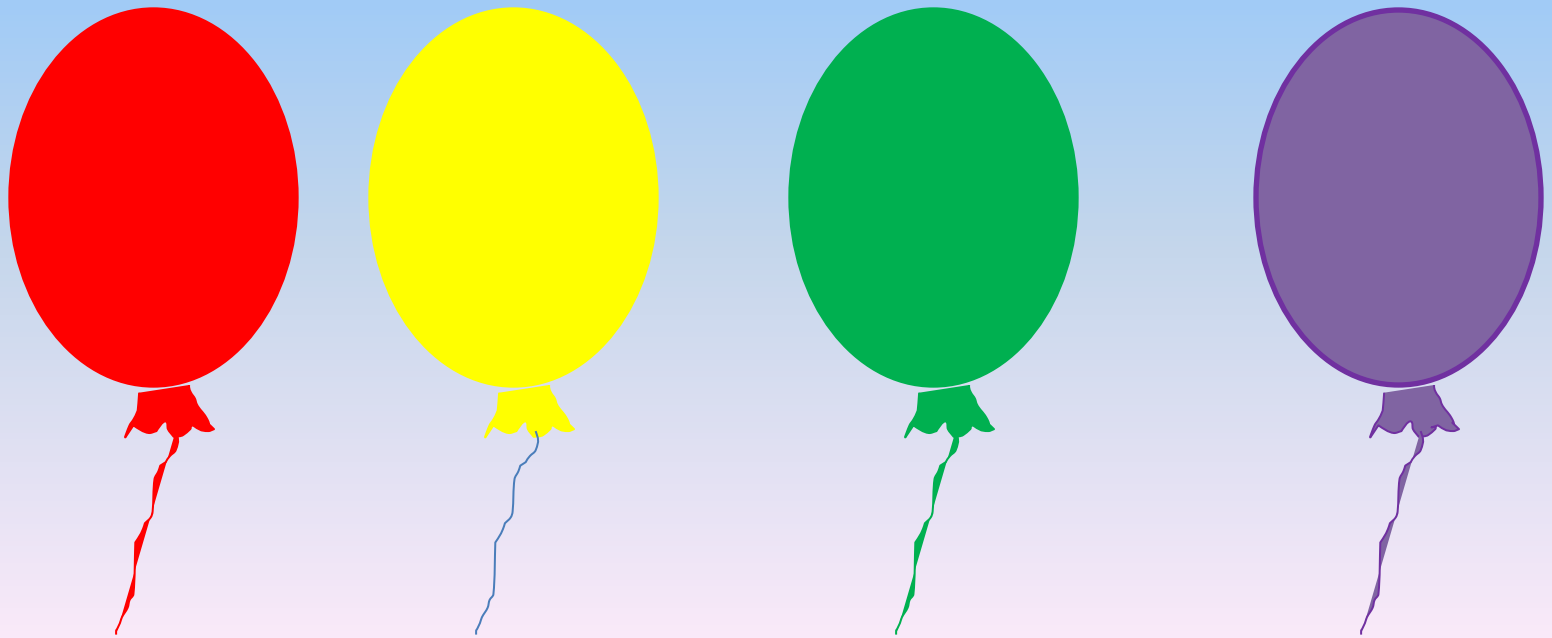