Набор дидактических карточек

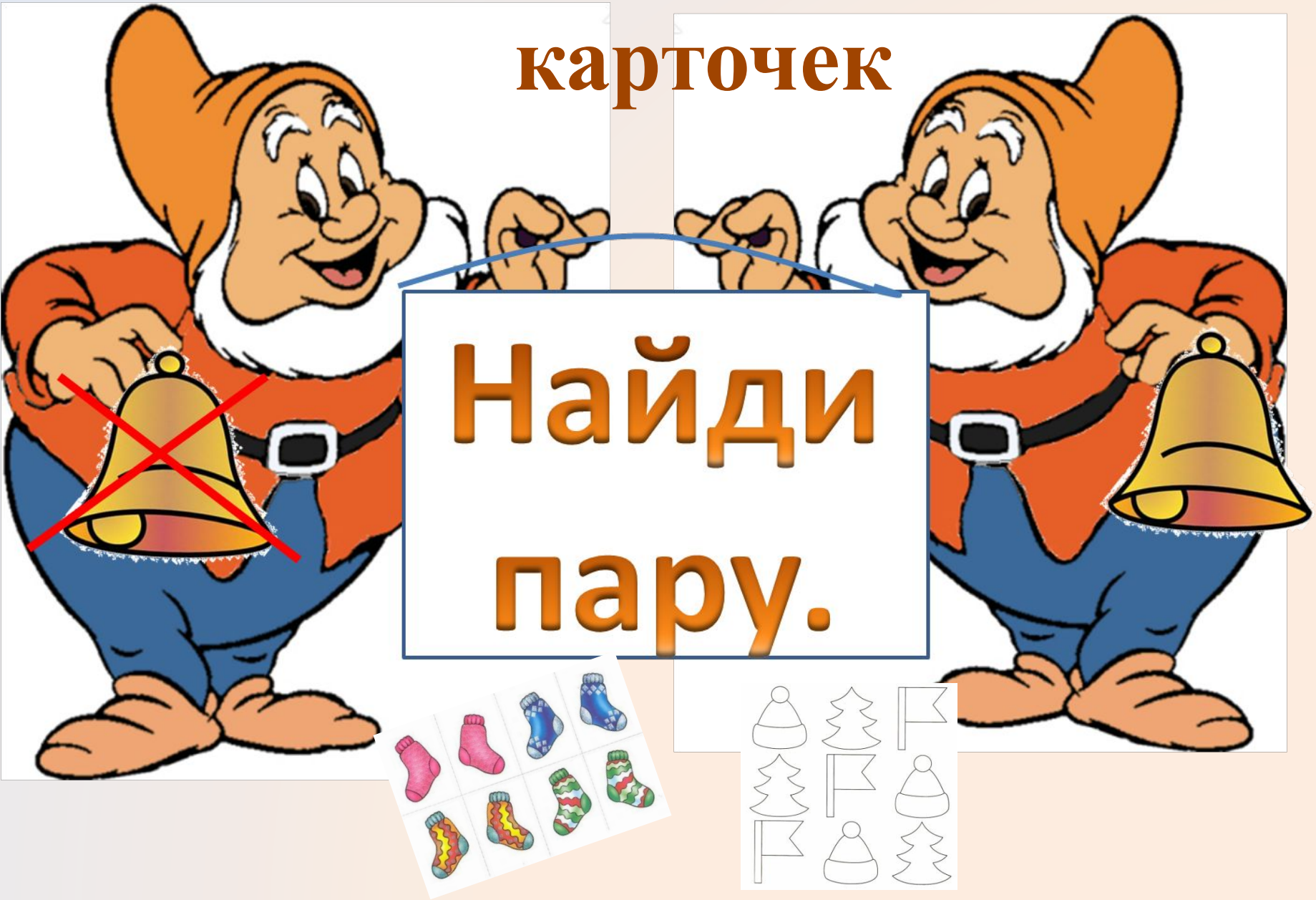

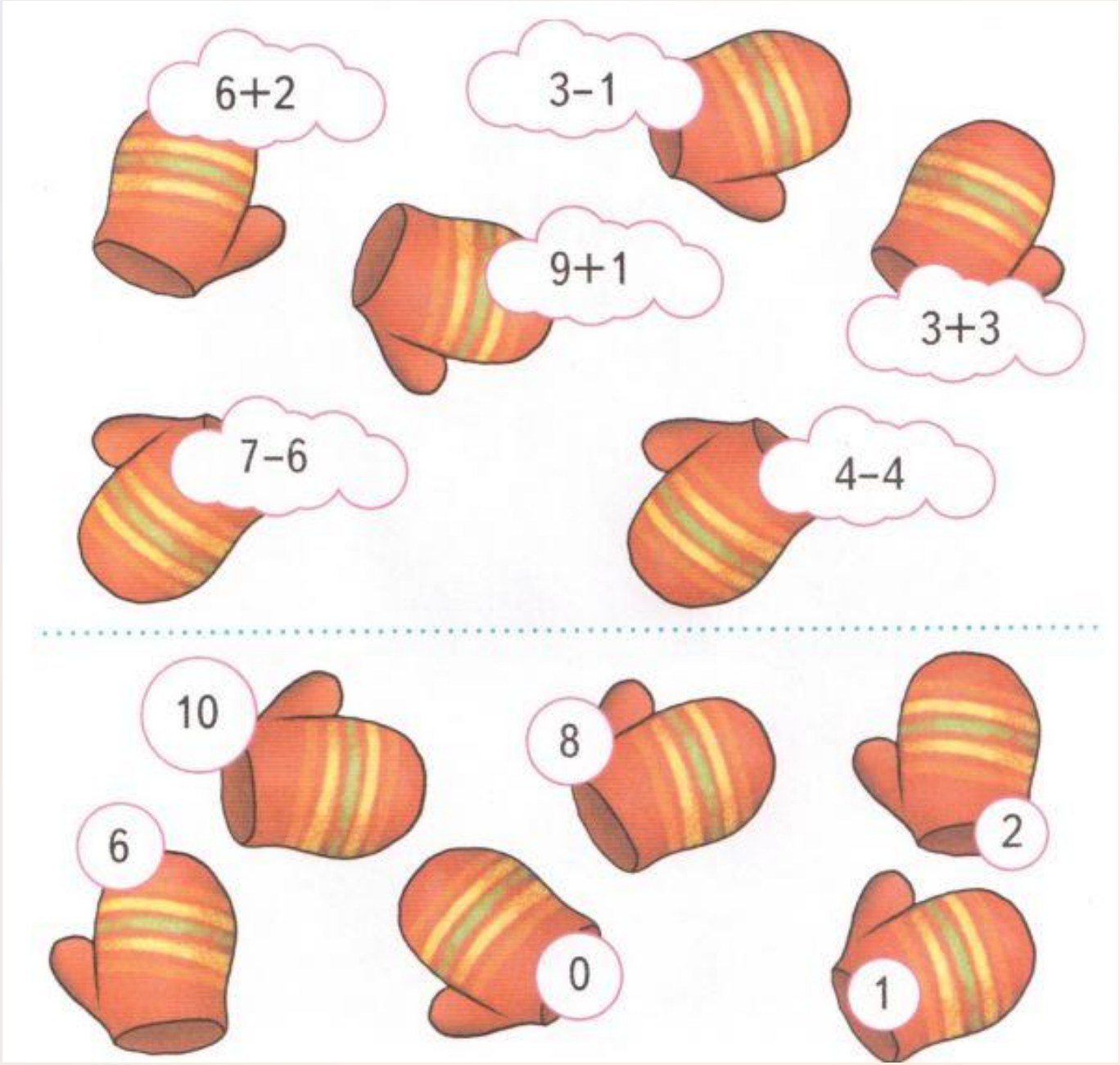
6+2
3−1
9+1
3+3
7−6
4−4
10
8
6
2
0
1

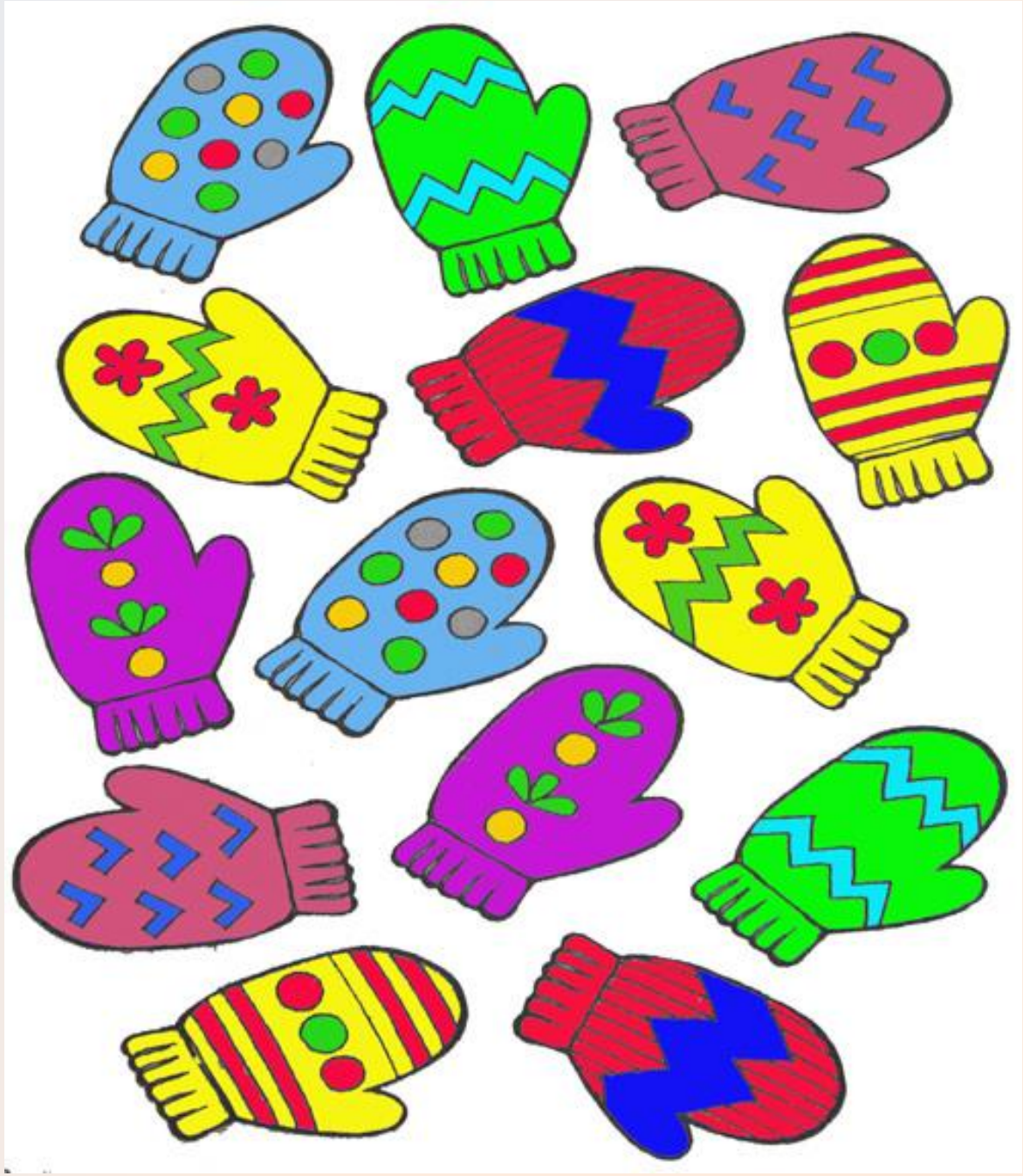

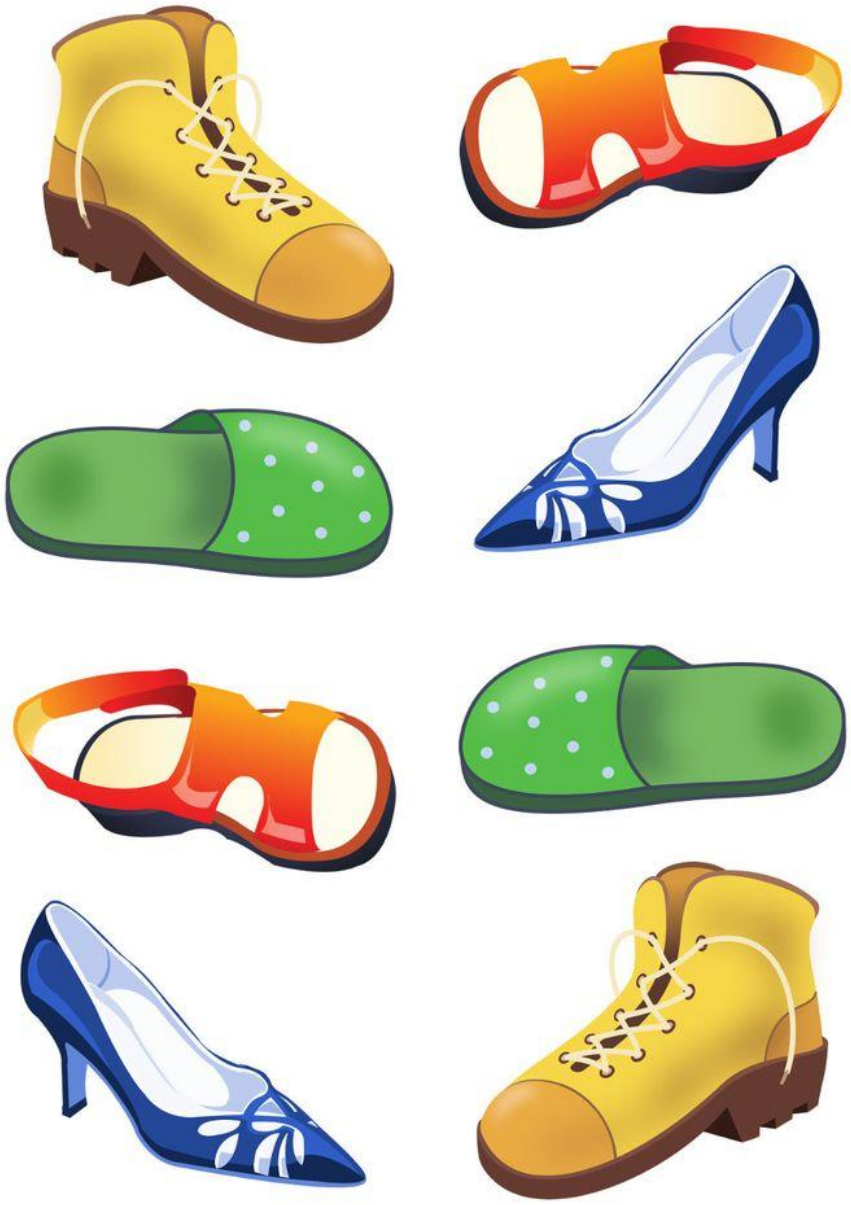

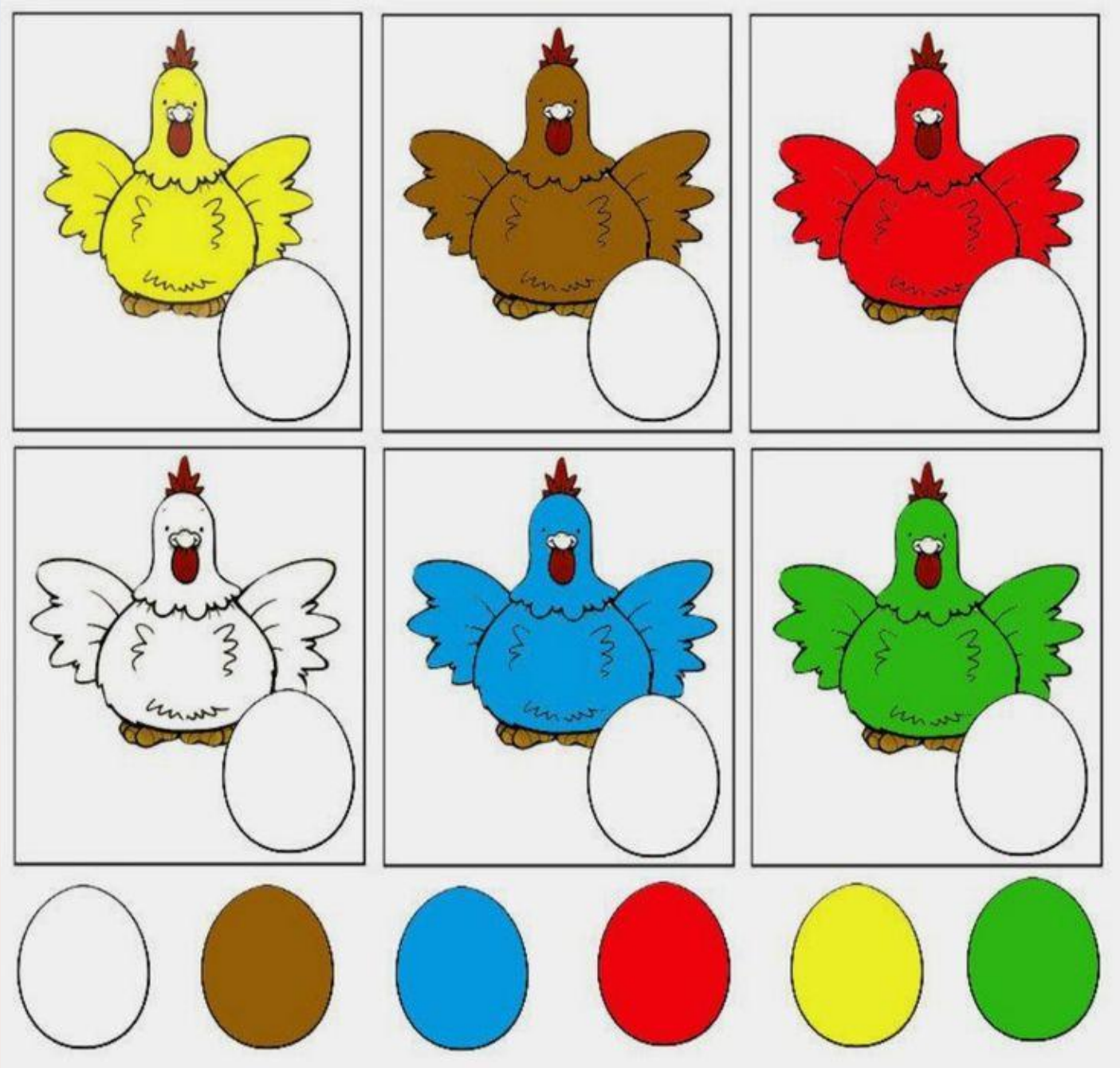

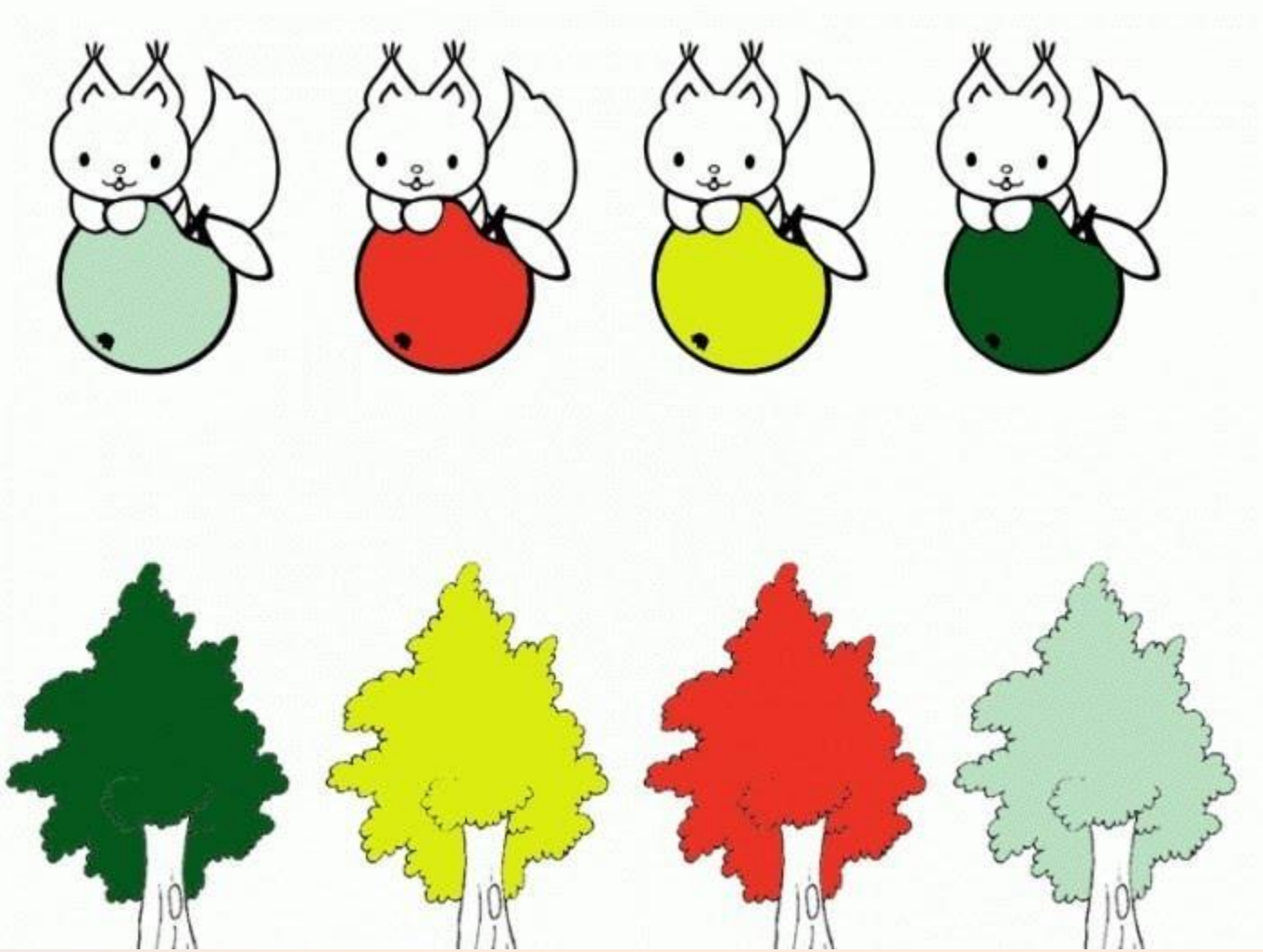

Найди пару

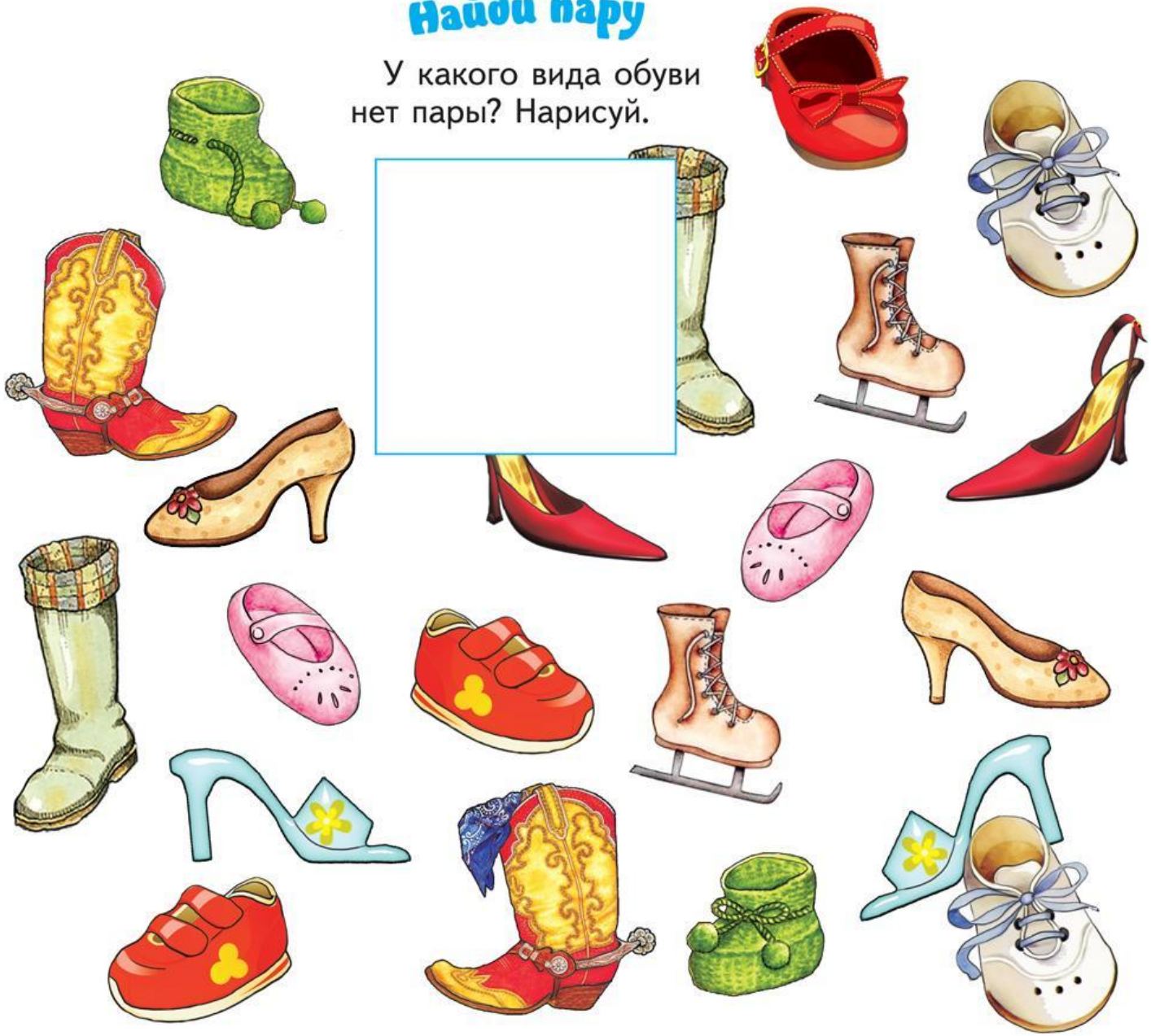

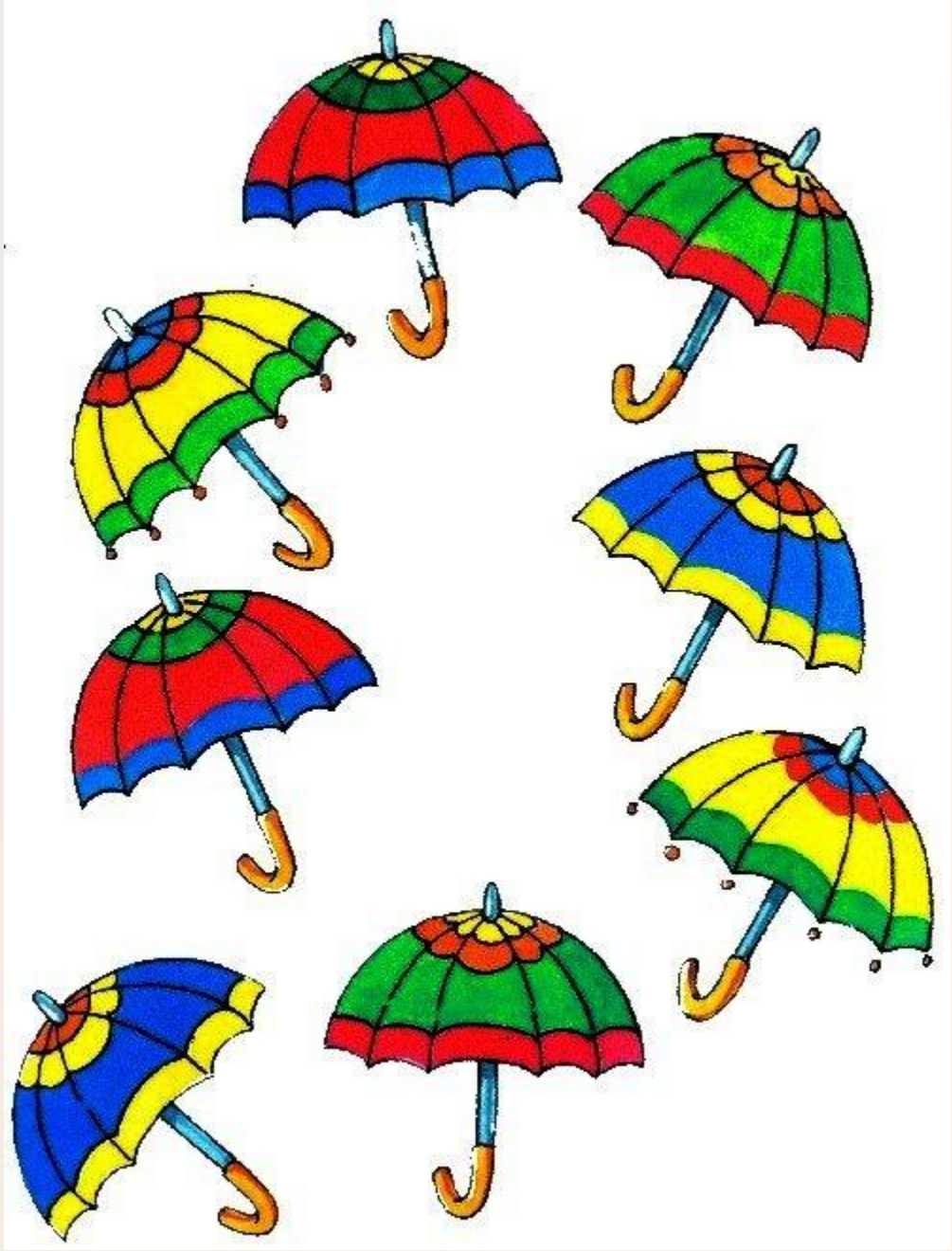

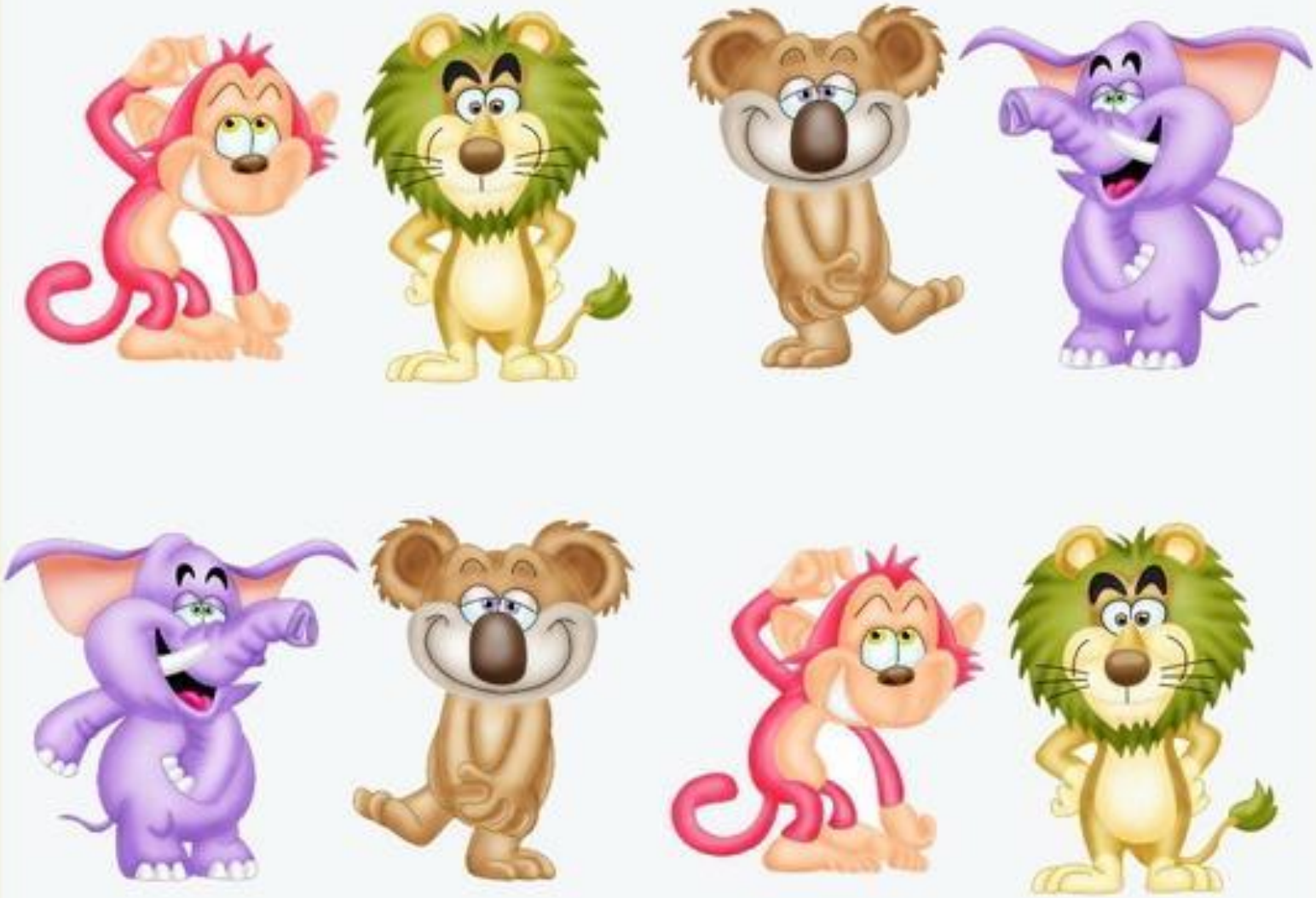

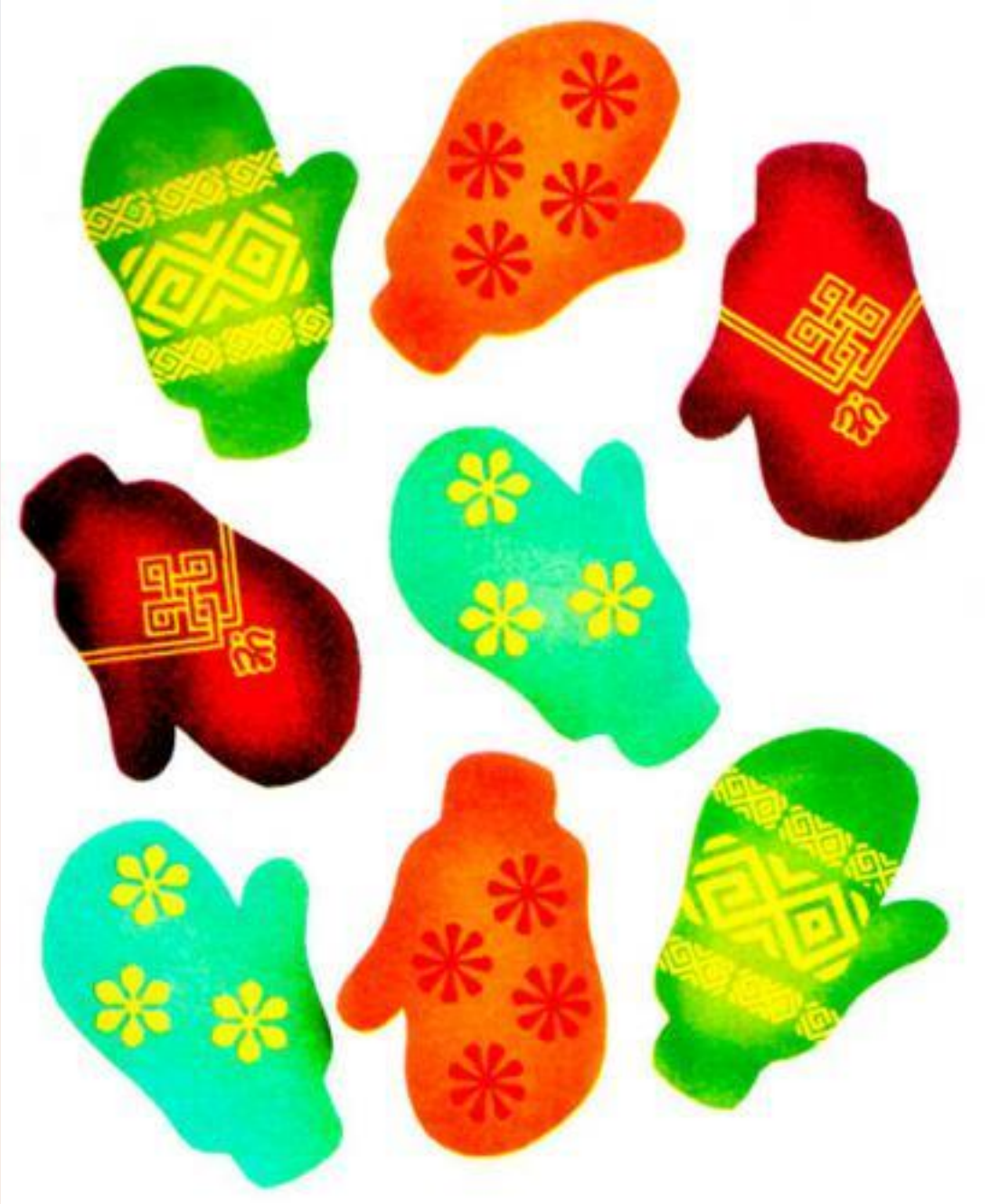

У какого вида обуви нет пары? Нарисуй.