SIZES AND PRICE TAGS

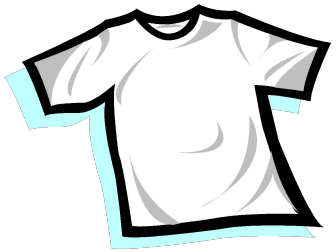

SMALL
SM
S
6-8

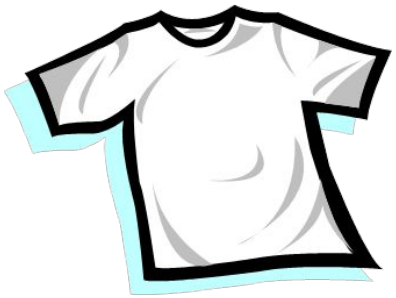

MEDIUM
MED
M
10-12

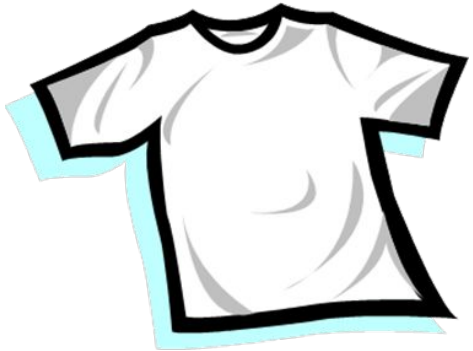

LARGE
L
14-16

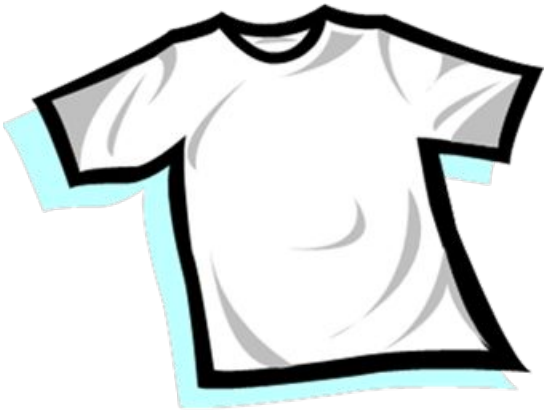

EXTRA LARGE
X-LARGE
XL
18-20

1

SIZE SM

WHITE T

197800-8
$9.99

2

JC PENNEY

NO. 39674
STYLE 6743
SIZE 10
PRICE $11.50

3

SZ LARGE

T SHIRT
~~$11.50~~

SALE $8.00

4

XL

1900008708

$ 12.00

Look at the price tags and answer the questions. Circle 1, 2, 3, or 4.

Which shirt is on sale? 1 2 3 4

Which shirt is a size 10? 1 2 3 4

Which shirt is the same as size 16? 1 2 3 4

Which shirt costs $9.99? 1 2 3 4

Which shirt is an extra-large 1 2 3 4

Which shirt costs the most? 1 2 3 4

NAME:_____ DATE_____

KOHL'S
LADIES
DRESSES
09008774503
SZ 8
NAVY BLUE

$35.00

1. How big is this? _____

2. How much does it cost? _____

No. 2121

STYLE 2389

SIZE MED

PRICE $19.99
4782 9058 372 0011

3. What size is this? _____

4. How much is it? _____

MEN'S JACKET
BLACK
SZ LARGE

~~$49.99~~
OUR PRICE
$39.99
8792 346 0111

5. How big is this? _____

6. This is on sale.
How much is it now? _____

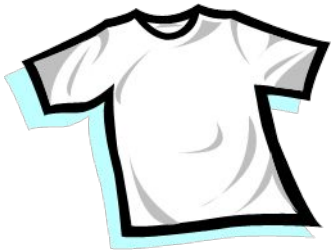

SIZE SM

WHITE T

197800-8
$9.99

How big is this? _____

How much is it? _____

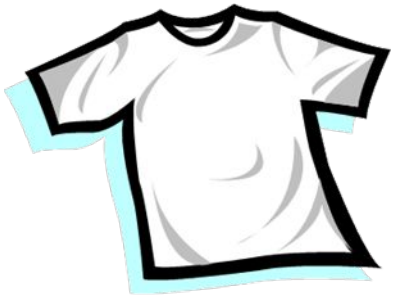

JC PENNEY

NO. 39674
STYLE 6743
SIZE 10
PRICE $11.50

How big is this? _____

How much does it cost? _____

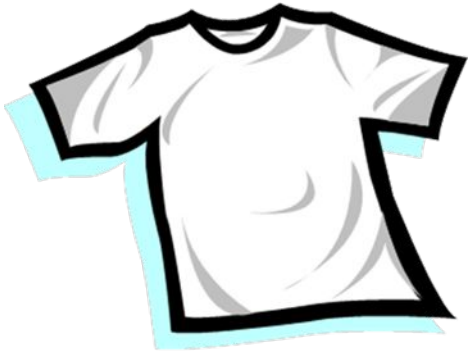

SZ LARGE

T SHIRT
~~$11.50~~

SALE $8.00

What size is this? _____

This is on sale.
How much is it now? _____

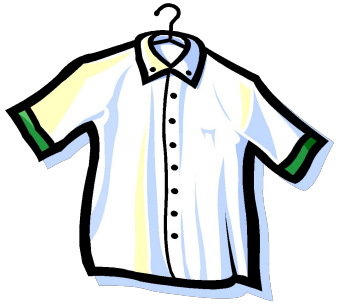

Walmart
No. 159 0234
Style 1234
Size SM

Price $14.00

1. How big is this? _____

2. How much is it? _____

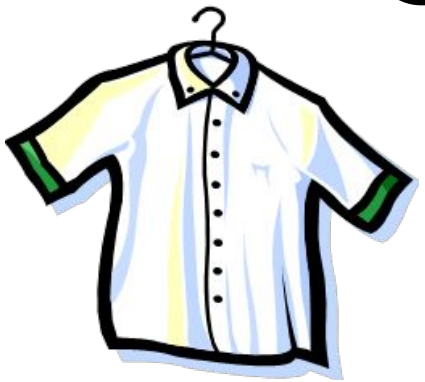

Size MD
White
00789 754

$12.50

3. How big is this? _____

4.

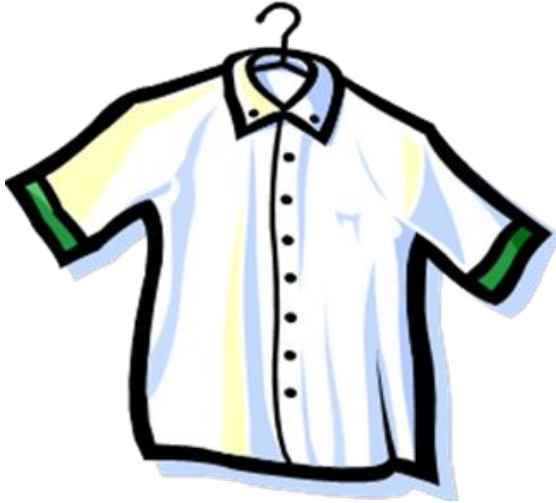

How much does it cost? _____

SZ 16

~~$24.00~~
OUR PRICE
$16.00

5. What size is this? _____

6. This is on sale.
How much is it now? _____

KMART

009137 040
Men's Wear

SZ L
$19.99

Style 90375

CHILDREN'S
CLOSET

Size 10
Style 2856
No. 30561289

Sale 8.99

~~$15.00~~