УСТНЫЙ СЧЁТ

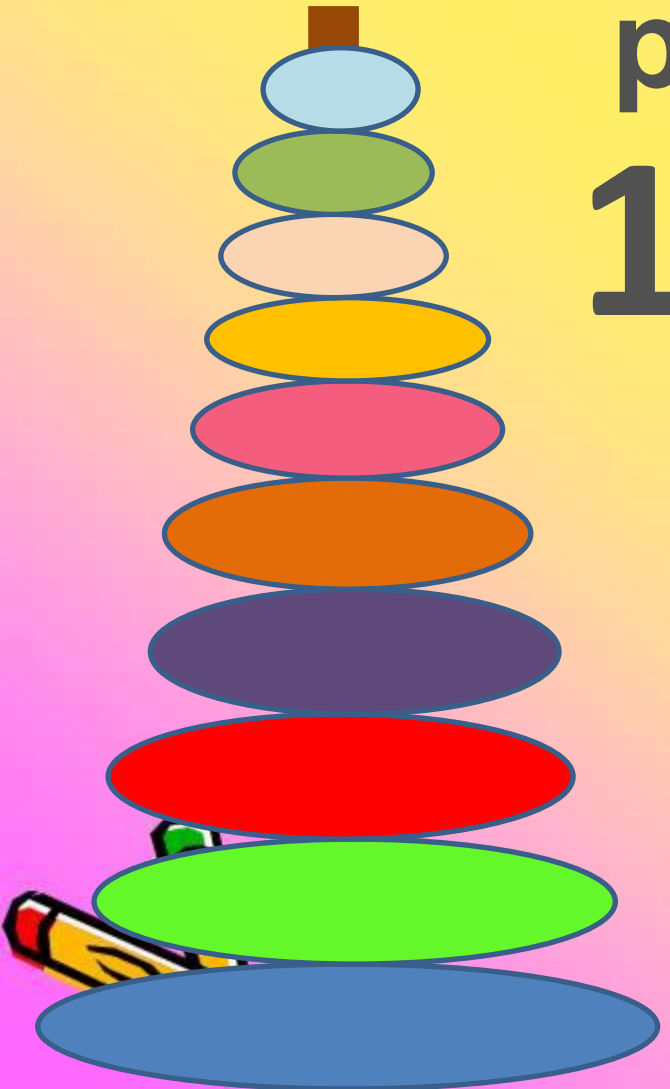

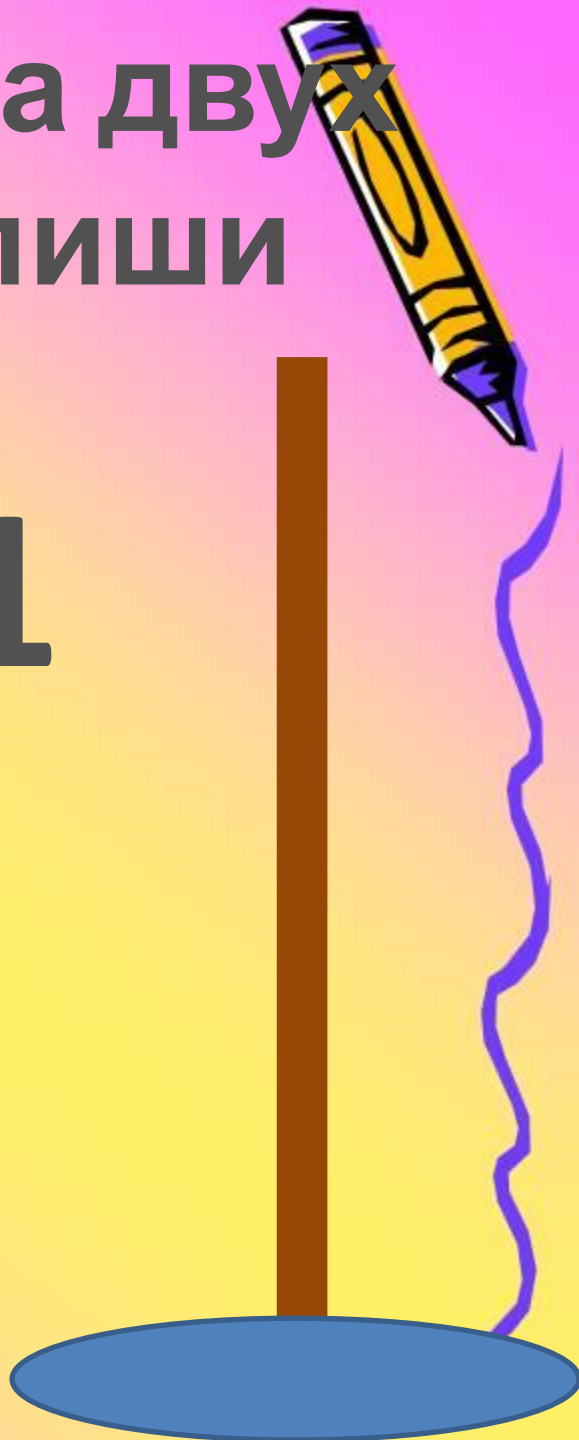

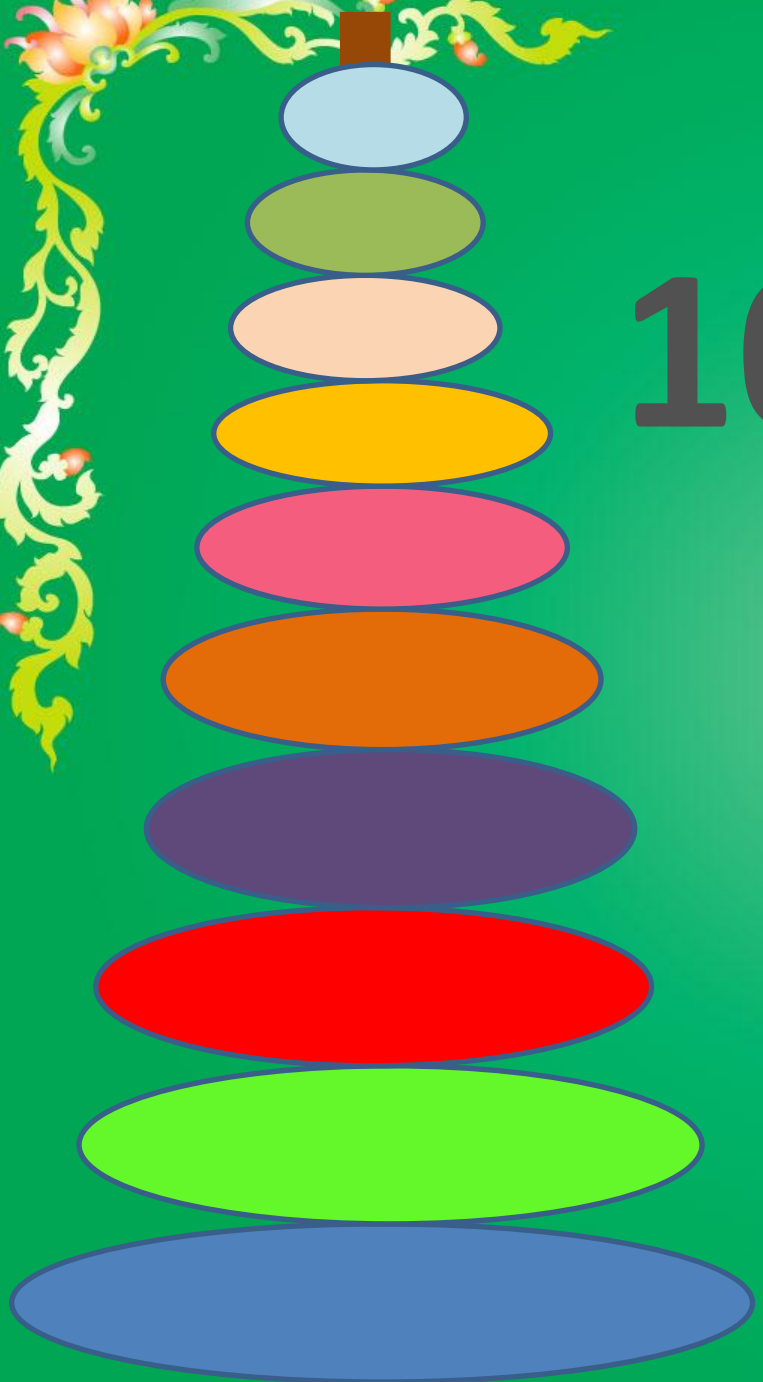

Сколько колечек на двух пирамидках? Запиши равенство.

10+1=11

10+3=13

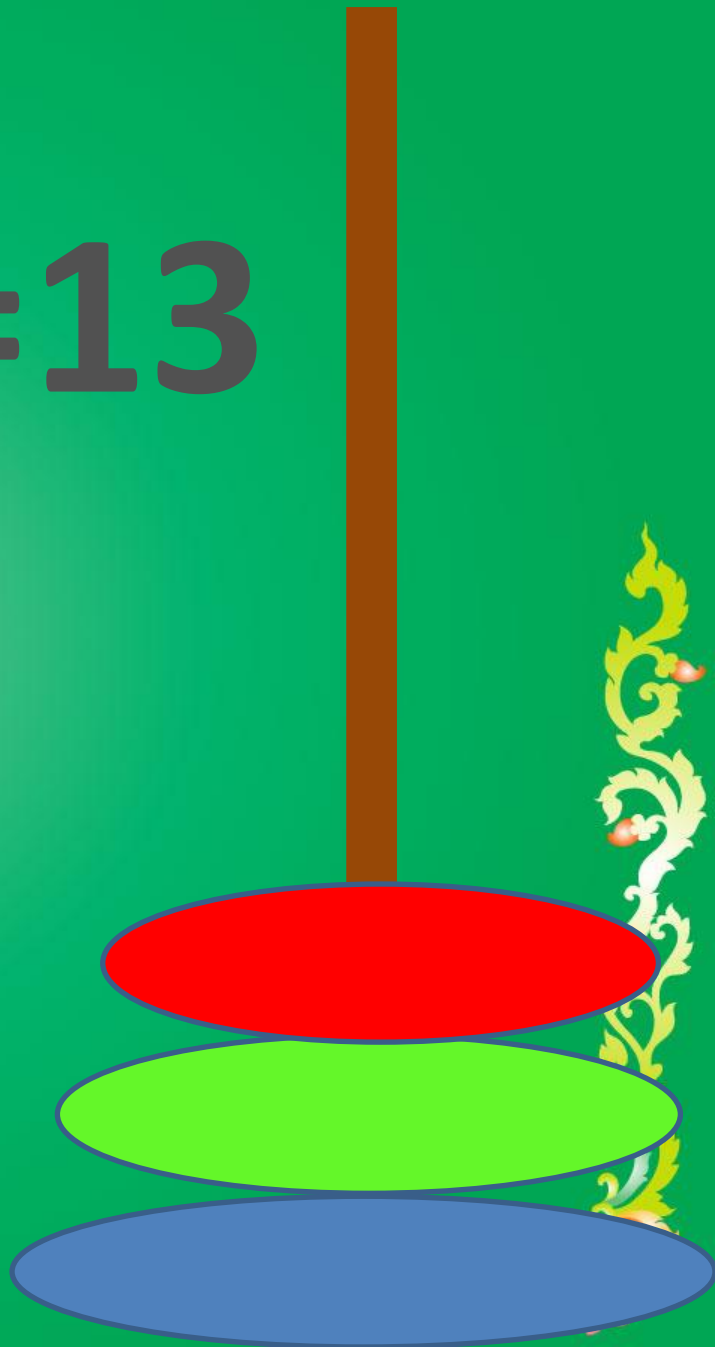

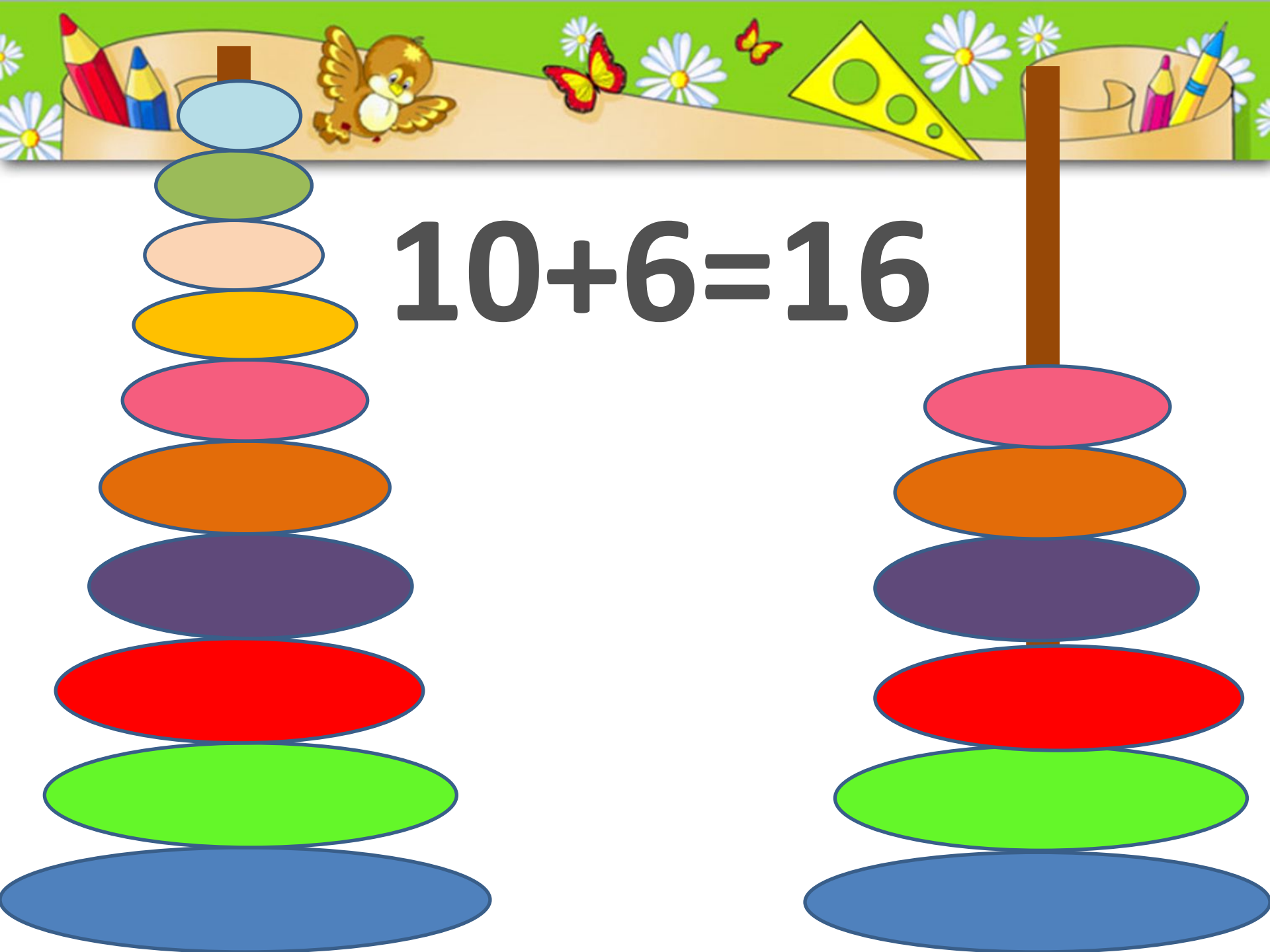
10+6=16

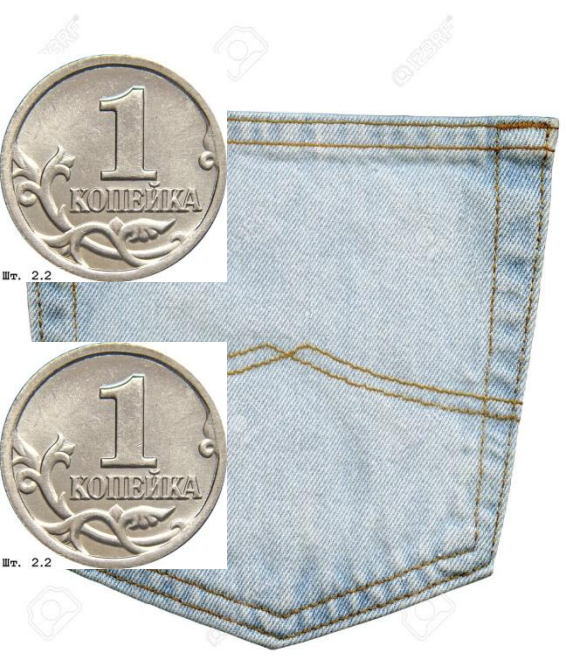

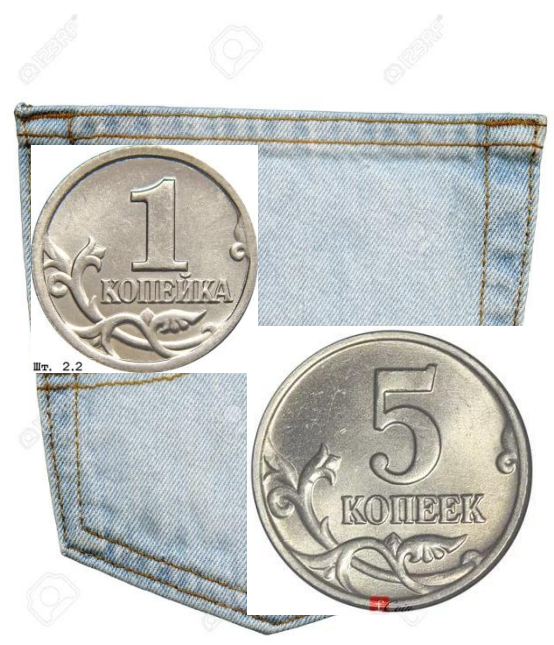

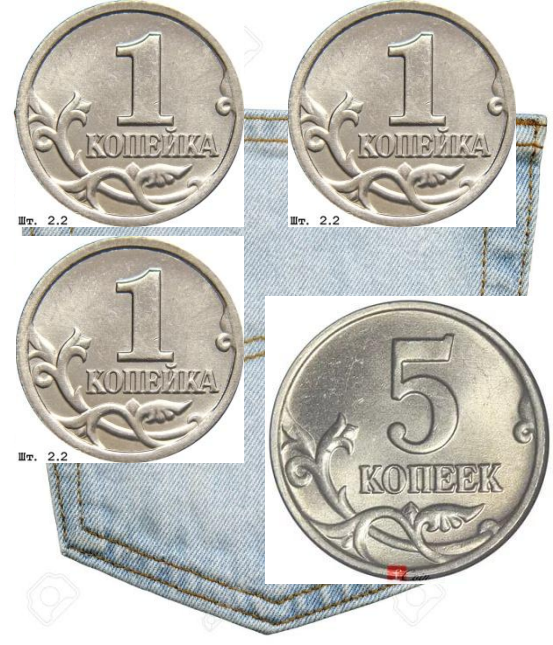

2+10=12

6..+10=16

8..+10=18

...

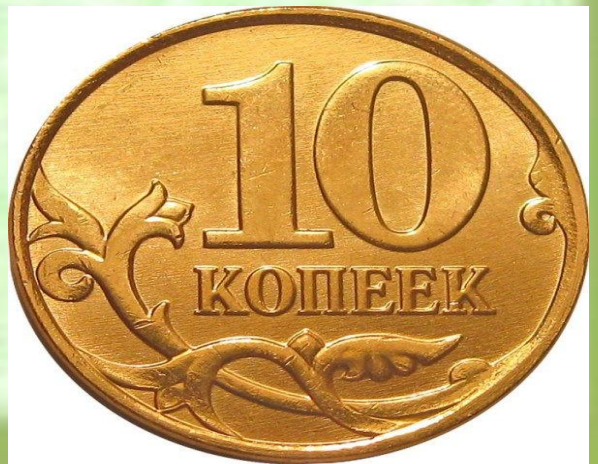

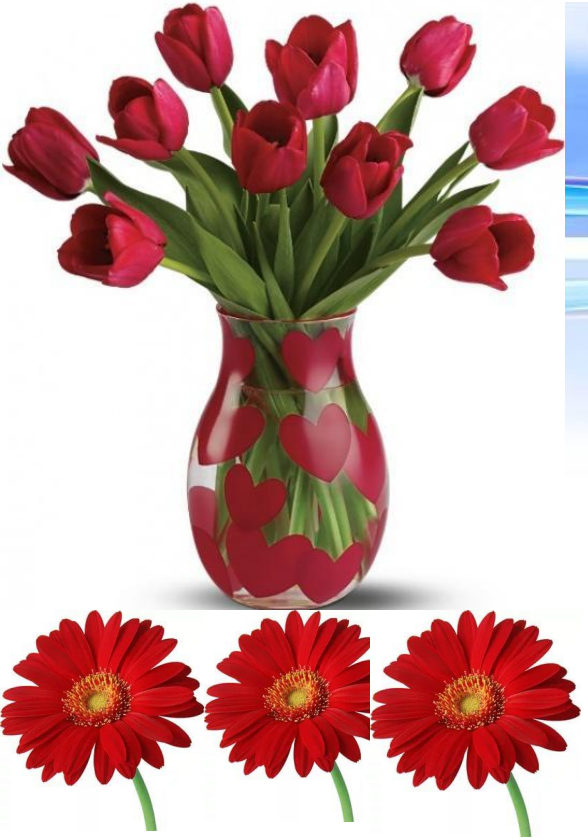

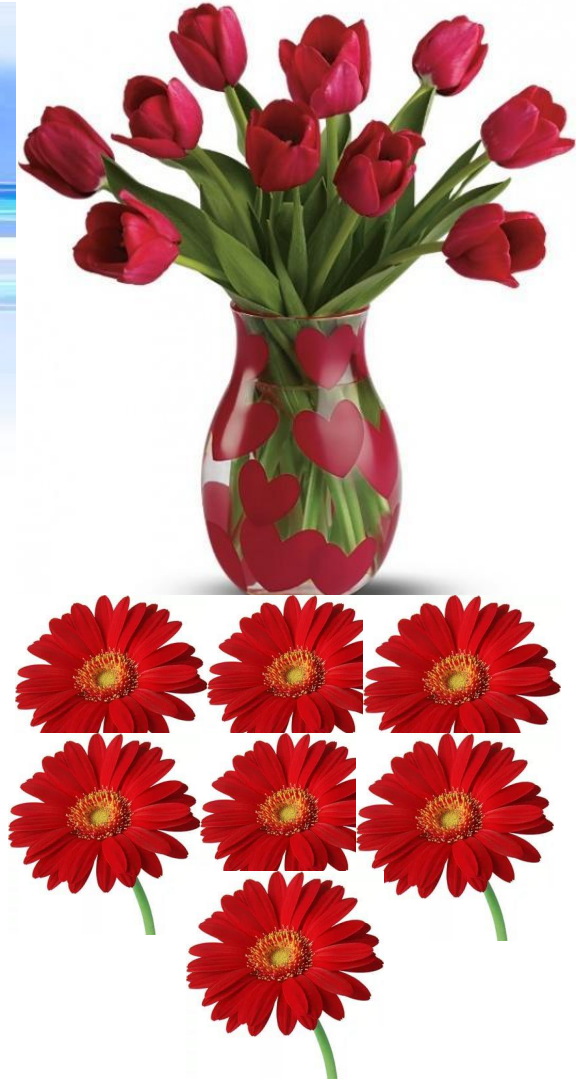

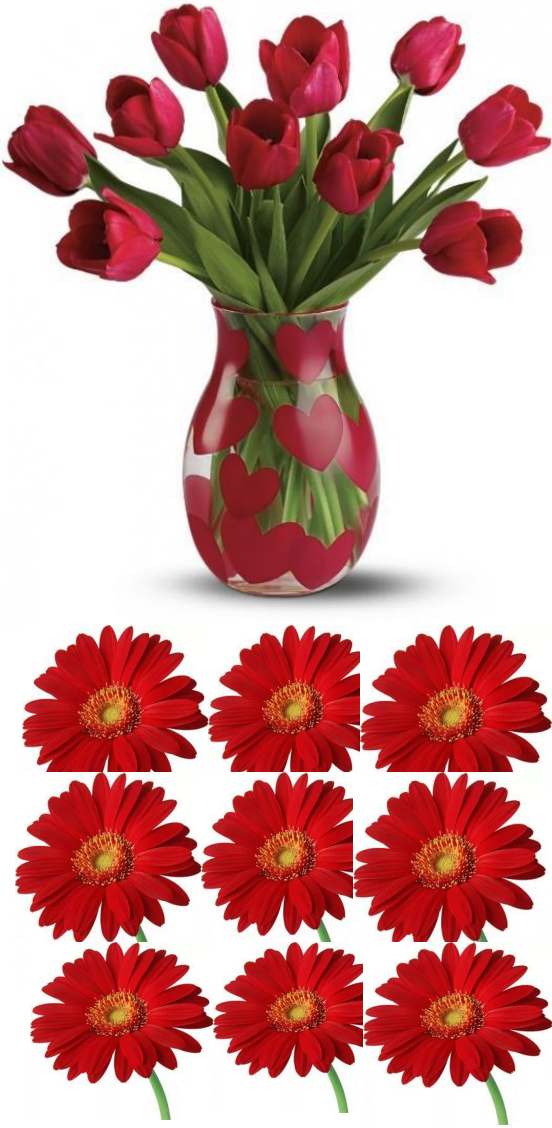

10+3=13

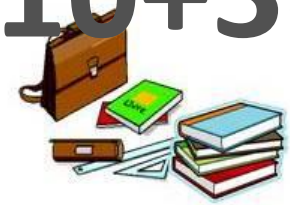

10+7=17

10+9=19

http://aida.ucoz.ru

Вставь пропущенное число.

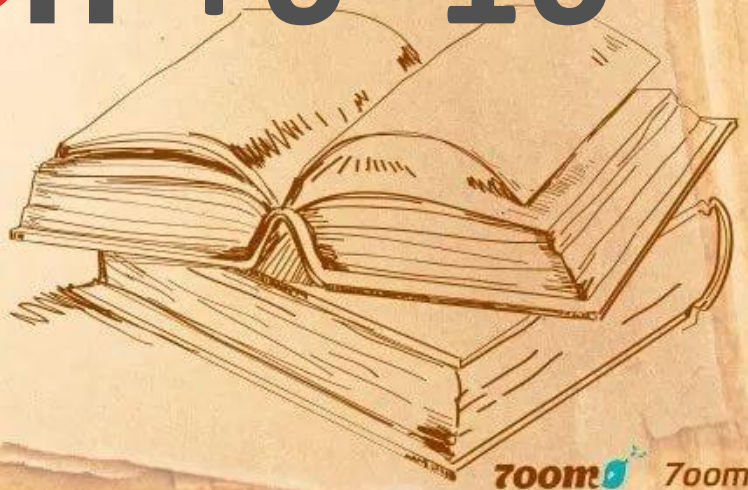

10+1=11

2+10=12

10+3=13

4+10=14

10+5=15

10+6=16

7oom 7oom.ru