ЗАДАЧИ НА УВЕЛИЧЕНИЕ (УМЕНЬШЕНИЕ) ЧИСЛА НА НЕСКОЛЬКО ЕДИНИЦ

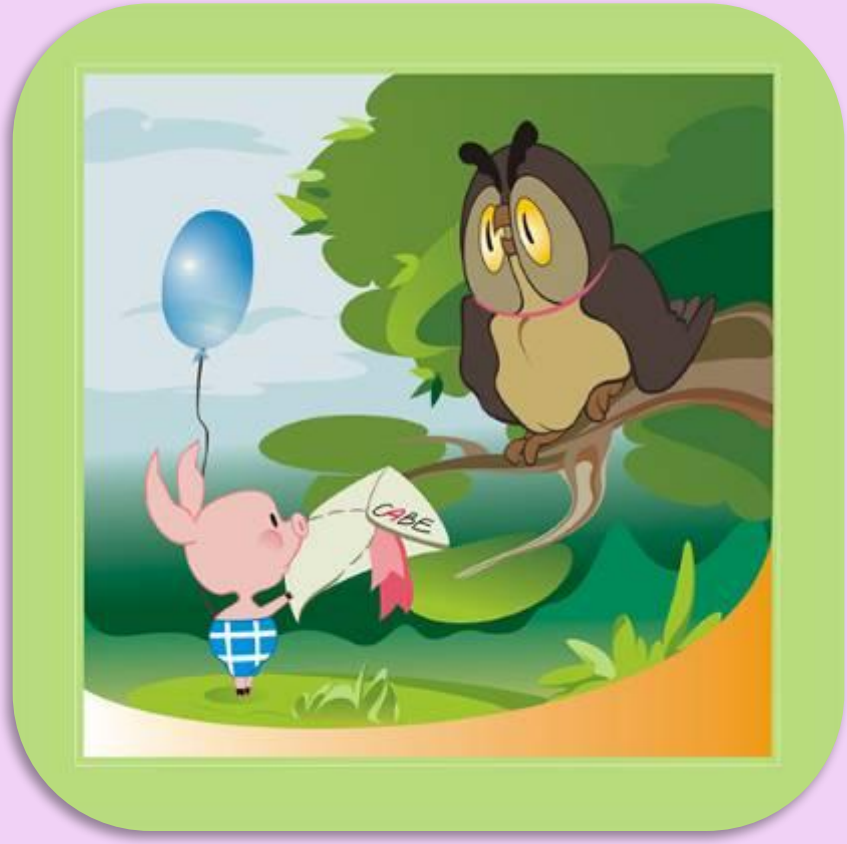

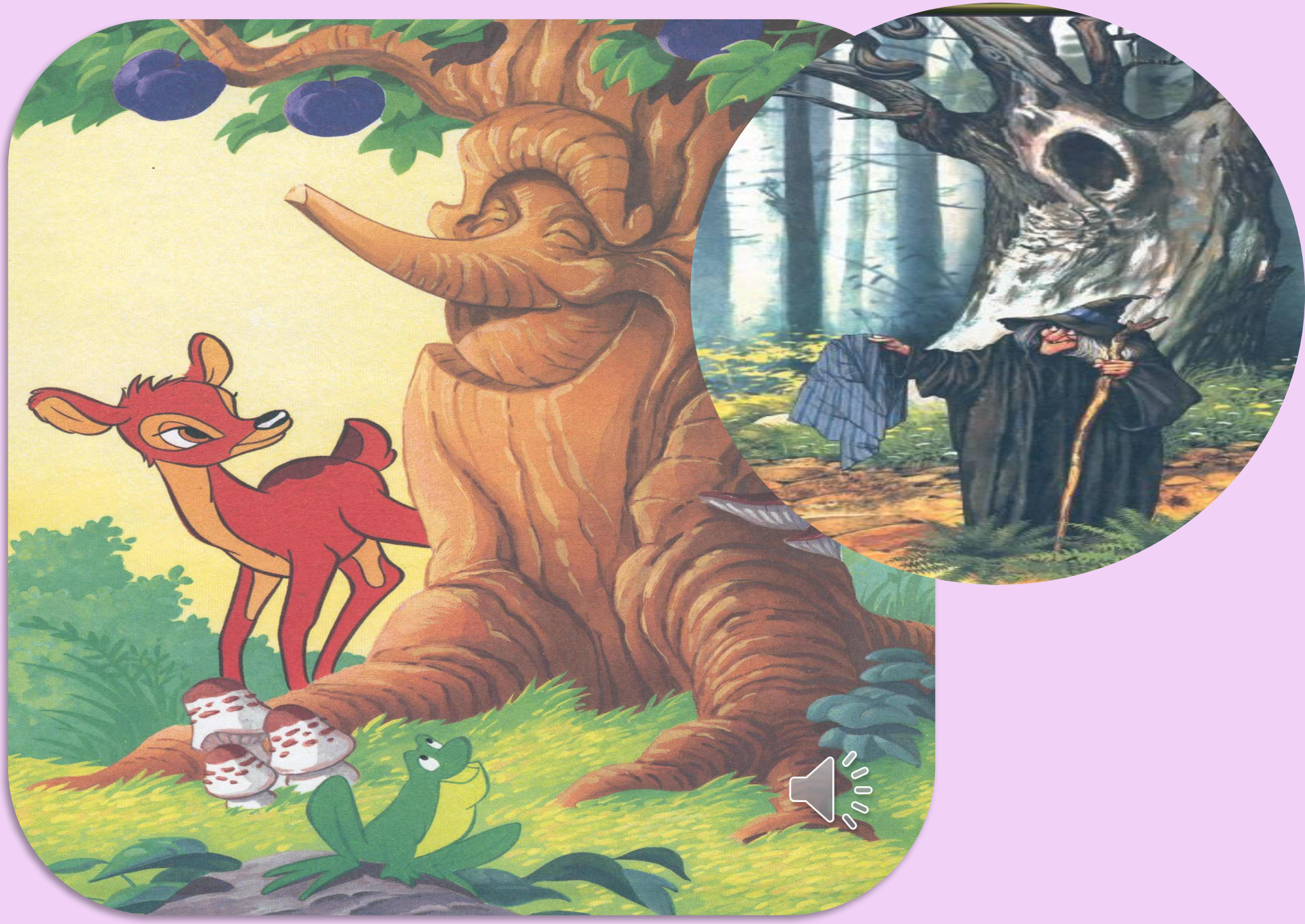

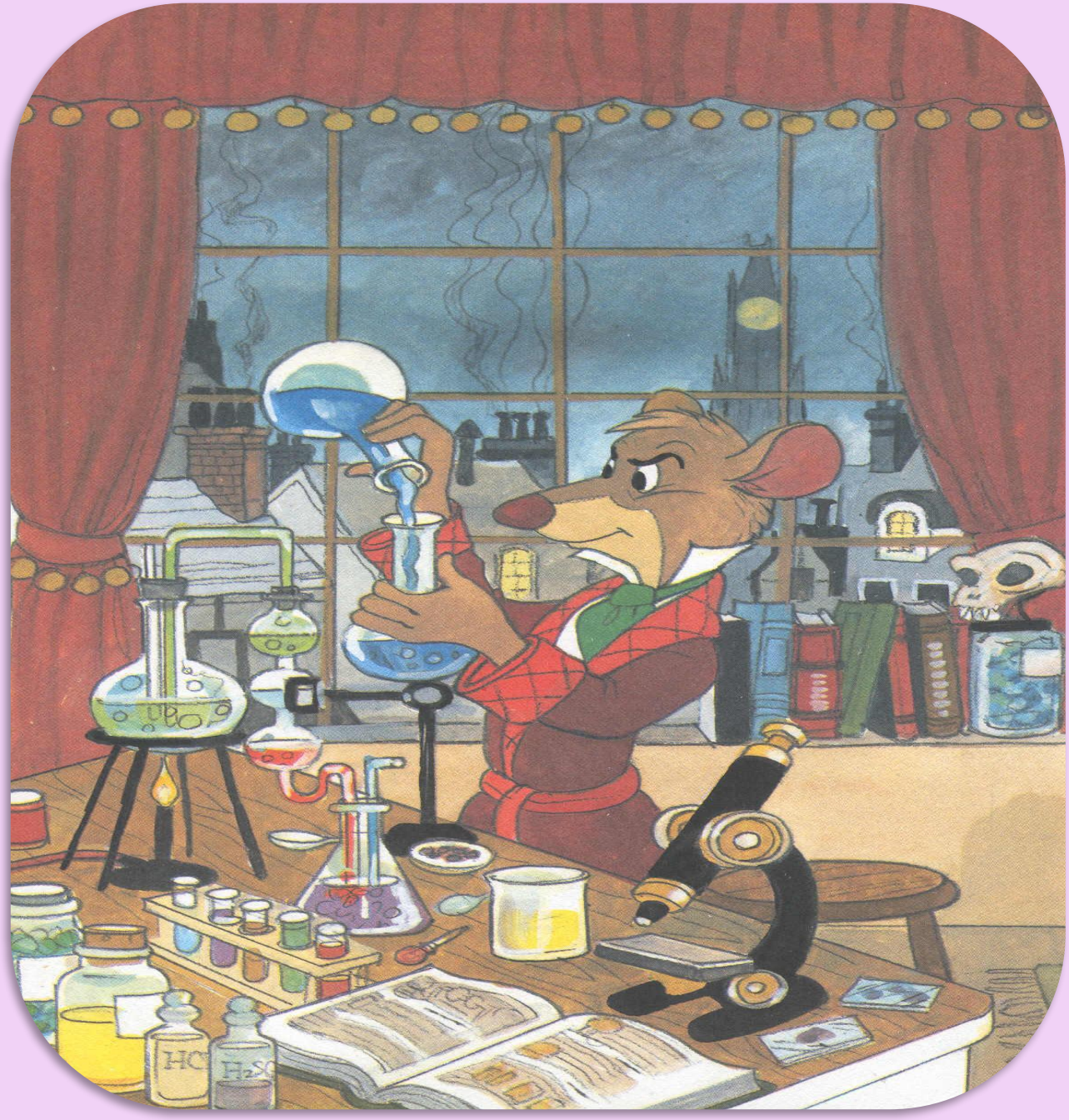

План действий:

1. Поход через волшебный лес.(Устный счёт.)
2. Встреча с друзьями (Актуализация знаний).
3. Совершаем самостоятельные шаги.(Подведение к теме урока)
4. Разрушение злых чар.(Решаем новые задачи.)
5. Знакомство с новым другом. (Закрепление изученного.)
6. Прощание с друзьями.(Итог и рефлексия.)

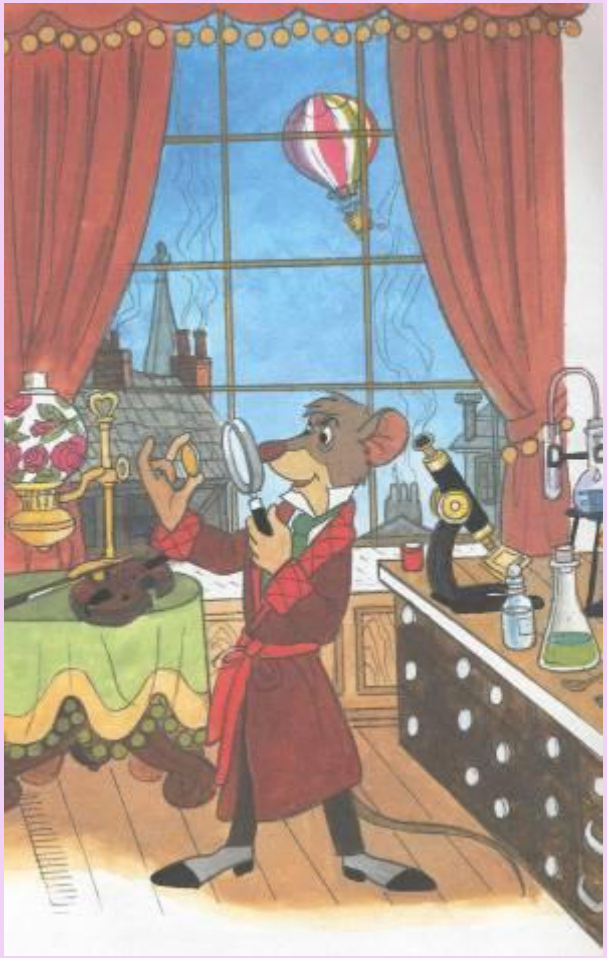

Ваш Большой Мыш

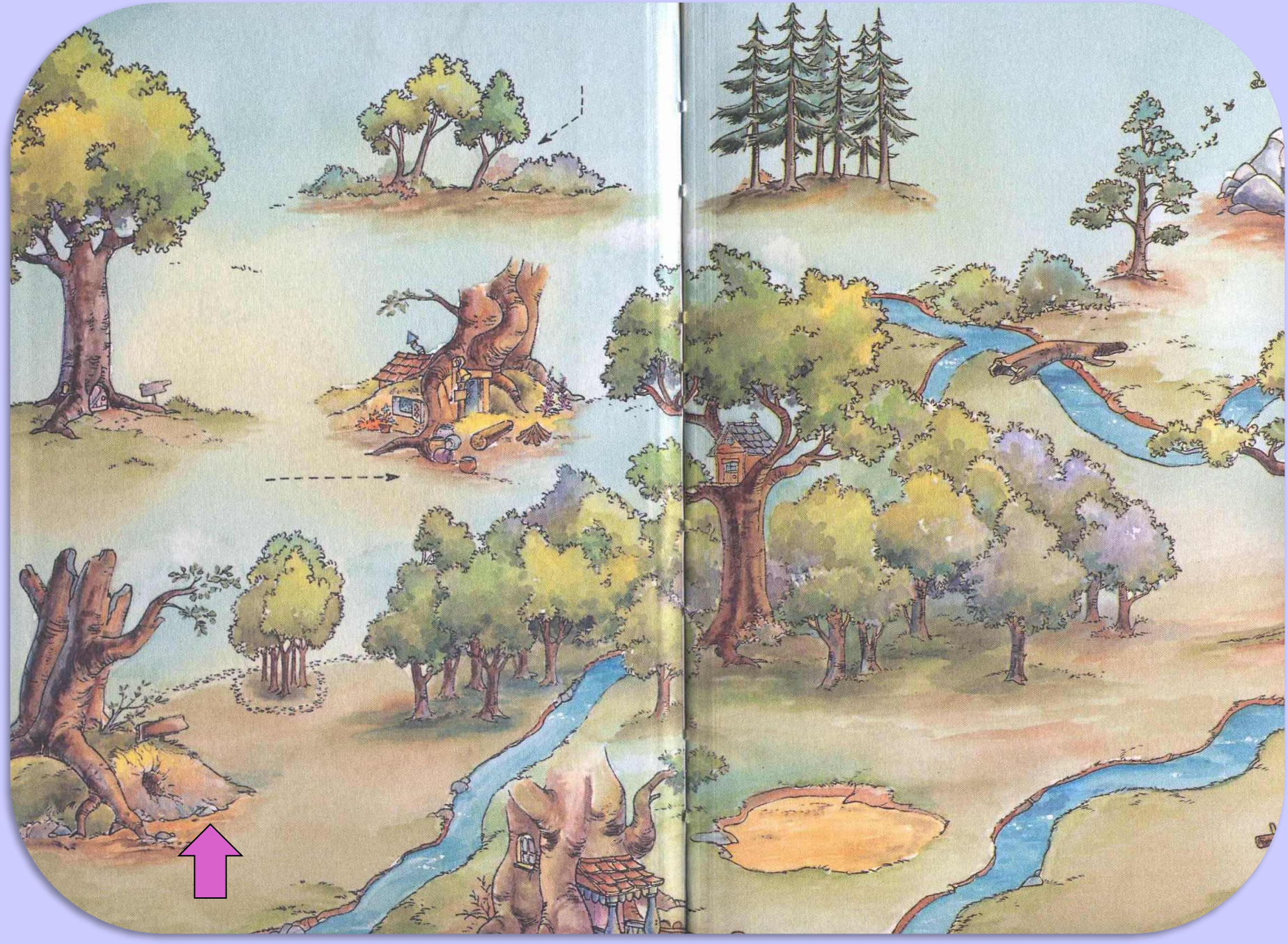

УСТНЫЙ СЧЁТ

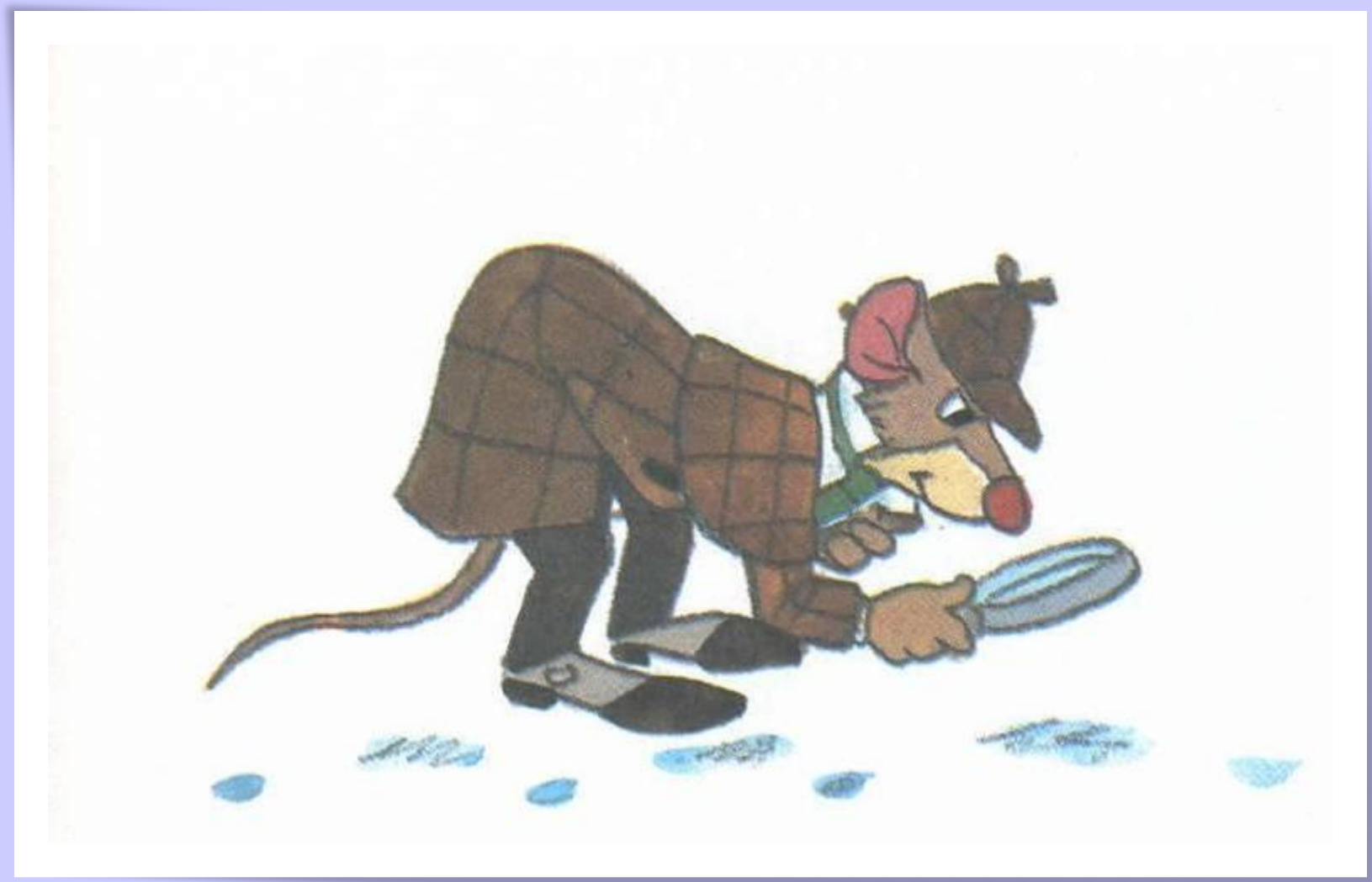

5	
3	…
…	4

3	
2	…
…	1

4	
2	…
…	3

2	
1	…

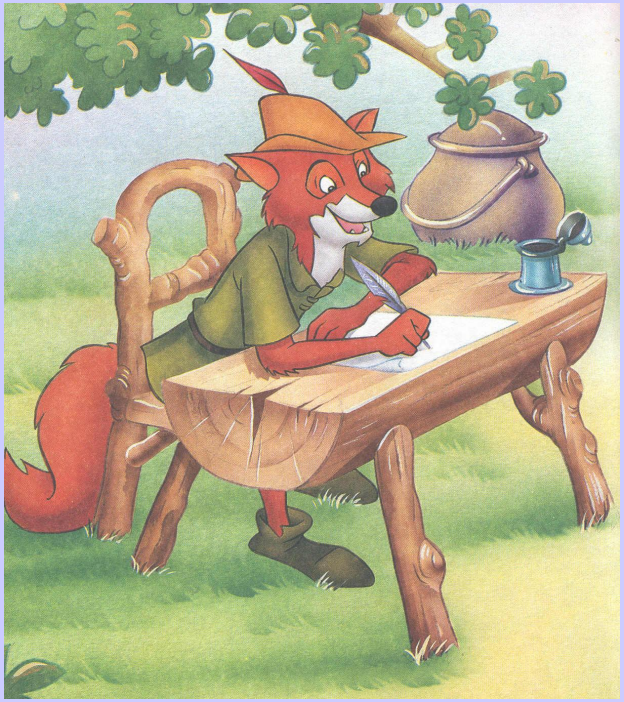

5	
3	**2**
…	4

3	
2	…
…	1

4	
2	…
…	3

2	
1	…

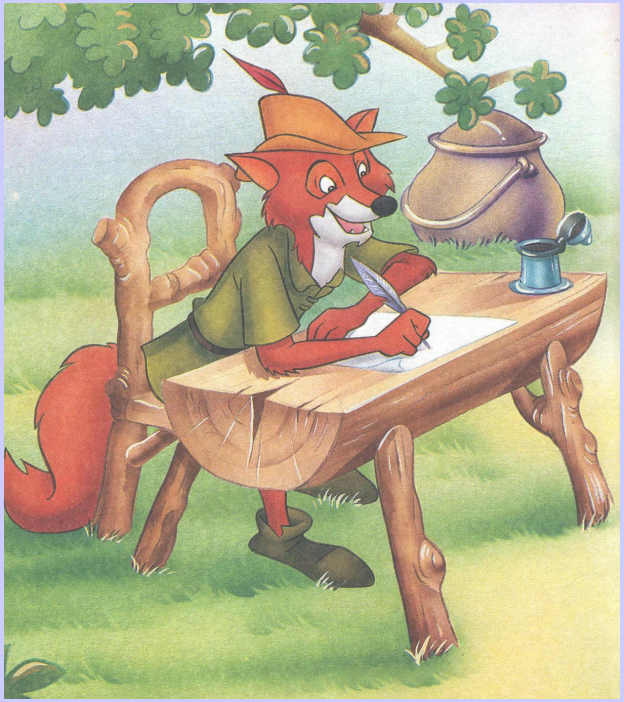

5	
3	**2**
1	4

3	
2	…
…	1

4	
2	…
…	3

2	
1	…

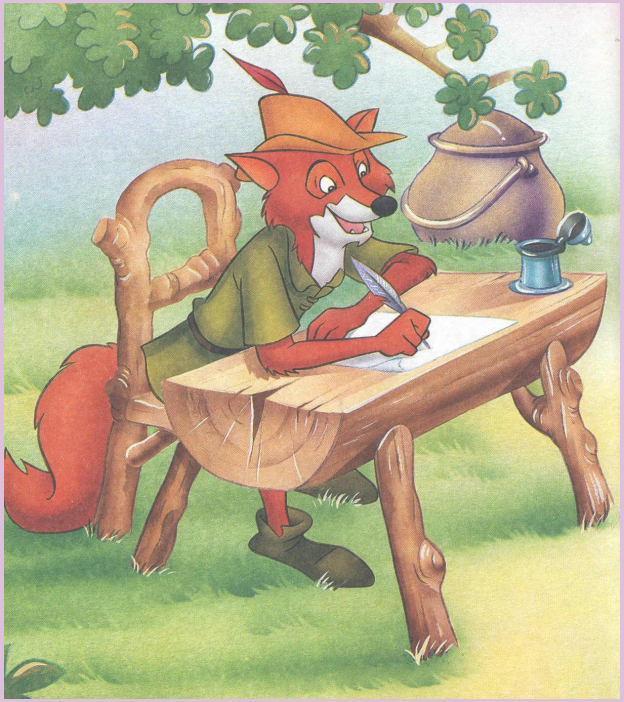

5	
3	**2**
1	4

3	
2	**1**
…	1

4	
2	…
…	3

2	
1	…

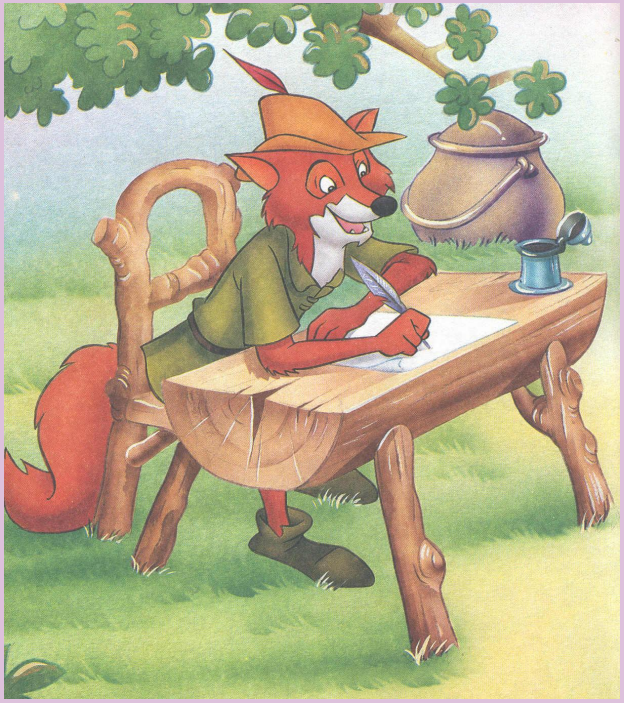

5	
3	**2**
1	4

3	
2	1
2	1

4	
2	…
…	3

2	
1	…

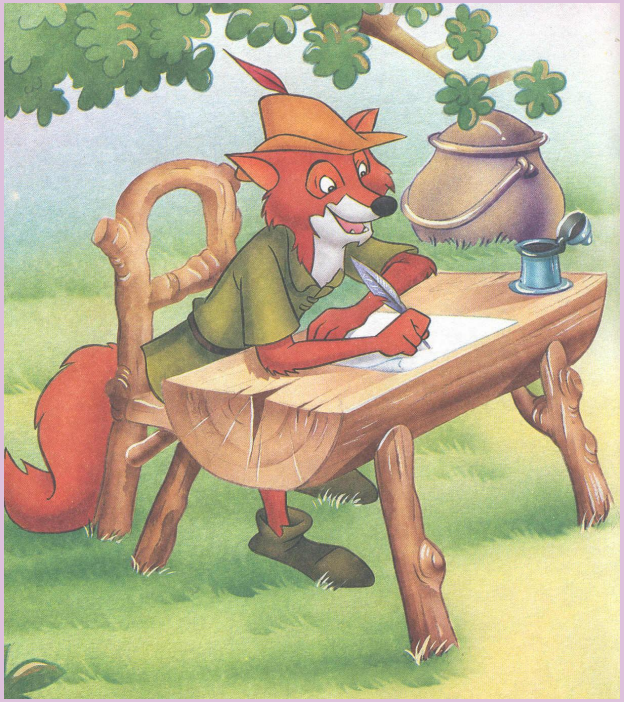

5	
3	**2**
1	4

3	
2	1
2	1

4	
2	**2**
…	3

2	
1	…

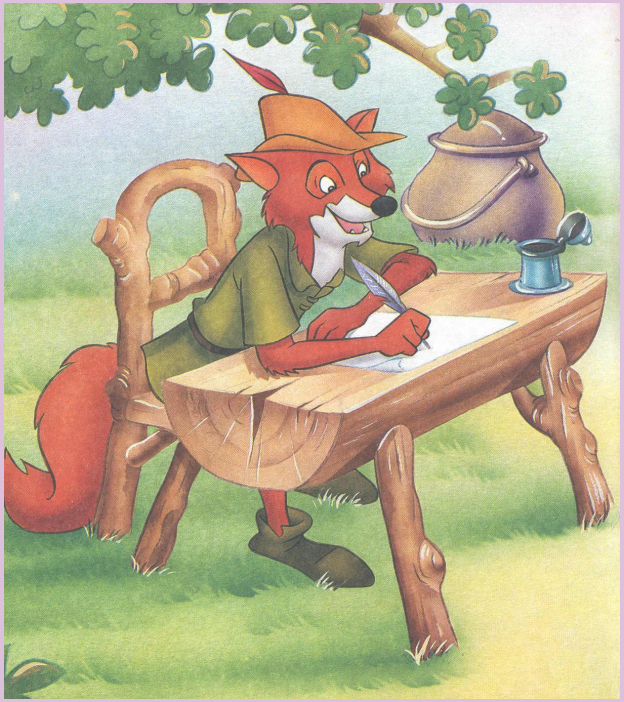

5	
3	**2**
1	4

3	
2	1
2	1

4	
2	**2**
1	3

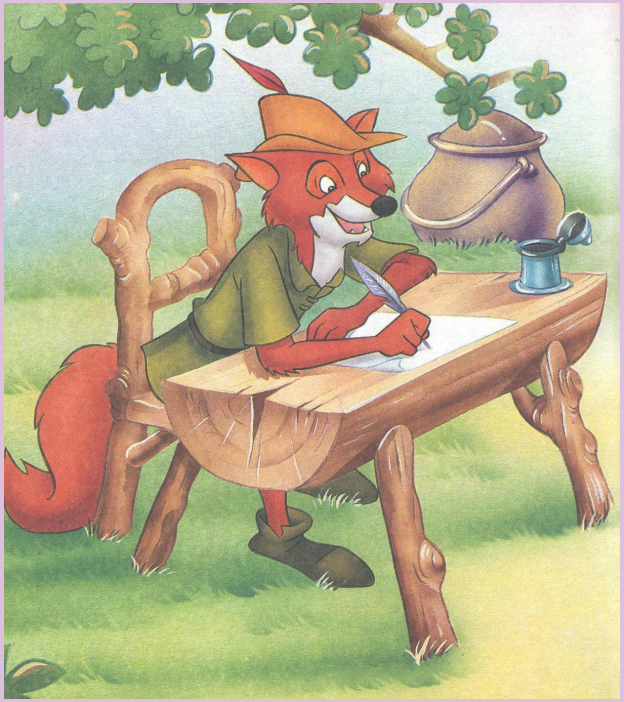

2	
1	…

5	
3	**2**
1	4

3	
2	1
2	1

4	
2	**2**
1	3

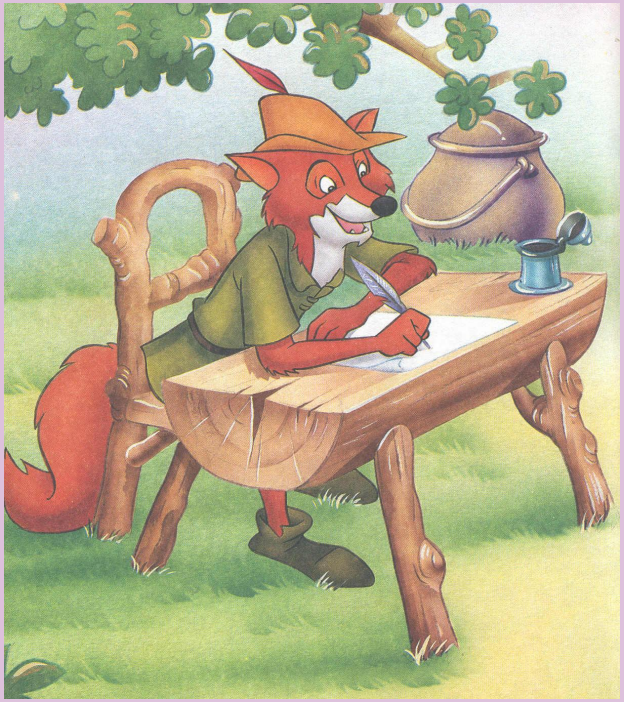

2	
1	**1**

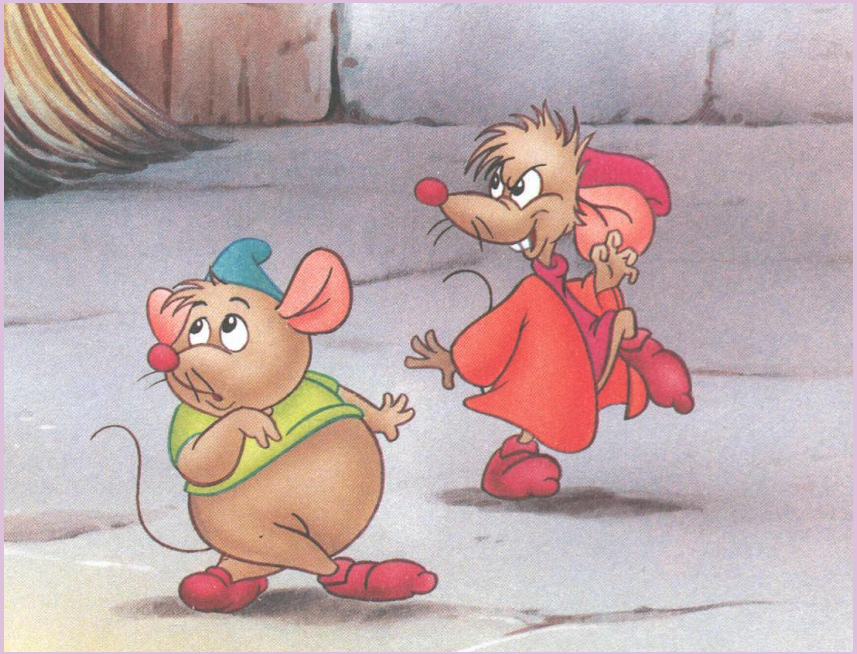

6 + 2 = ...	10 – 2 = …
8 + 2 = …	5 + 3 = …
7 – 2 = …	3 + 2 = …

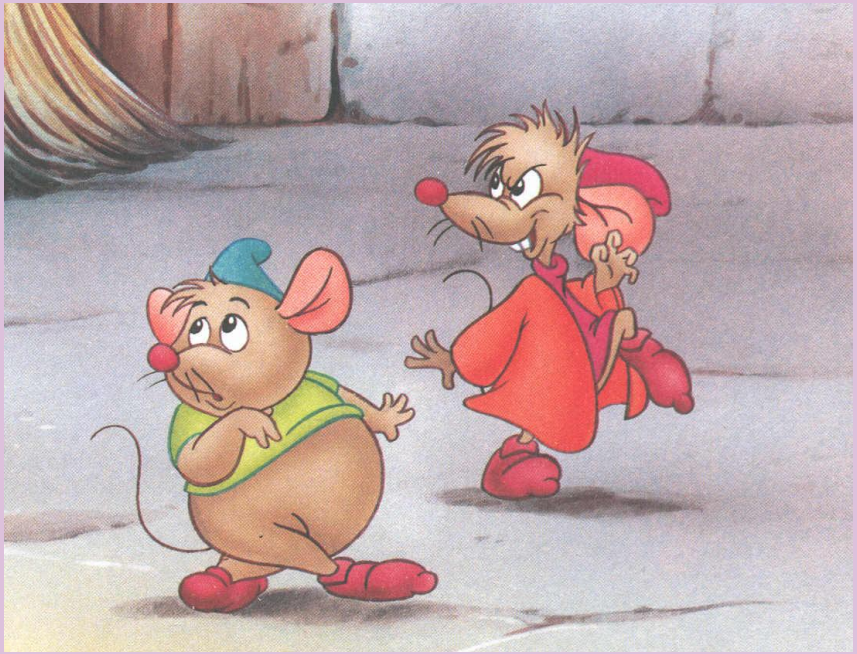

6 + 2 = 8	10 – 2 = …
8 + 2 = …	5 + 3 = …
7 – 2 = …	3 + 2 = …

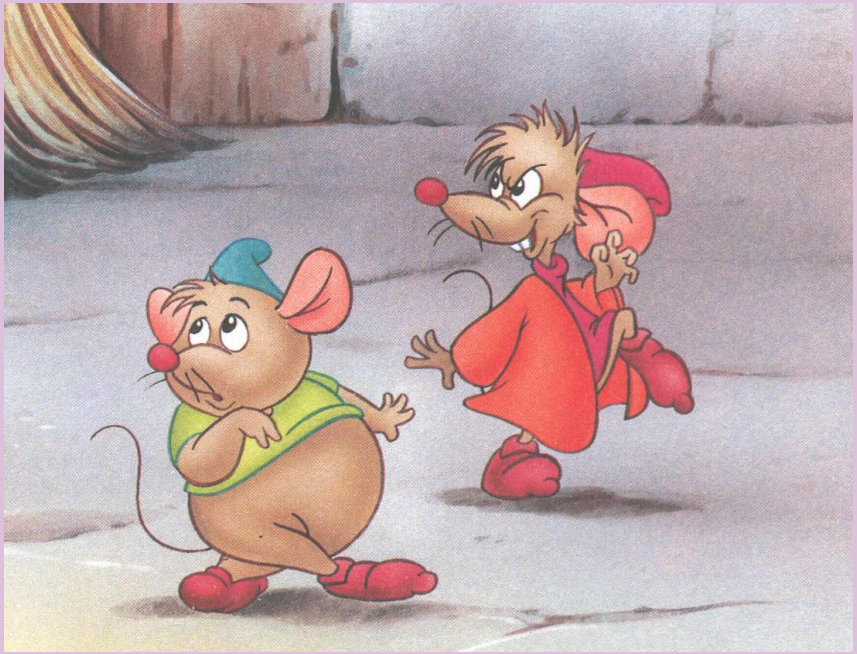

6 + 2 = 8	10 – 2 = …
8 + 2 = 10	5 + 3 = …
7 – 2 = …	3 + 2 = …

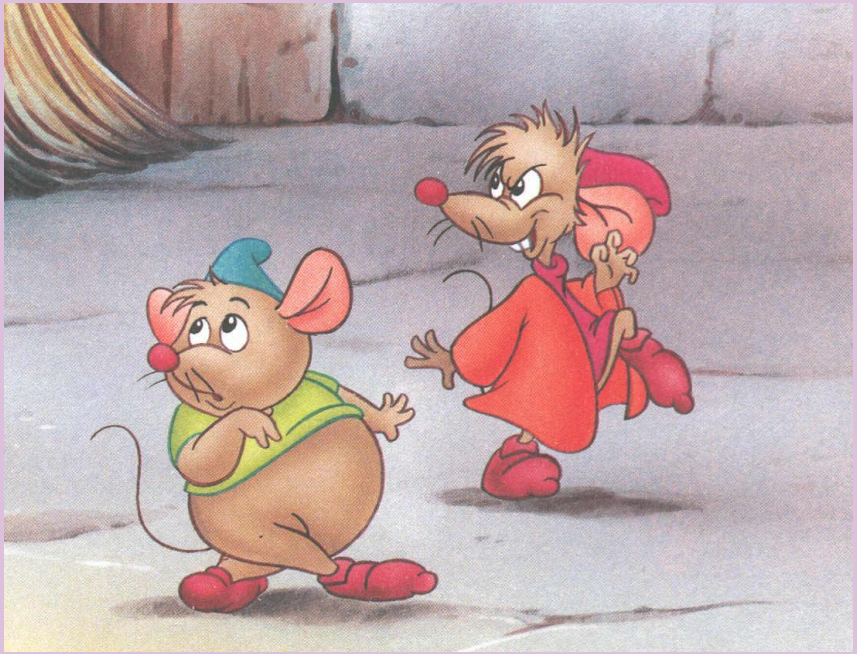

$6 + 2 = 8$	$10 - 2 = \ldots$
$8 + 2 = 10$	$5 + 3 = \ldots$
$7 - 2 = 5$	$3 + 2 = \ldots$

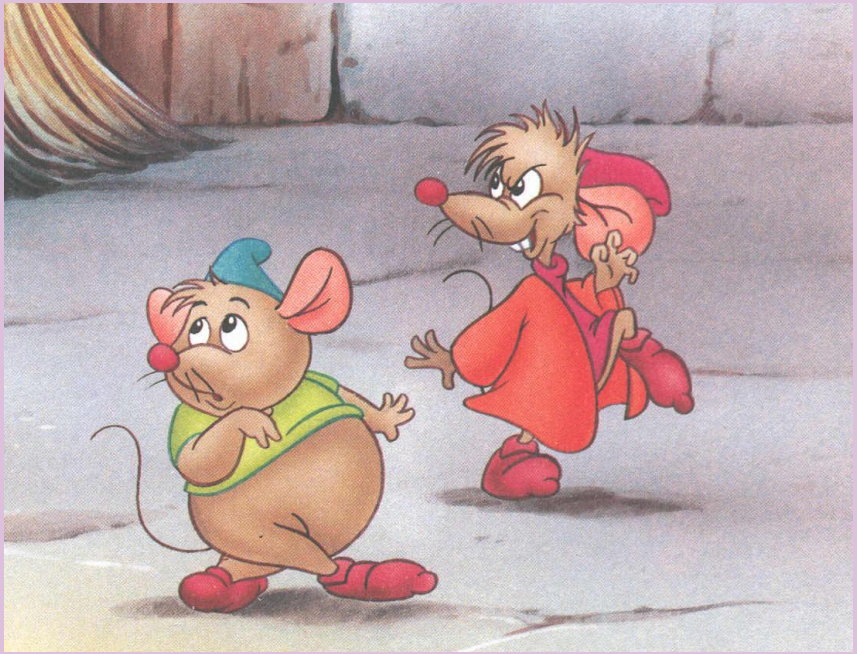

$6 + 2 = 8$	$10 - 2 = 8$
$8 + 2 = 10$	$5 + 3 = \ldots$
$7 - 2 = 5$	$3 + 2 = \ldots$

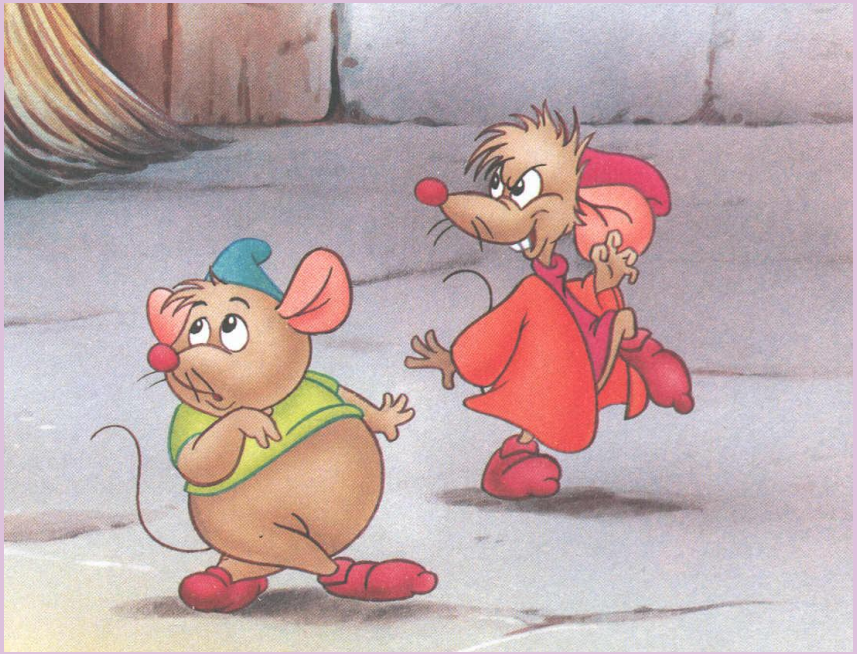

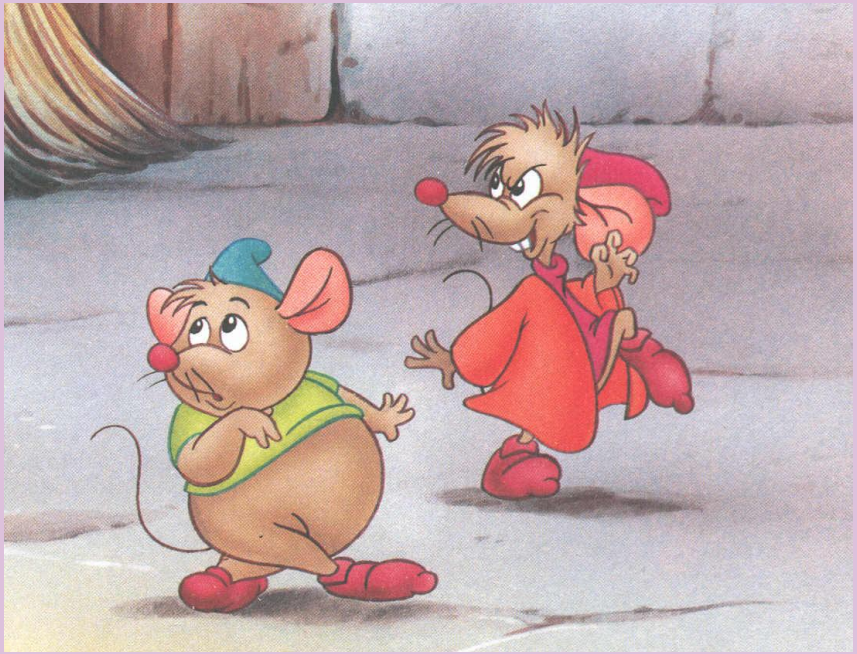

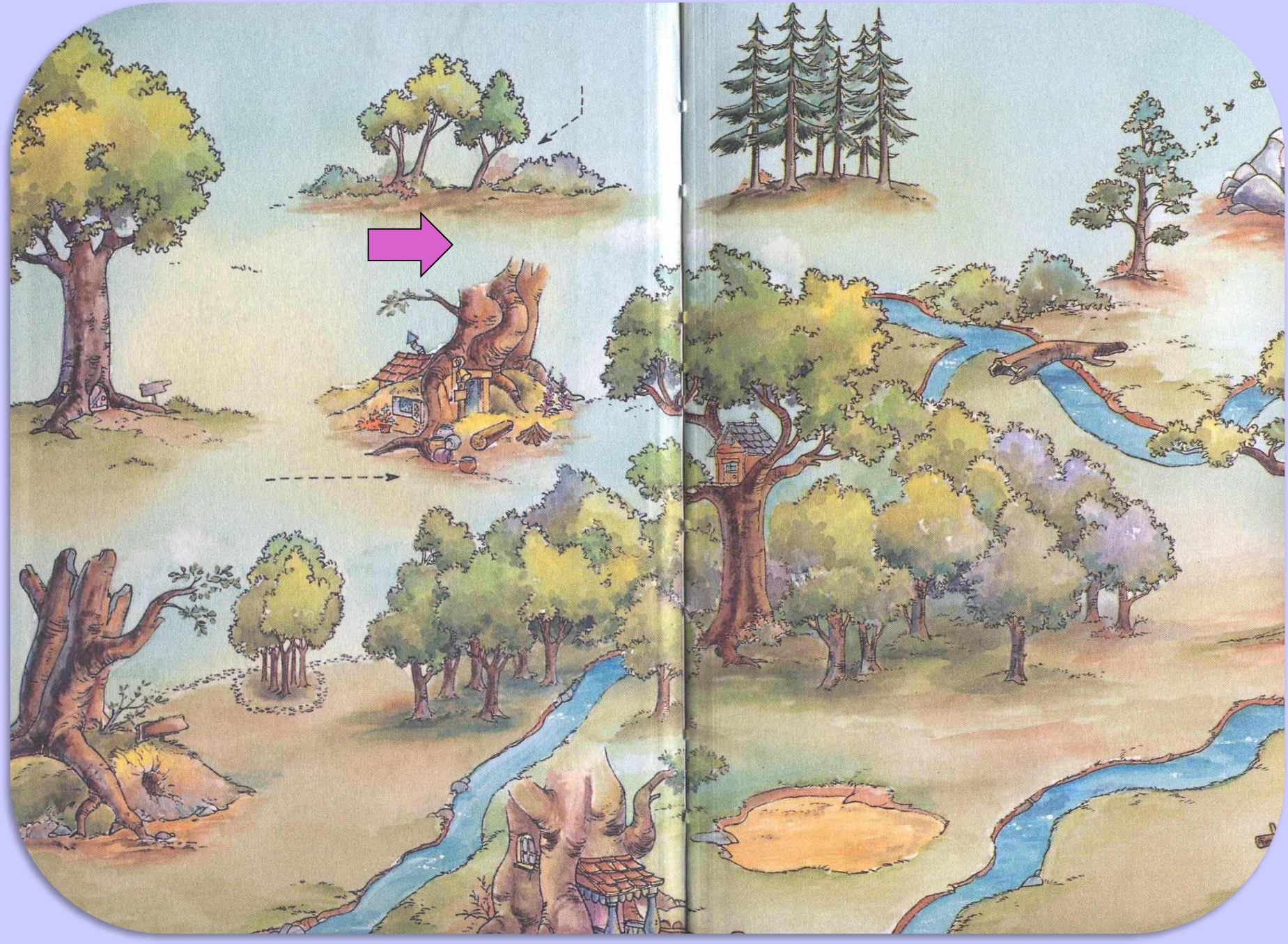

$6 + 2 = 8$	$10 - 2 = 8$
$8 + 2 = 10$	$5 + 3 = 8$
$7 - 2 = 5$	$3 + 2 = \ldots$

6 + 2 = 8	10 – 2 = 8
8 + 2 = 10	5 + 3 = 8
7 – 2 = 5	3 + 2 = 5

АКТУАЛИЗАЦИЯ ЗНАНИЙ

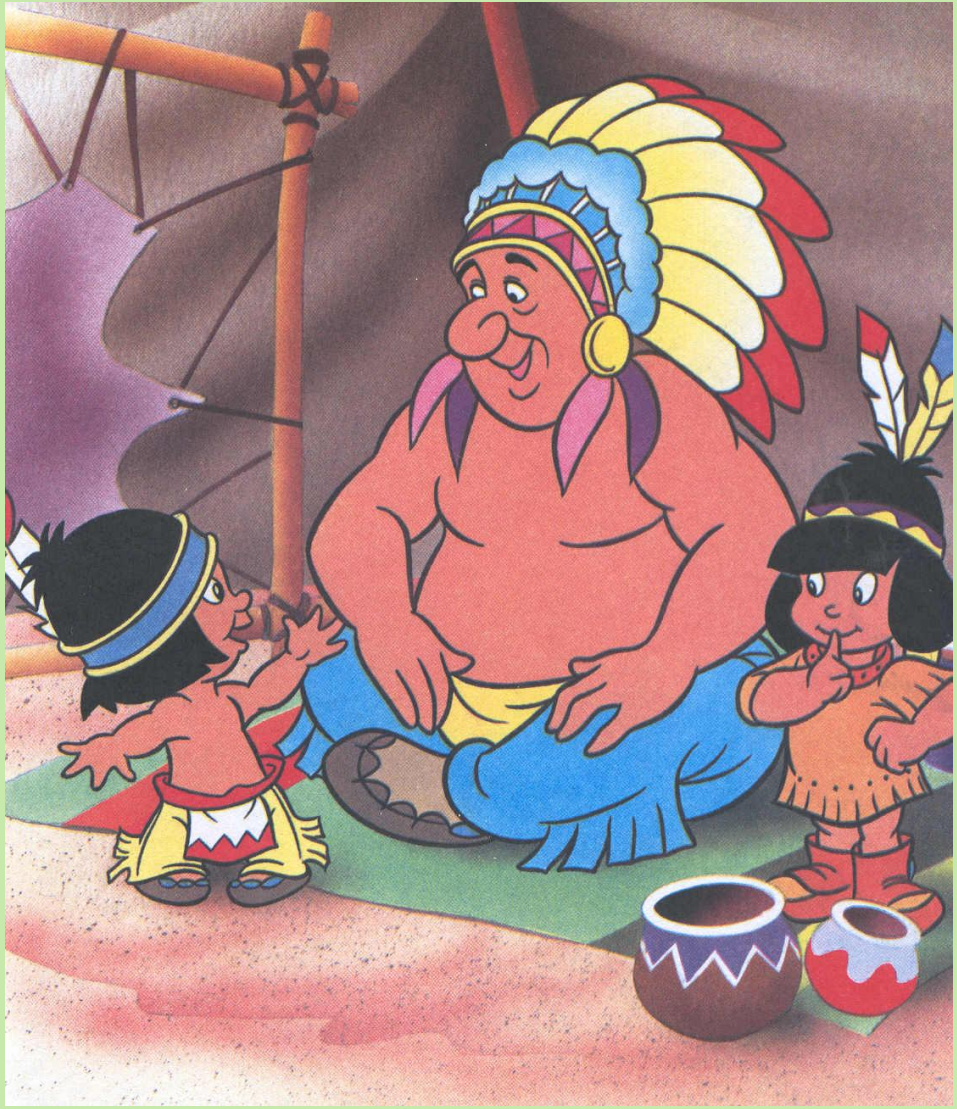

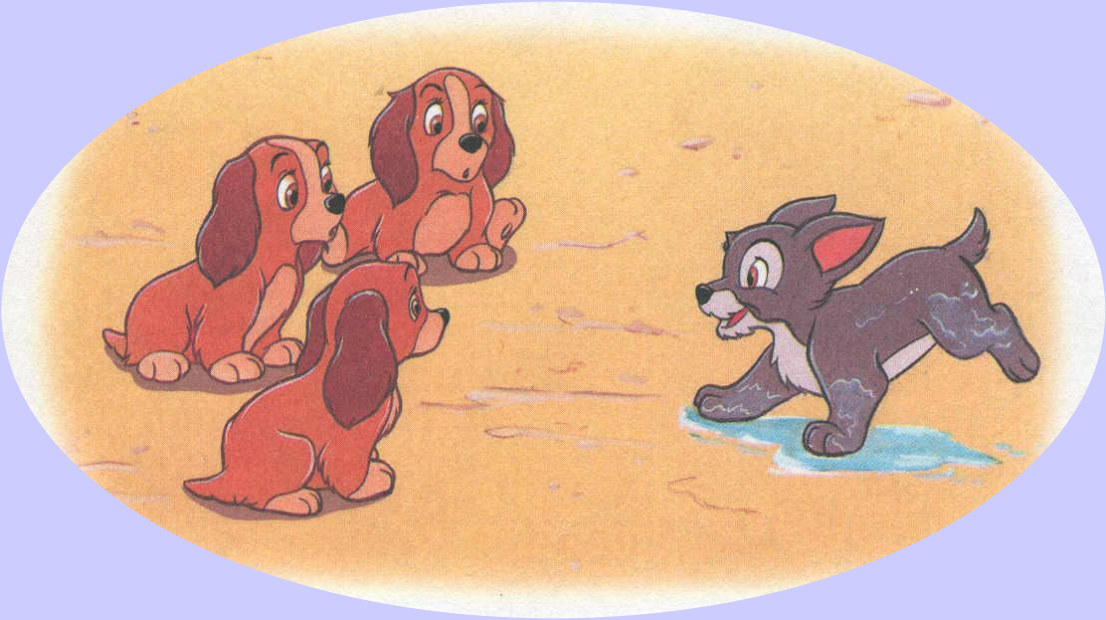

На картинке 3 рыжих щенка
и 1 серый щенок.

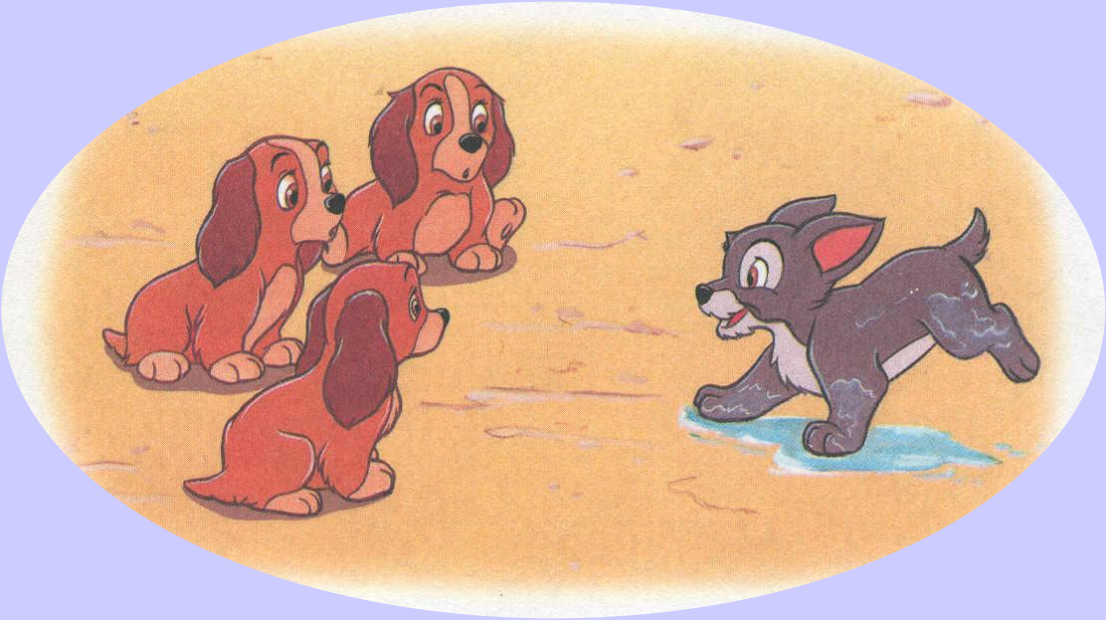

На картинке 3 рыжих щенков и 1 серый щенок. Сколько щенков на картинке?

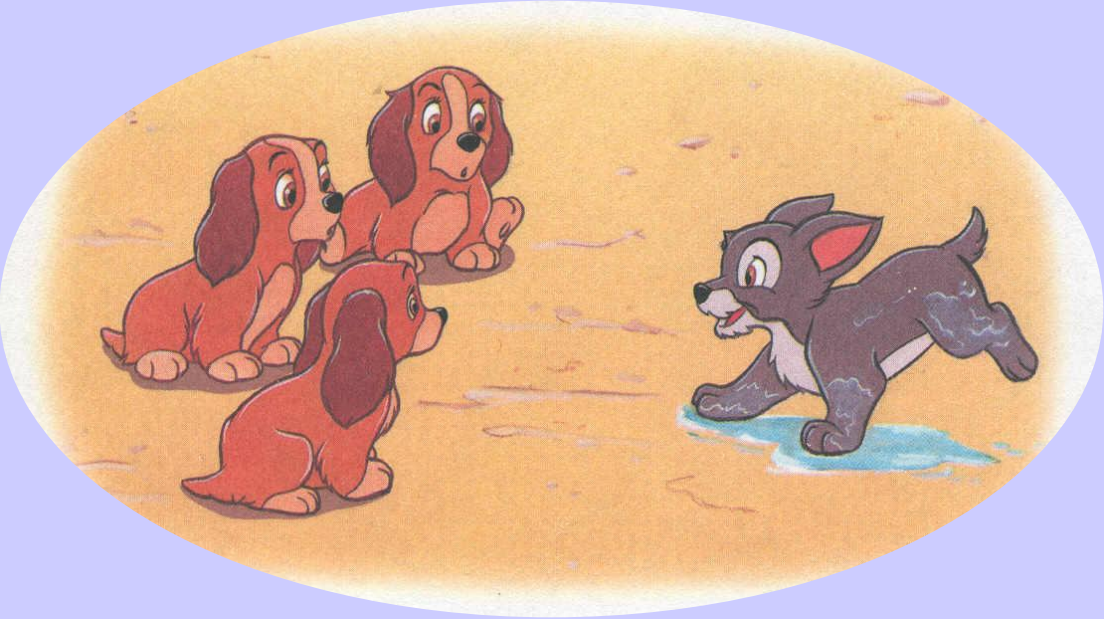

На картинке 3 рыжих щенков и 1 серый щенок. Сколько щенков на картинке?

Решение:

3 + 1 = 4 (щ.)

На картинке 3 рыжих щенков и 1 серый щенок. Сколько щенков на картинке?

Решение:

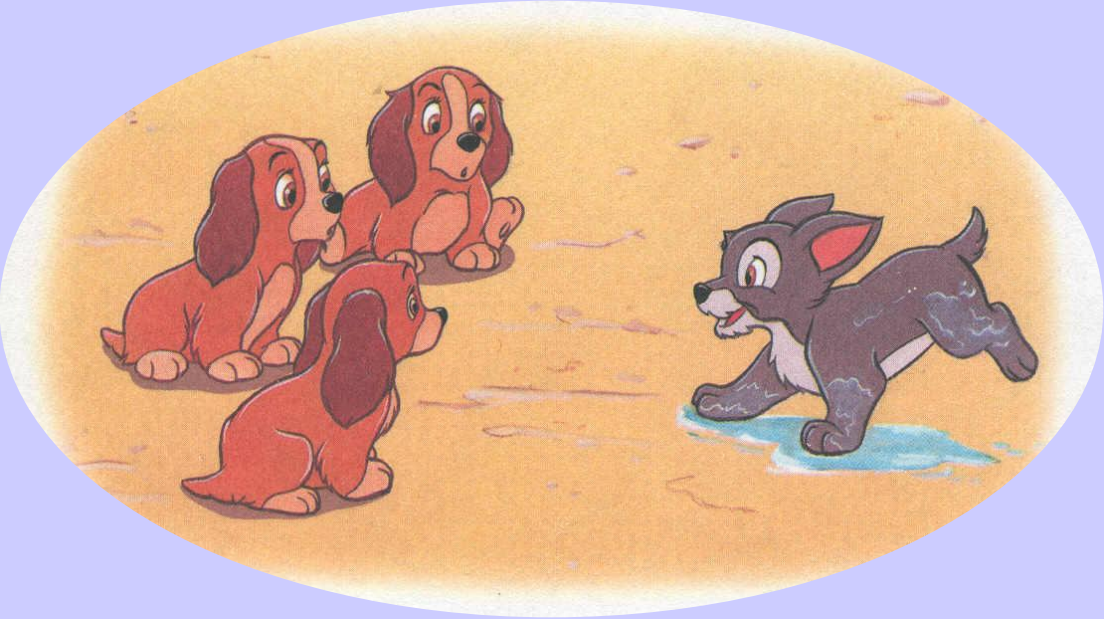

3 + 1 = 4 (щ.)

Ответ: 4 щ.

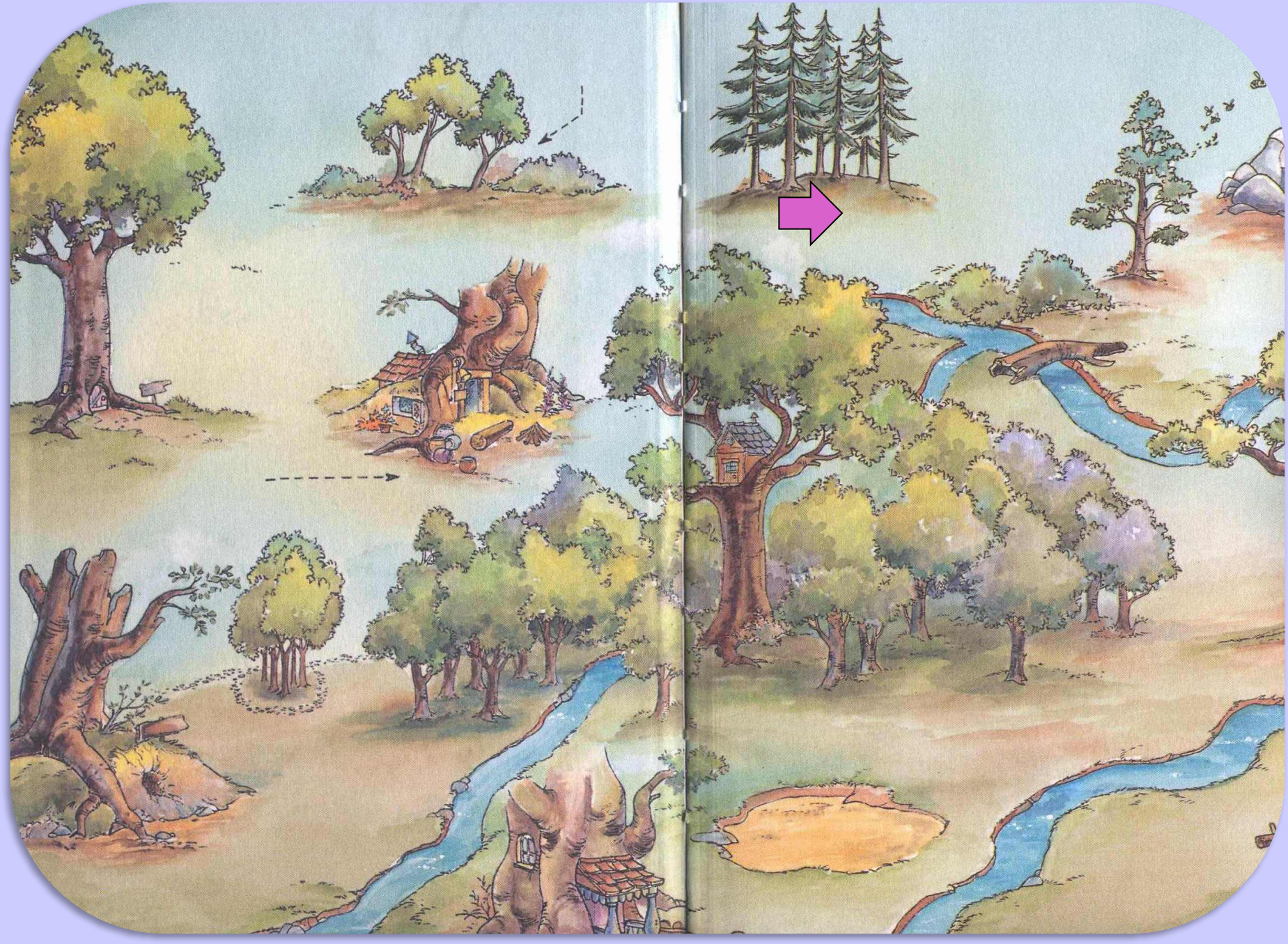

- **Увеличь 6 на 1**
- **Уменьши 7 на 2**
- **Увеличь 8 на 1**
- **Уменьши 9 на 2**
- **Увеличь 3 на 2**

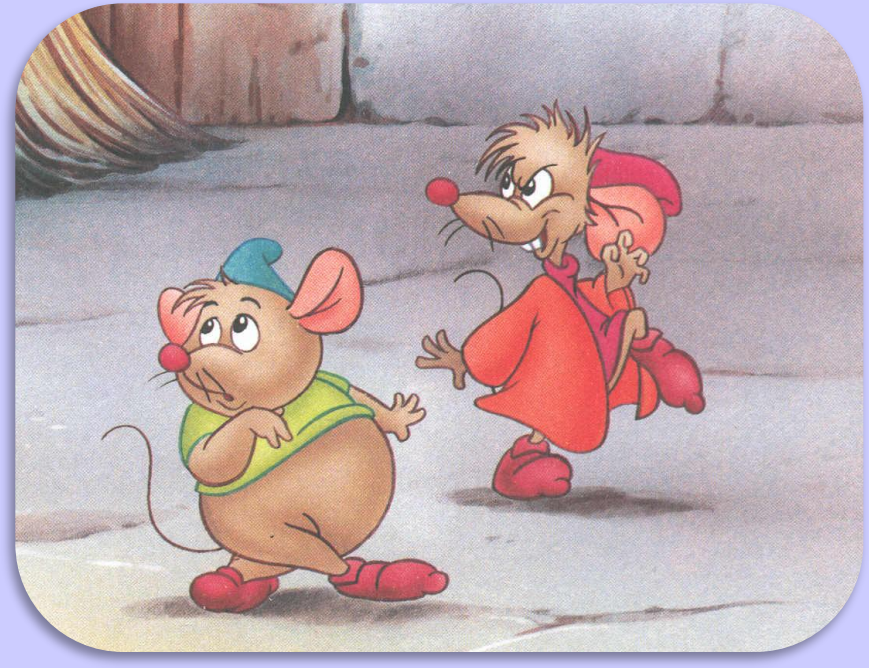

7 5 9 7 5

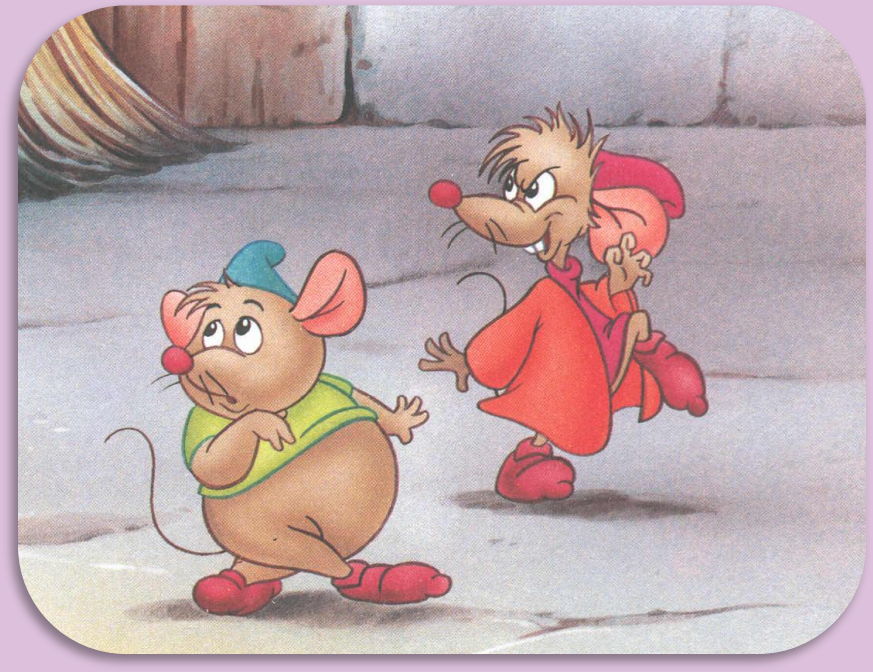

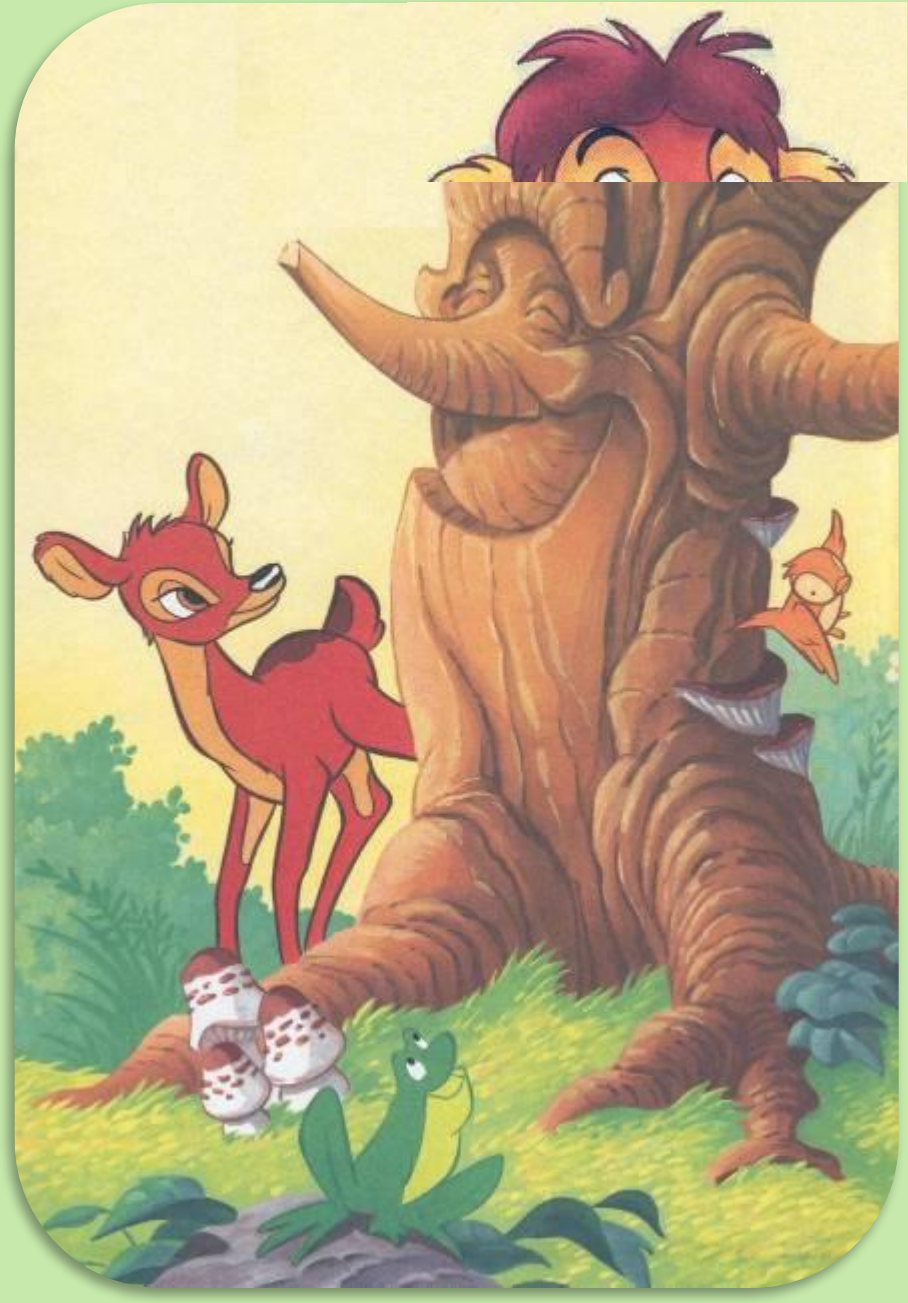

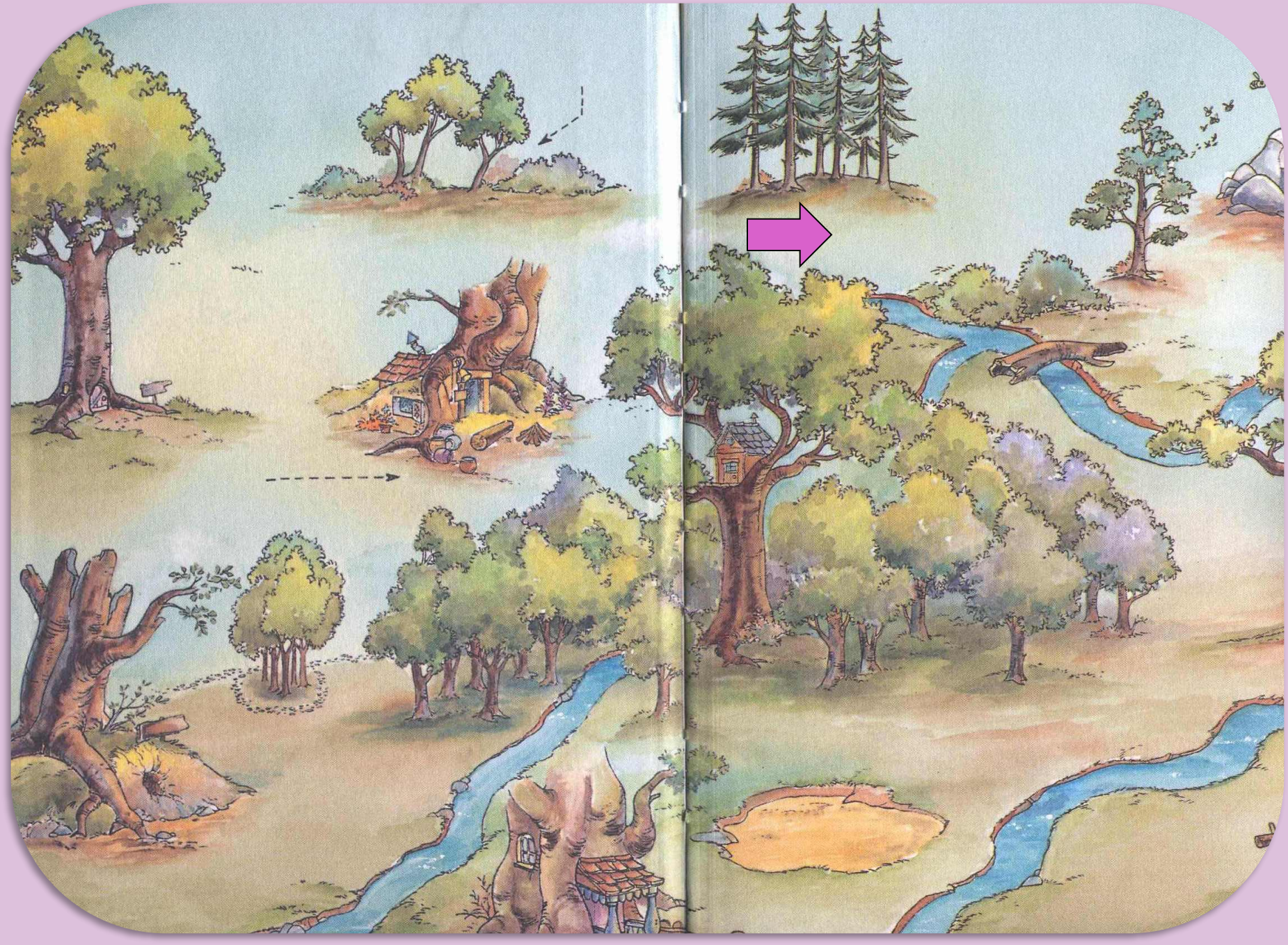

РЕШЕНИЕ НОВЫХ ЗАДАЧ

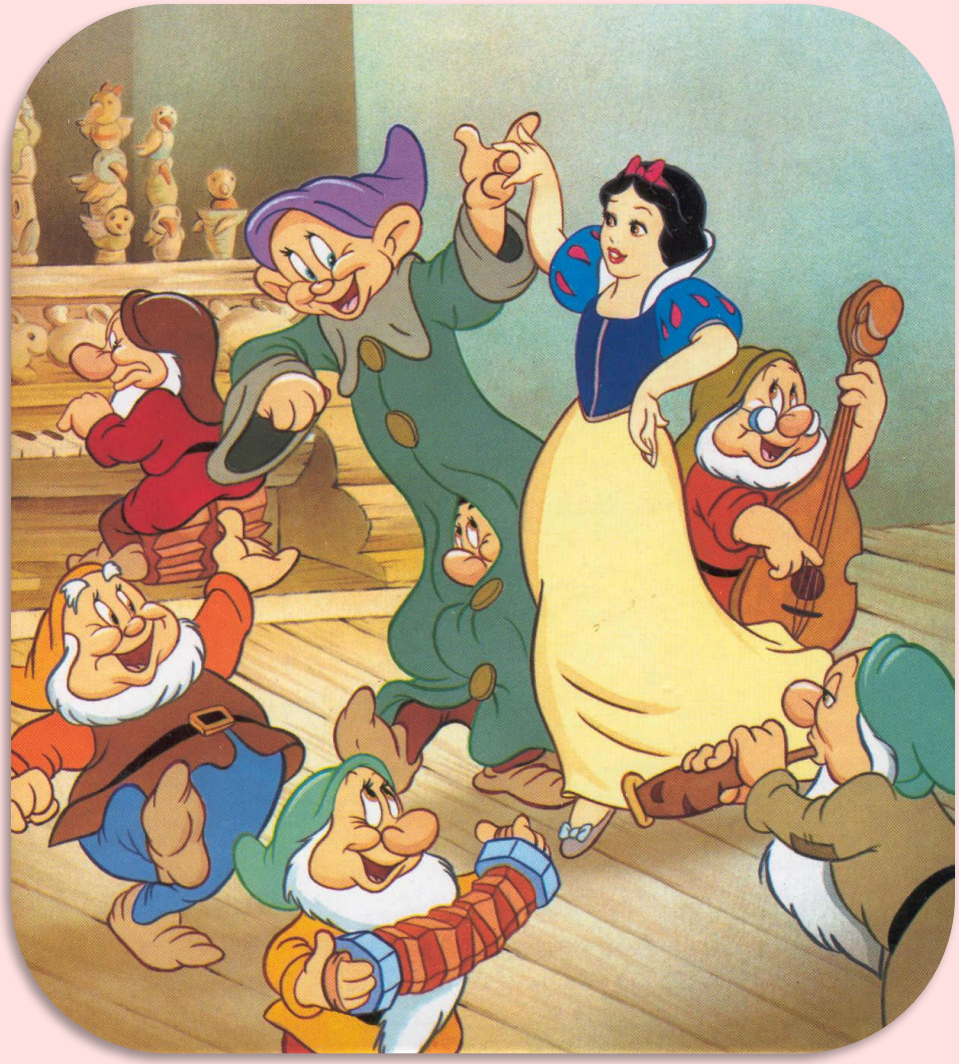

Задача №1

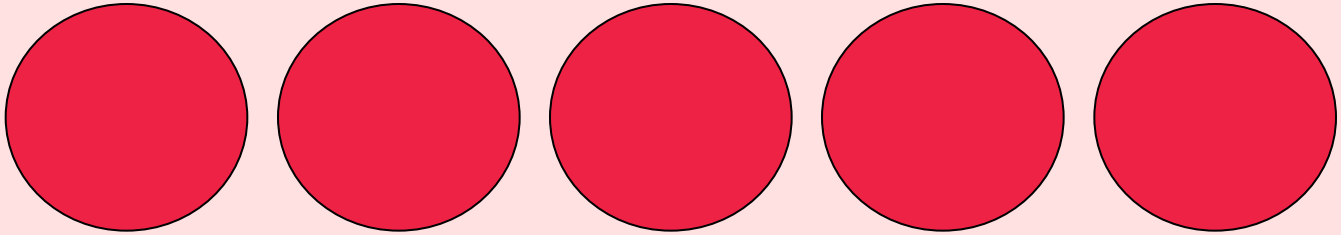

Задача №1

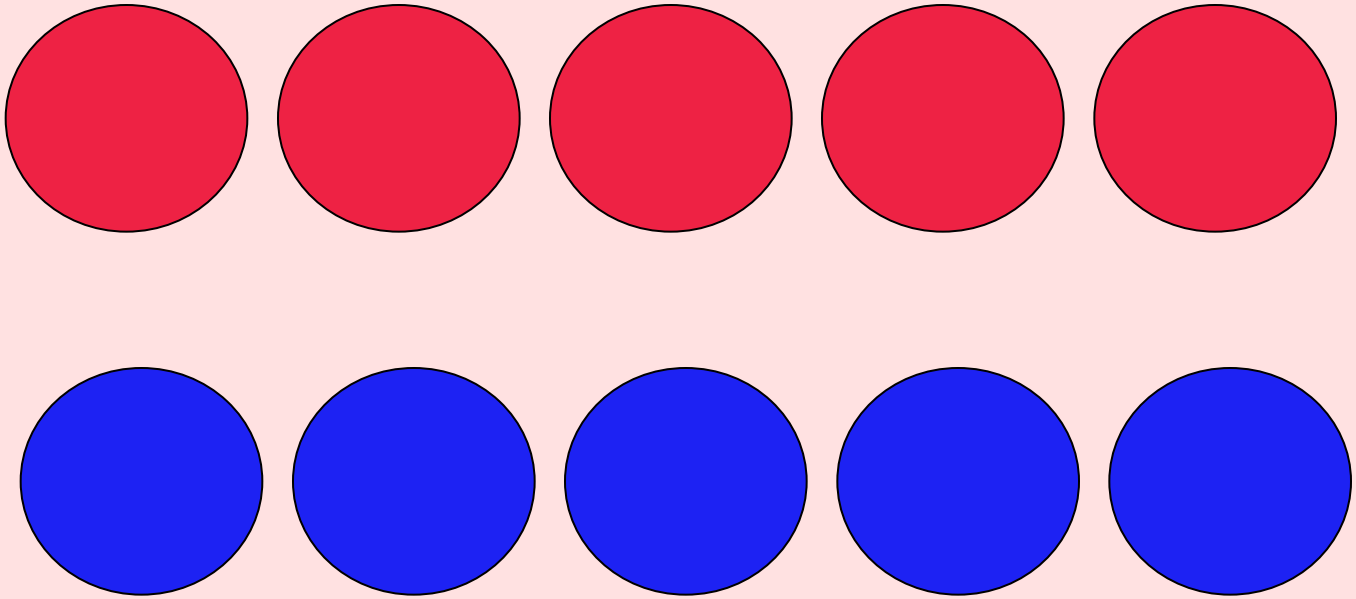

Задача №1

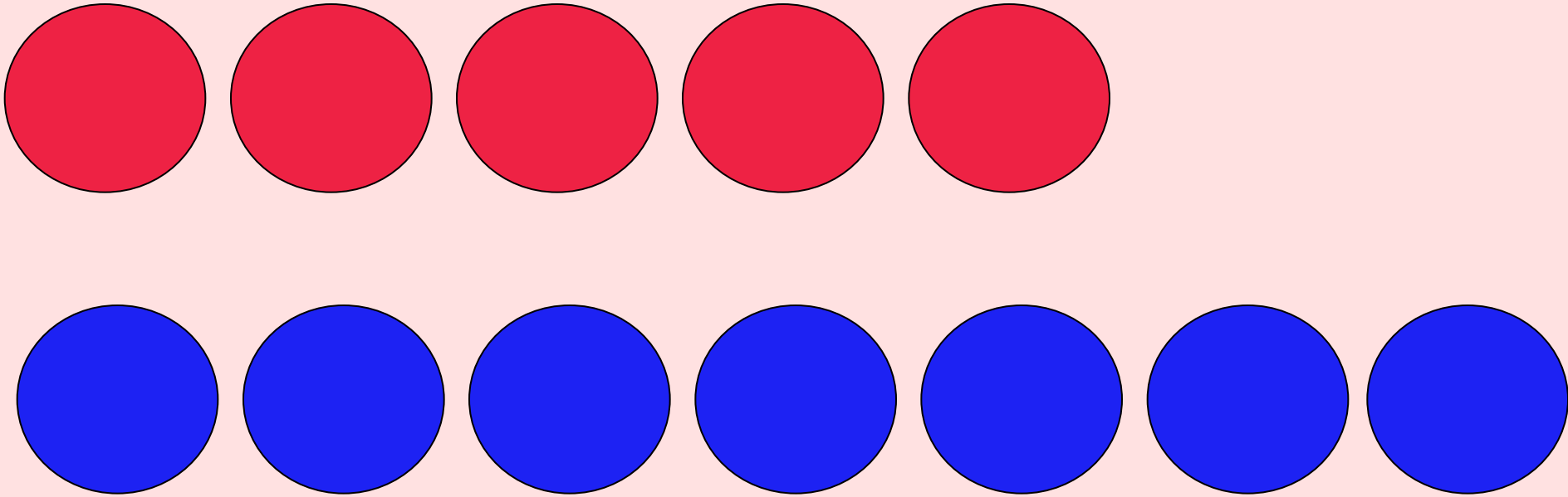

Задача №1

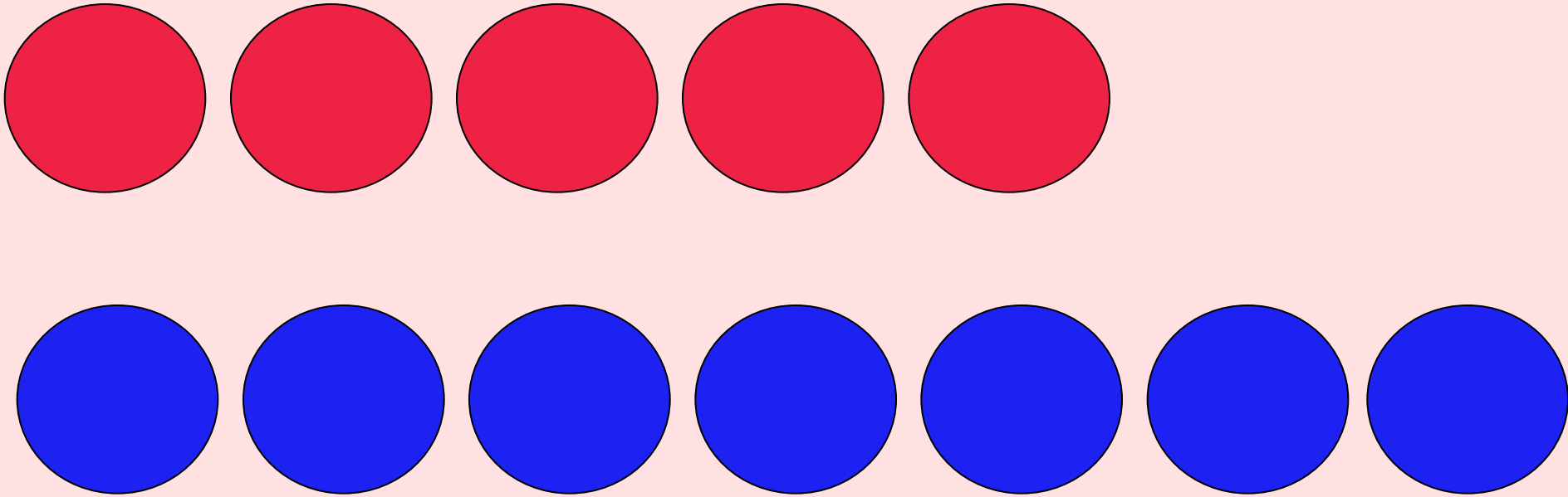

$$5 + 2 = 7$$

Задача №2

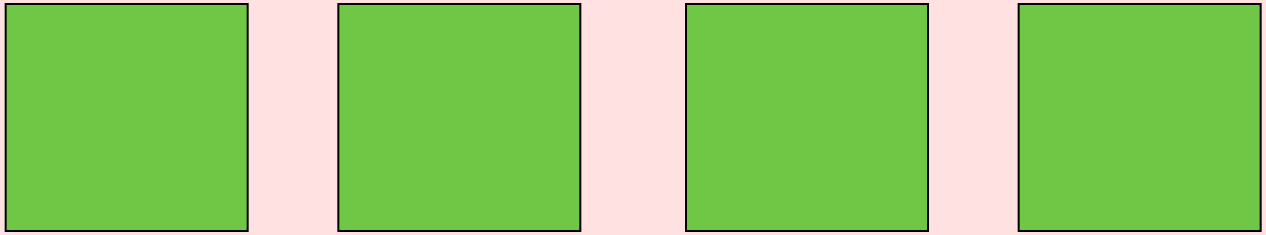

Задача №2

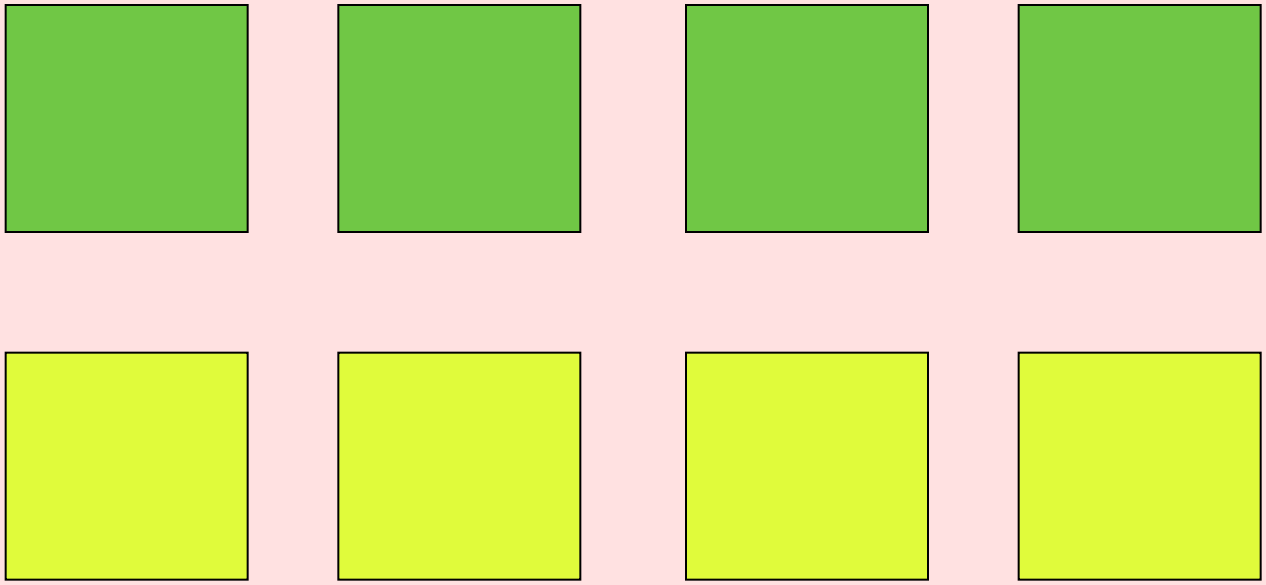

Задача №2

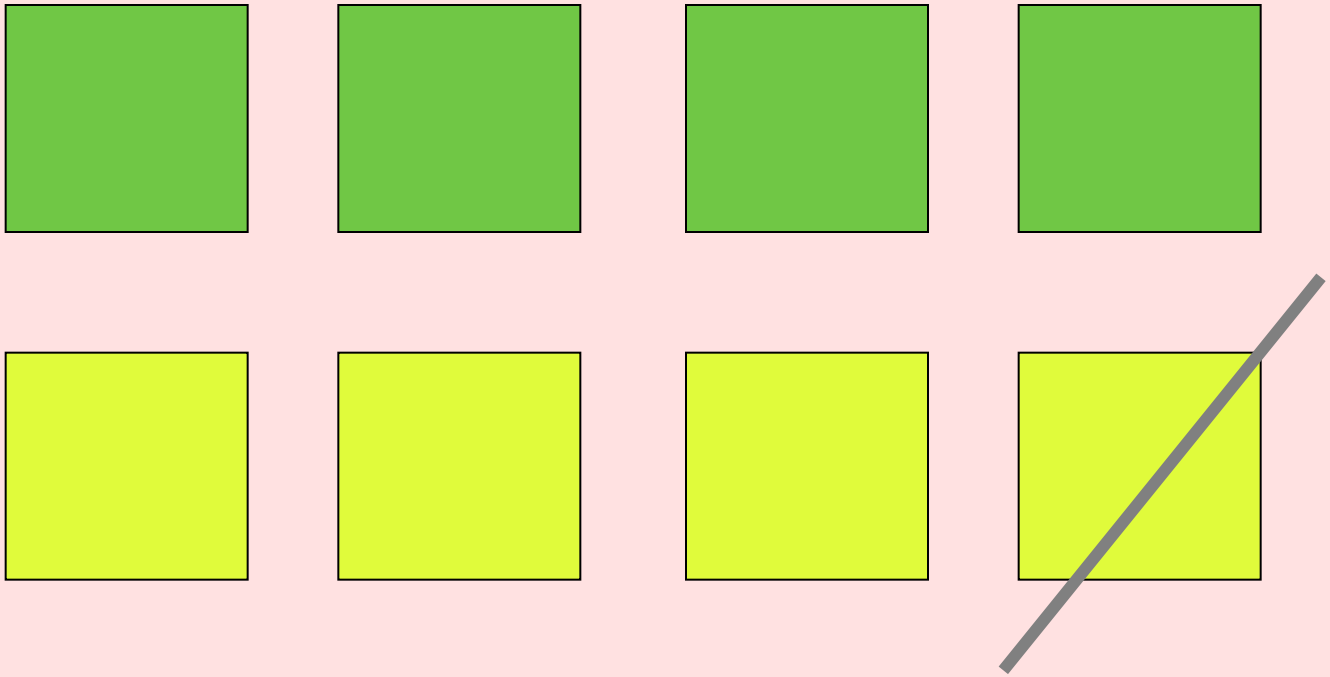

Задача №2

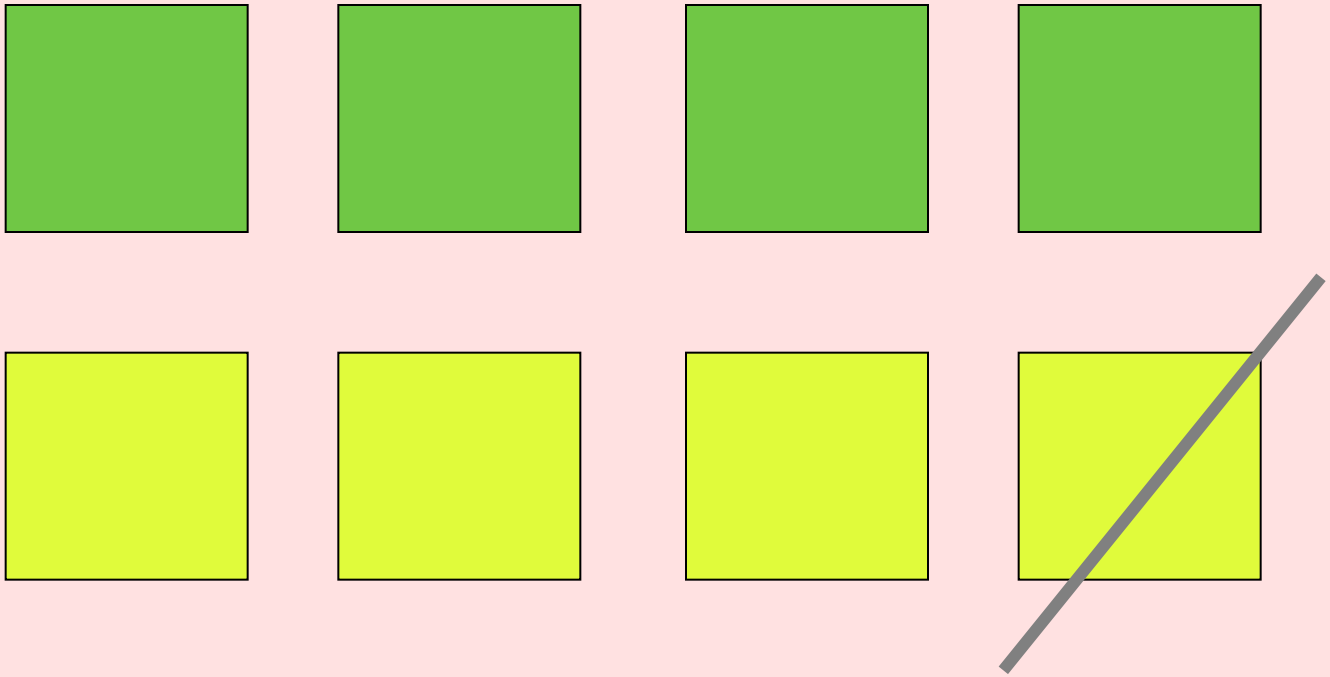

$$4 - 1 = 3$$

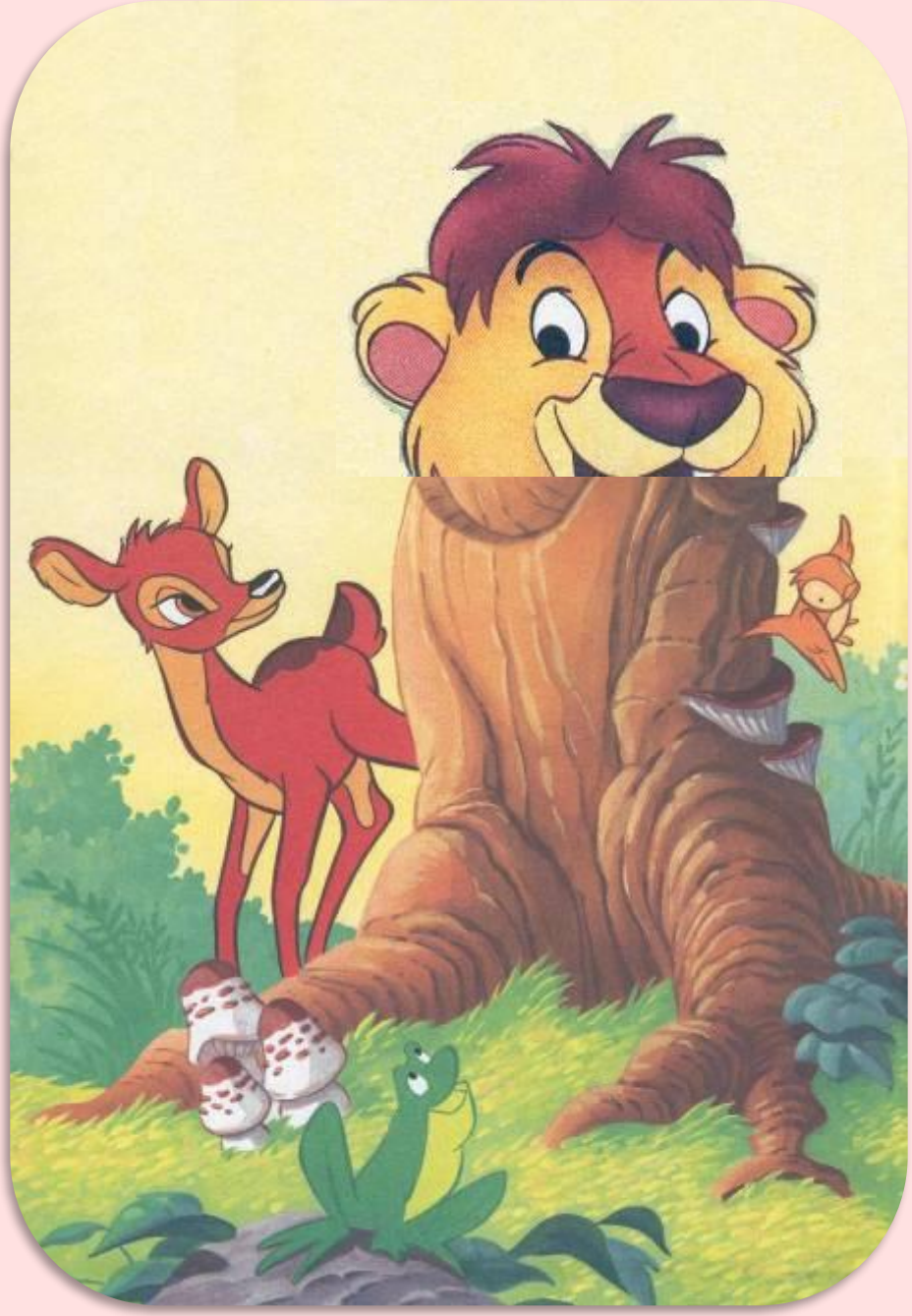

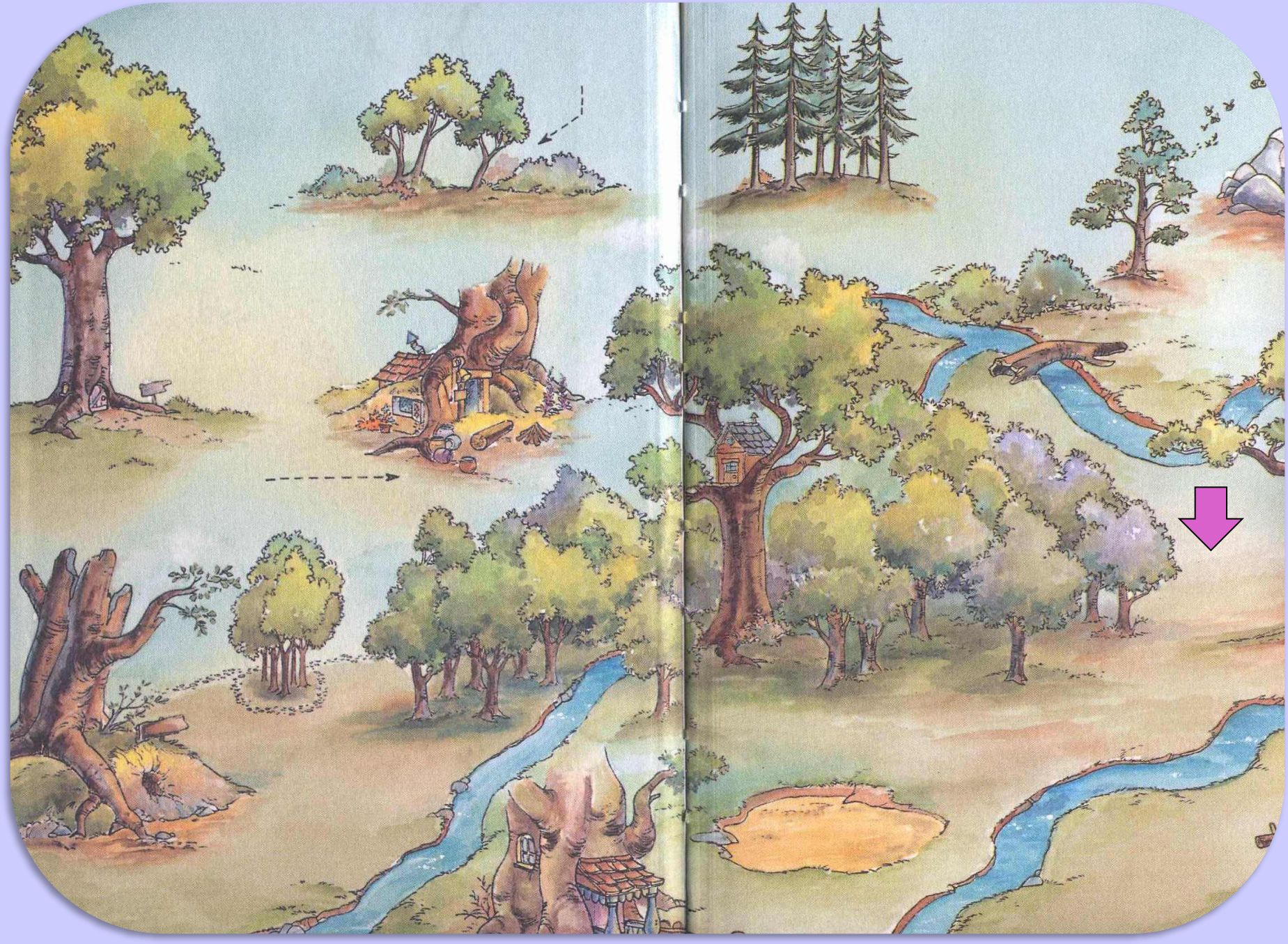

ЗАКРЕПЛЕИЕ ИЗУЧЕННОГО МАТЕРИАЛА

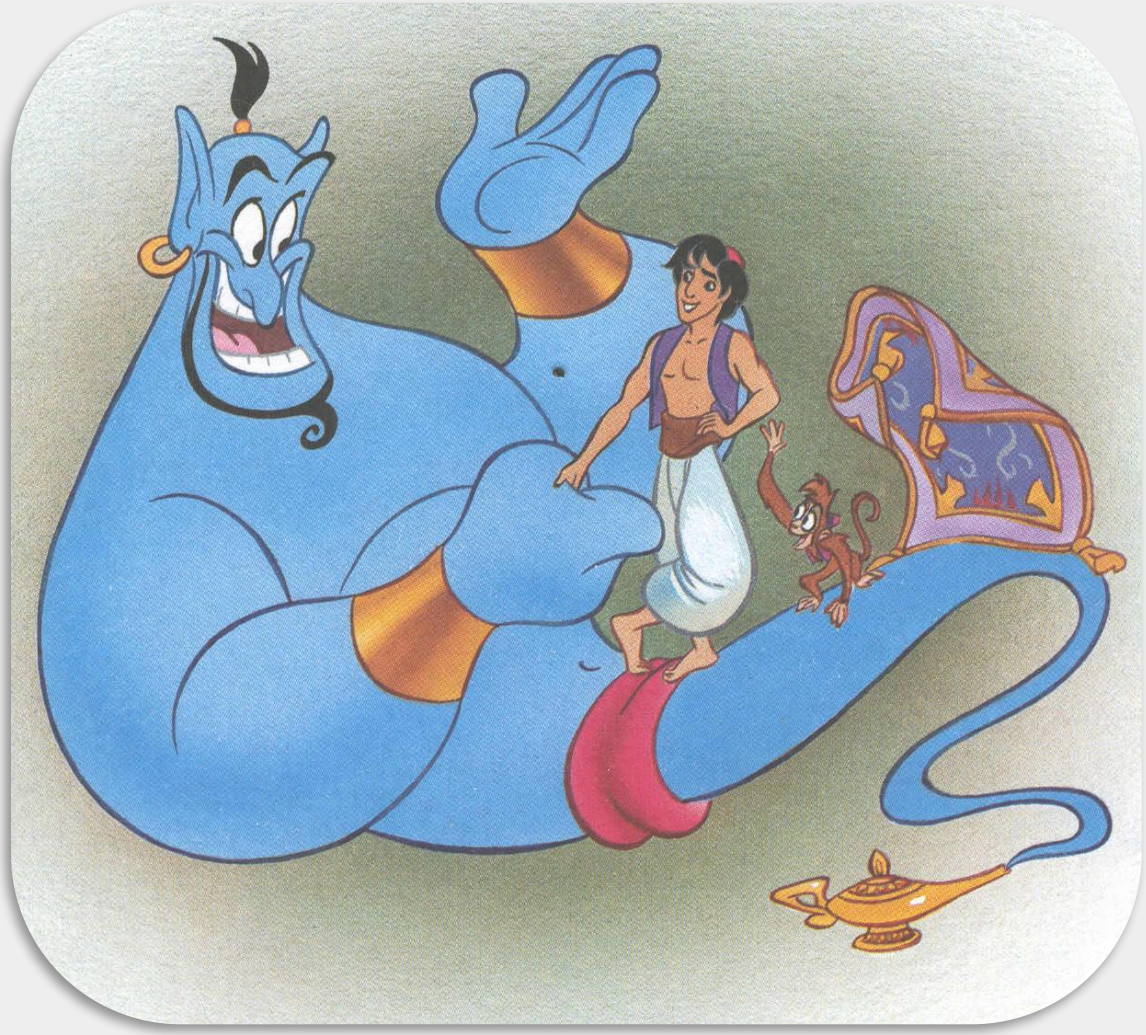

Составь задачу по рисунку в паре

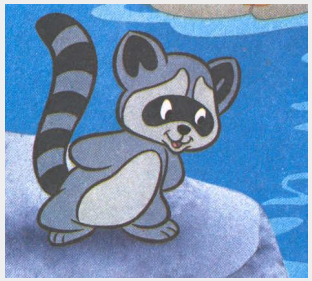
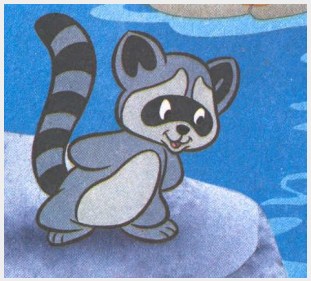
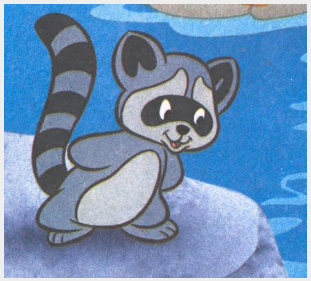
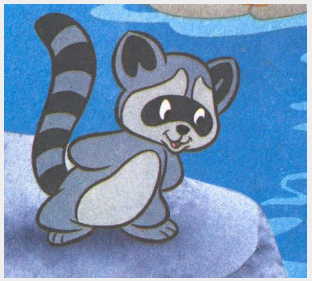
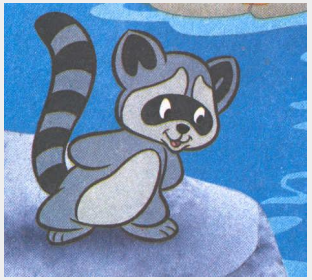
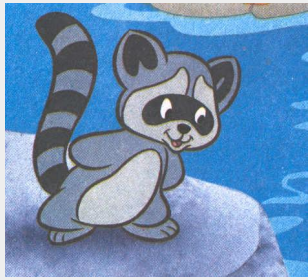

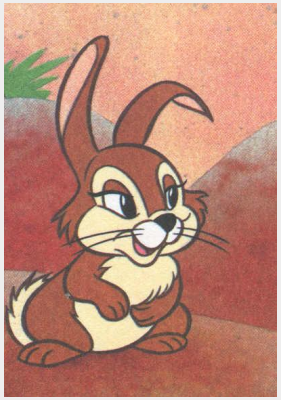

- ?

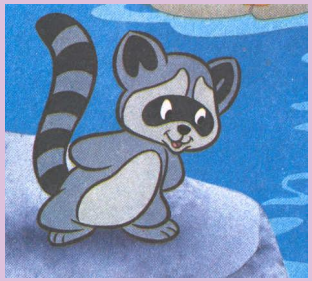

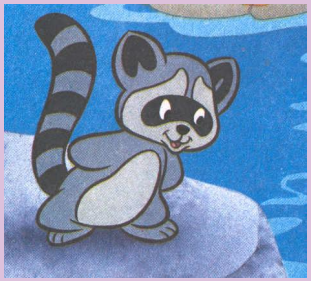

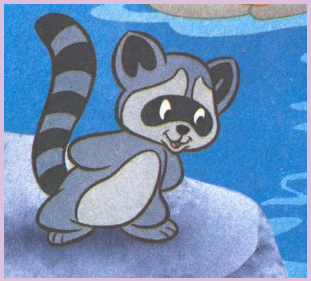

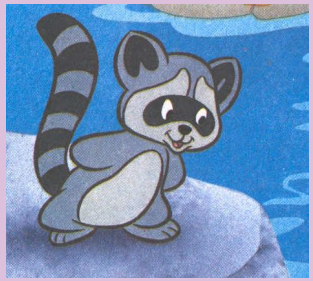

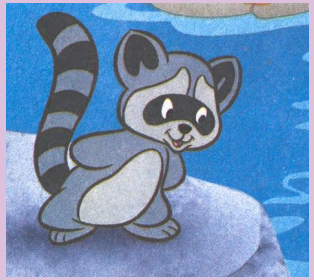

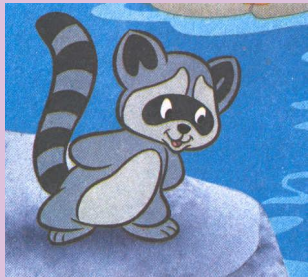

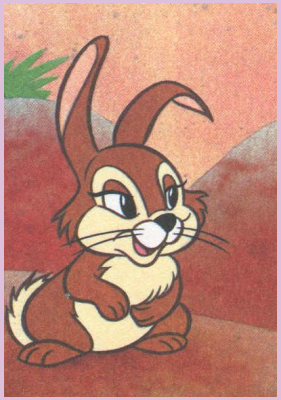

На поляне сидело 6 енотов, а зайцев – на 2 меньше. Сколько зайцев сидело на поляне?

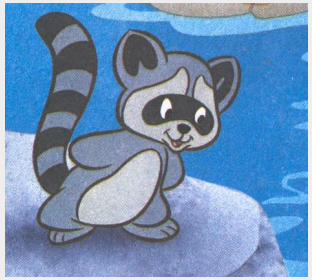

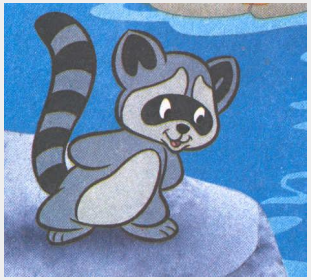

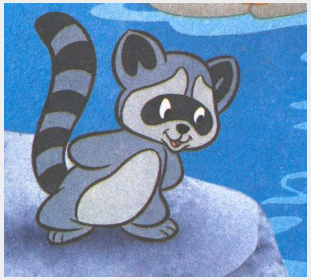

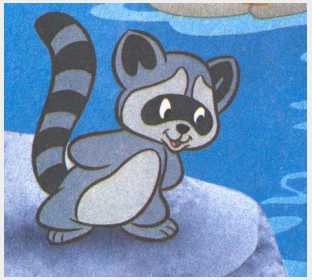

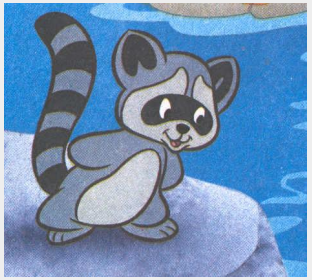

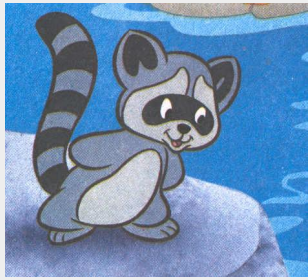

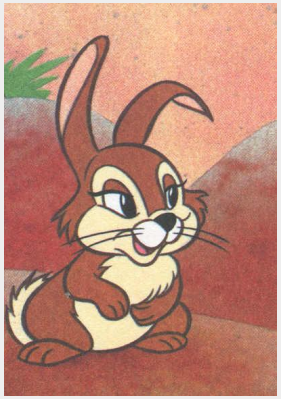

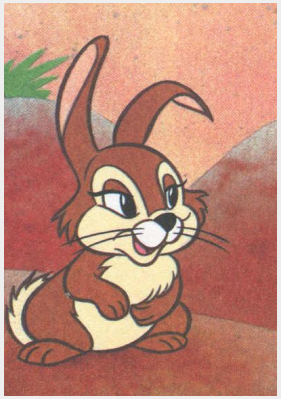

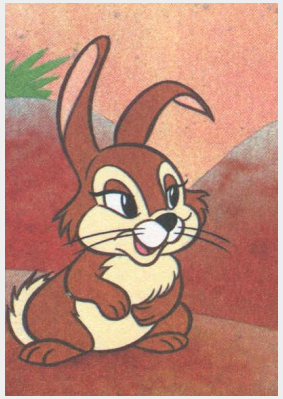

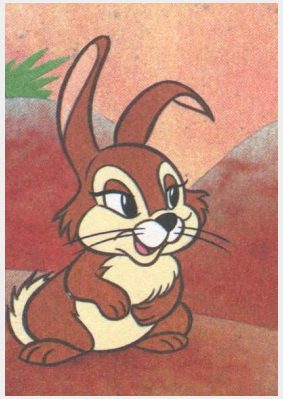

- ?

$6 - 2 = 4$ (з.)

Было

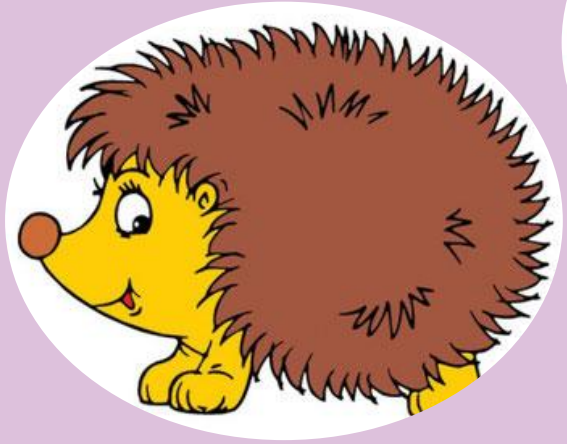

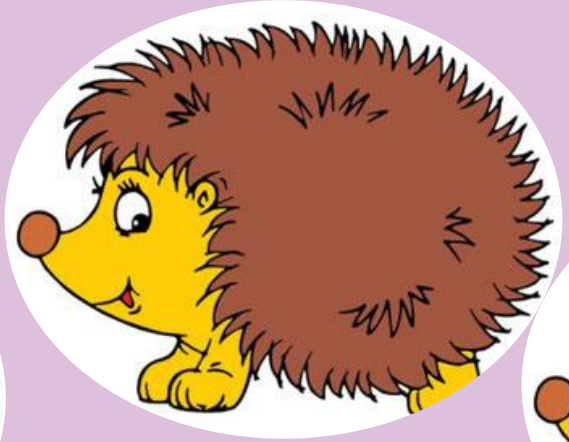

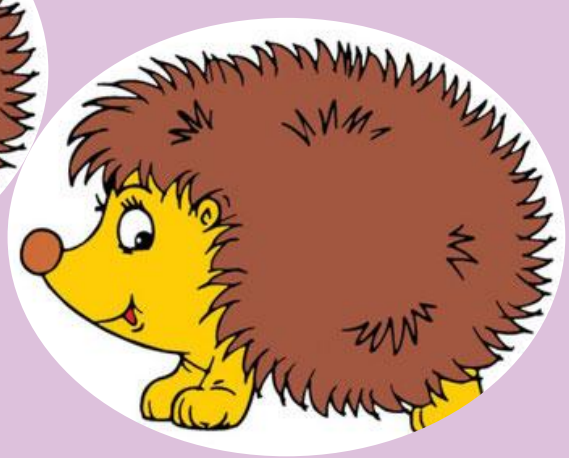

Было

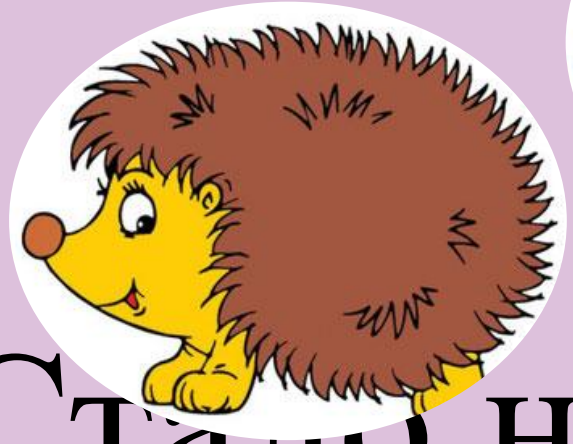

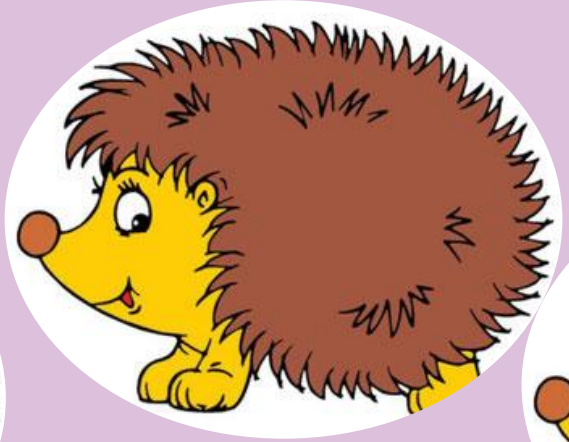

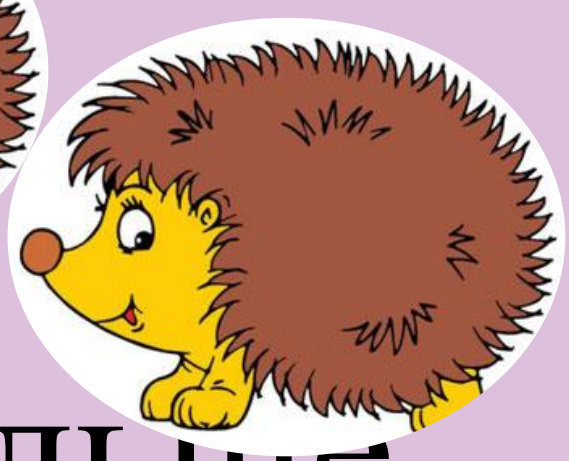

Стало на 1 больше.

Сколько …стало?

3+1=4

ПРОЩАНИЕ С ДРУЗЬЯМИ

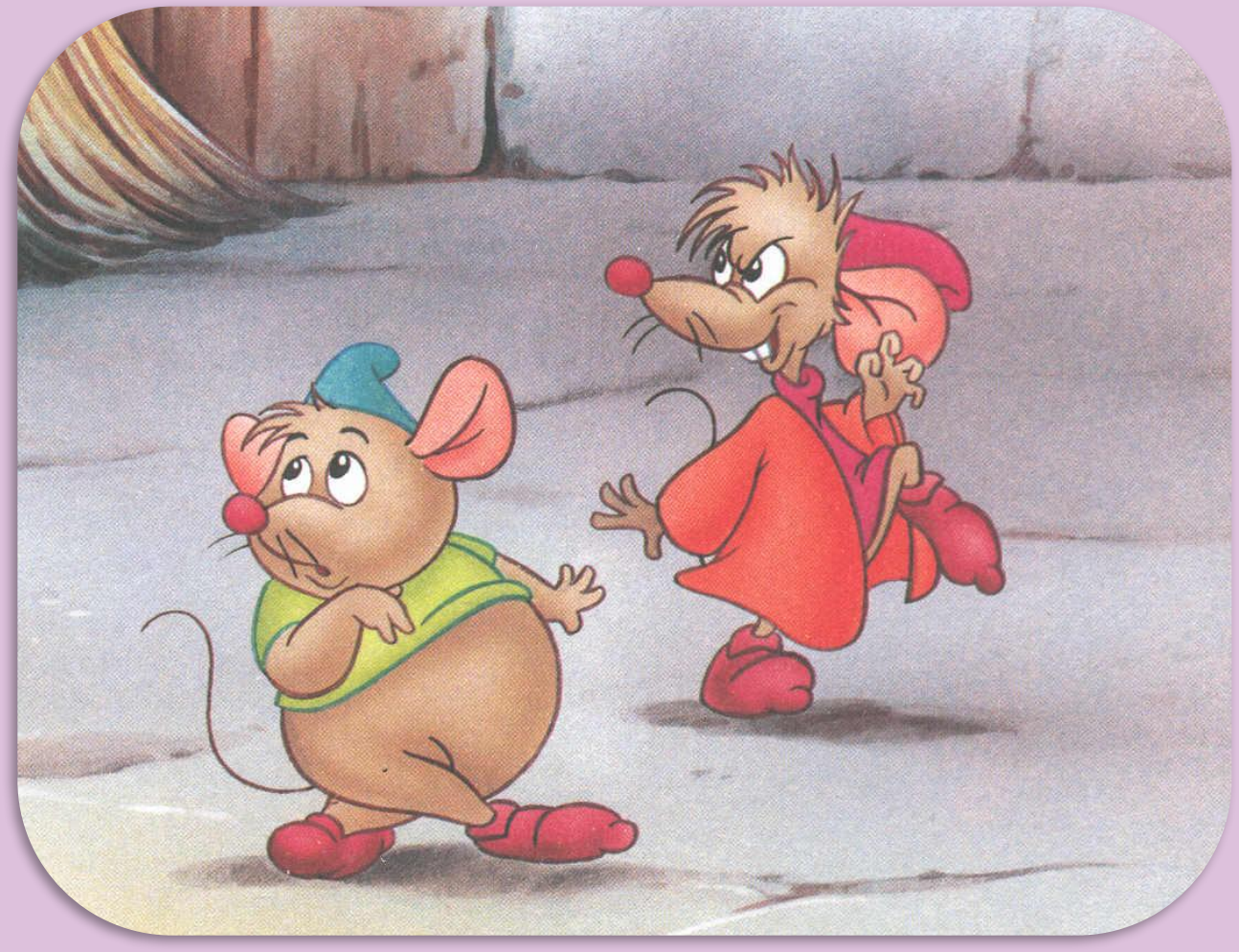

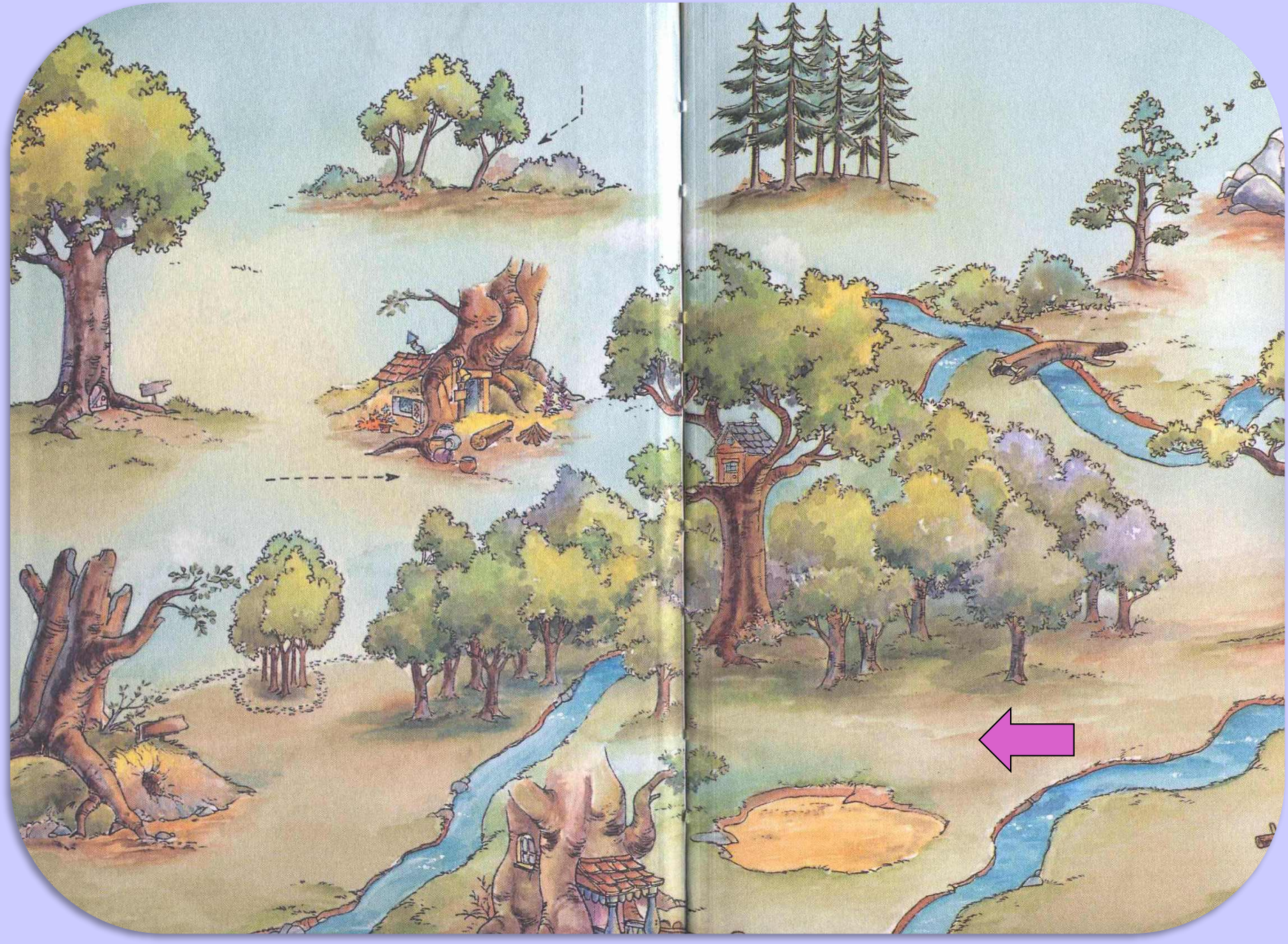

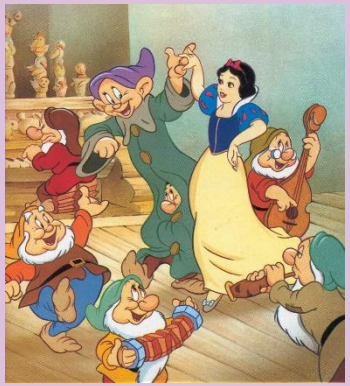
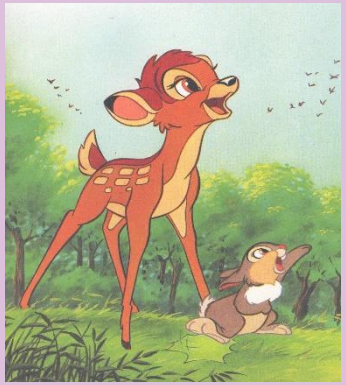
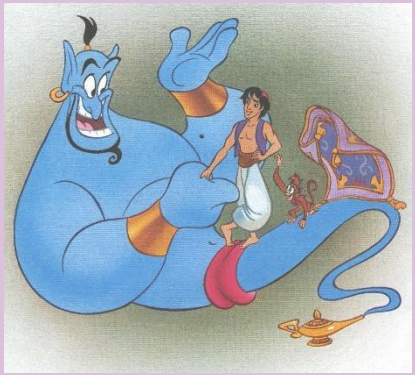
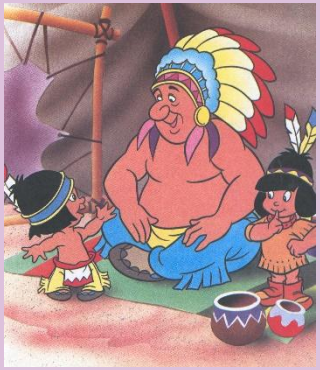
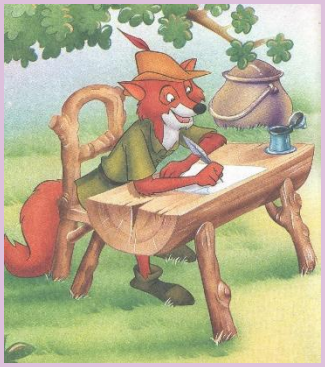
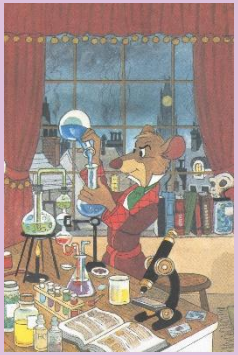

Задачи на увеличение (уменьшение) на несколько единиц.

ЛЬВЁНОК ЛАМБЕРТ

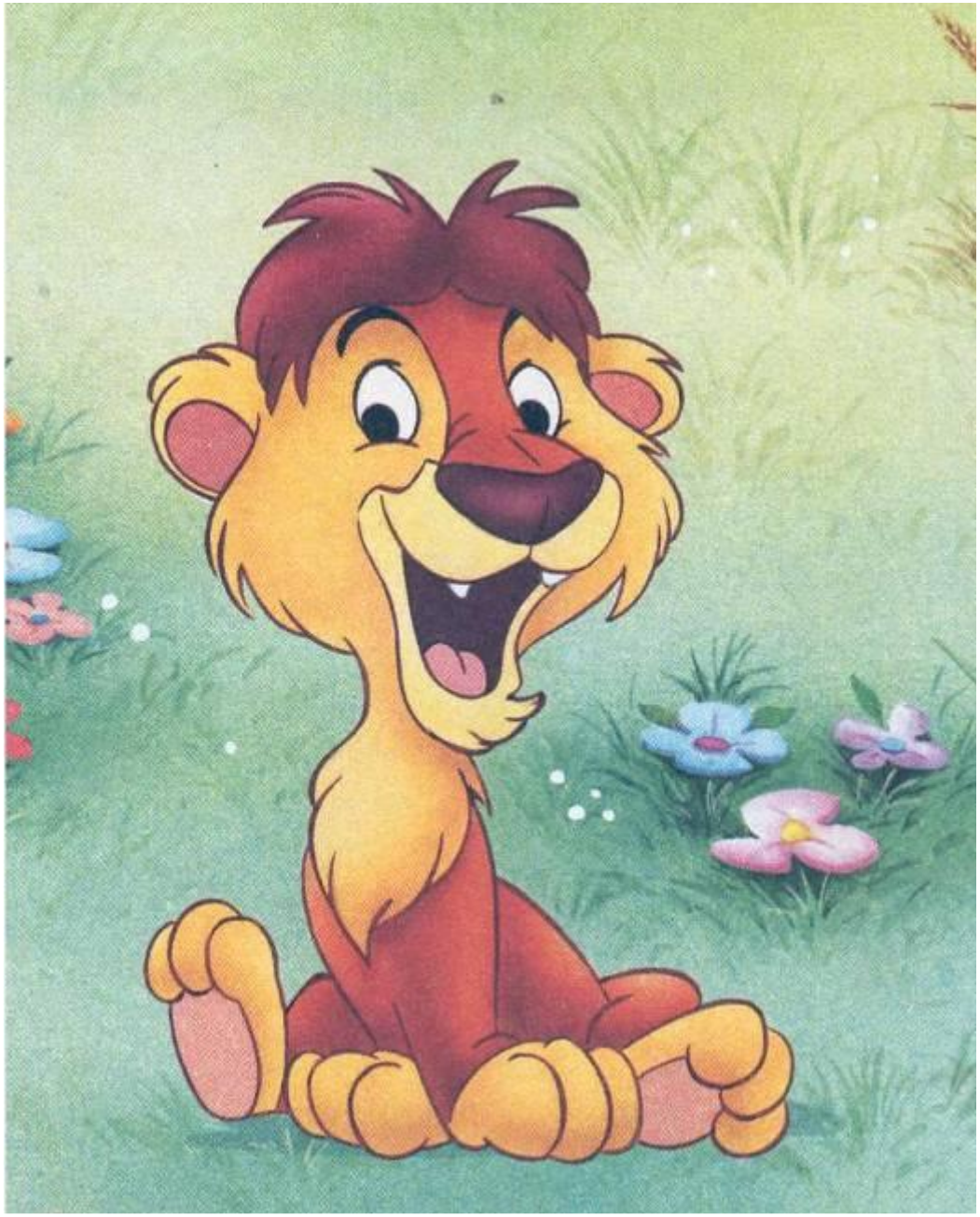

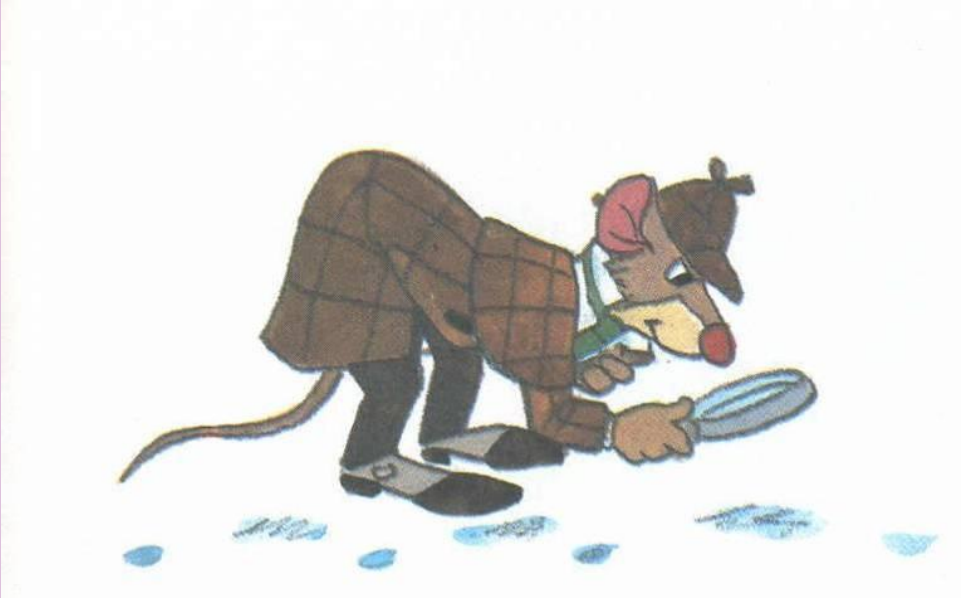

СПАСИБО!
ДО НОВЫХ ВСТРЕЧ!

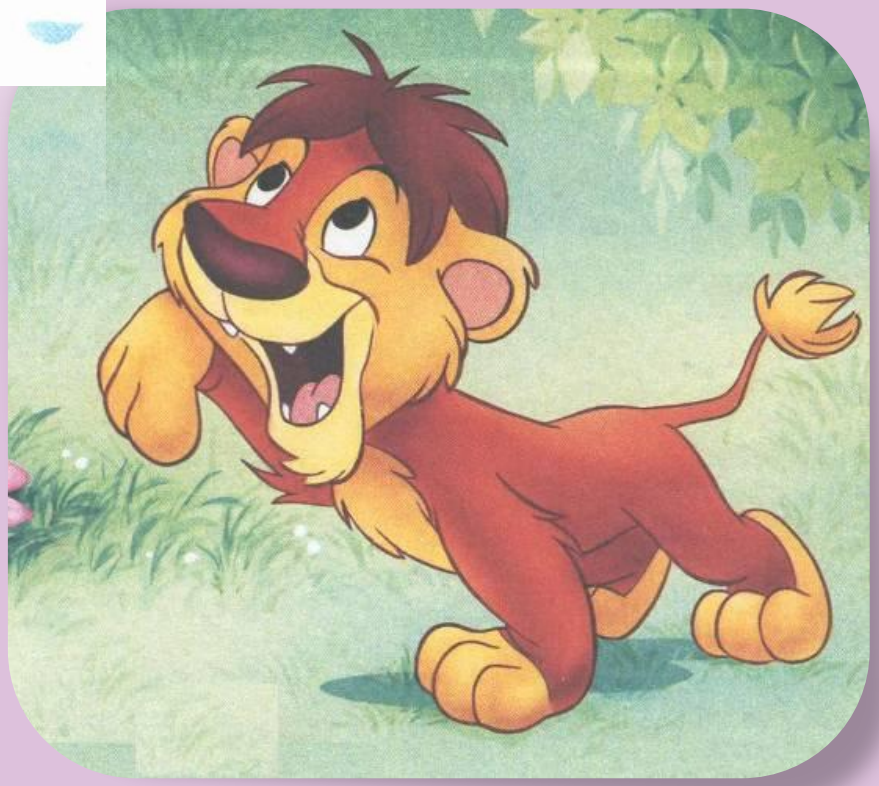