Урок-путешествие в город треугольников (2 класс)

Тема: **Равносторонний треугольник**

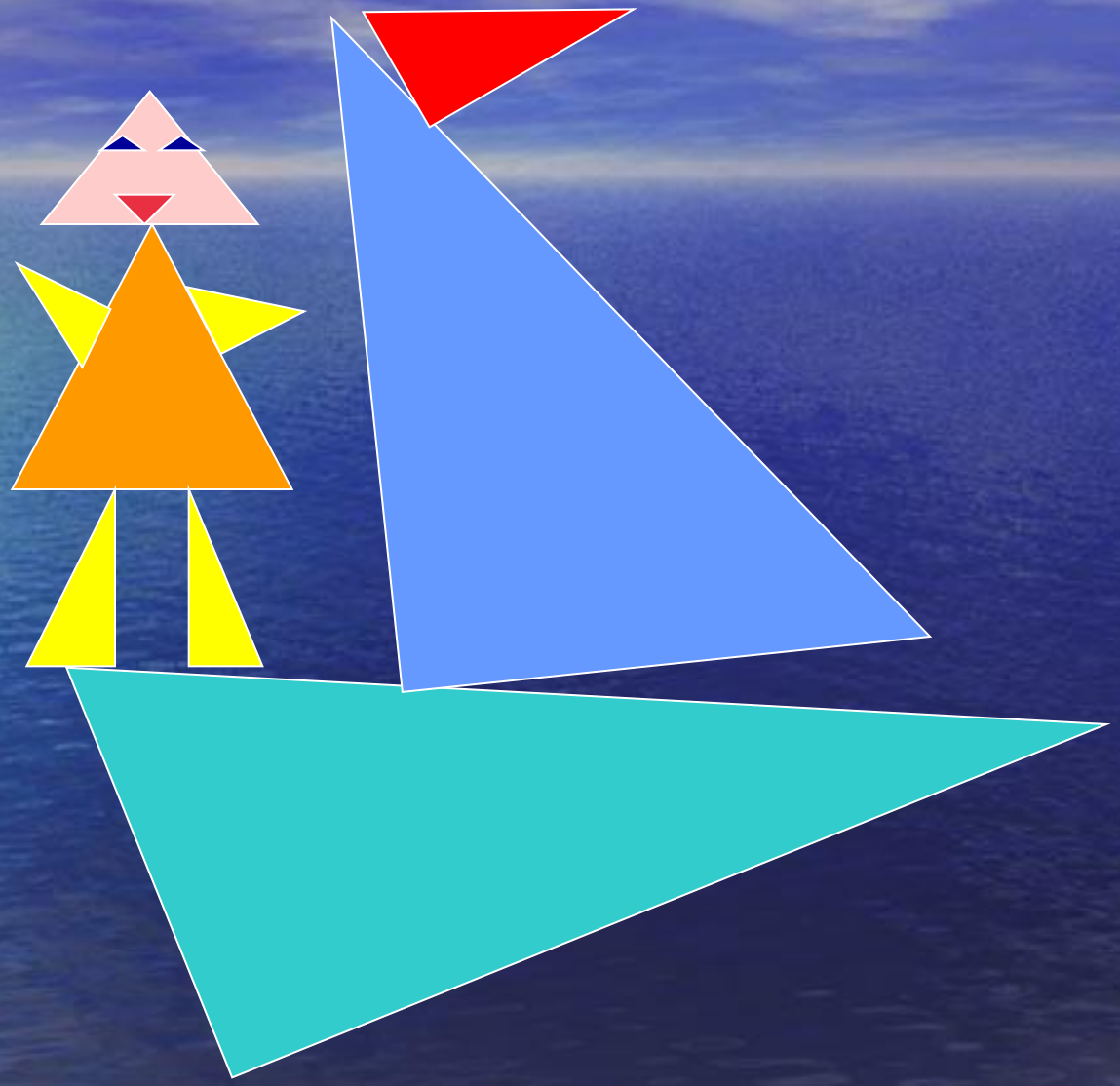

тупой

острый

прямой

угол

вершина

сторона

7, 17, 27, 37, . . .

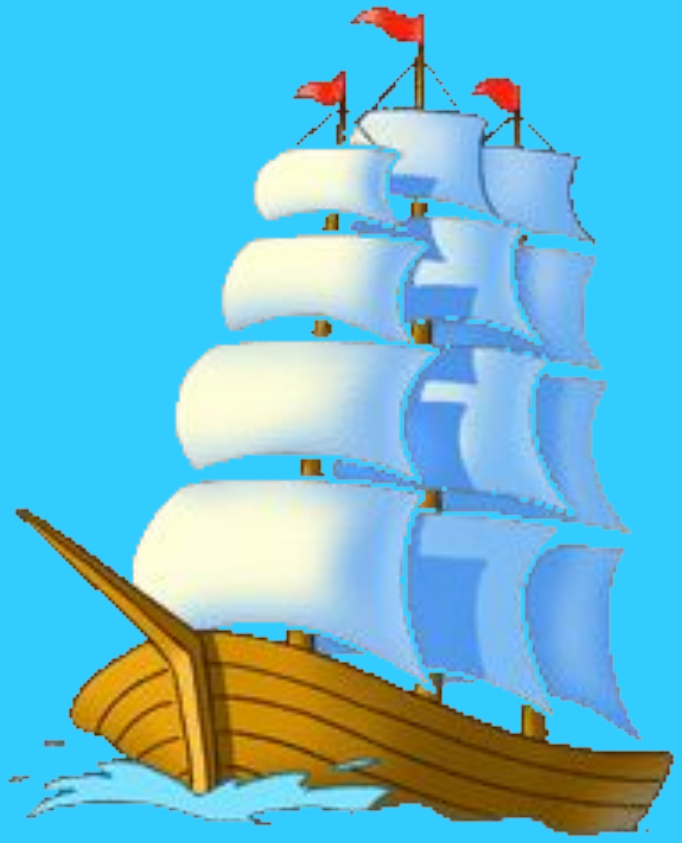

Геометрический остров

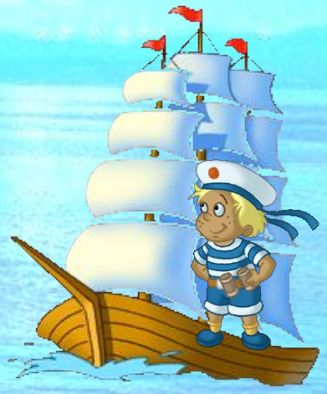

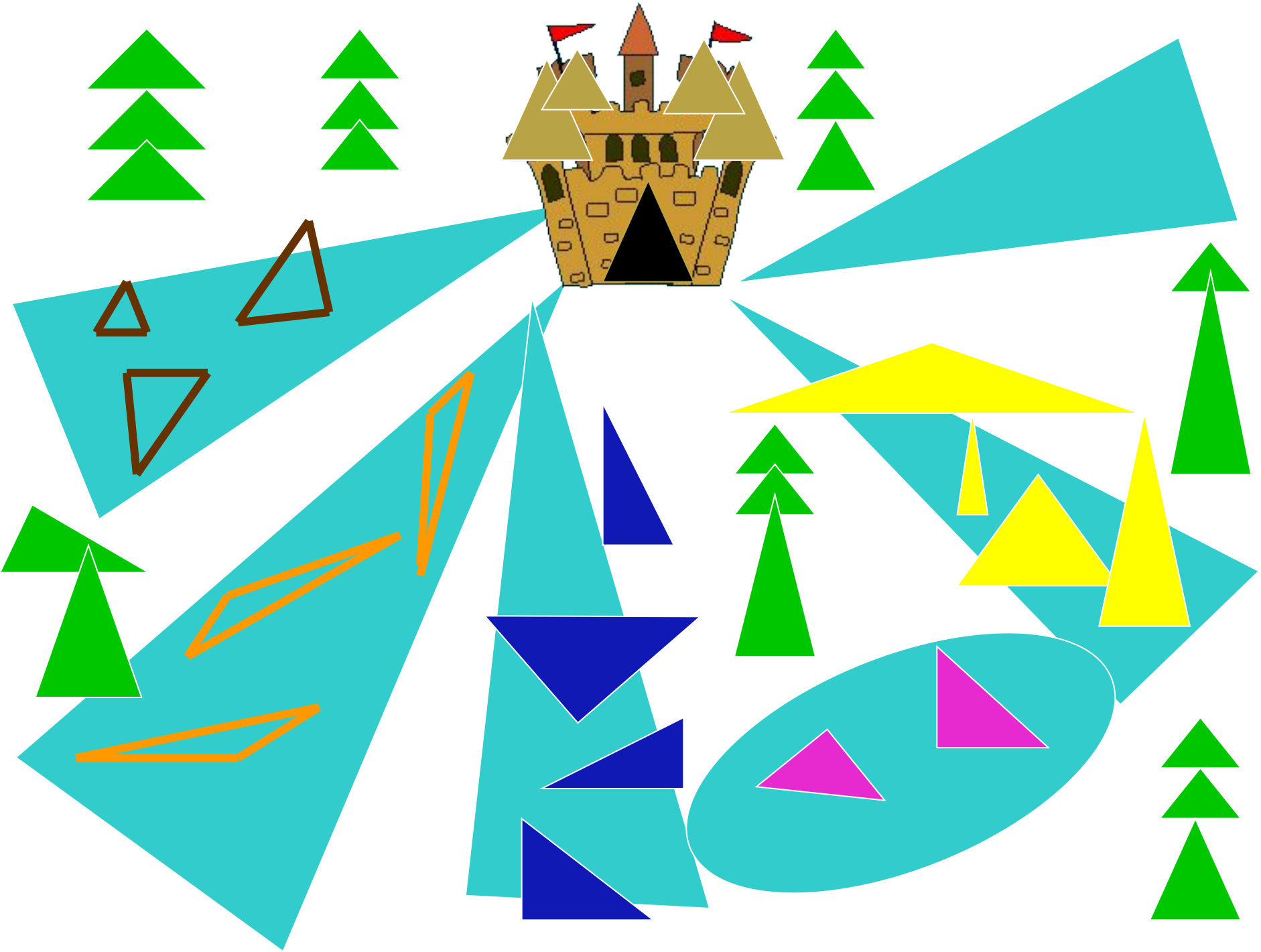

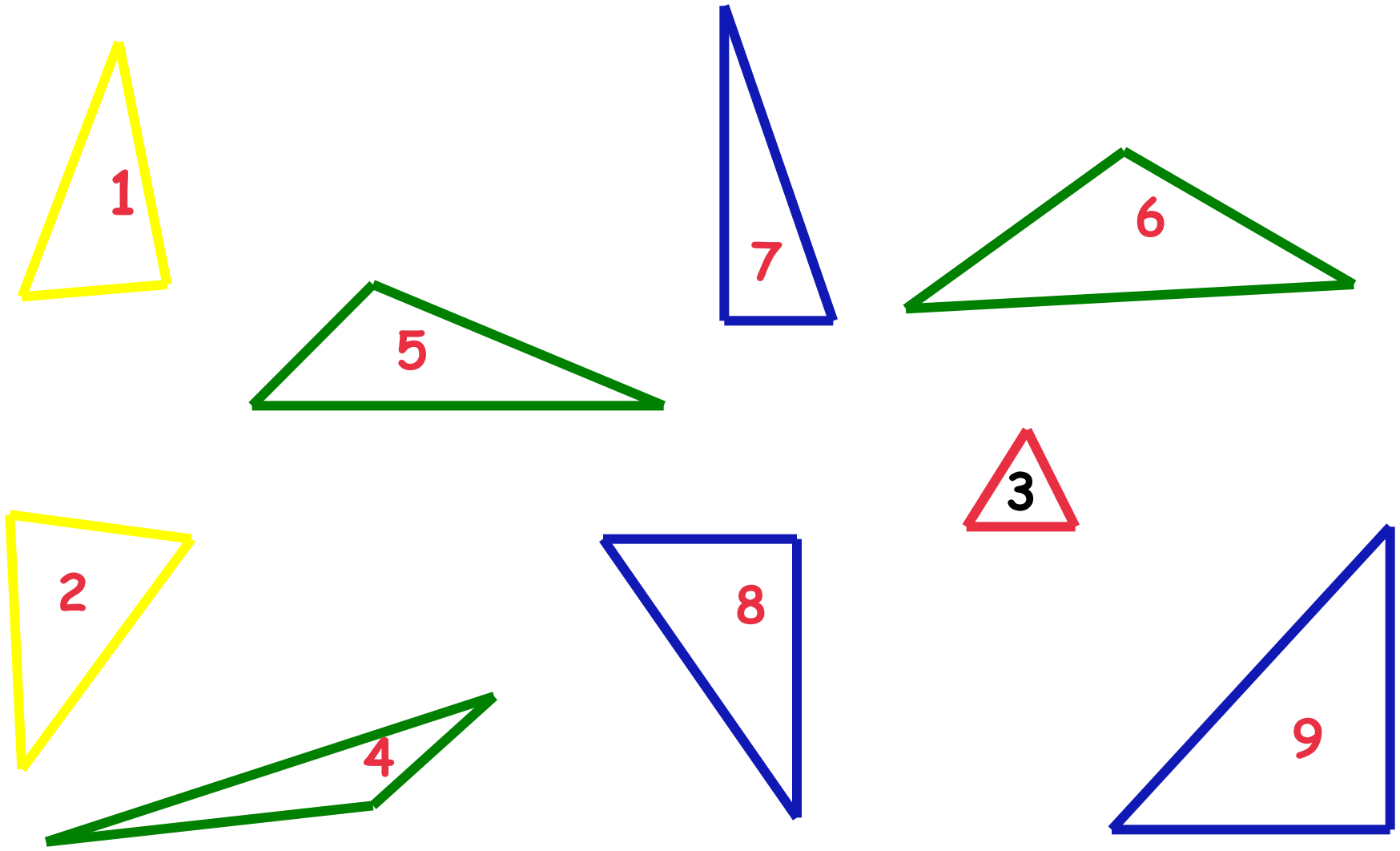

62см = ...дм …см

80мм = …см

3см 4мм = …мм

1
7
6
5
3
2
8
4
9

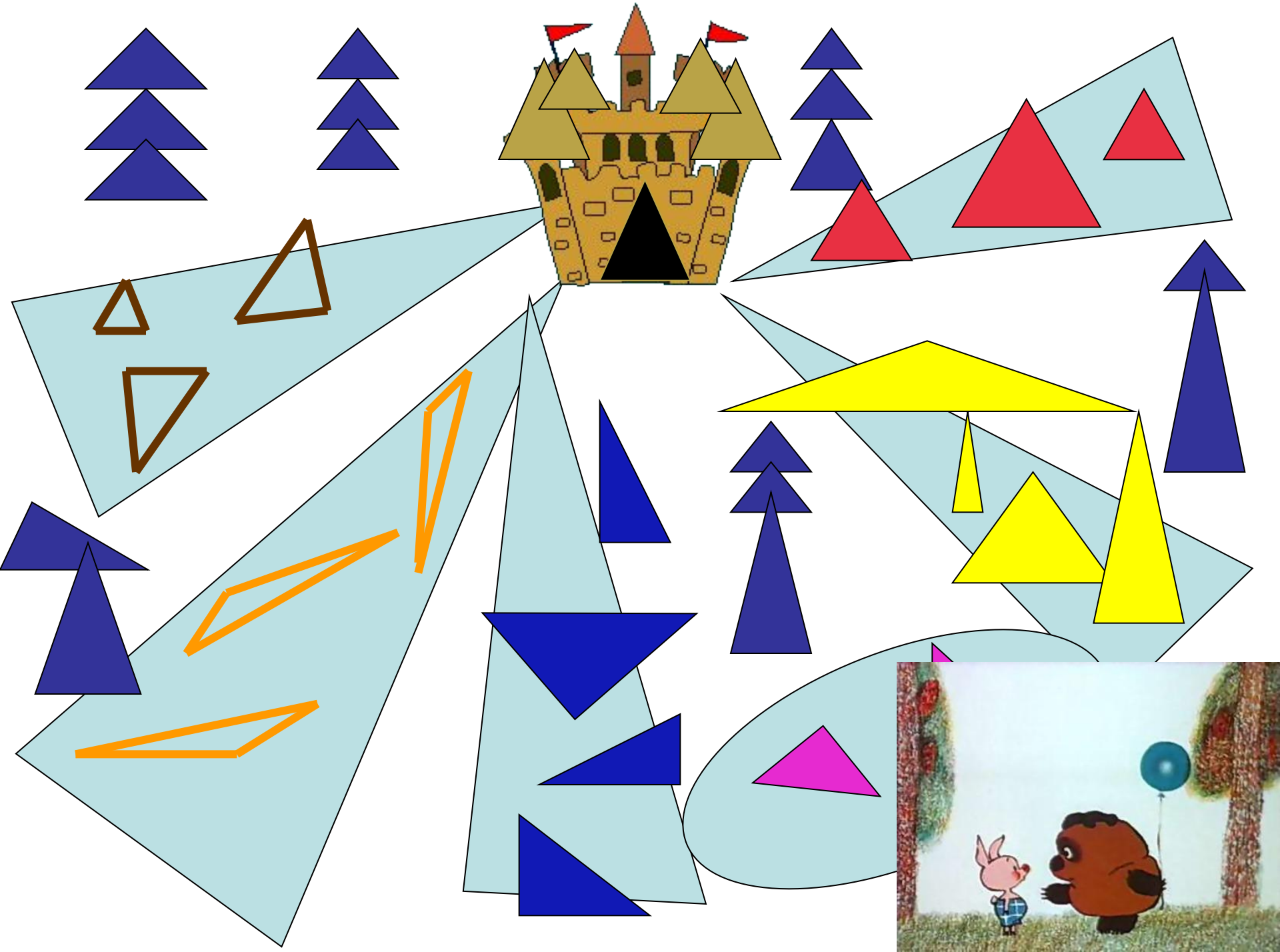

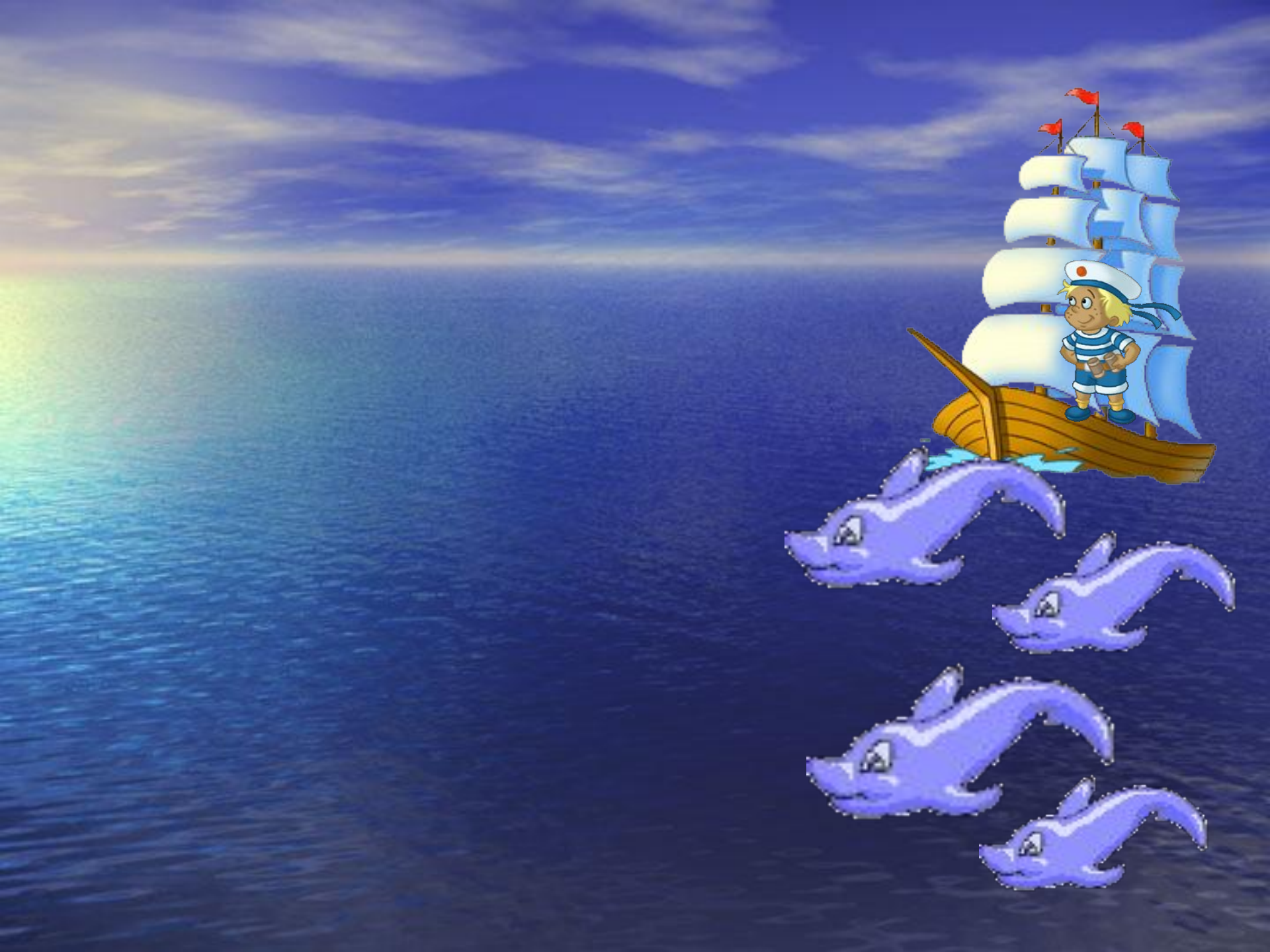

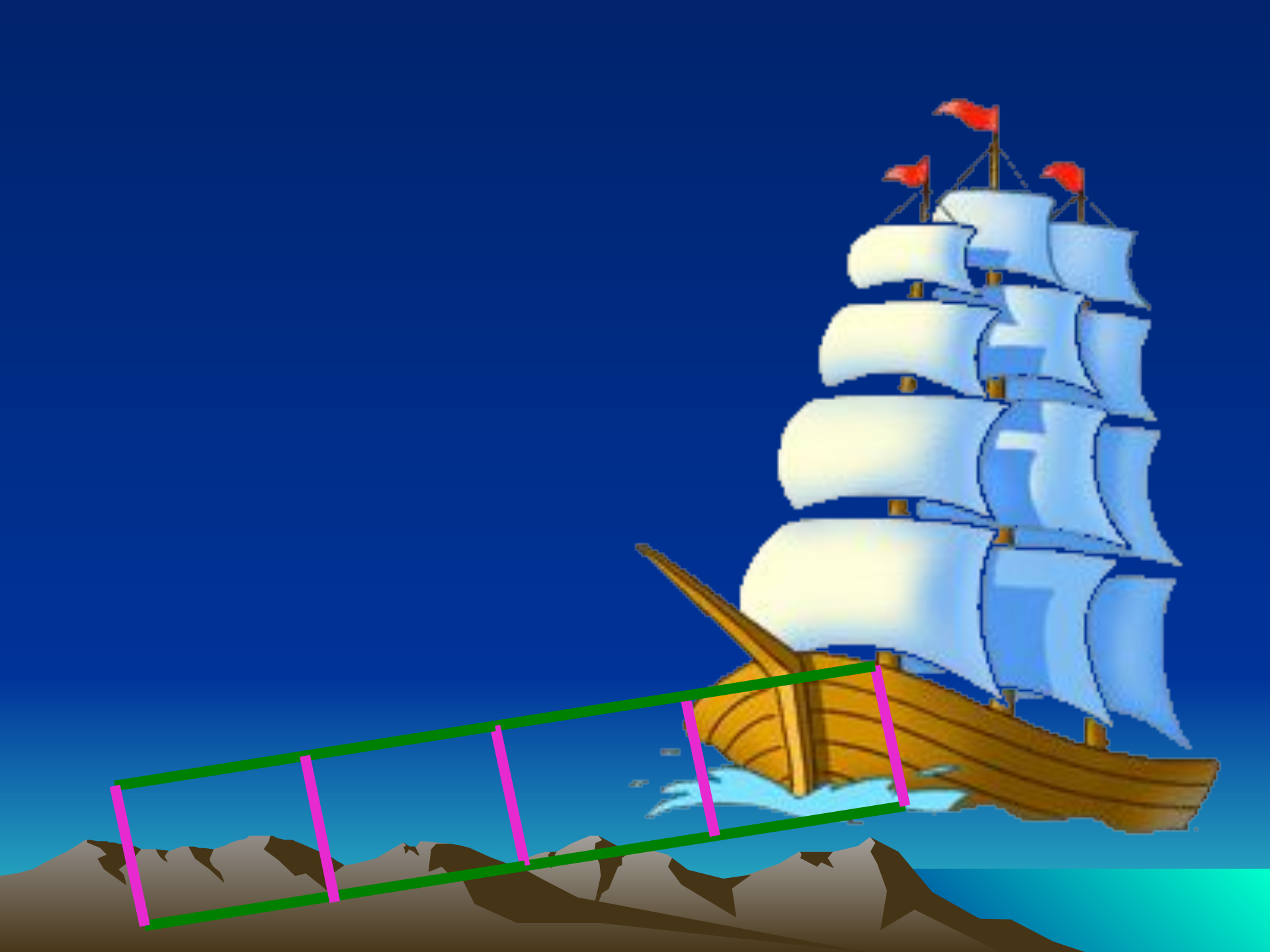

35+24

79-36

41+43

97-52

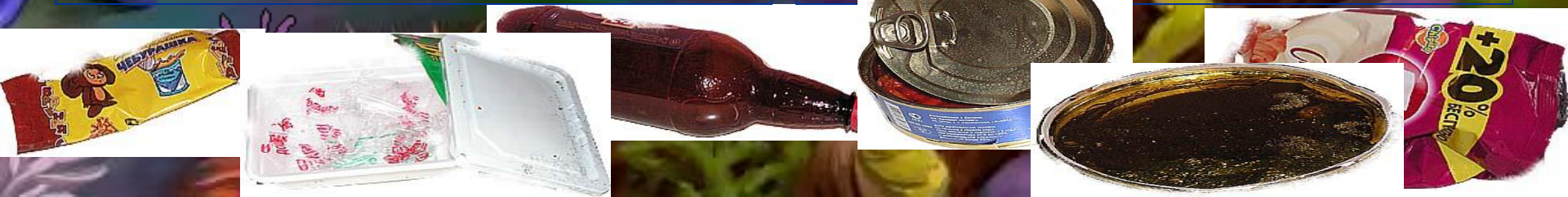

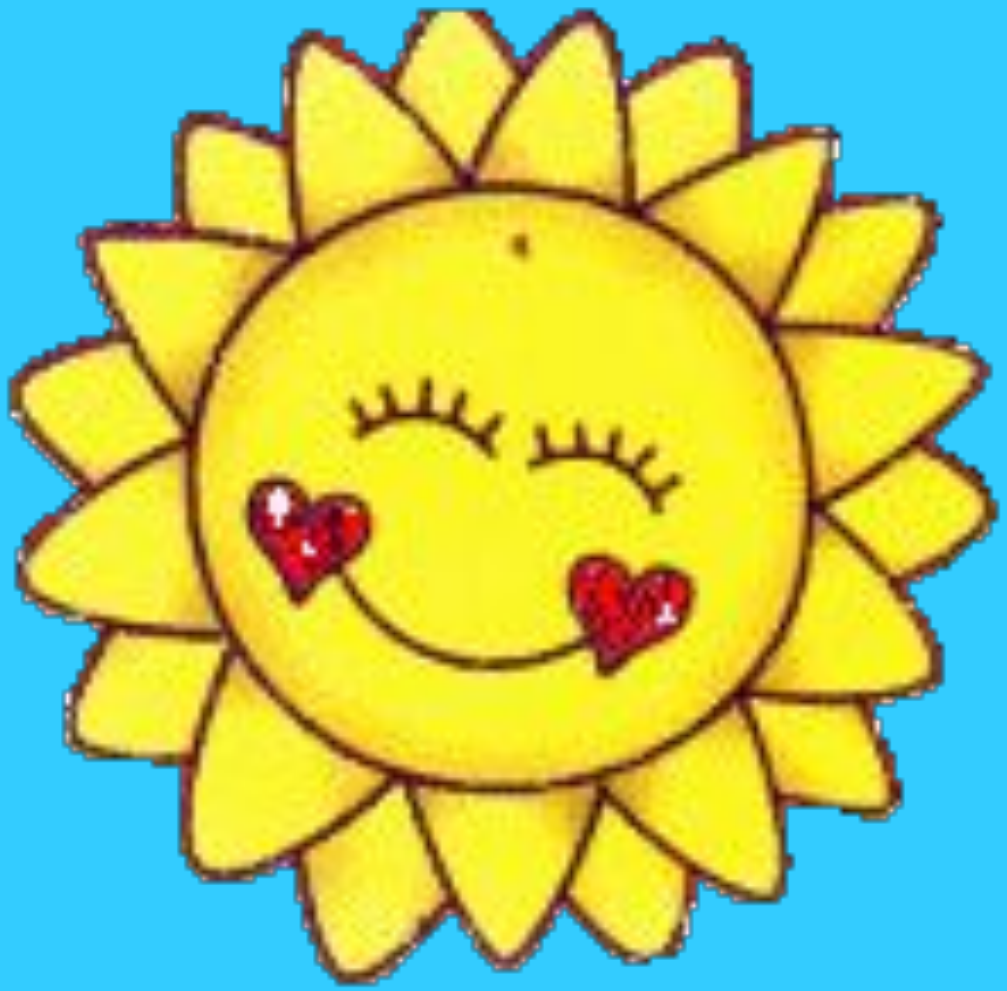