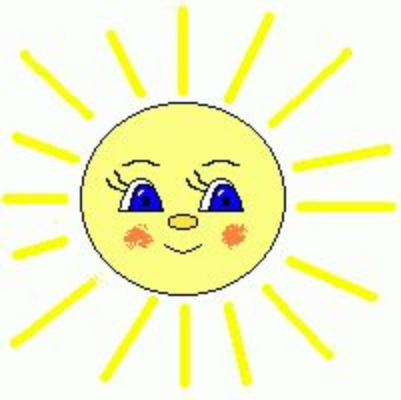

Пресметни и посочи:

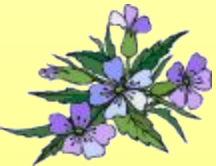

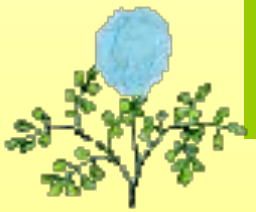

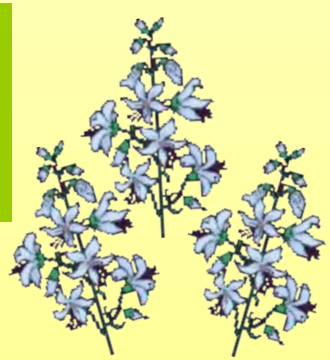

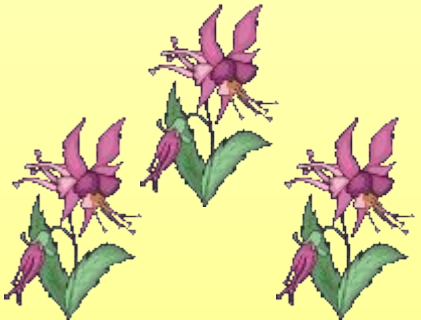

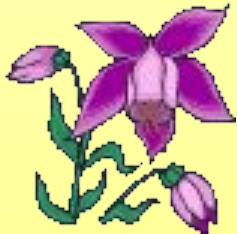

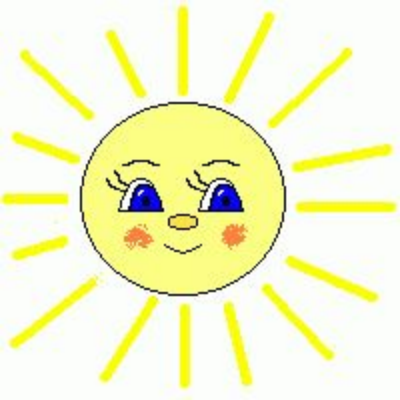

/в случай че те затрудни, натисни/ ?

$$3 + 2 =$$

6

5

4

?

Пресметни и посочи:

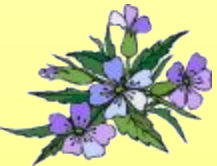

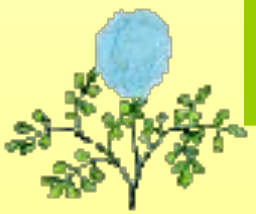

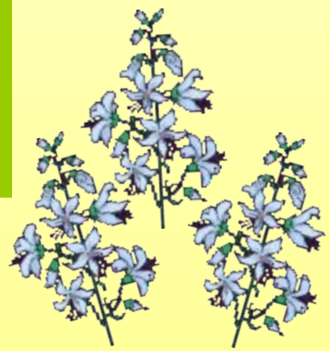

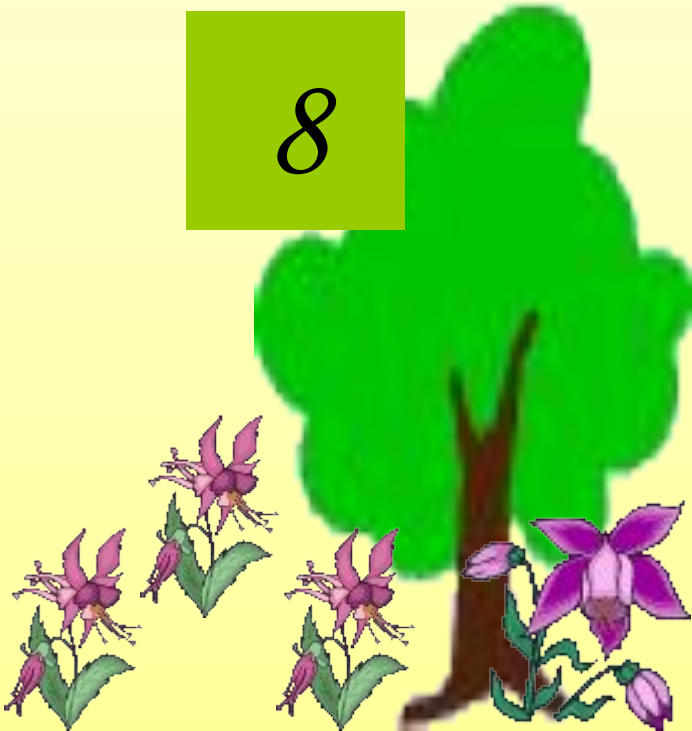

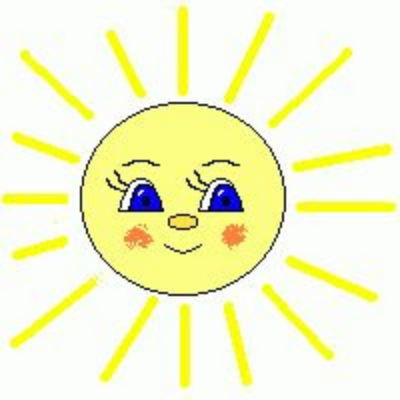

$$8 - 2 =$$

6

10

8

?

Пресметни и посочи:

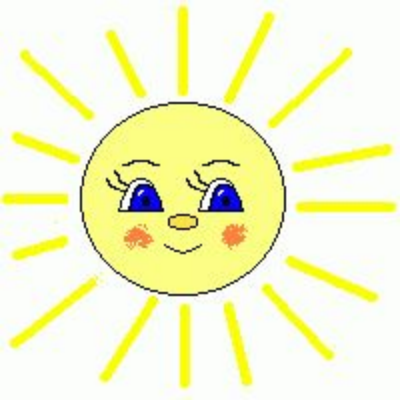

$$5 + 4 =$$

1

6

9

?

Пресметни и посочи:

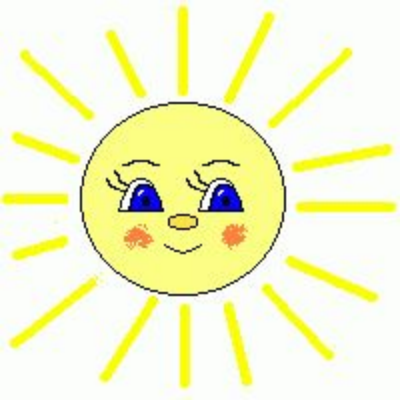

$$7 - 6 =$$

0

2

1

?

Пресметни и посочи:

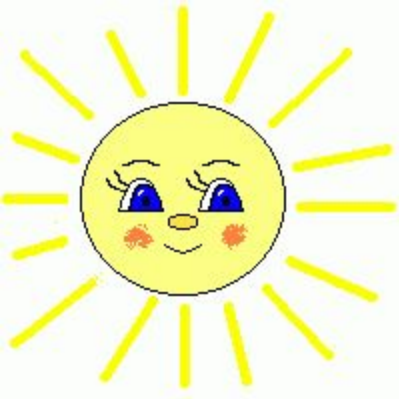

$$4 + 4 =$$

8

0

4

?

Пресметни и посочи:

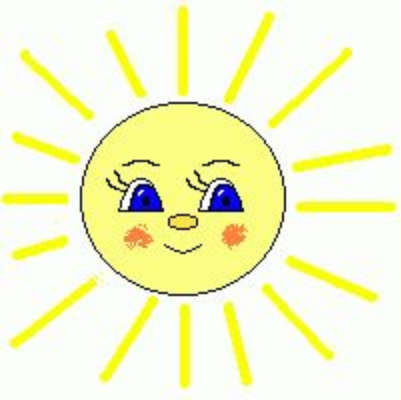

$$10 + 0 =$$

10

5

0

?

ресметни и посочи:

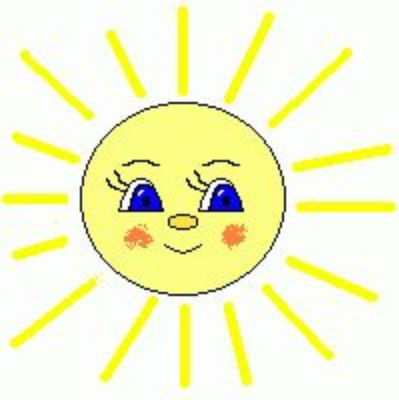

$6 - 4 =$

6

2

10

?

Пресметни и посочи:

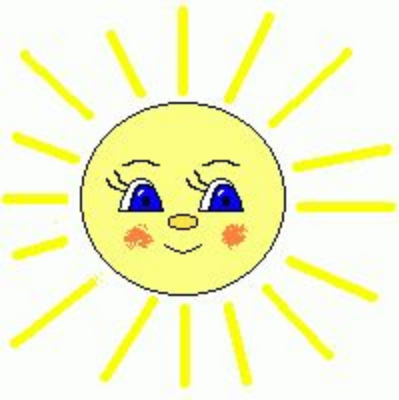

$$7 + 2 =$$

6

9

5

?

Пресметни и посочи:

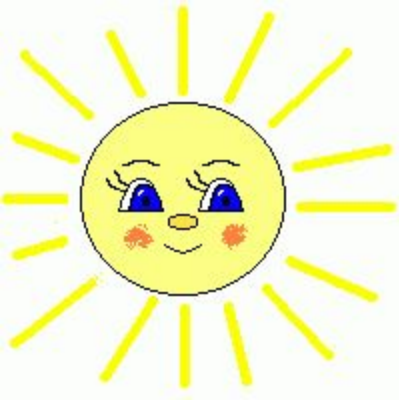

$$4 + 0 =$$

6

5

4

?

Пресметни и посочи:

$7 - 3 =$

10

3

4

?

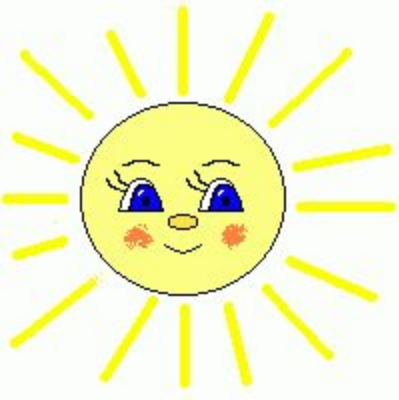

Пресметни и посочи:

$$2 + 7 =$$

6

9

5

?

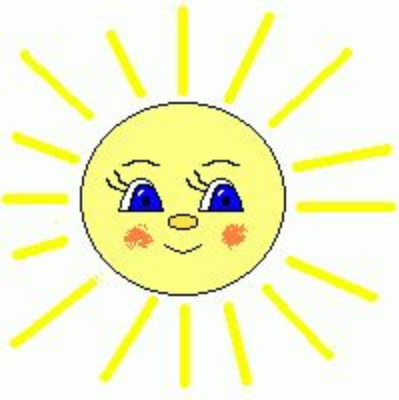

Пресметни и посочи:

$1 + 3 =$

6

5

4

?

Пресметни и посочи:

$6 + 2 =$

6

7

8

?

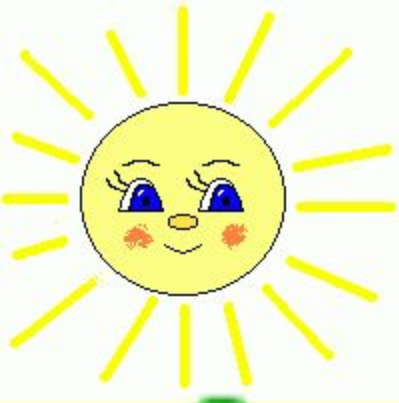

Пресметни и посочи:

$5 + 5 =$

10

0

5

?

$$3 + 2 = \square$$

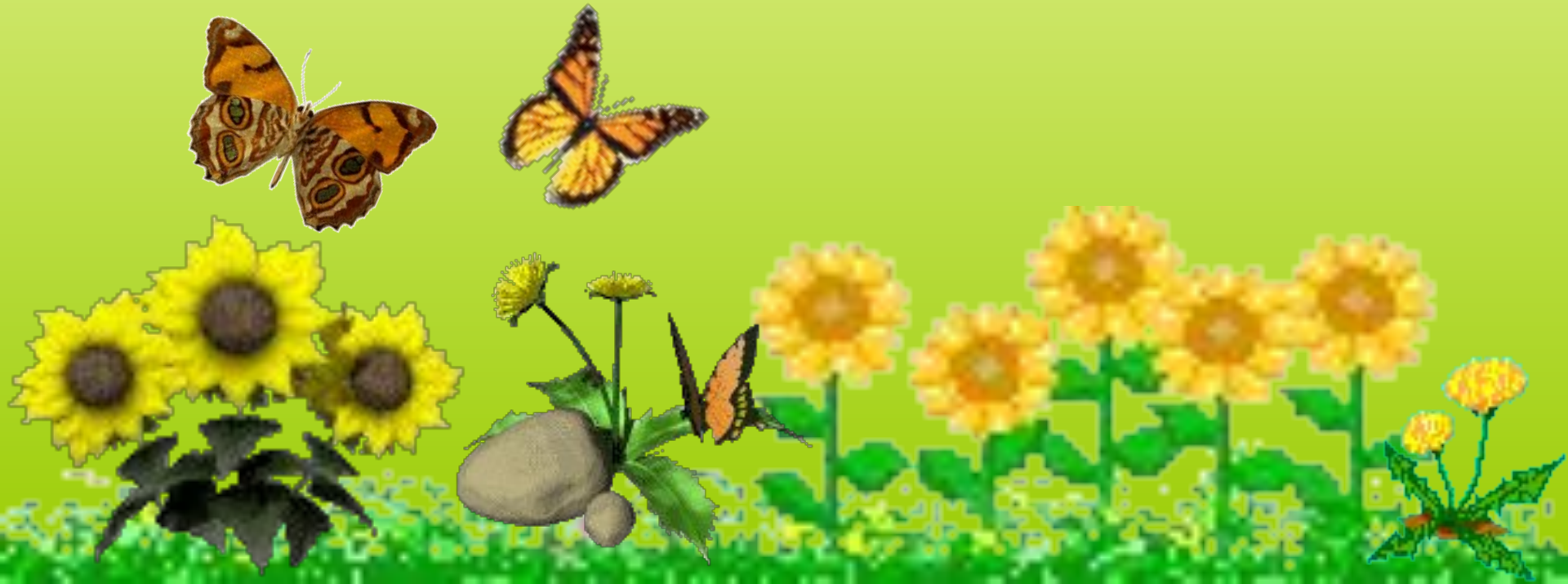

$$8 - 2 =$$

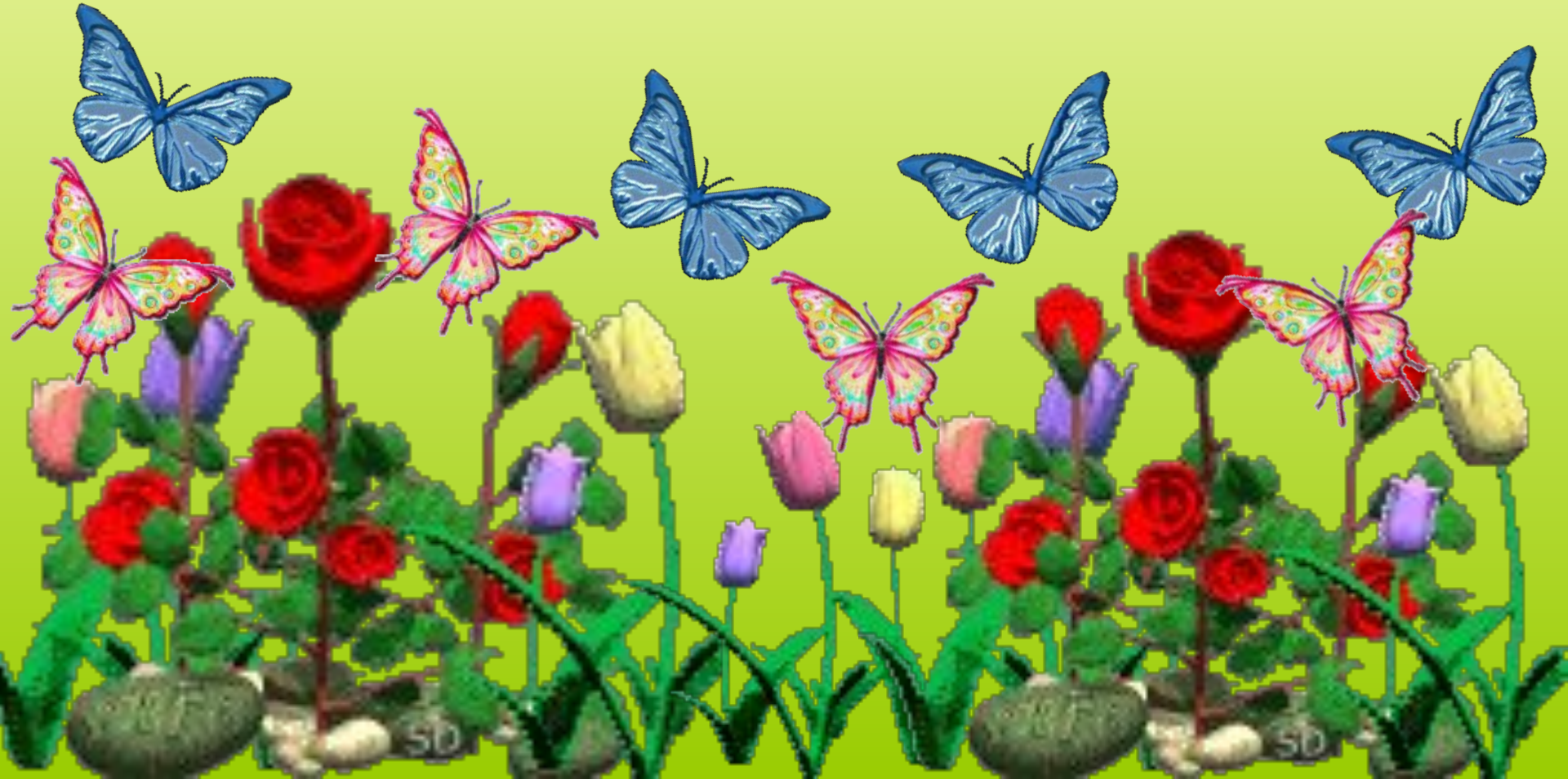

$$5 + 4 = \square$$

$7 - 6 =$

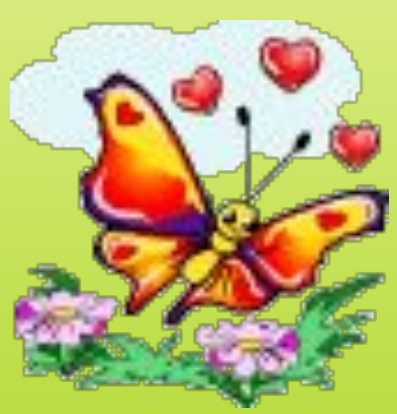
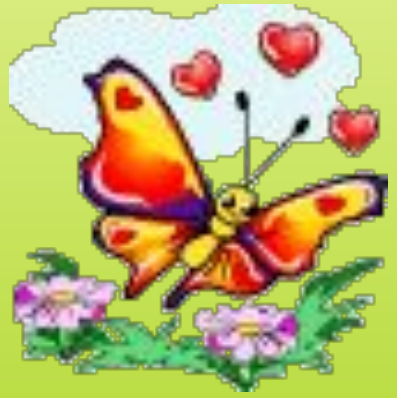
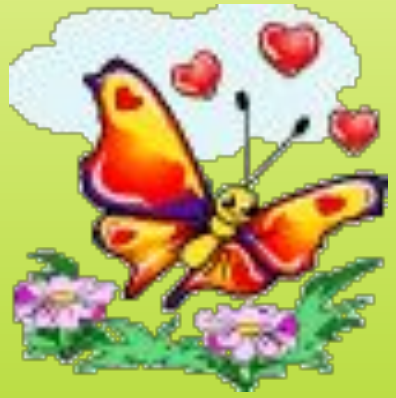
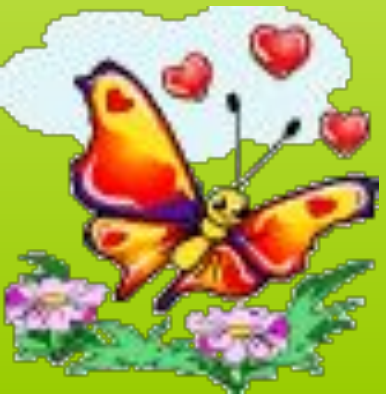
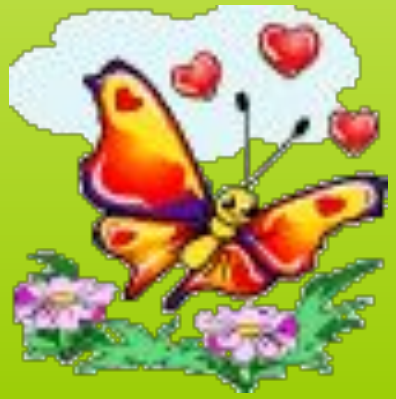
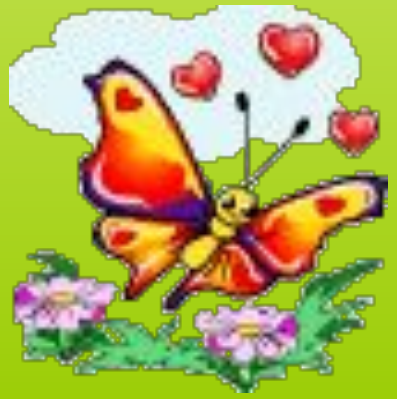
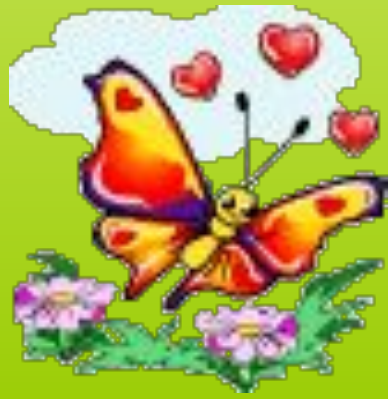

$$4 + 4 = \square$$

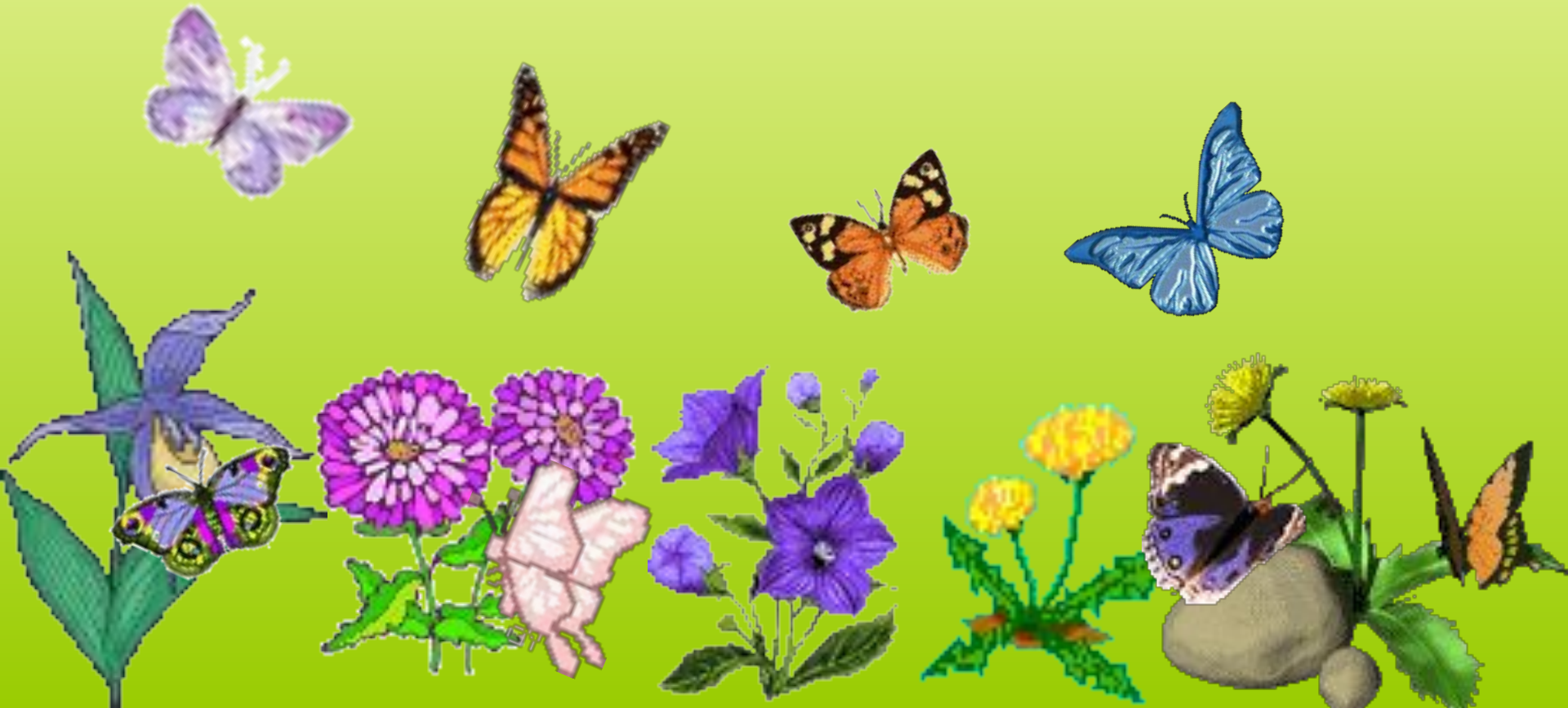

$$10 + 0 = \square$$

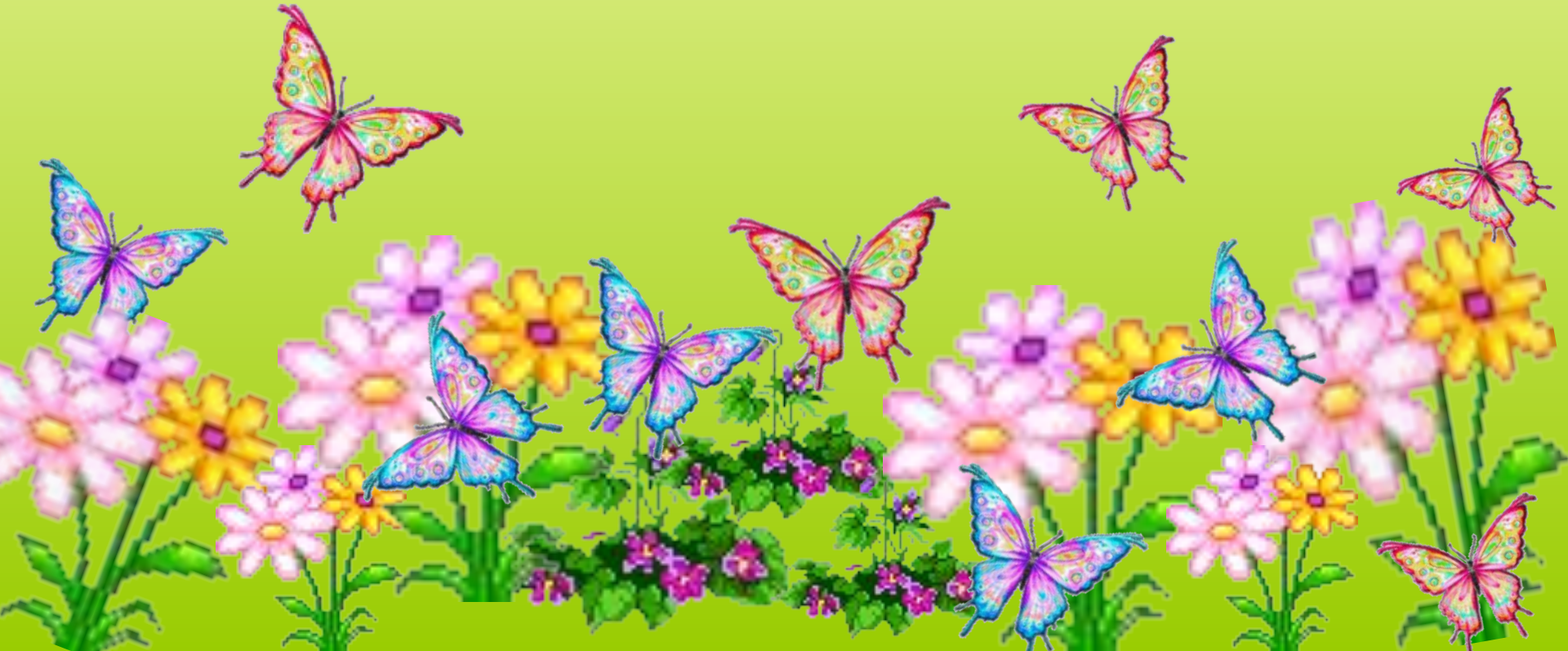

$6 - 4 =$ ☐

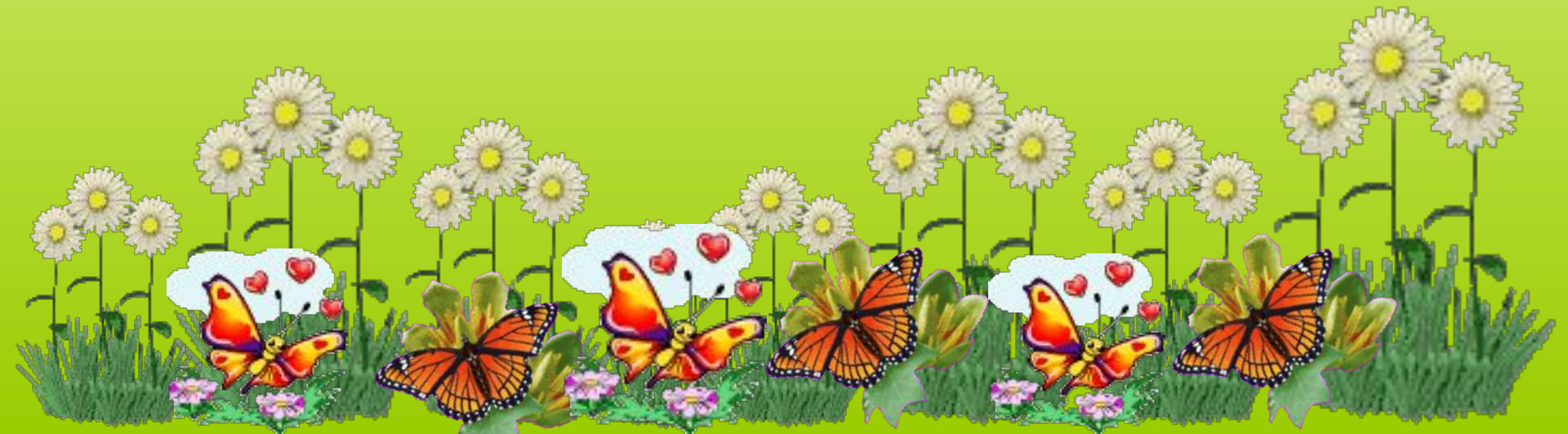

$$7 + 2 = \square$$

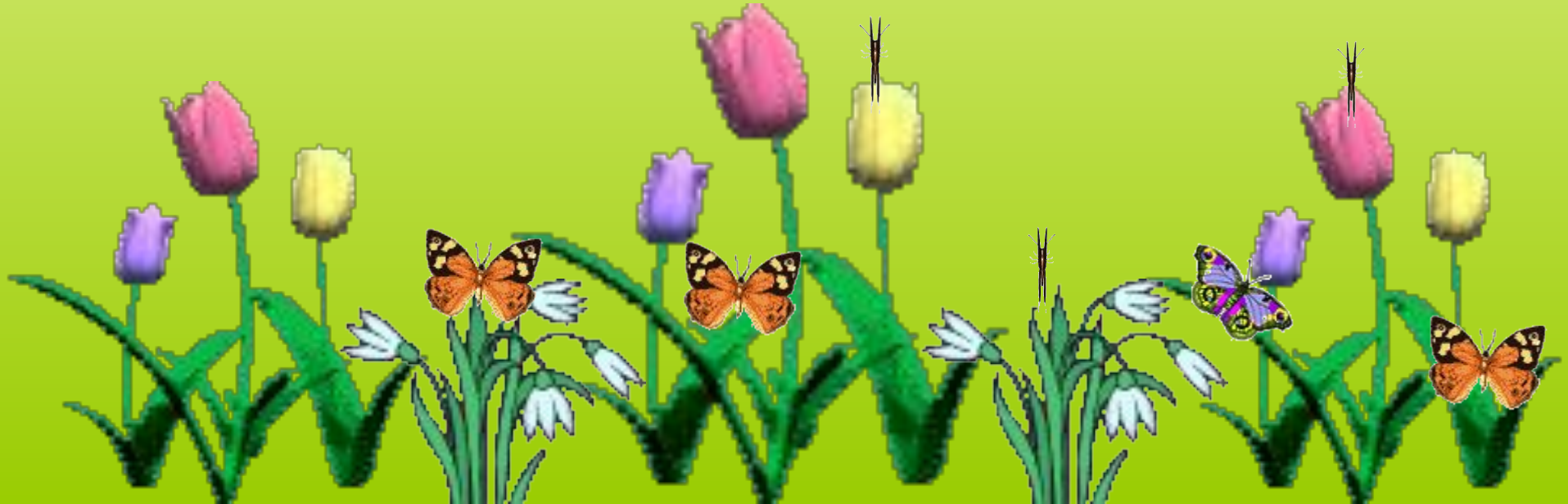

$$4 + 0 = \square$$

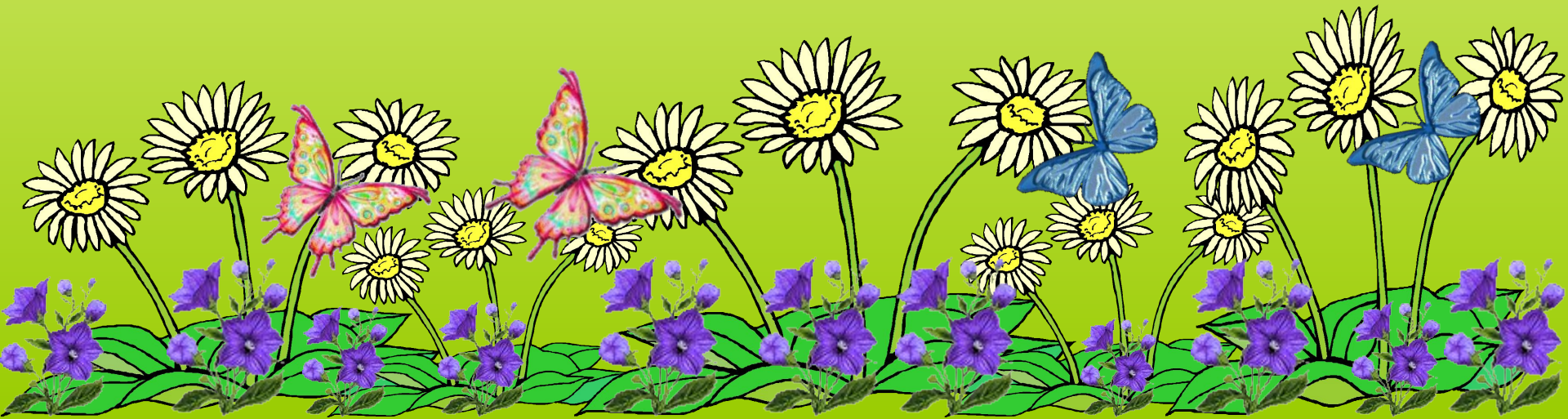

$7 - 3 =$ ☐

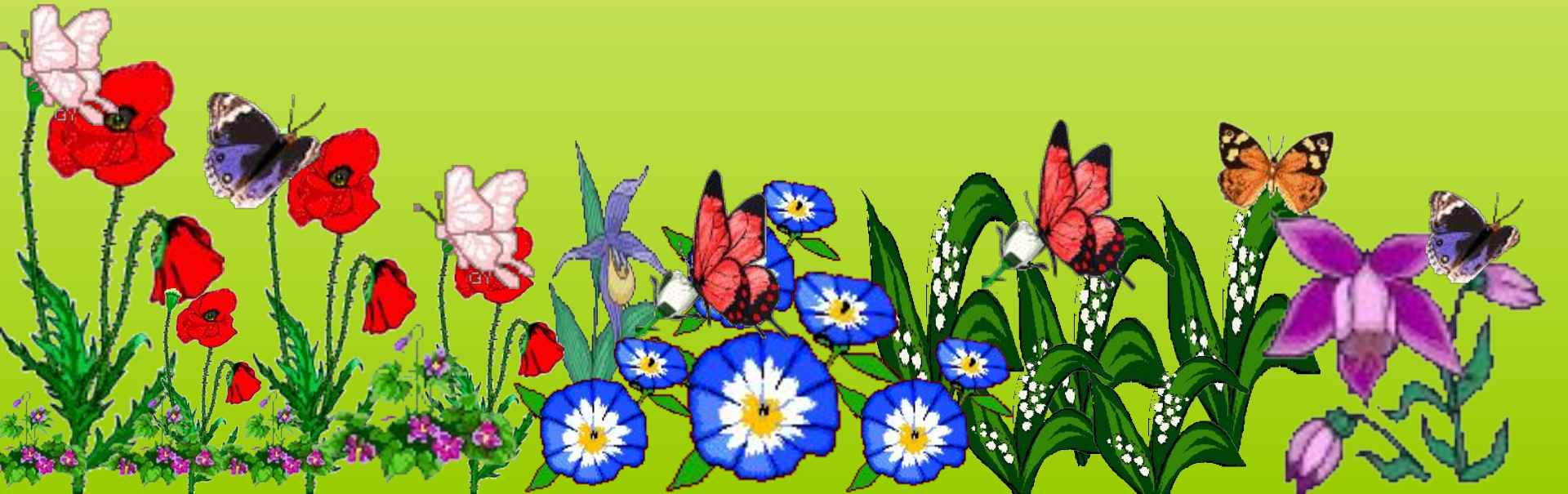

$$2 + 7 = \square$$

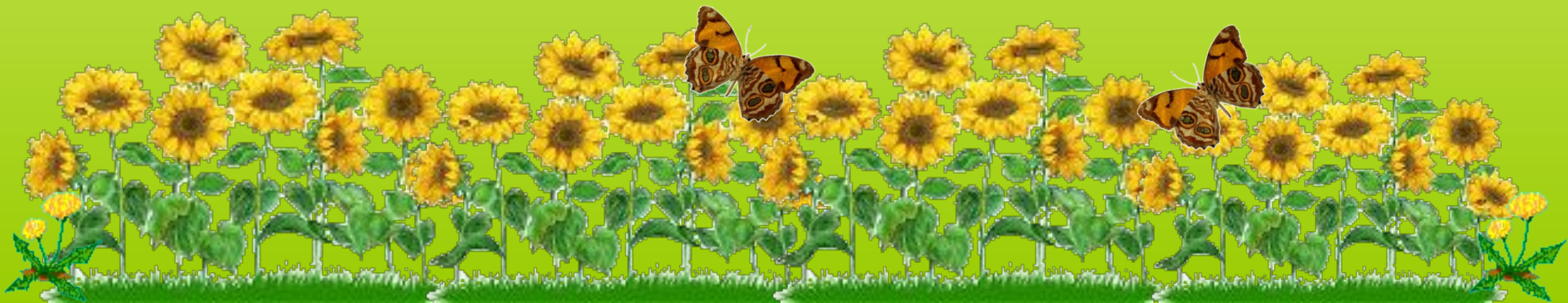

$$1 + 3 = \square$$

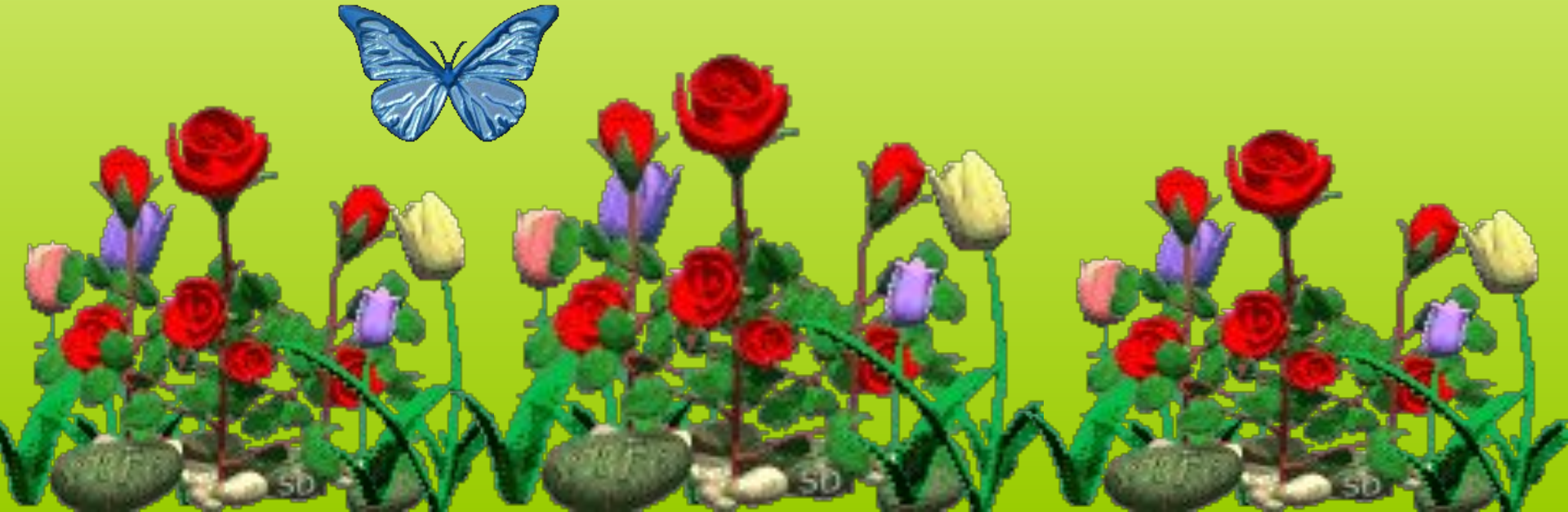

$$6 + 2 = \square$$

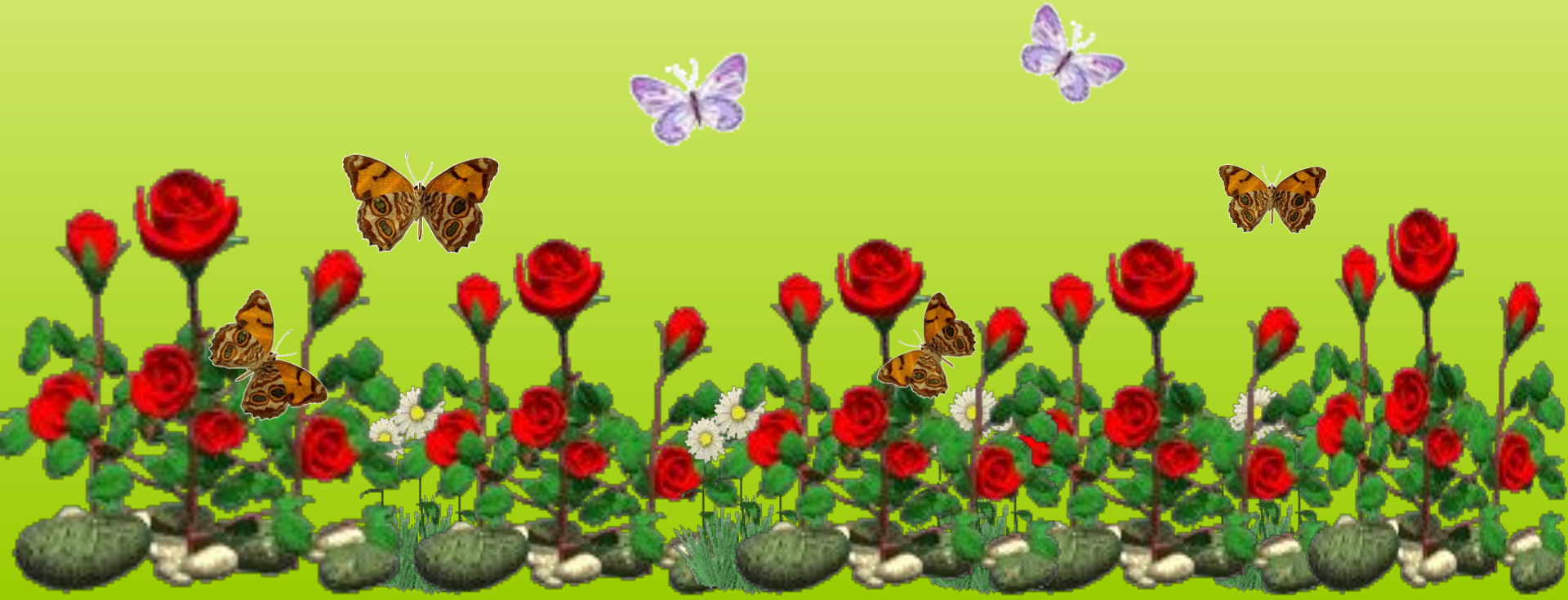

$$5 + 5 = \square$$

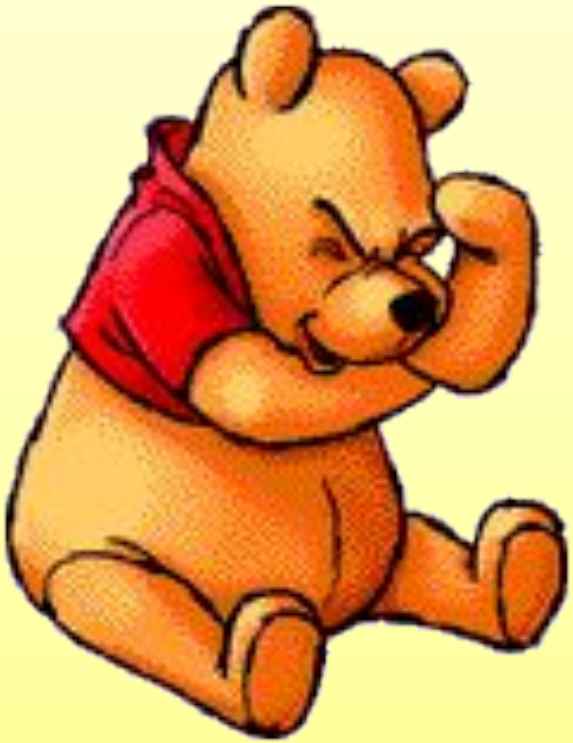

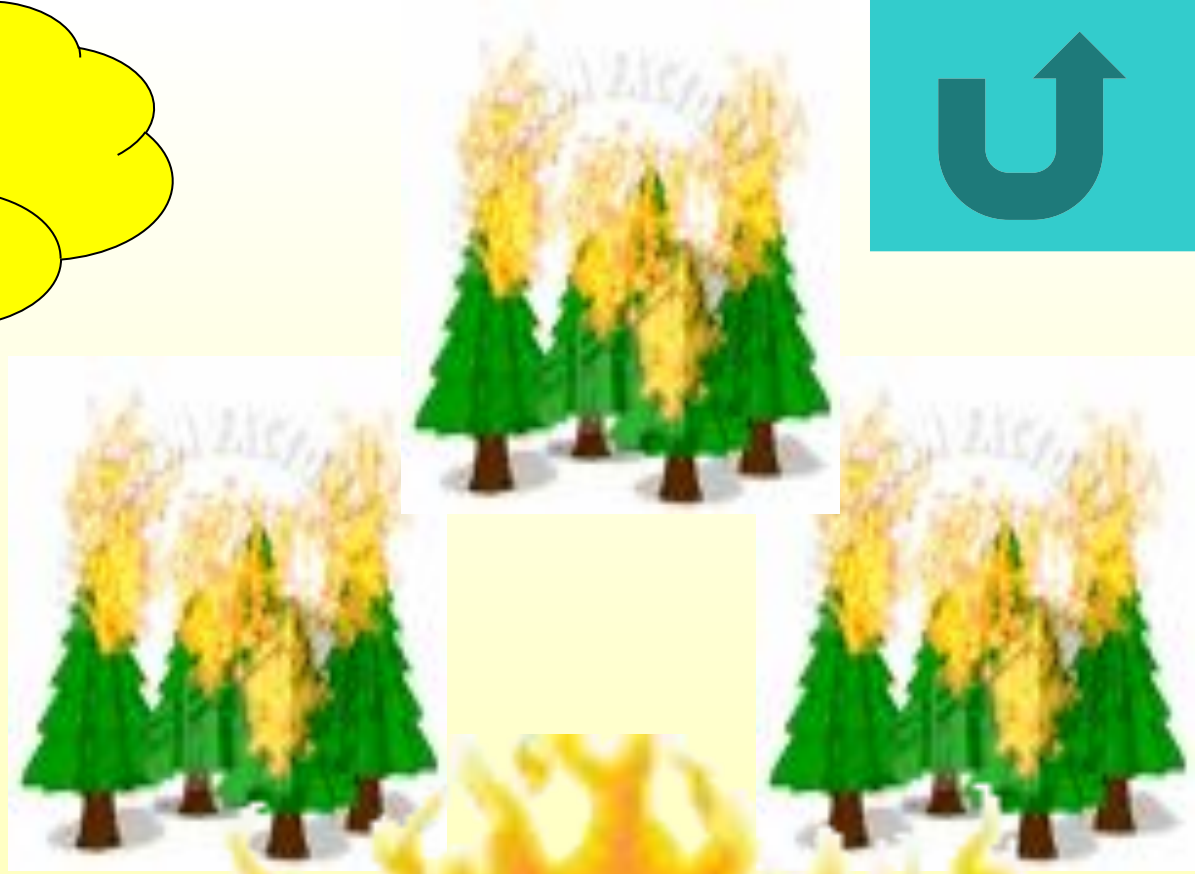

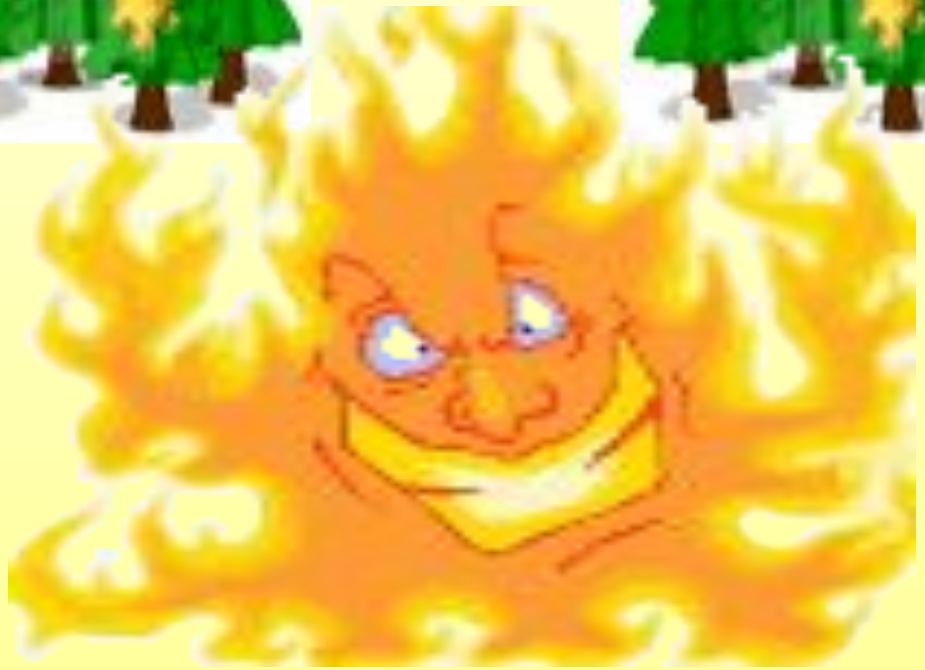

Помисли!

Благодаря!

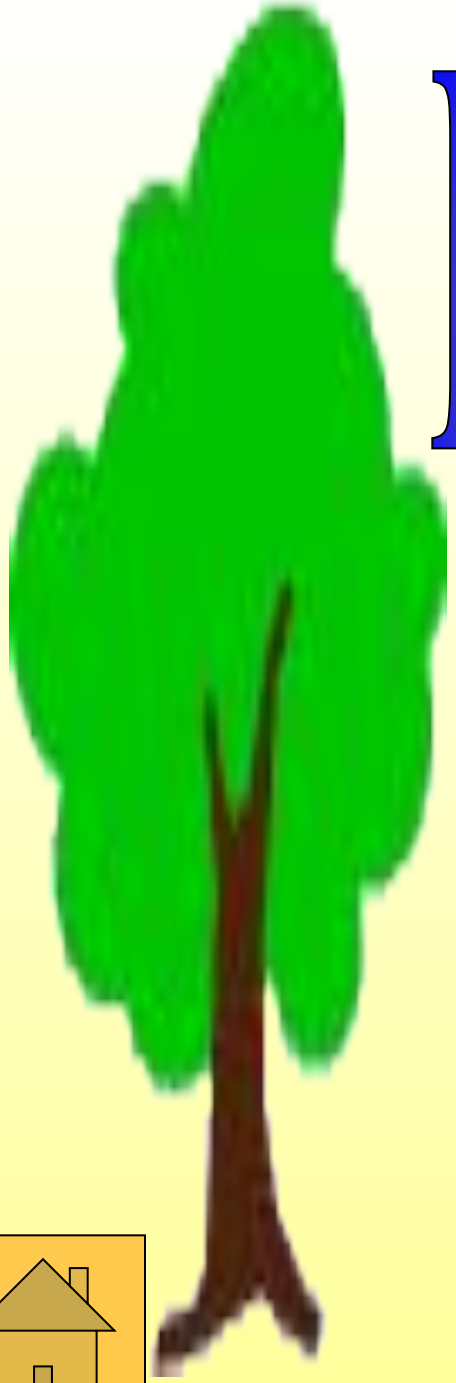

Имам вече своя гора!

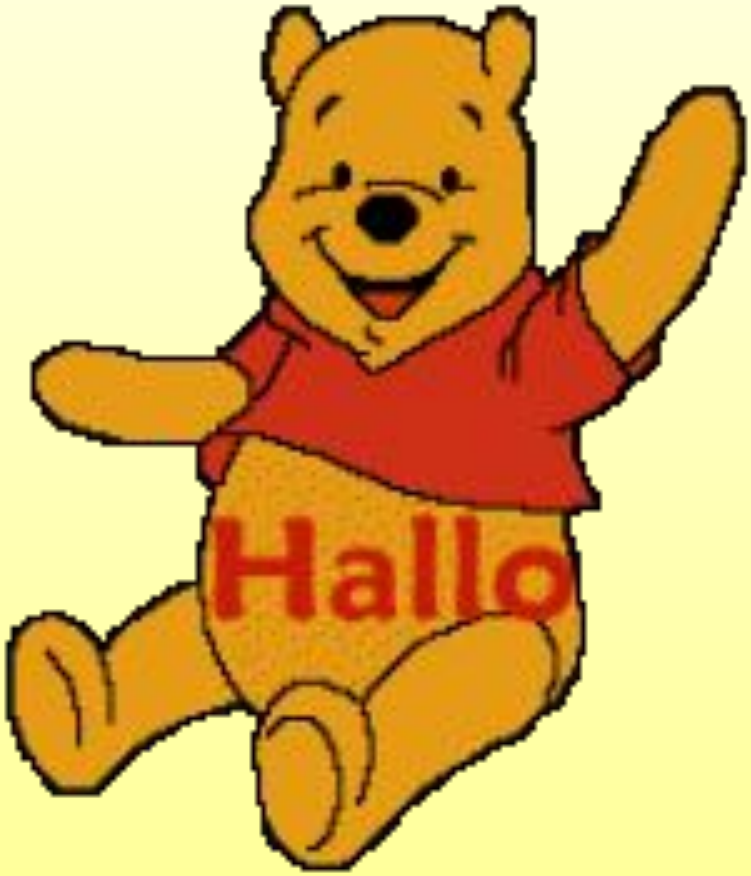