Час весёлой математики

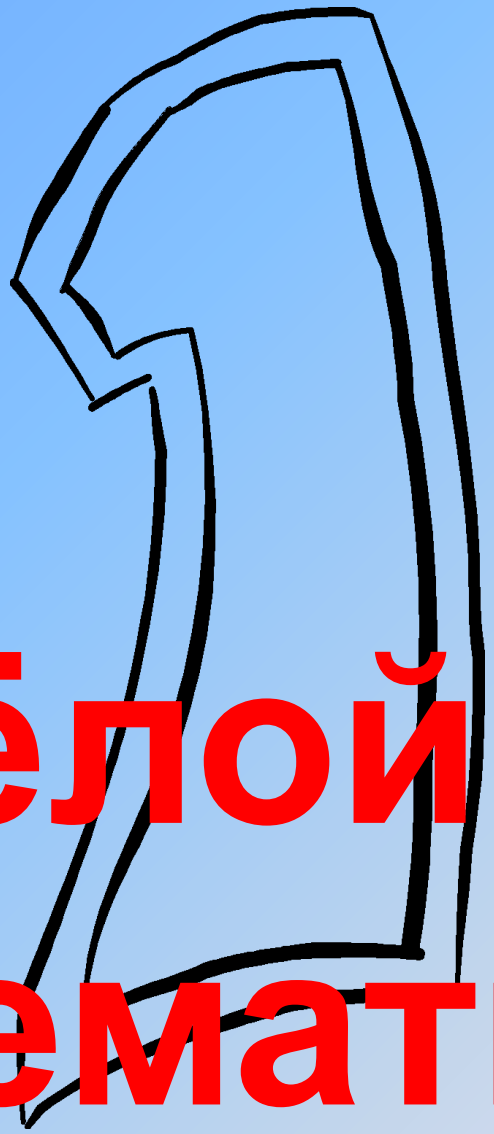

1
3
4
5
7
8
9
10
12

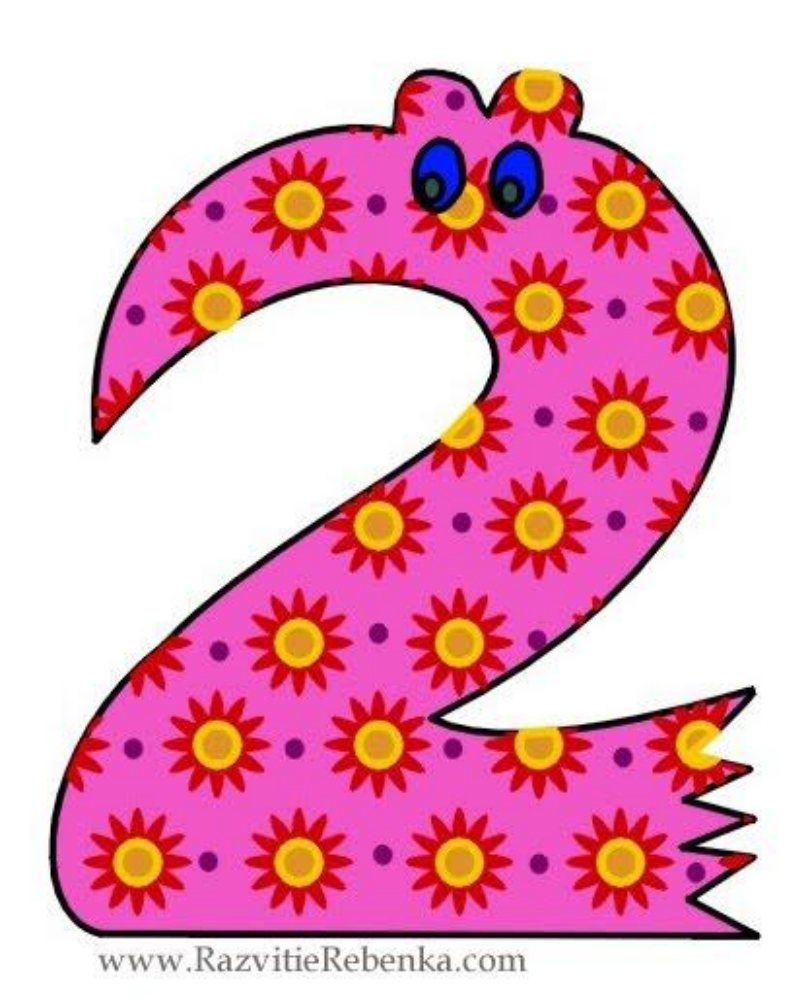
www.RazvitieRebenka.com

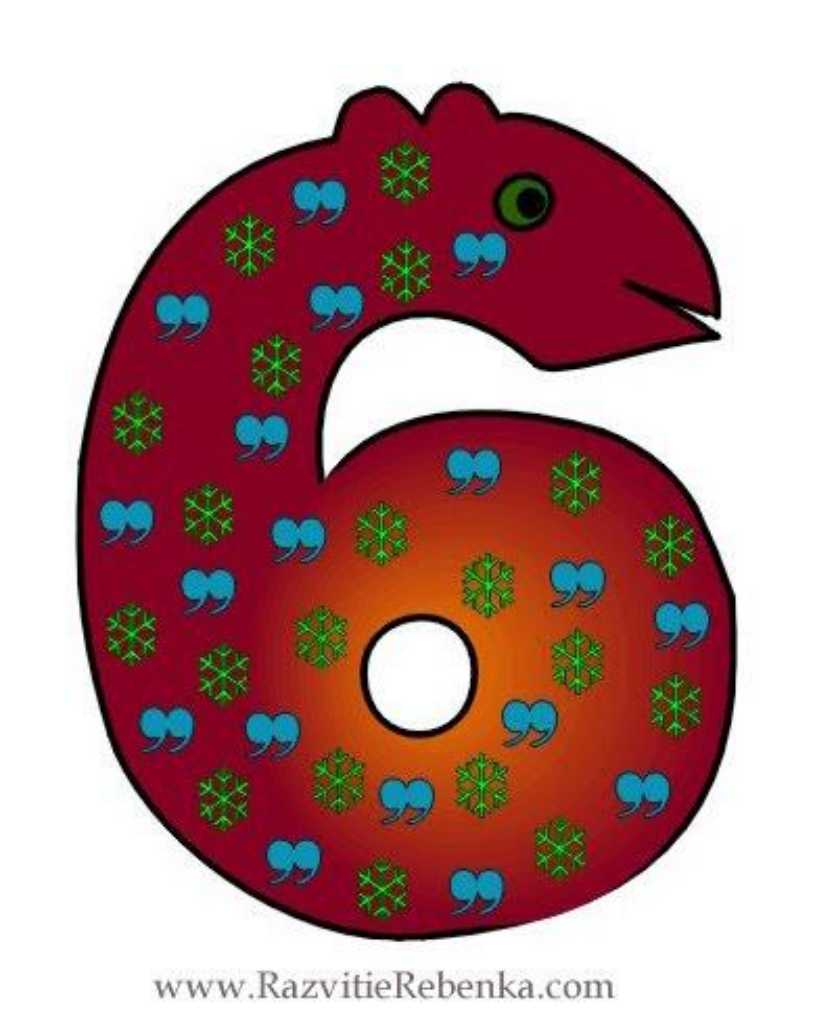
www.RazvitieRebenka.com

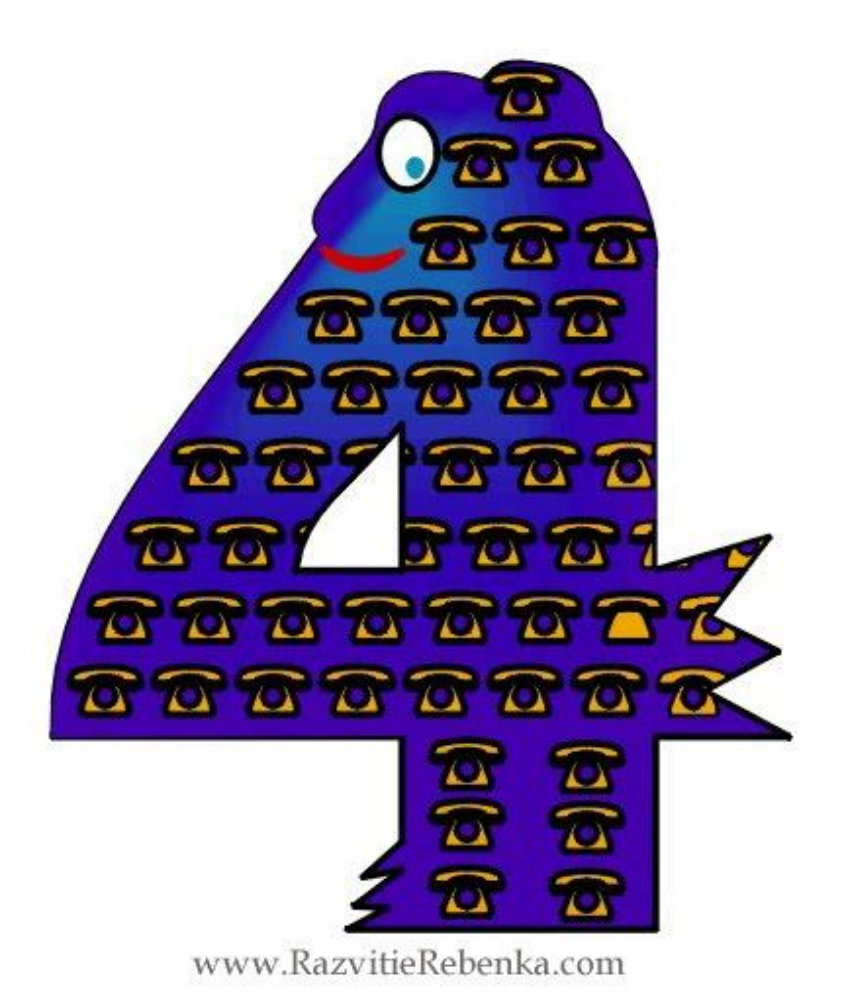
www.RazvitieRebenka.com

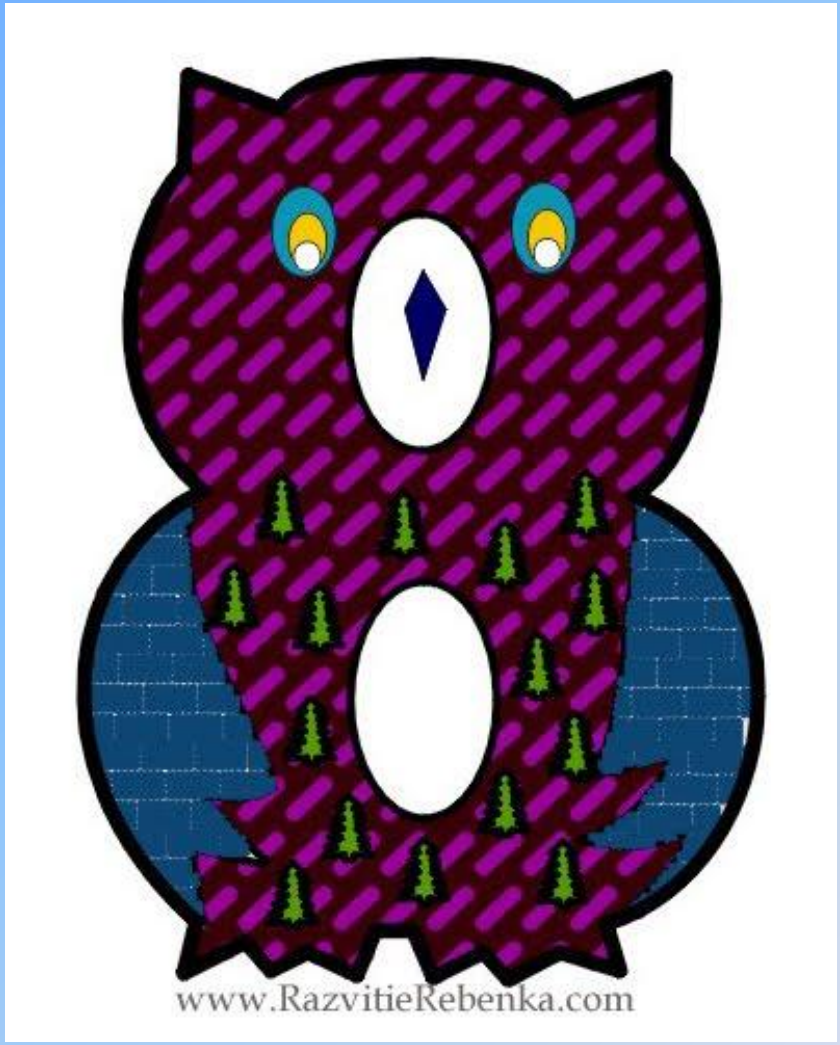
www.RazvitieRebenka.com

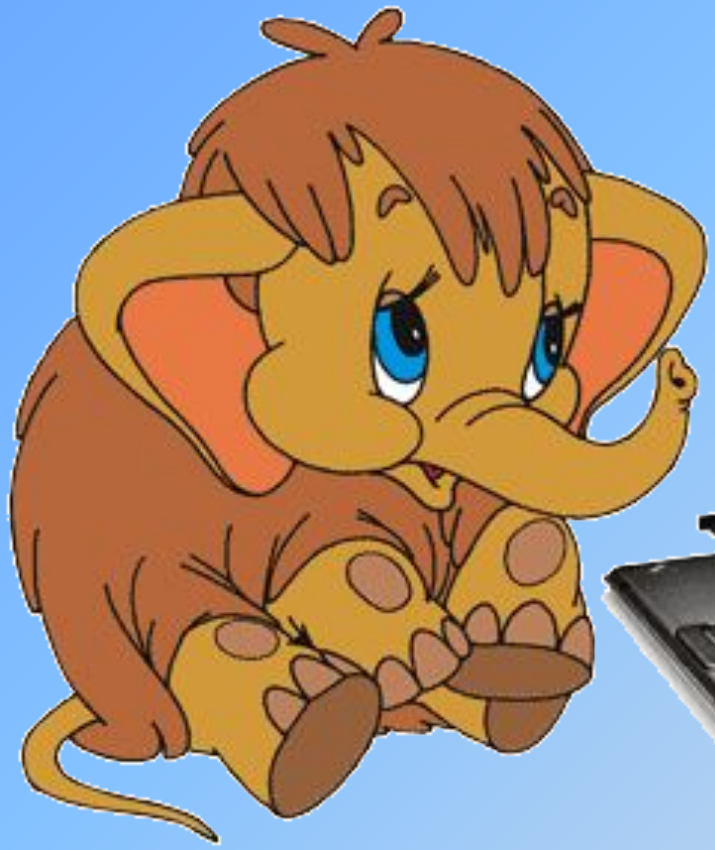

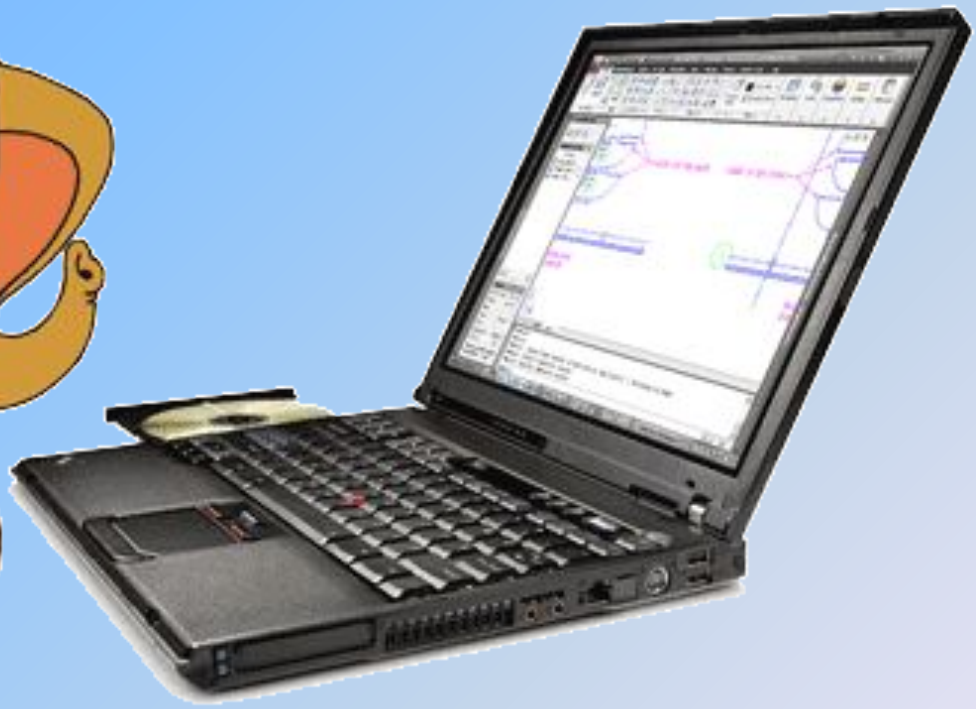

I II III

1 2 3

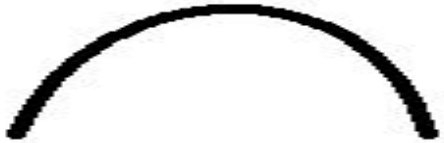

10

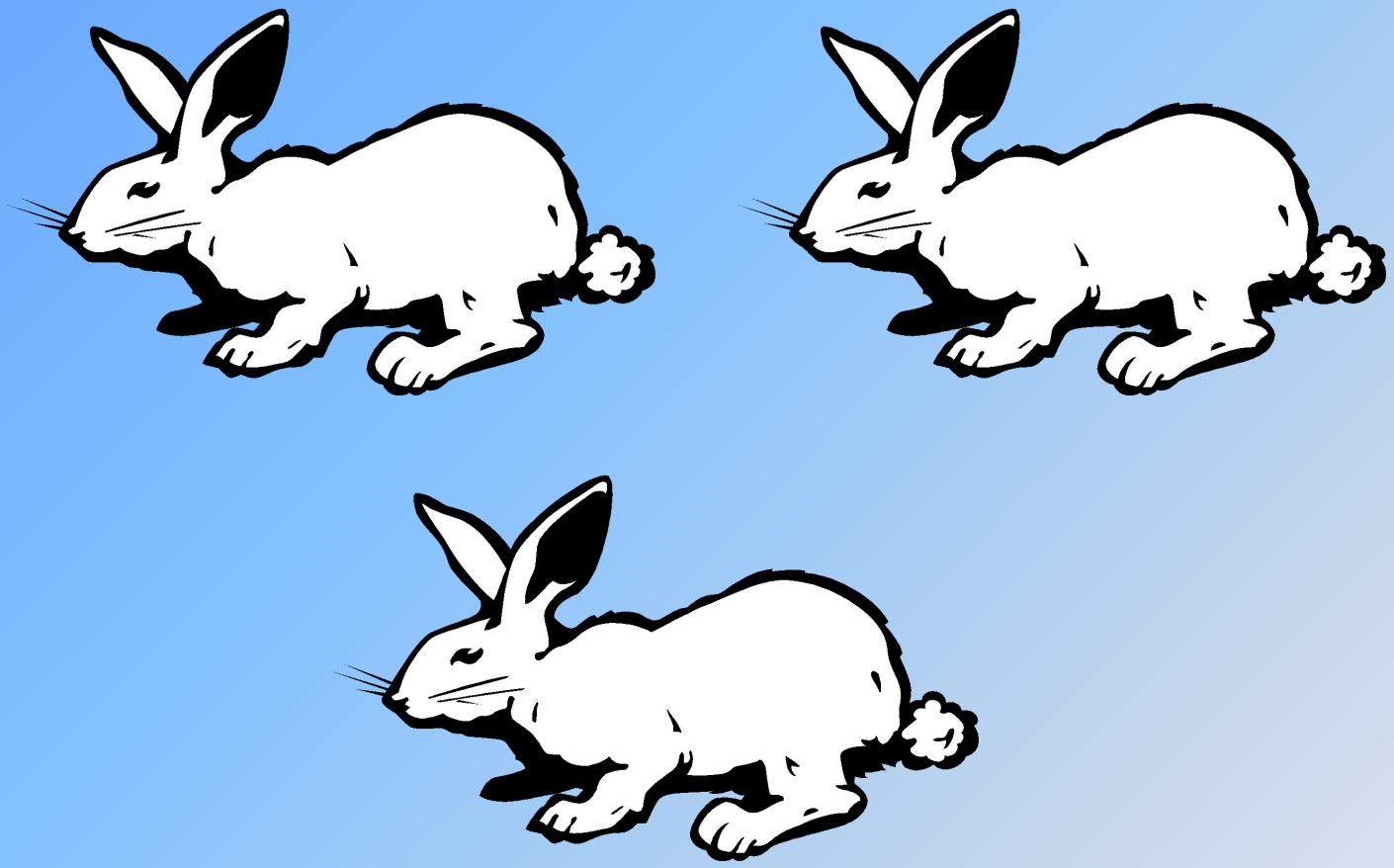

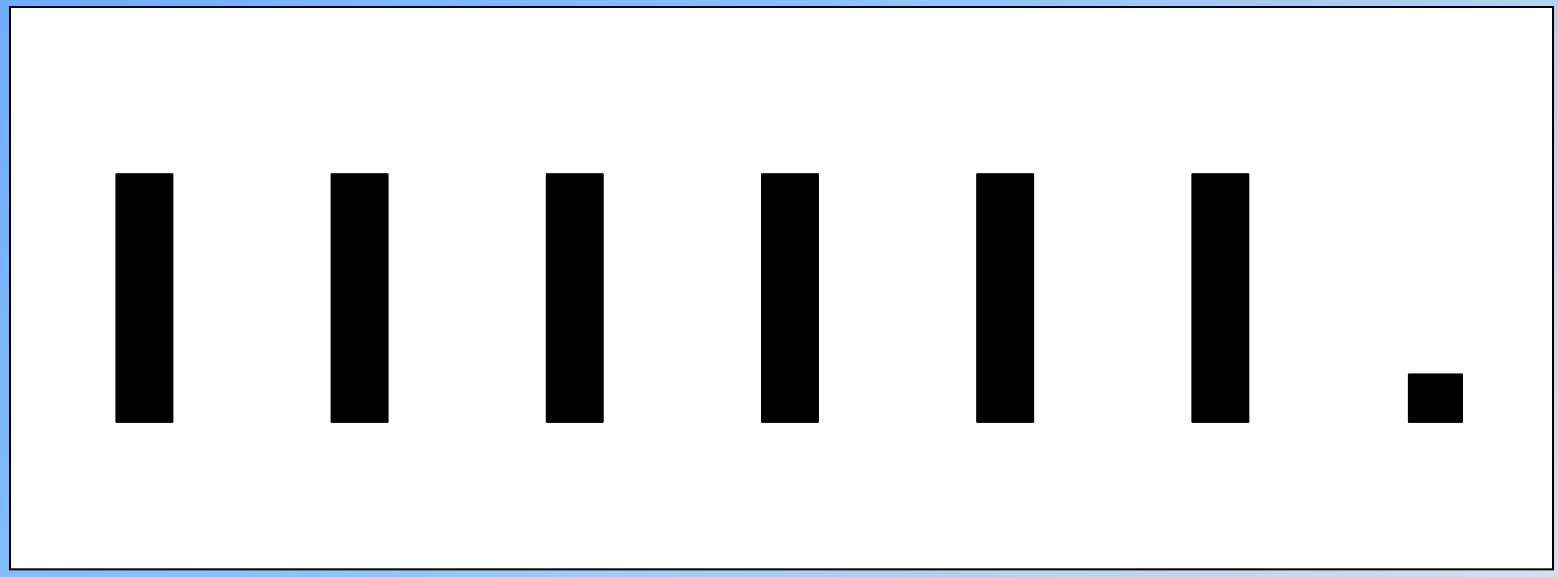

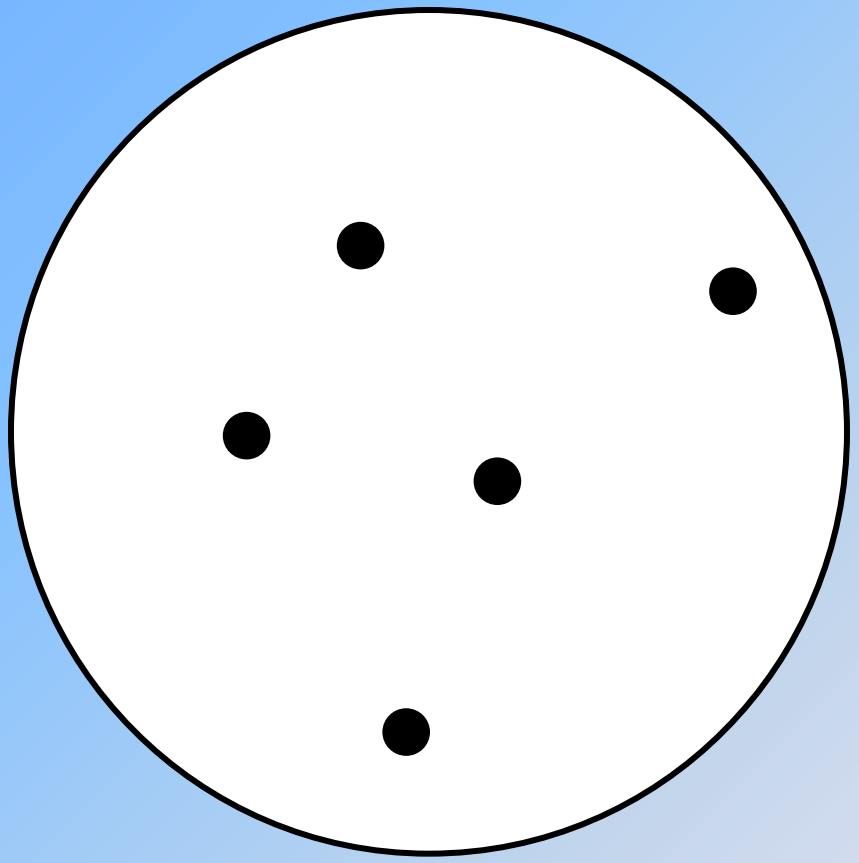

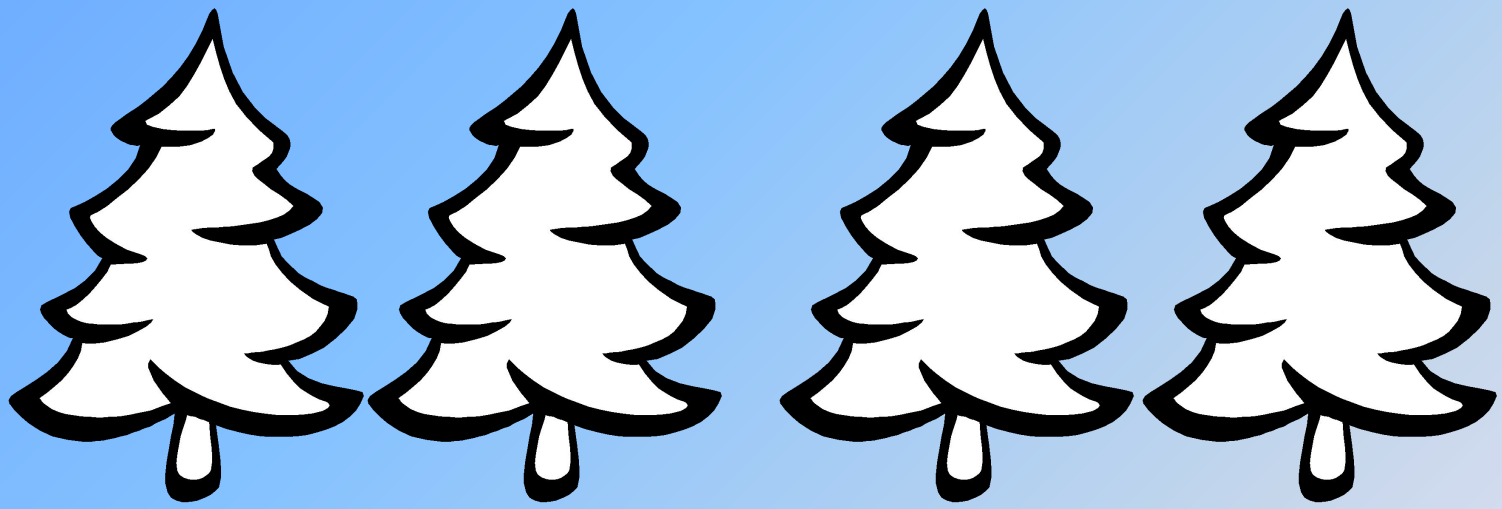

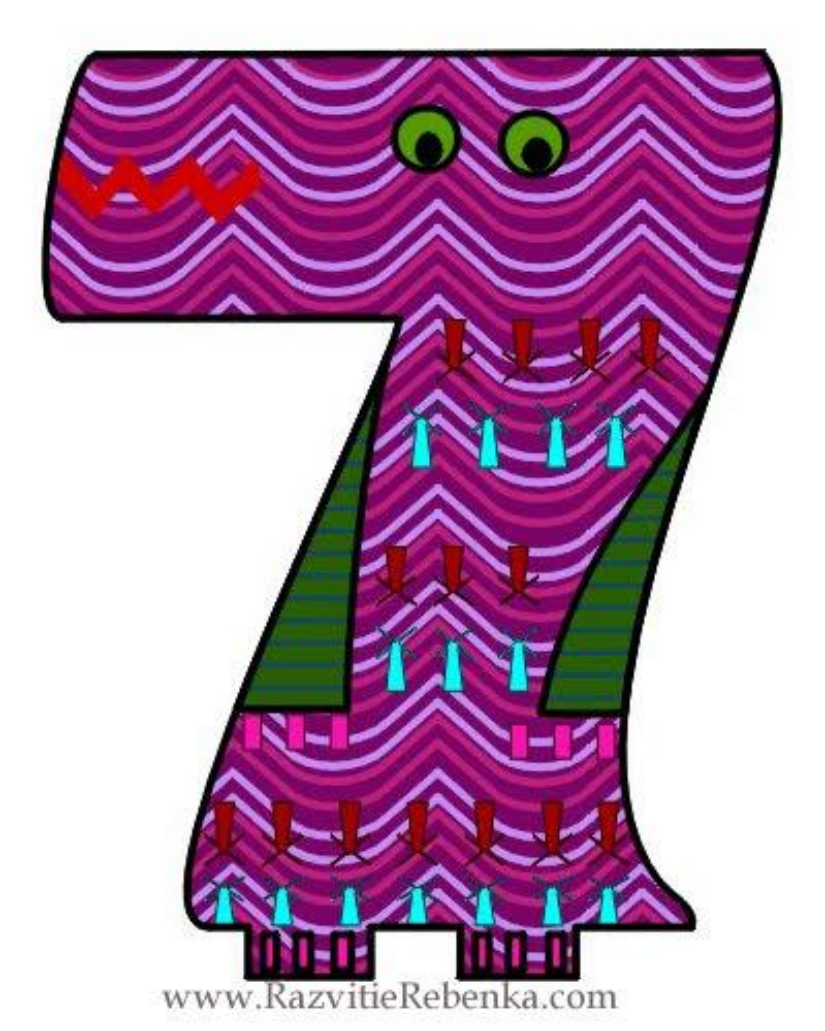
www.RazvitieRebenka.com

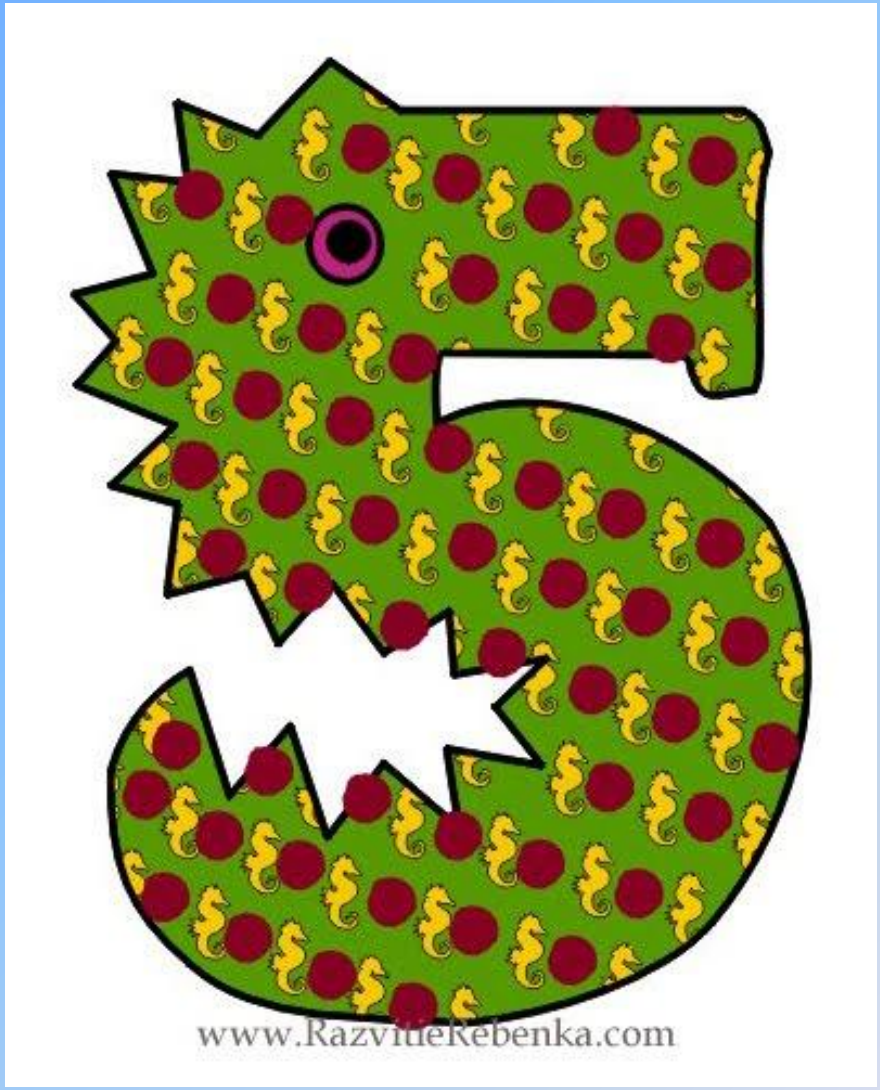
www.RazvitieRebenka.com

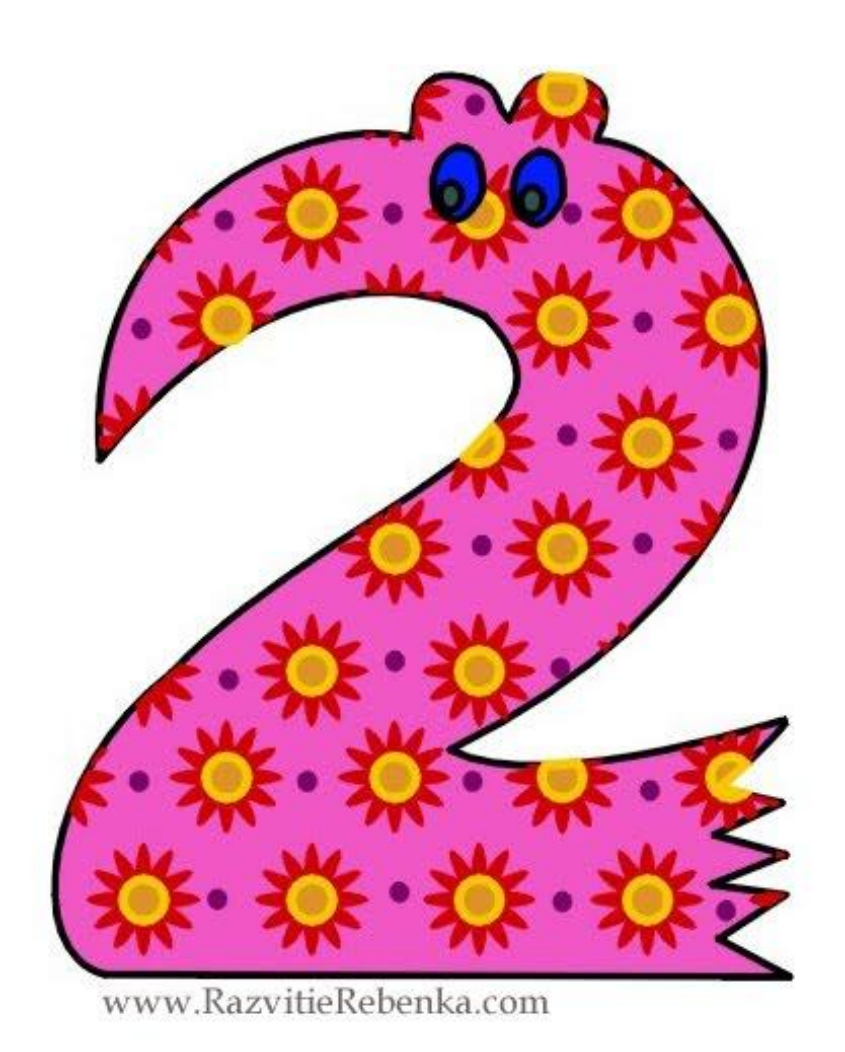
www.RazvitieRebenka.com

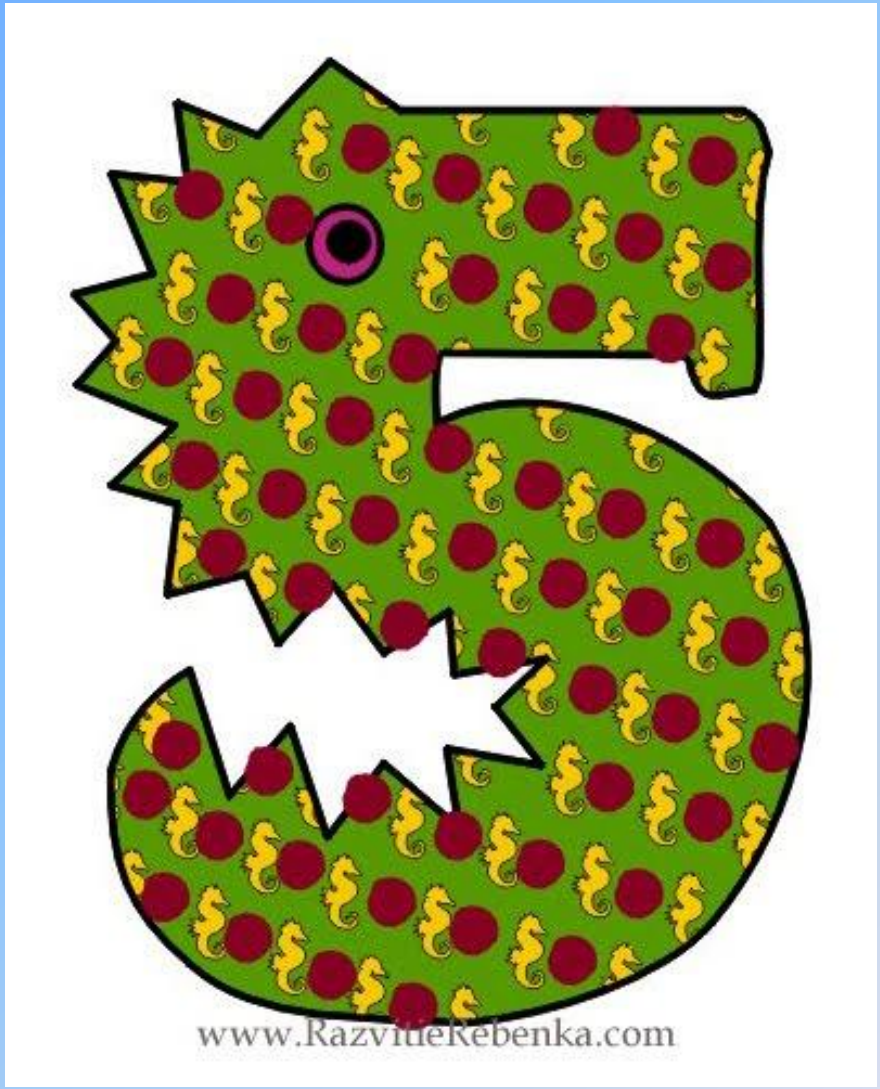
www.RazvitieRebenka.com

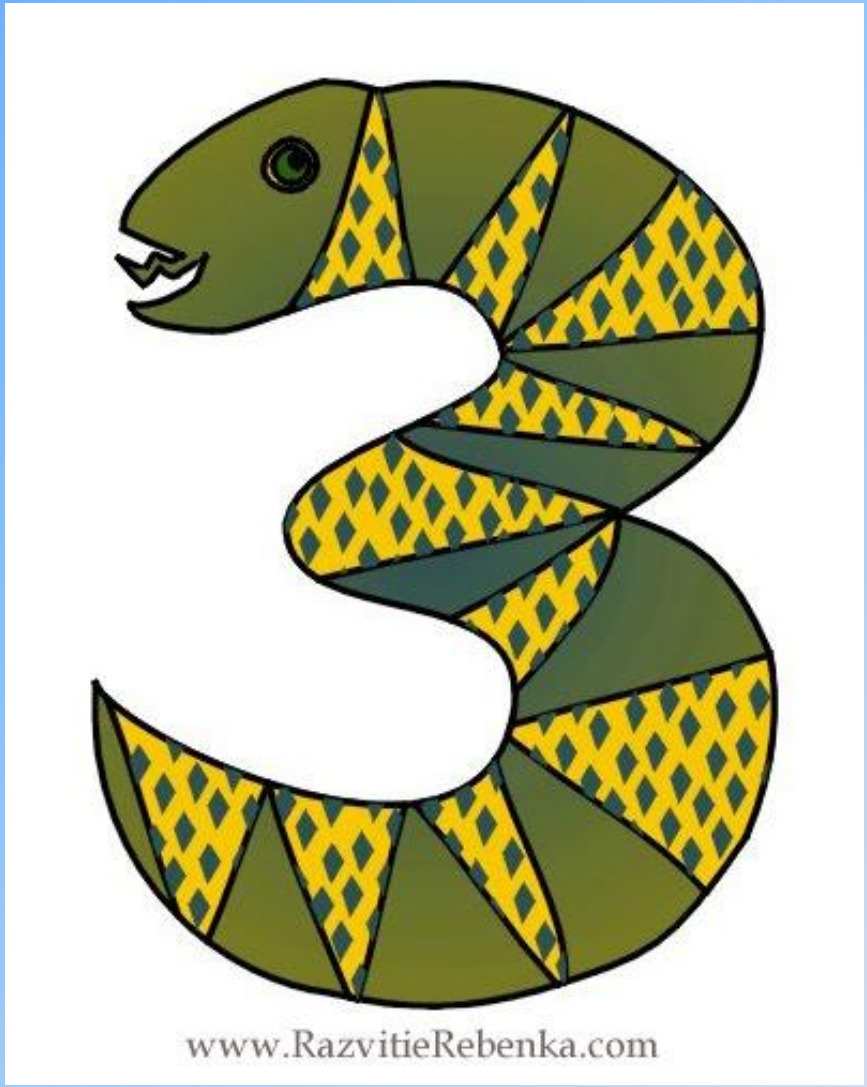
www.RazvitieRebenka.com

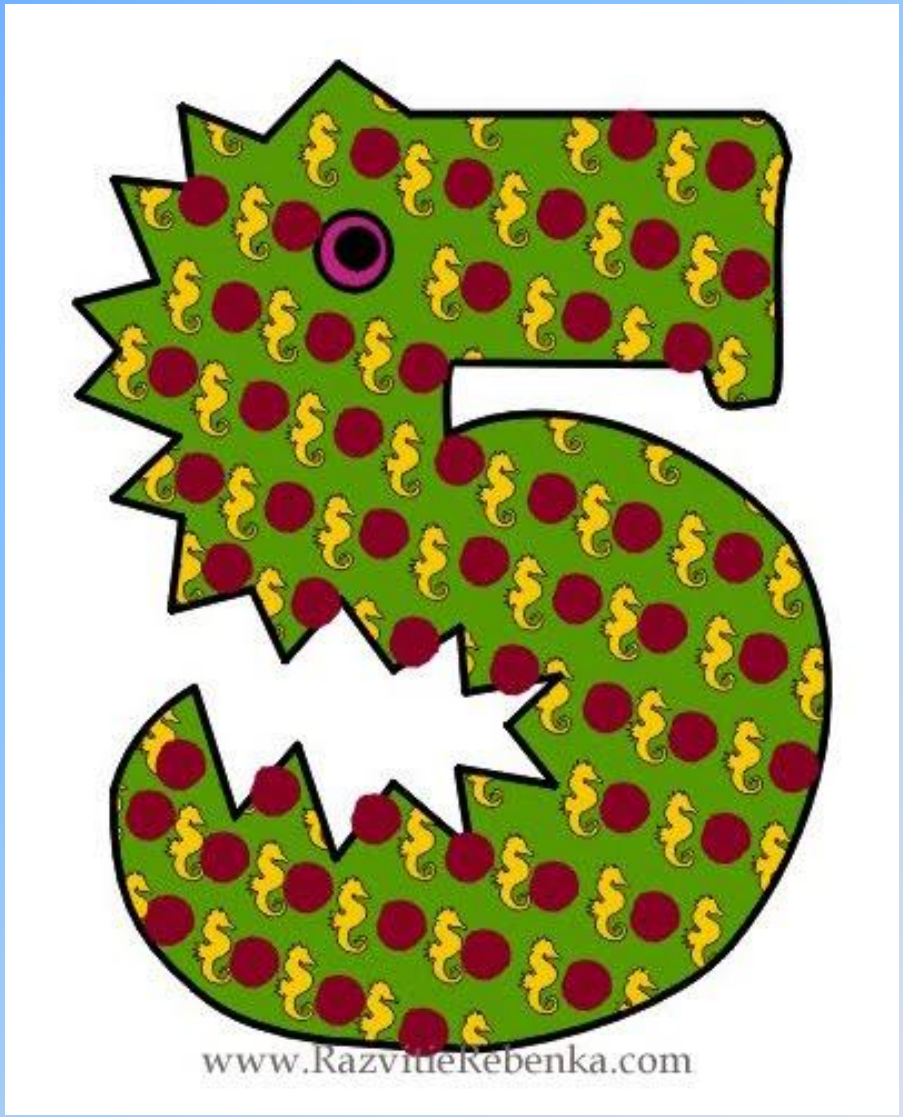
www.RazvitieRebenka.com

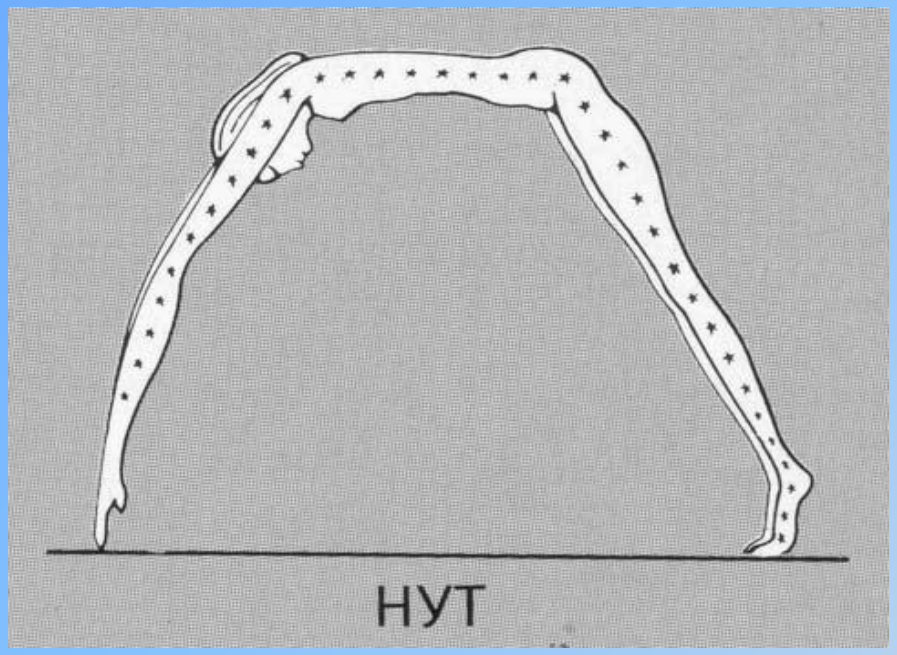

$$1+2+2+3+2= 10$$

10

100 РОЖ

С 3 ЖИ

7я

100 л

Заполните пропуски:

5 = ☐ + 1

8 = 3 + ☐

9 = ☐ + 8

5 – 3 = ☐

4 + 5 = ☐

2 + 8 = ☐

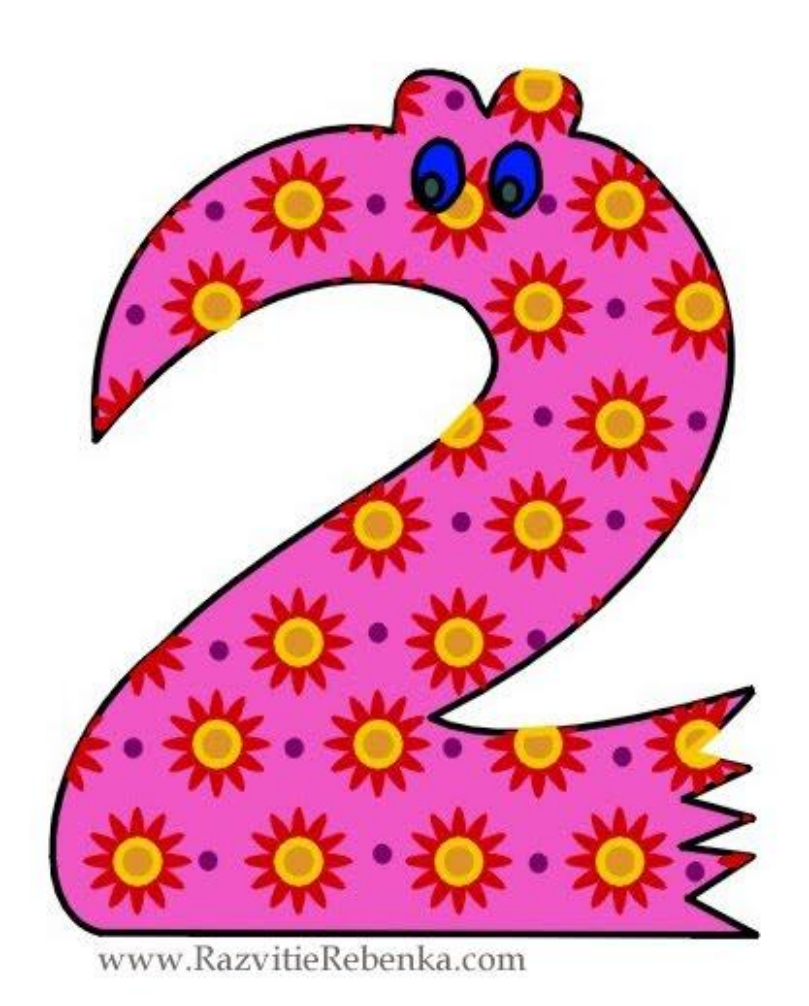
www.RazvitieRebenka.com

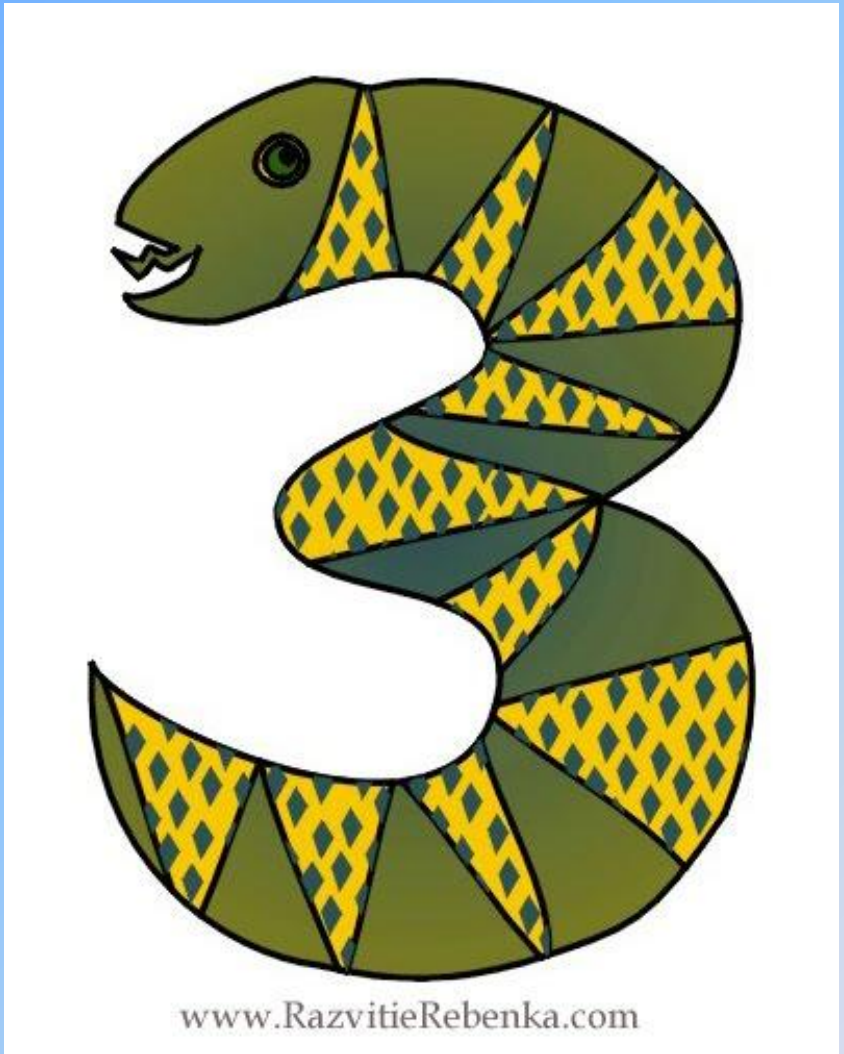
www.RazvitieRebenka.com

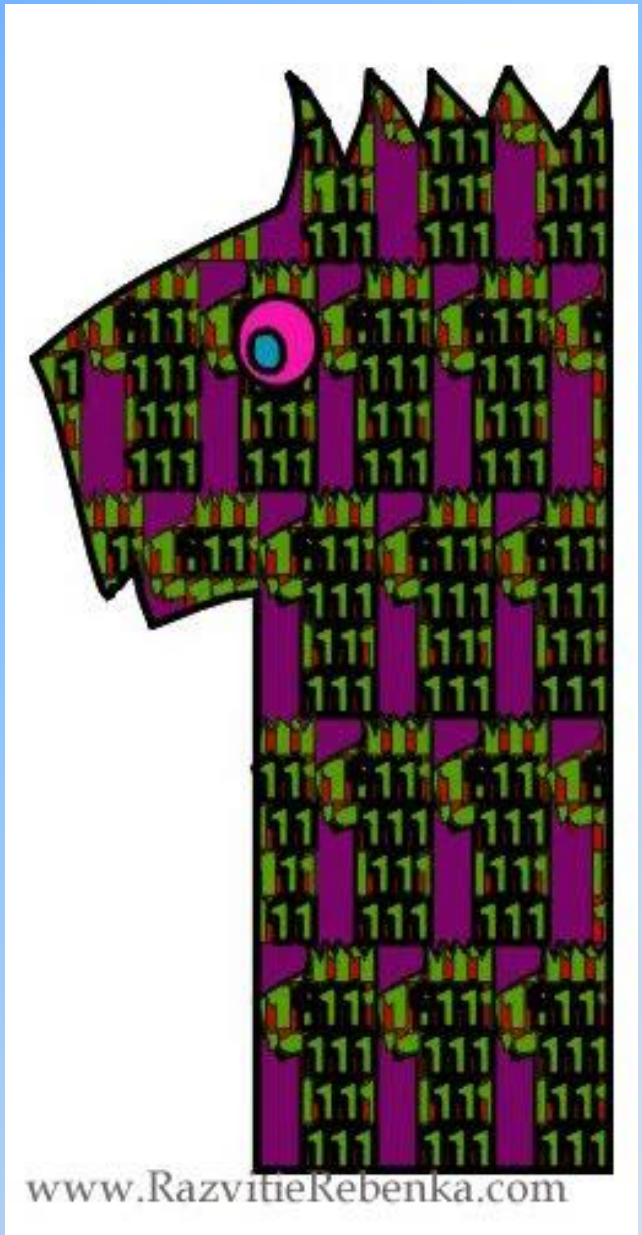
www.RazvitieRebenka.com

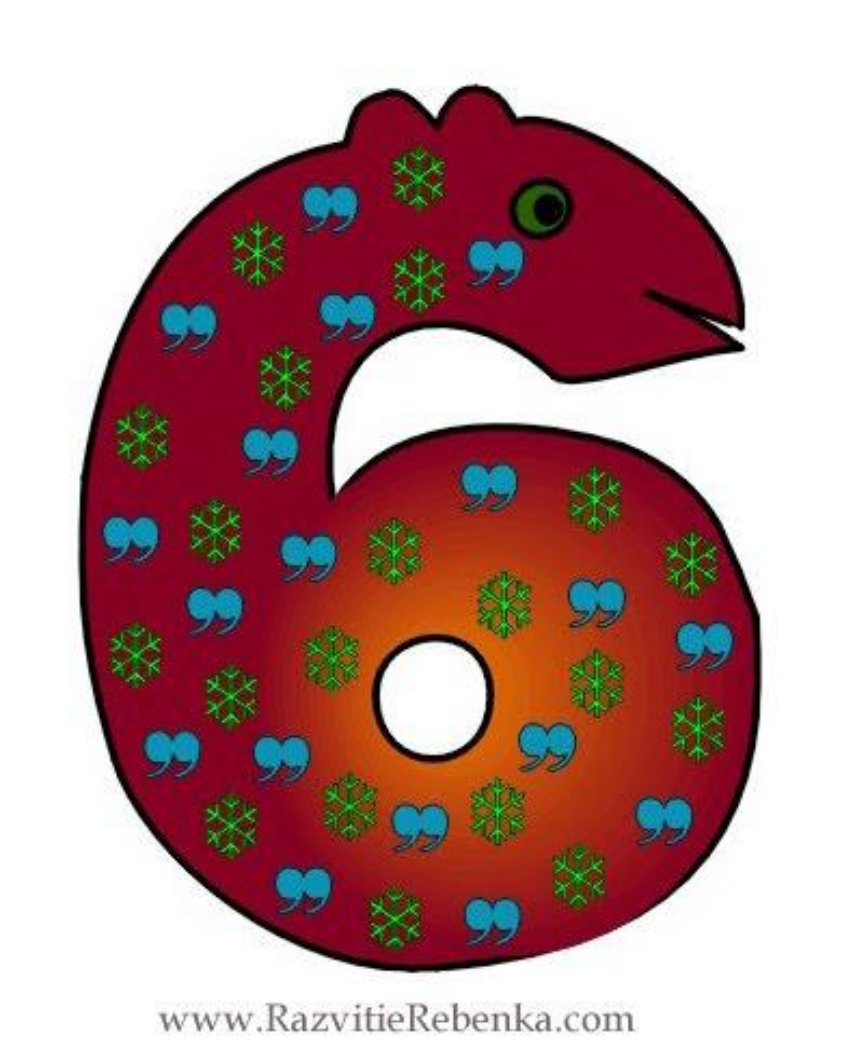
www.RazvitieRebenka.com

СПАСИБО ЗА РАБОТУ!

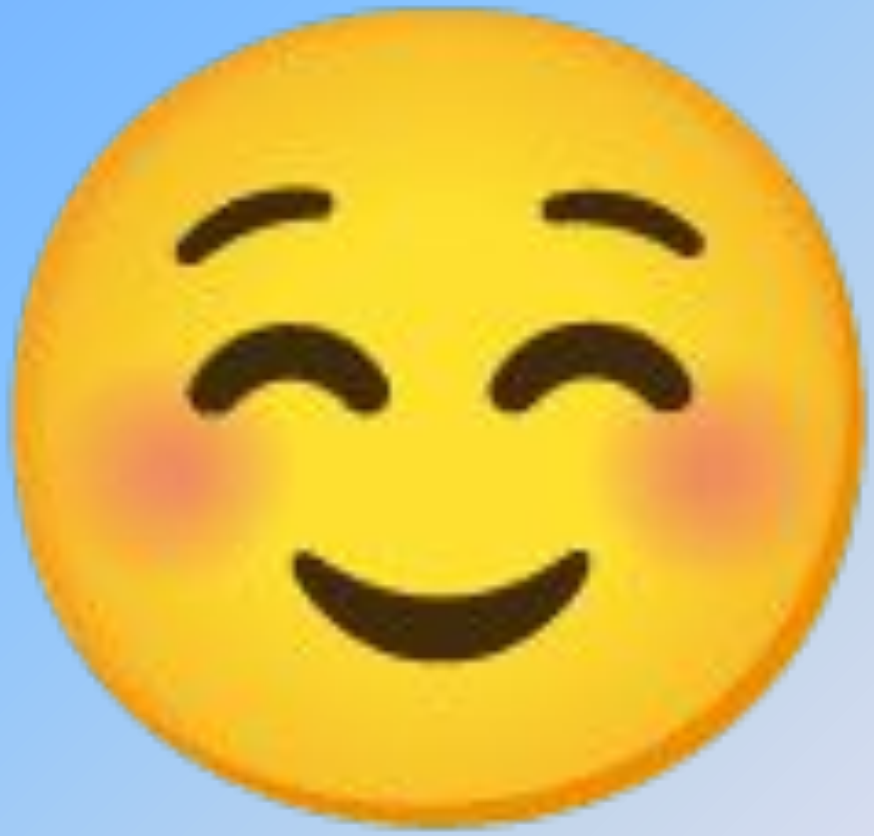