Математика 1 класс
Табличные случаи сложения и вычитания
в пределах 10

Дидактическая игра
«Угадай ответ»

Анатольева Эльвира Васильевна
учитель начальных классов
МБОУ «Среднекибечская СОШ»
Канашского района ЧР

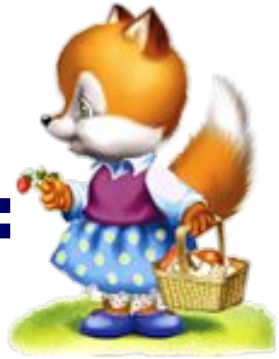

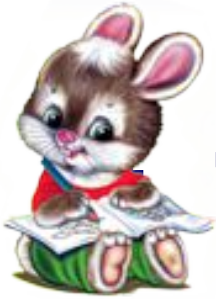

2 + 3 =

+ 4 = 8

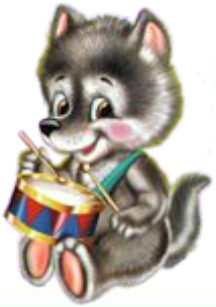

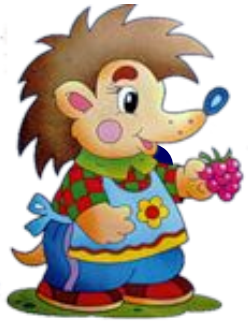

5 + 2 =

+ 3 = 5

4 + 4 =

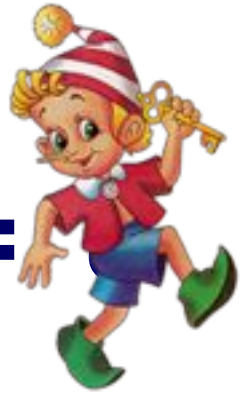

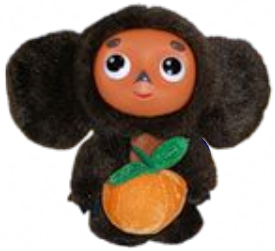

+ 2 = 7

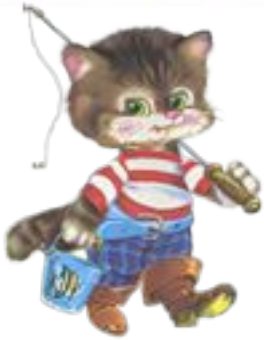

+ 3 = 6

6 + 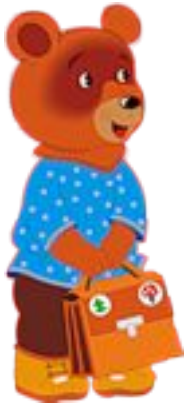 = 8

4 + 3 = 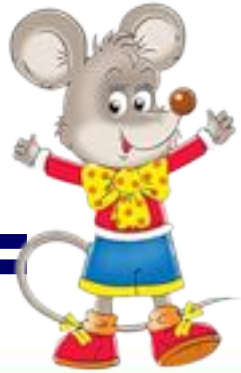

10 - 3 =

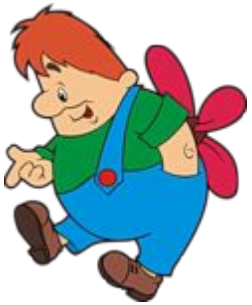

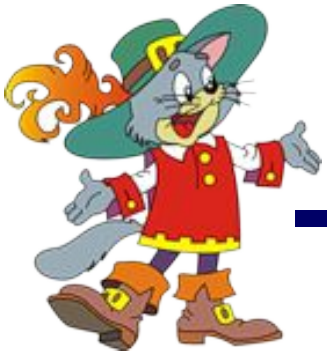

- 4 = 5

8 - 2 =

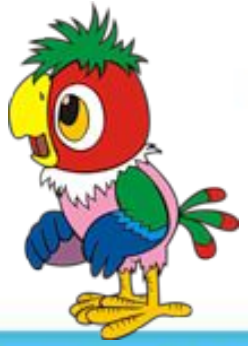

8 - 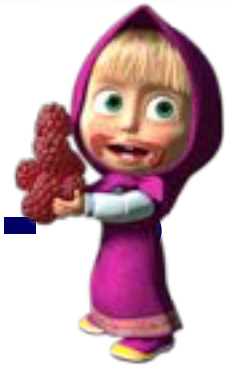 = 5

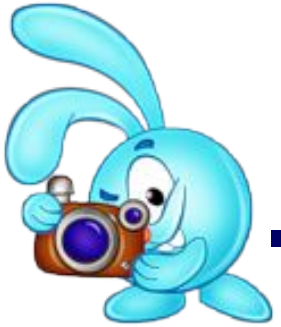 - 3 = 6

10 - 5 = 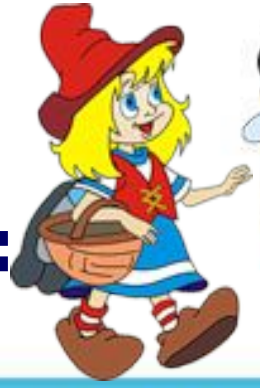

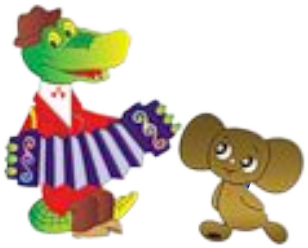

- 6 = 1

9 - 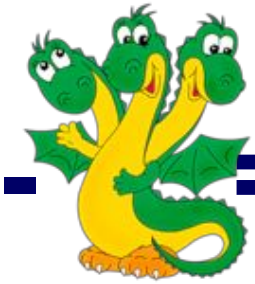 = 8

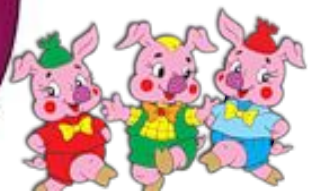

- 3 = 2

Источники

- http://photoshop-ramki.ru/patterns/School/Jpg/School2.jpg рамка
- http://fotki.yandex.ru/users/tatyana2q8-medvedeva/album/131565/?&p=10 картины