БОЛЬШЕ МЕНЬШЕ РАВНО

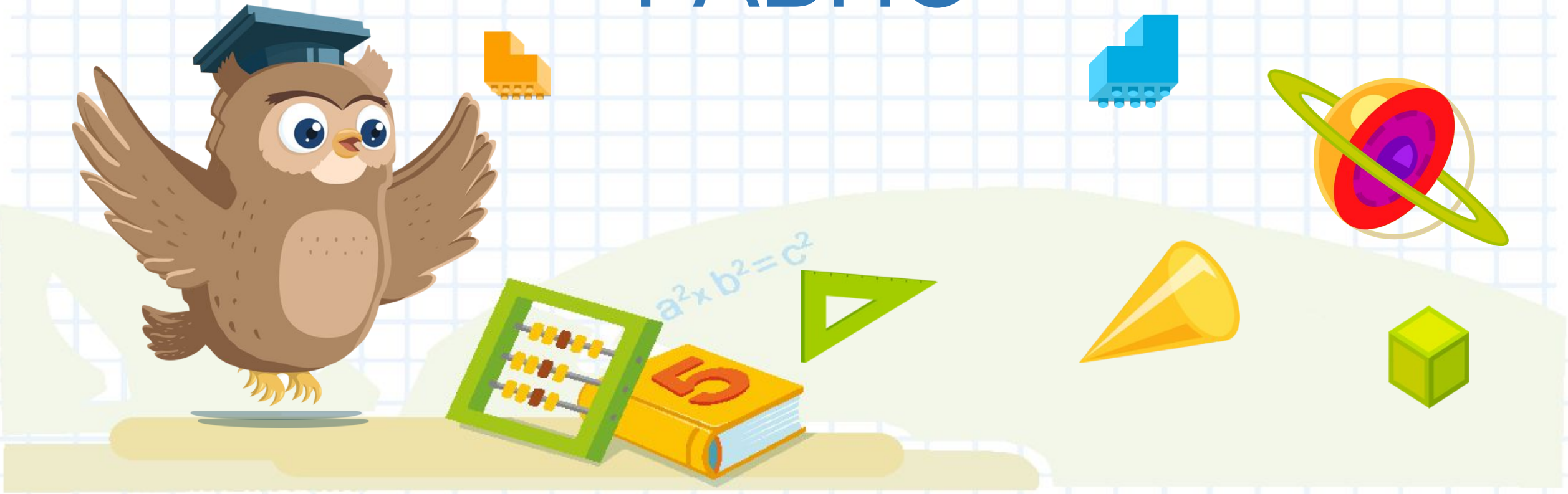

Сколько хвостов у четырех щенят?

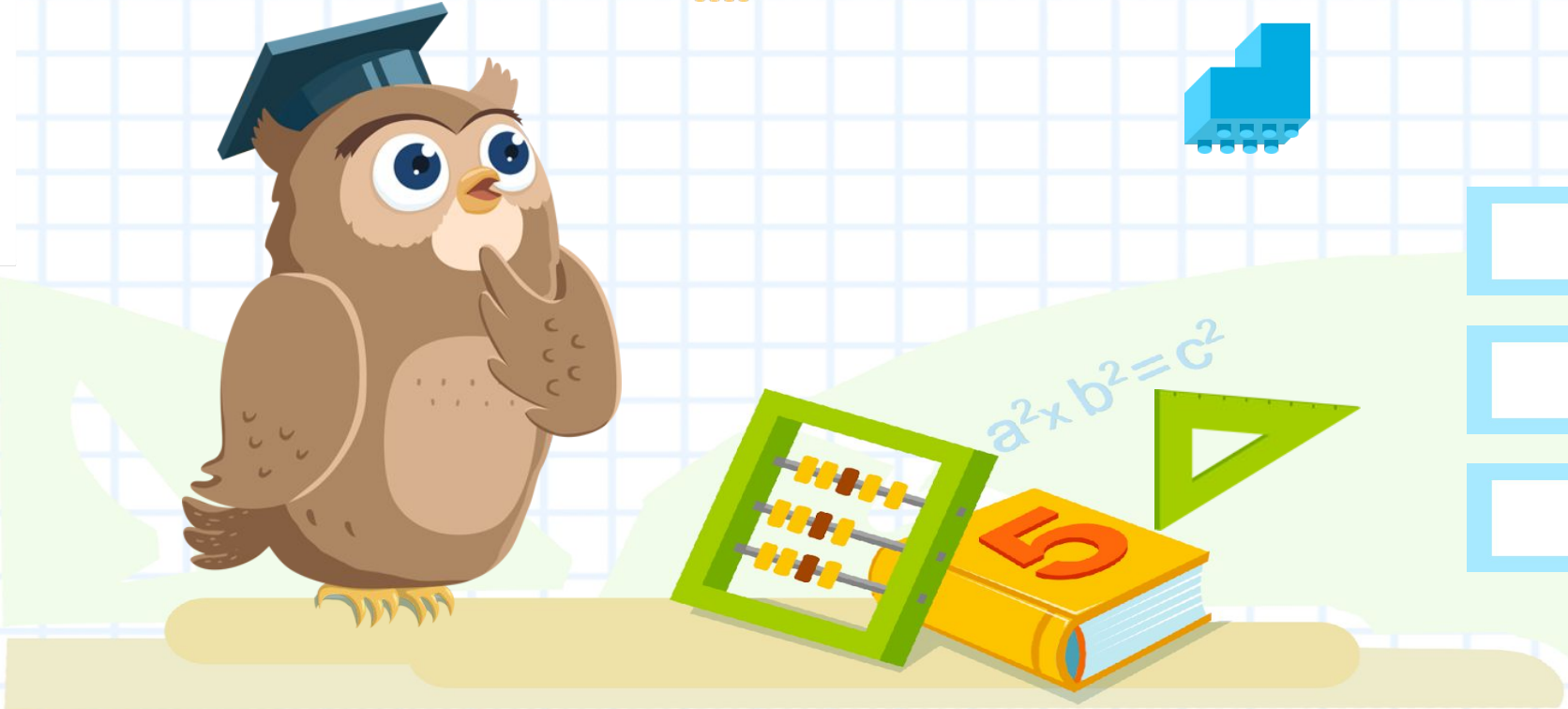

	4
	5
	8

Сколько месяцев длится лето?

	4
	3
	6

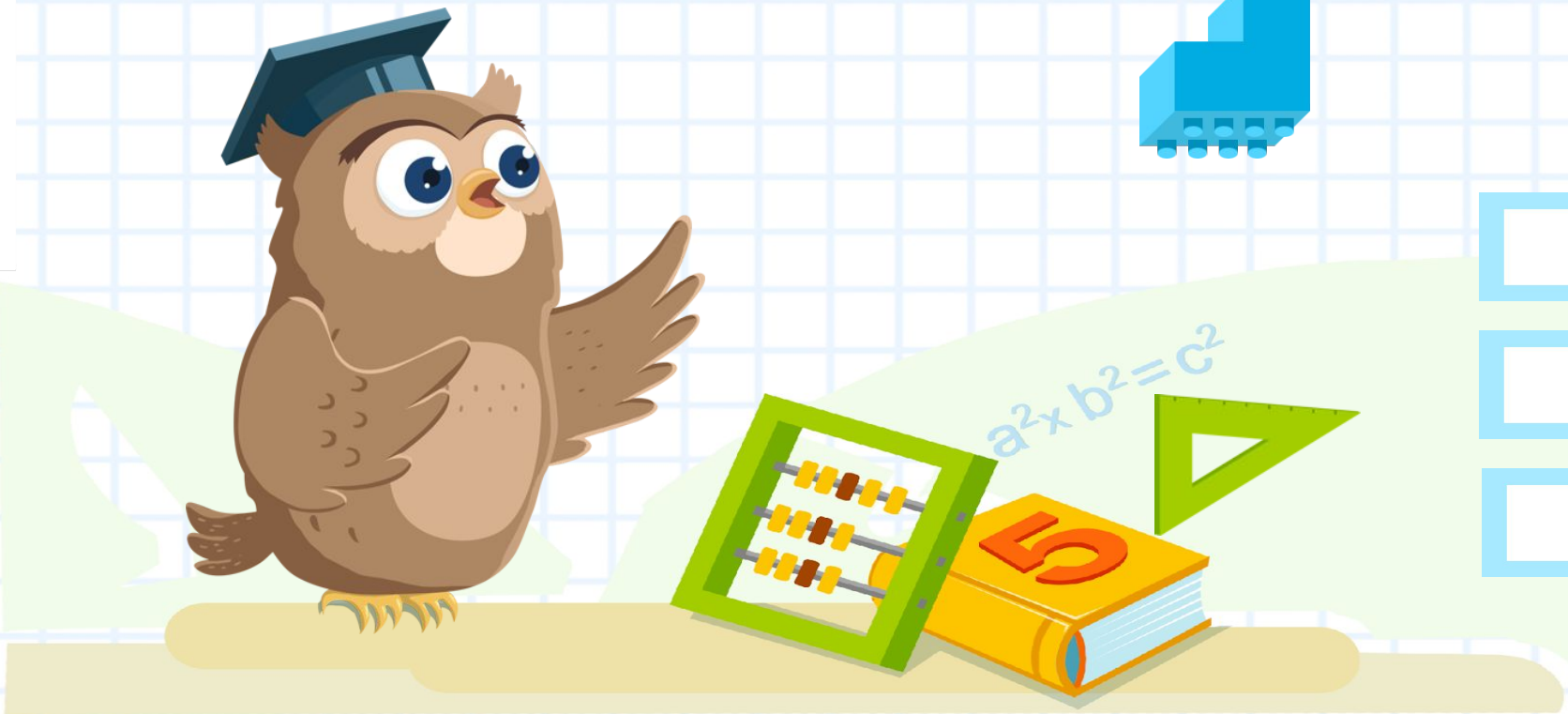

Что лишнее: ручка, карандаш, отрезок? Почему?

	Карандаш
	Ручка
	Отрезок

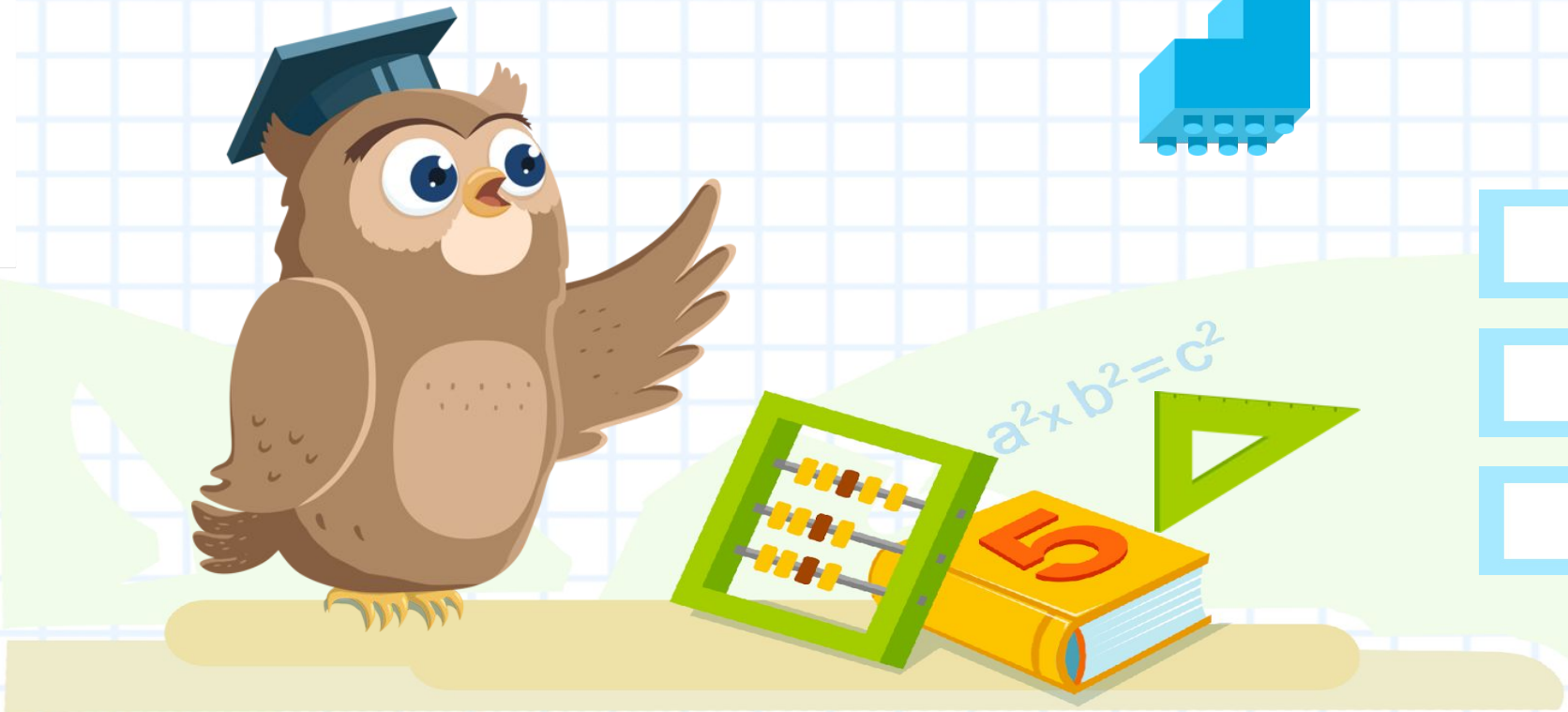

Прошли четыре дня после воскресенья. Какой наступил день?

- ПЯТНИЦА
- ЧЕТВЕРГ
- СРЕДА

Сколько букв в слове «книга»?

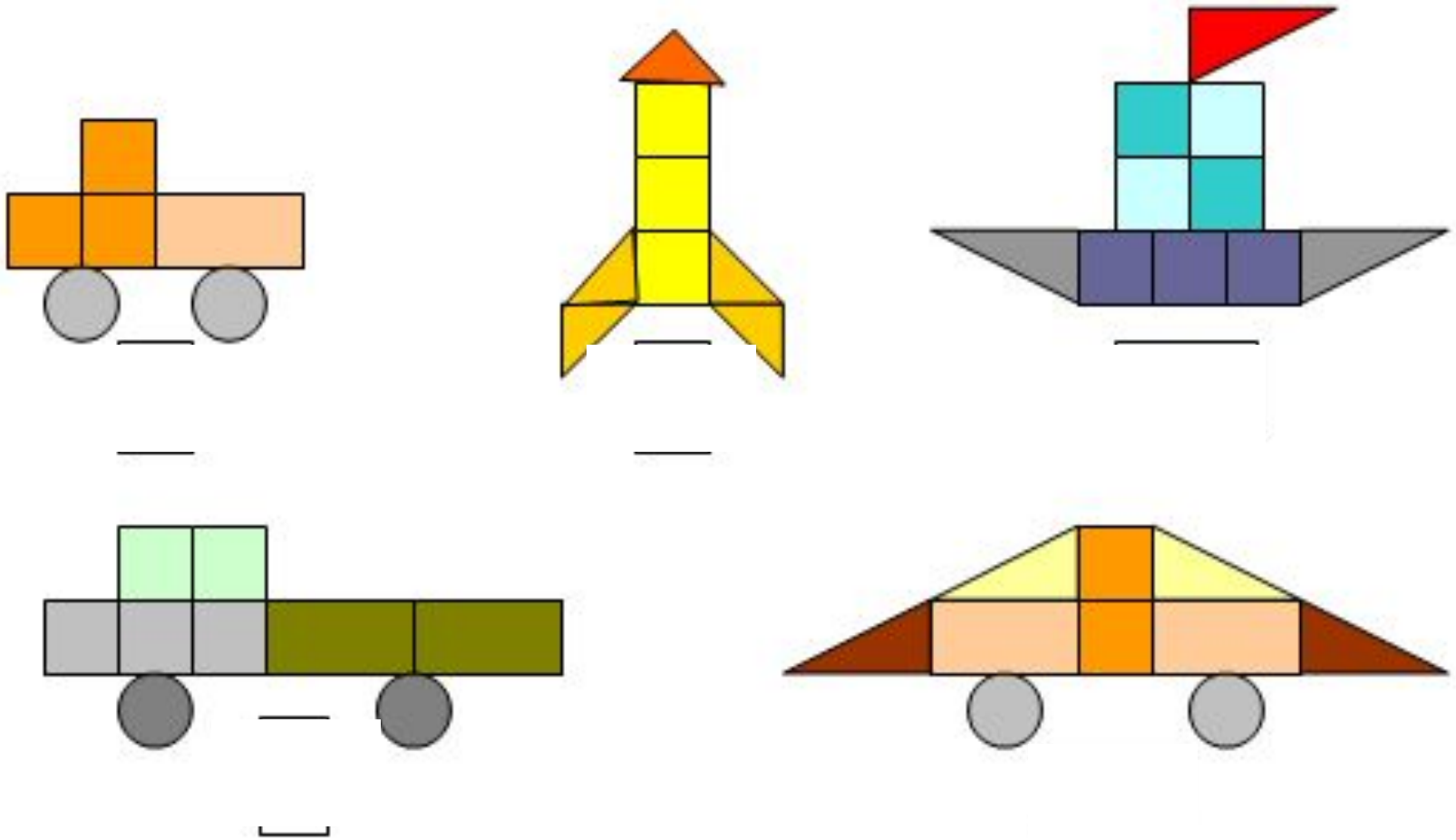

	5
	6
	7

Станция «Быстрый счет»

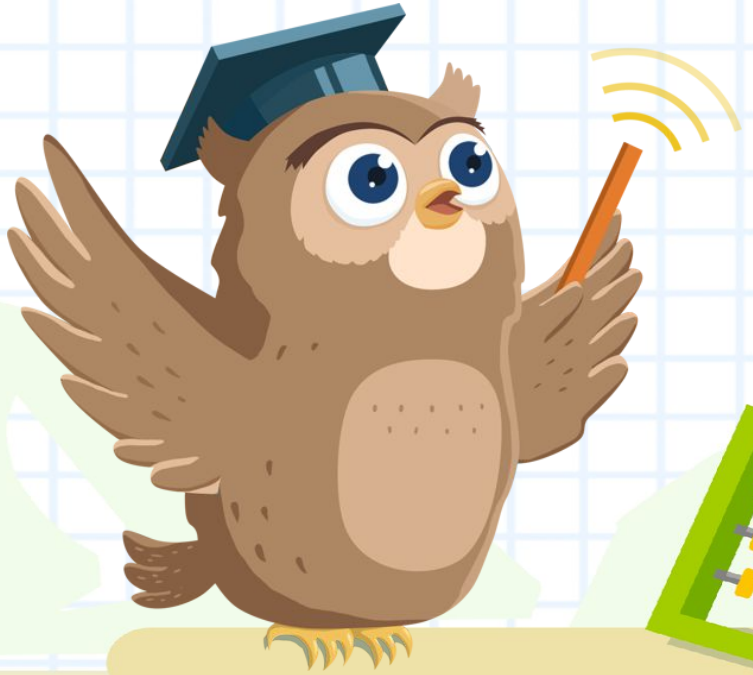

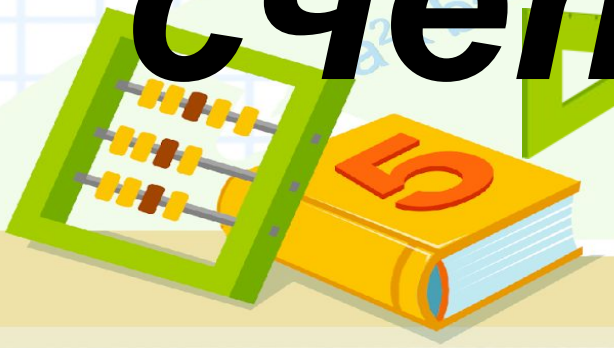

Станция «Спортивная»

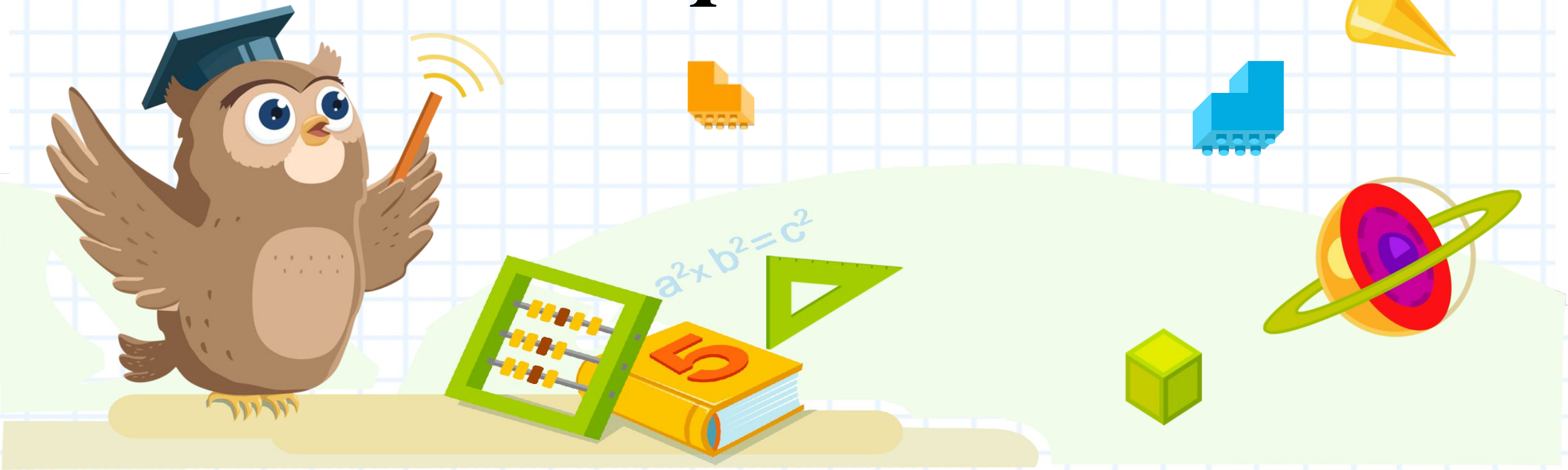

Станция «Числовые домики»

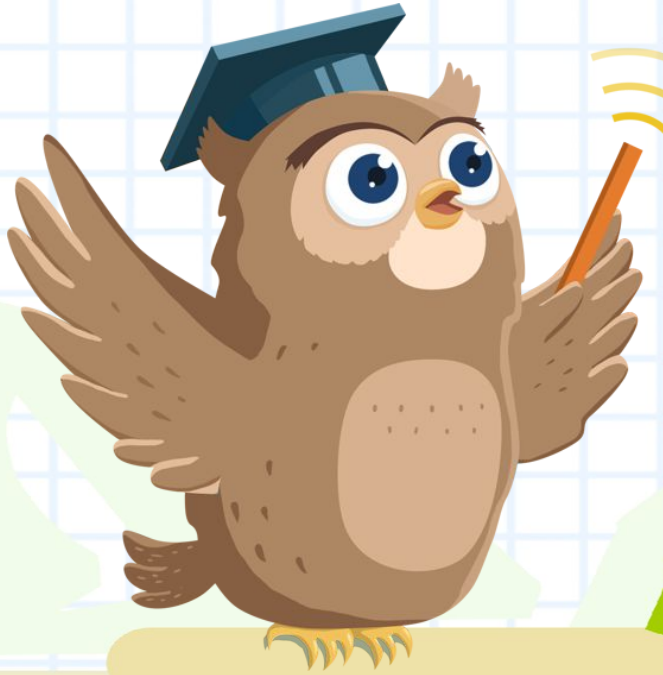

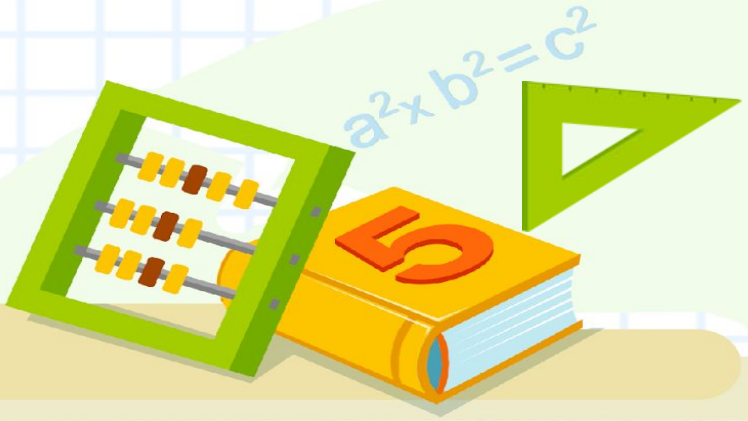

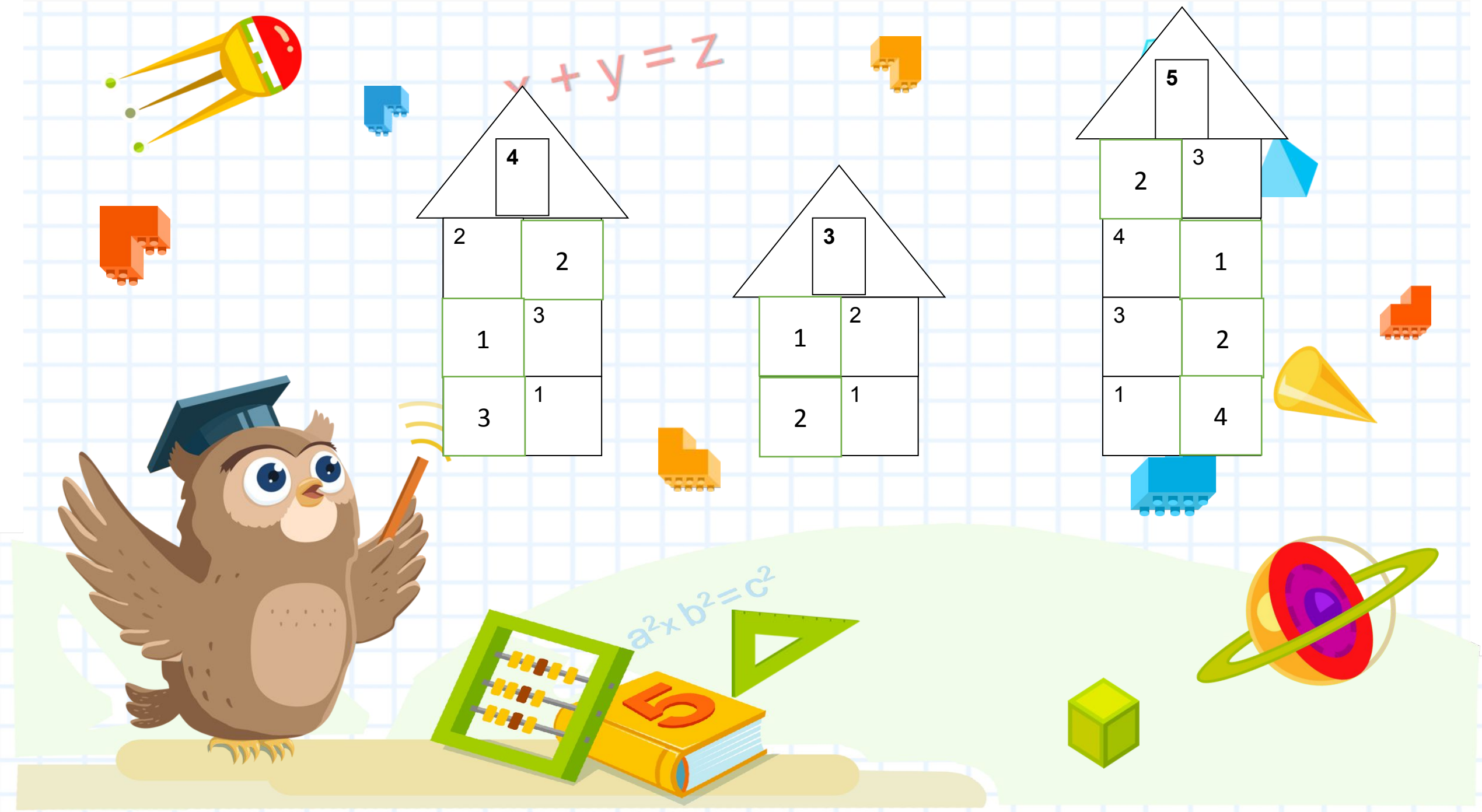
x + y = z
4
2
2
1
3
3
1
3
1
2
2
1
5
2
3
4
1
3
2
1
4
a²x b²=c²

Станция «Математическ ие знаки»

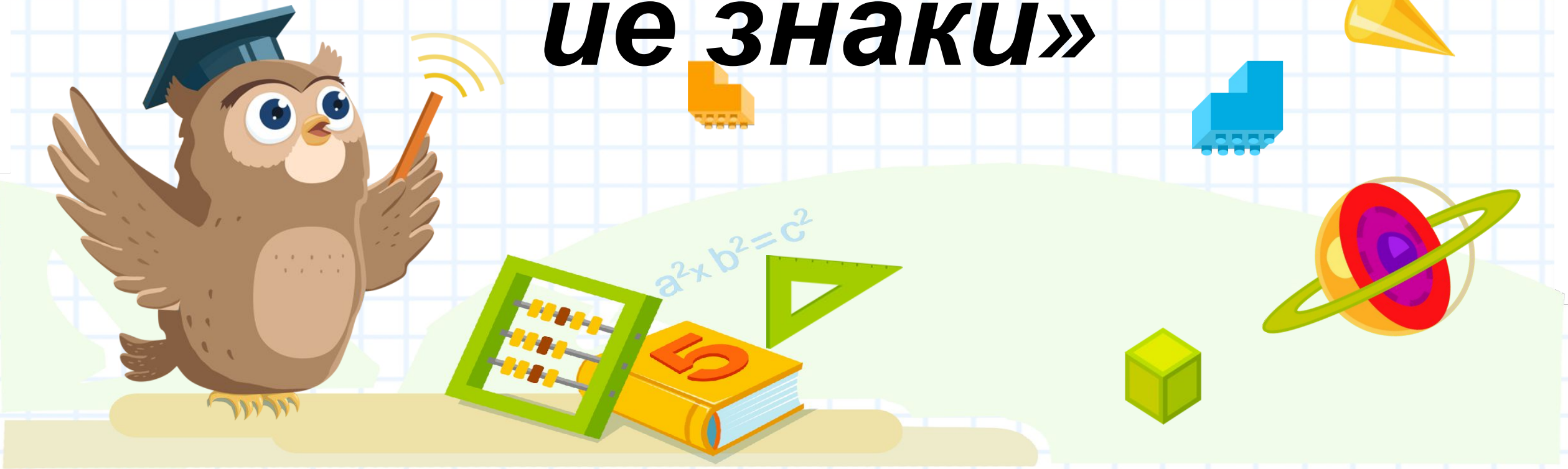

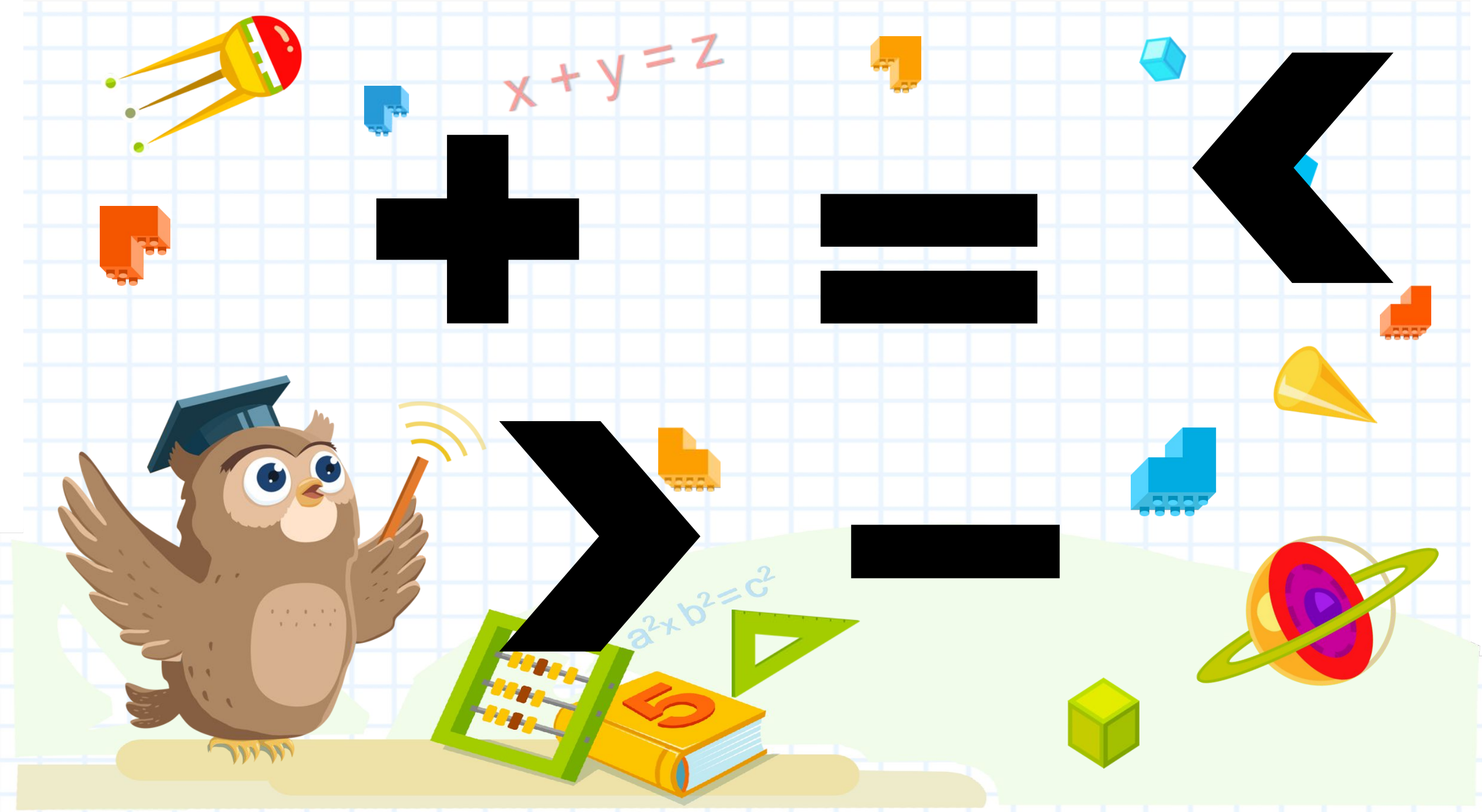
x + y = z
a² x b² = c²