Тема урока

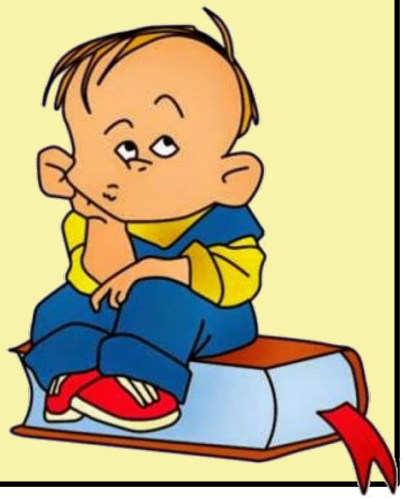

>	Больше
<	Меньше
=	Равно

Сравни

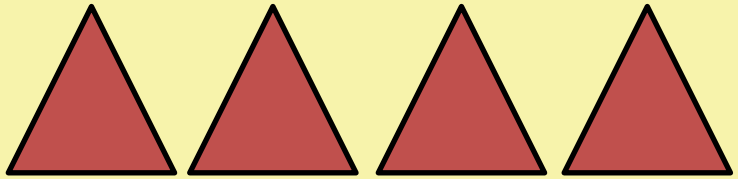

4

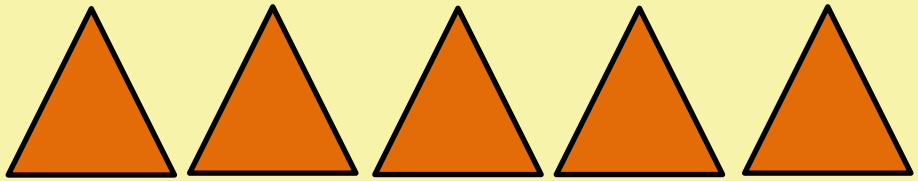

5

4 < 5

5 > 4

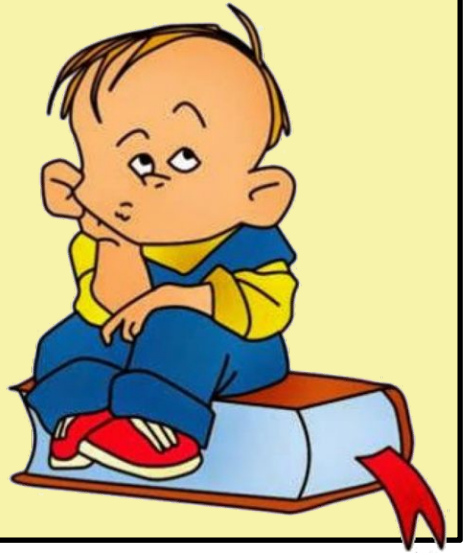

Сравни

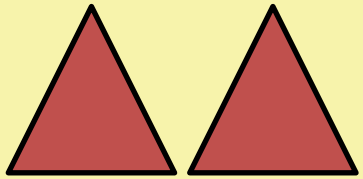

2

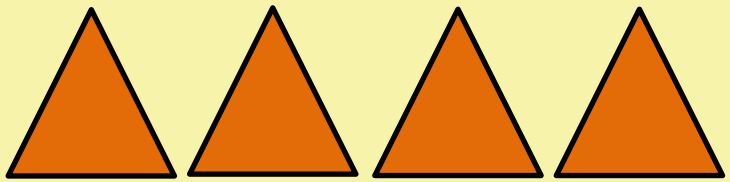

4

2 < 4

4 > 2

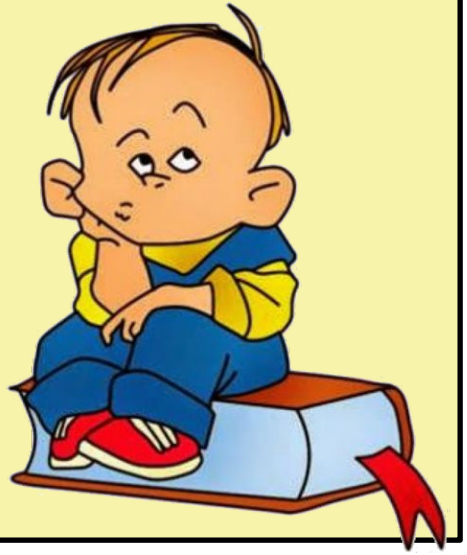

Сравни

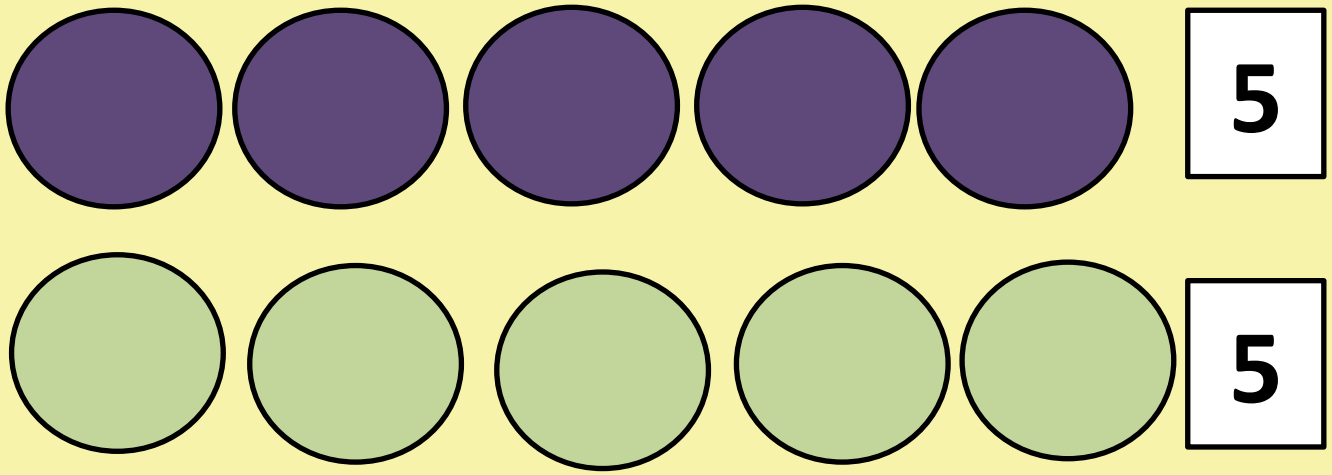

5 = 5

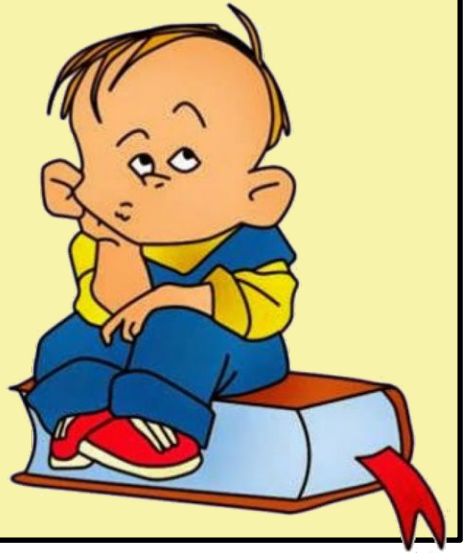

?????

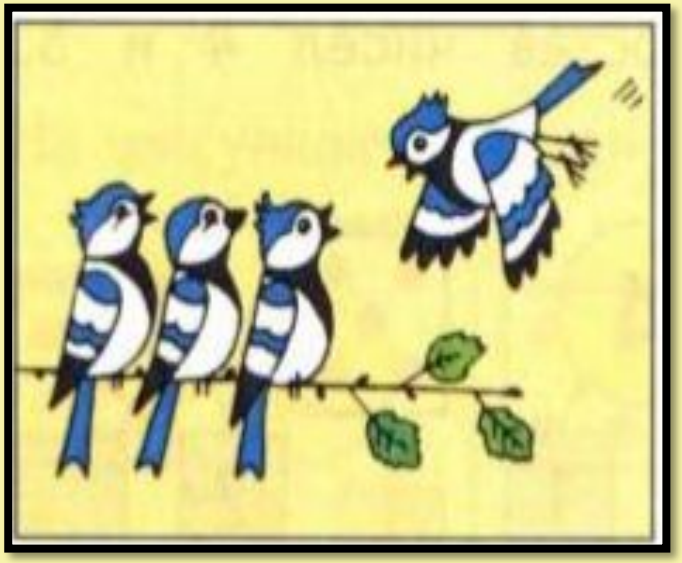

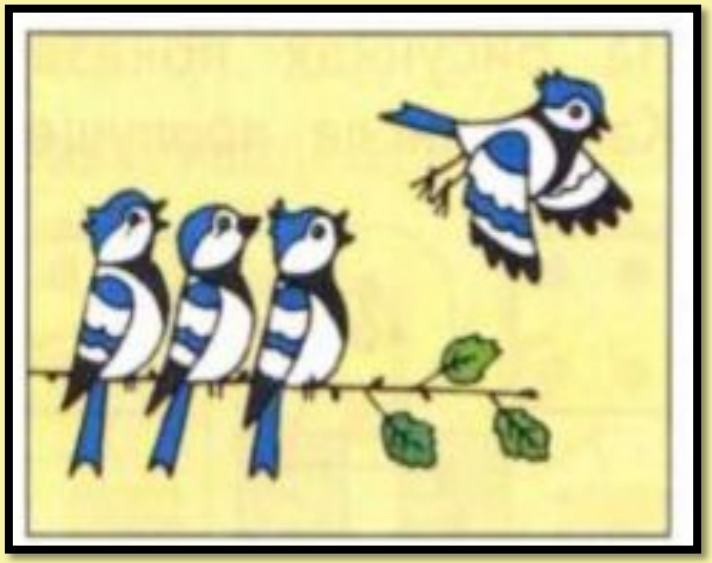

$3 + 1 = 4$

$4 - 1 = 3$

$4 > 3$

$3 < 4$

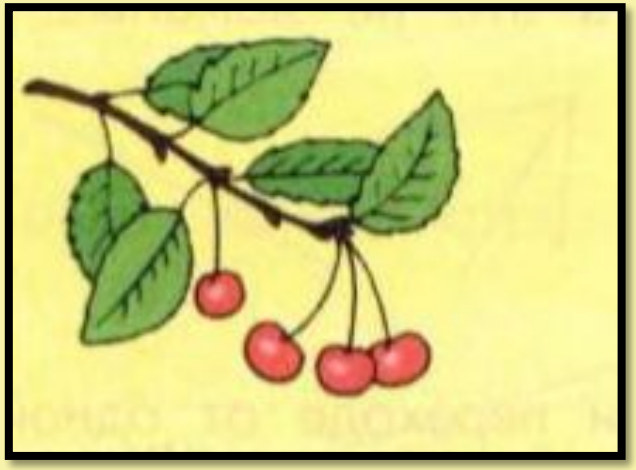

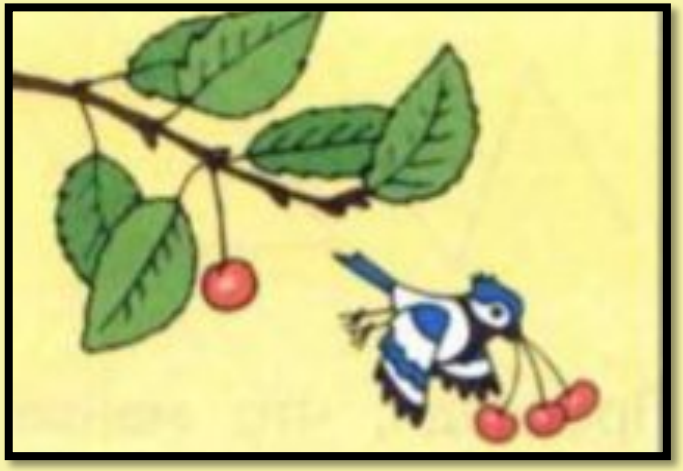

?????

$1 + 3 = 4$

$4 - 3 = 1$

$3 > 1$

$1 < 3$

Сравни

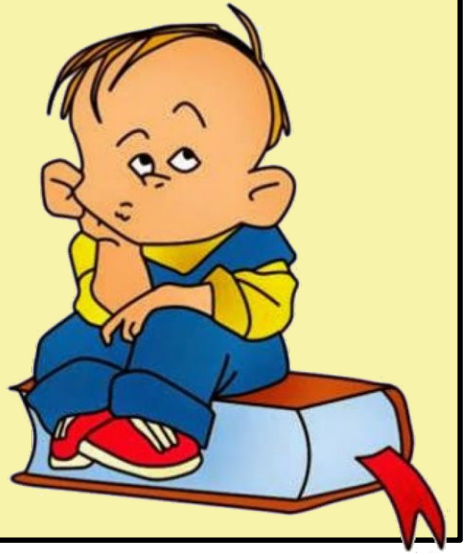

4 < 5

3 < 4

6 > 3

8 < 9

5 = 5

6 > 4

Проверь

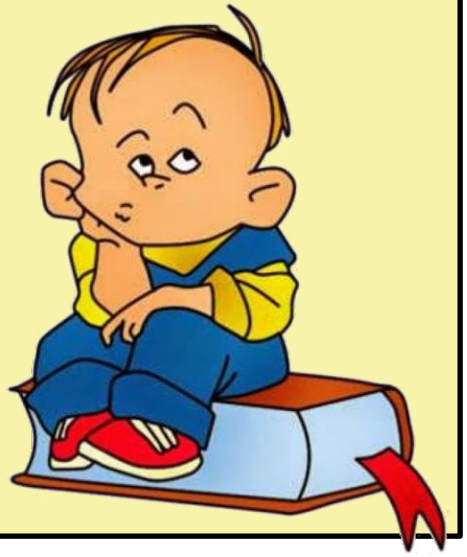

3 < 5	6=6	1<4	3<4
4 > 2	8 >5	7=7	3 < 6