УРОК МАТЕМАТИКИ

2 класс

Зиннатуллина Айгуль 39 группа

ДЕЛЕНИЕ НА РАВНЫЕ ЧАСТИ

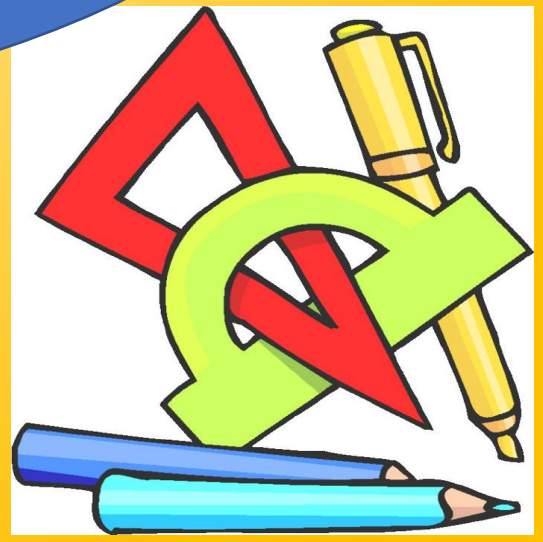

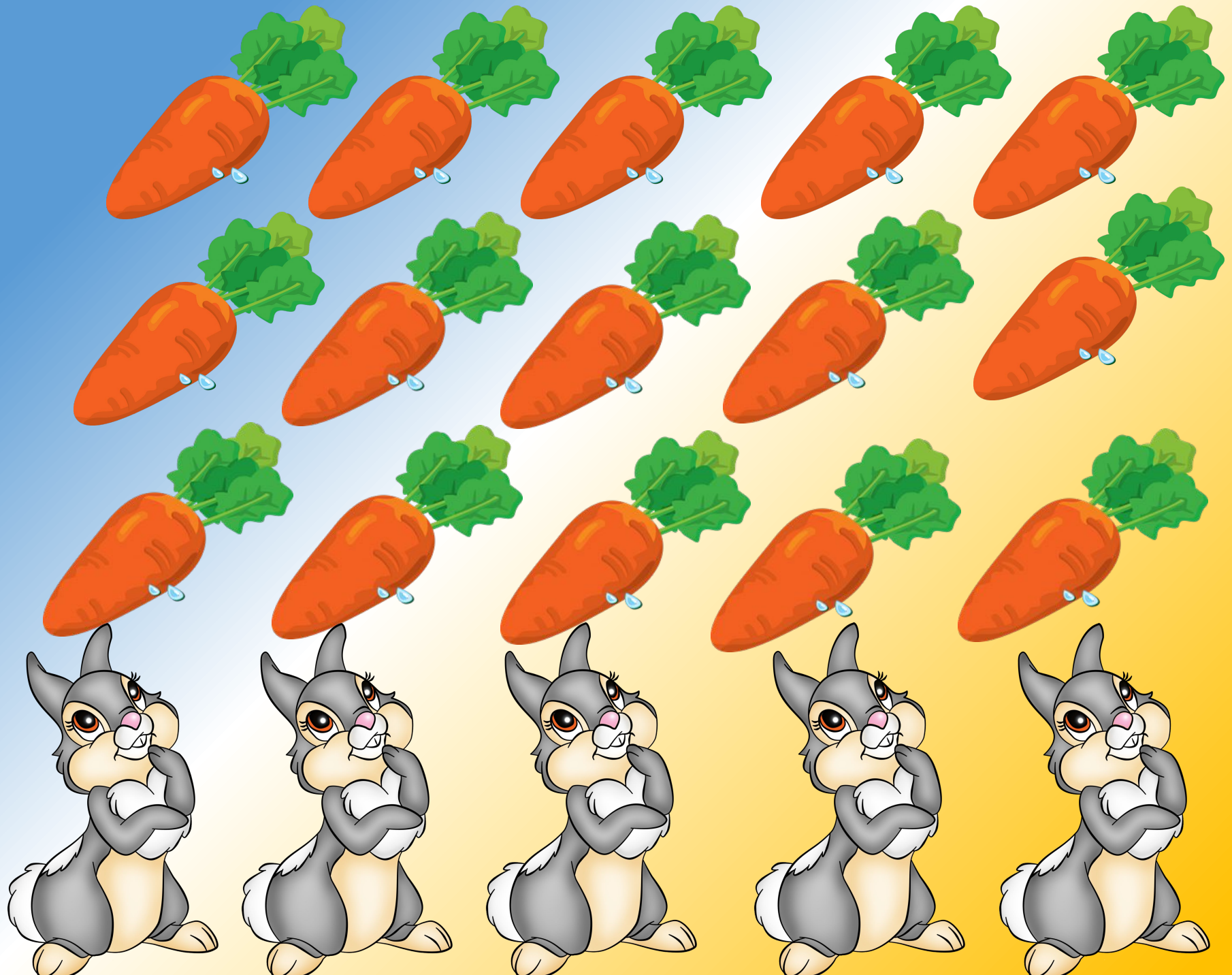

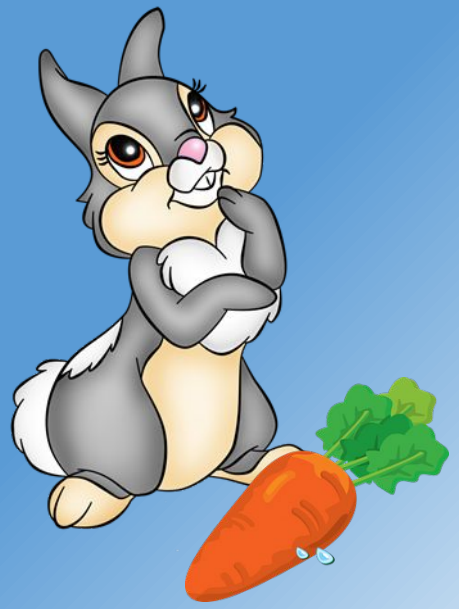

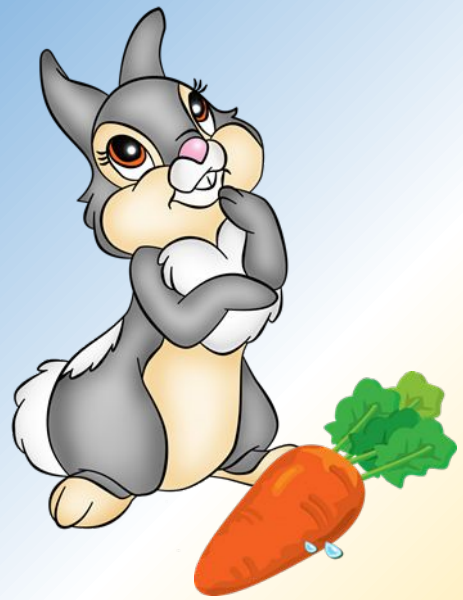

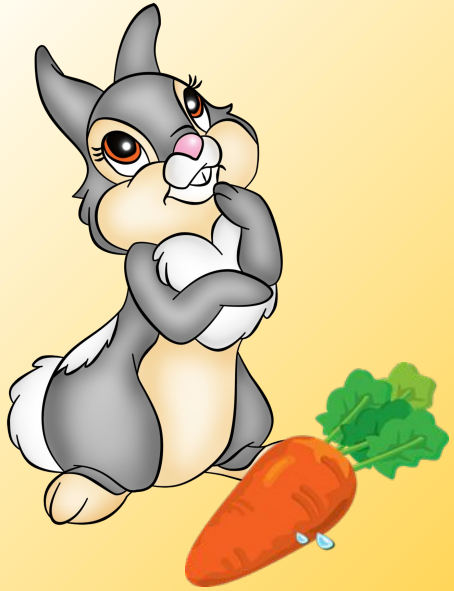

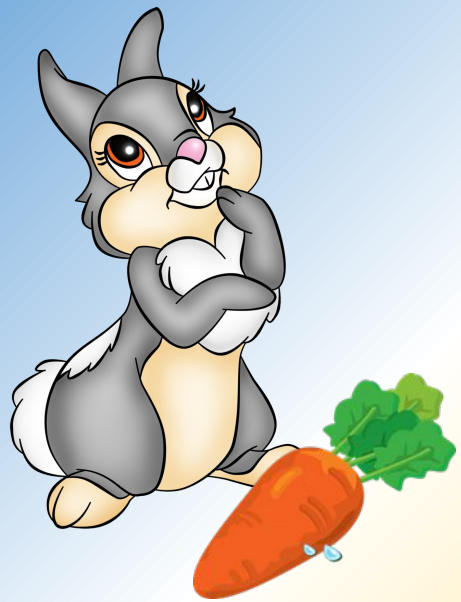

ЗАДАЧА:
15 МОРКОВОК РАЗДАЛИ ПОРОВНУ 5 КРОЛИКАМ.
СКОЛЬКО МОРКОВОК У КАЖДОГО КРОЛИКА?

5

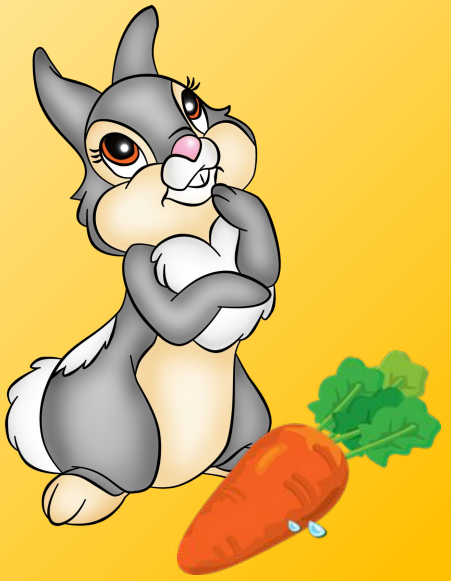

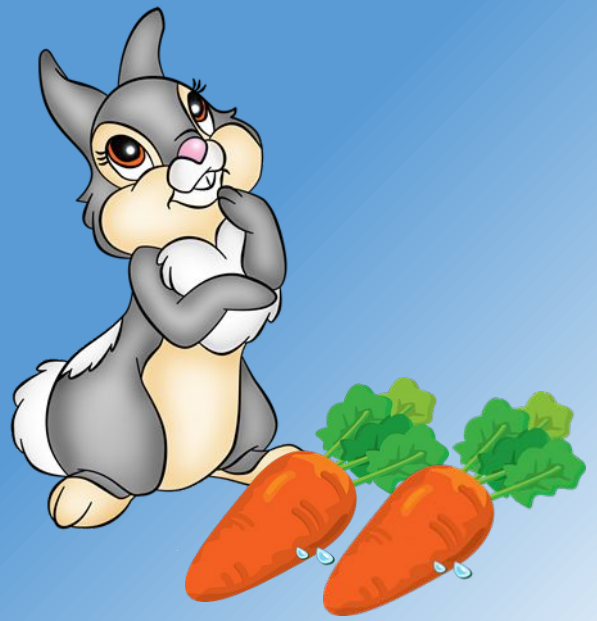
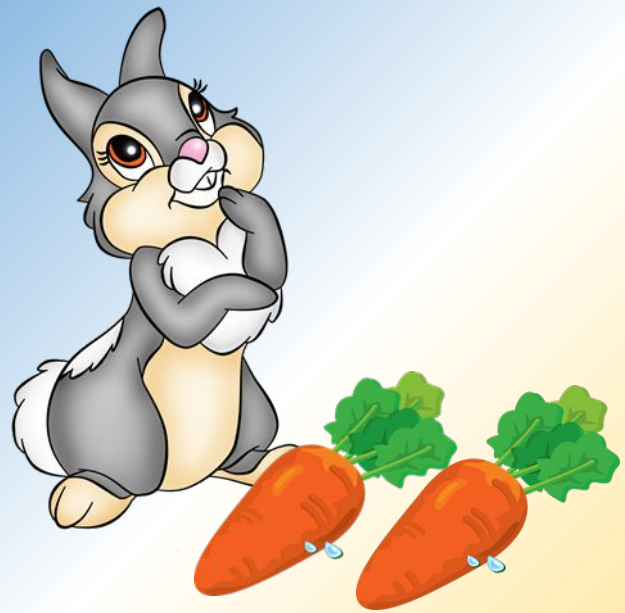
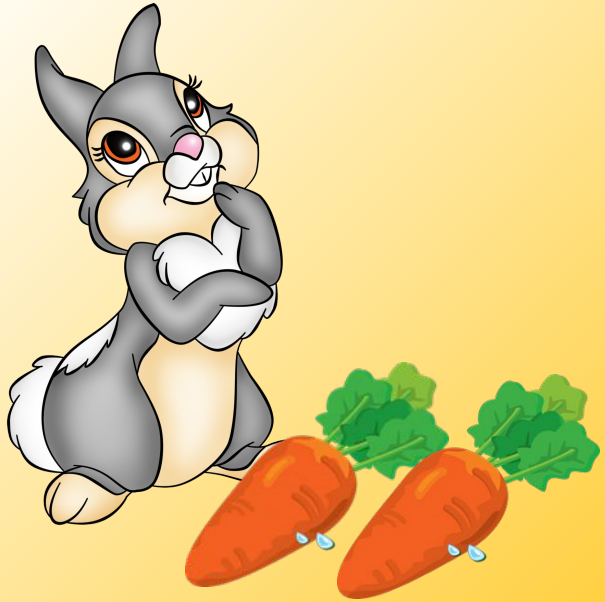
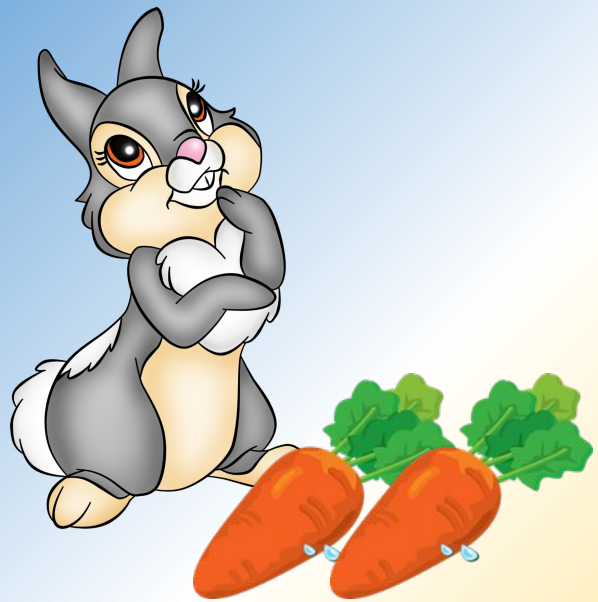

10

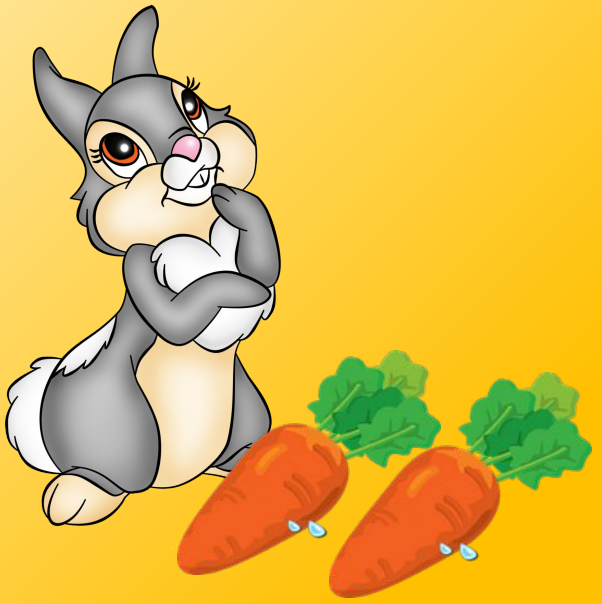

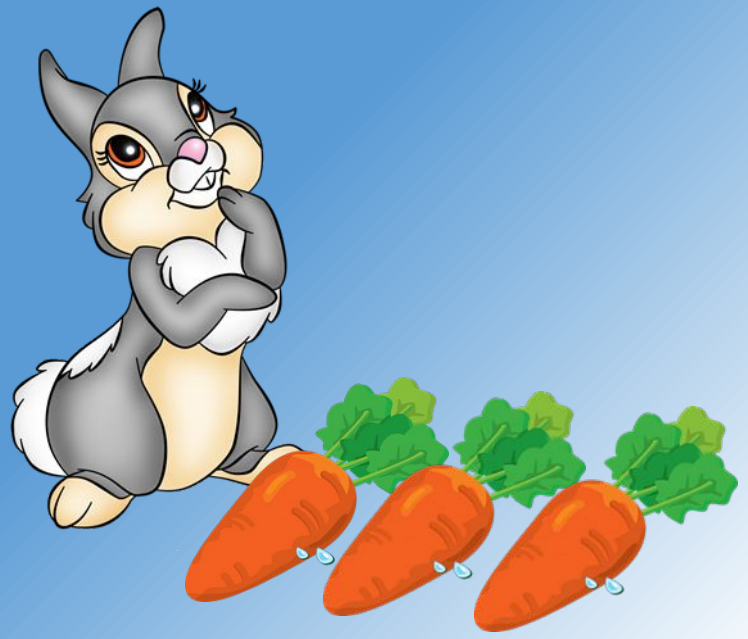
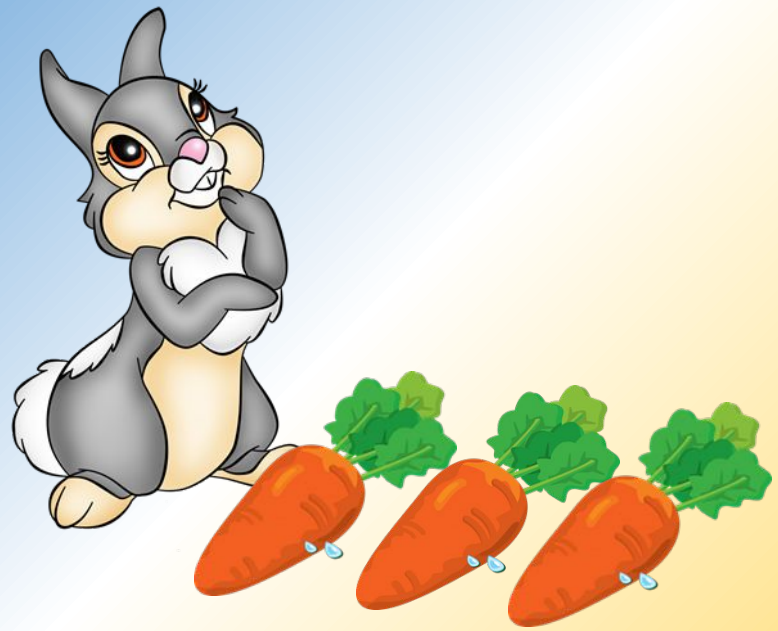
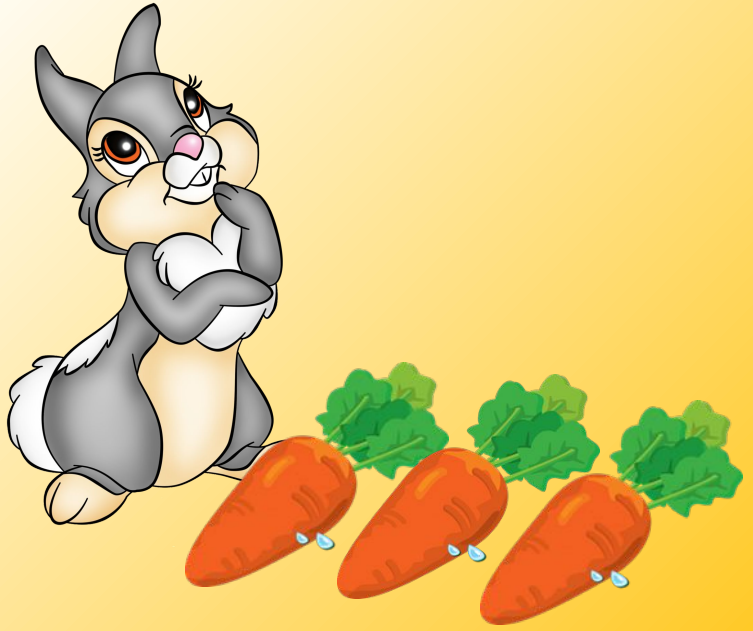

15

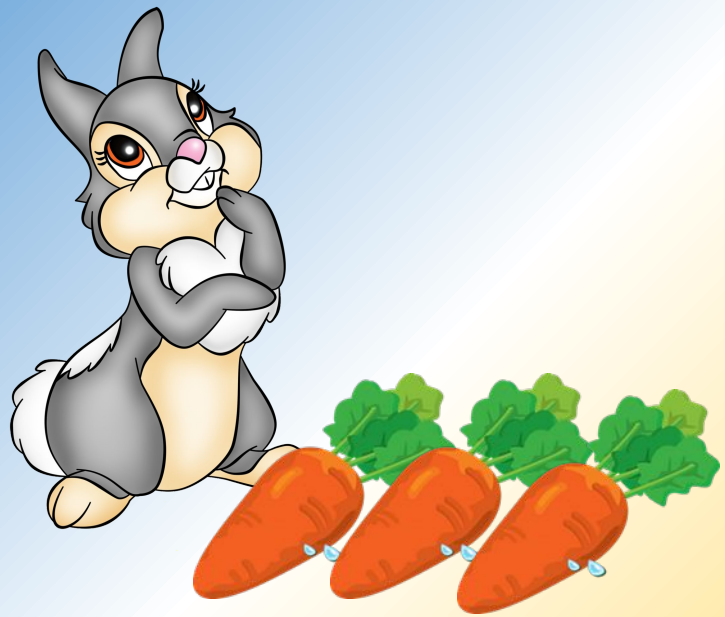
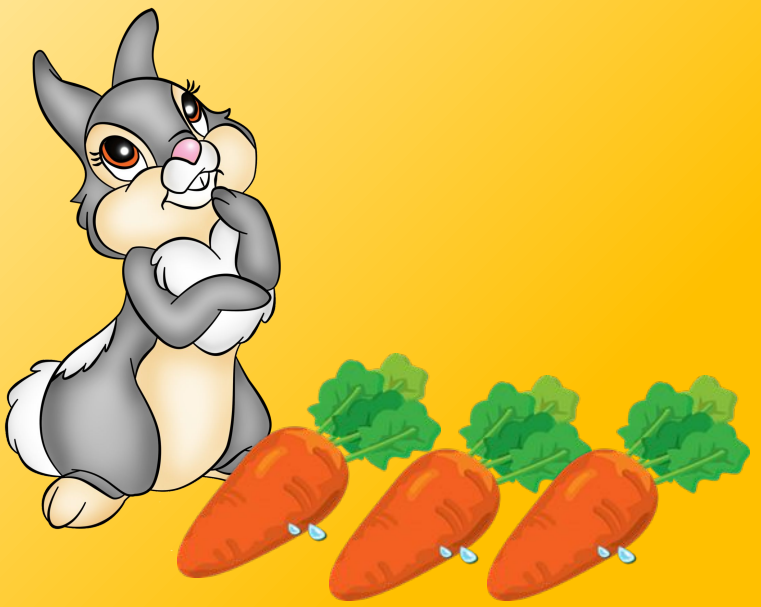

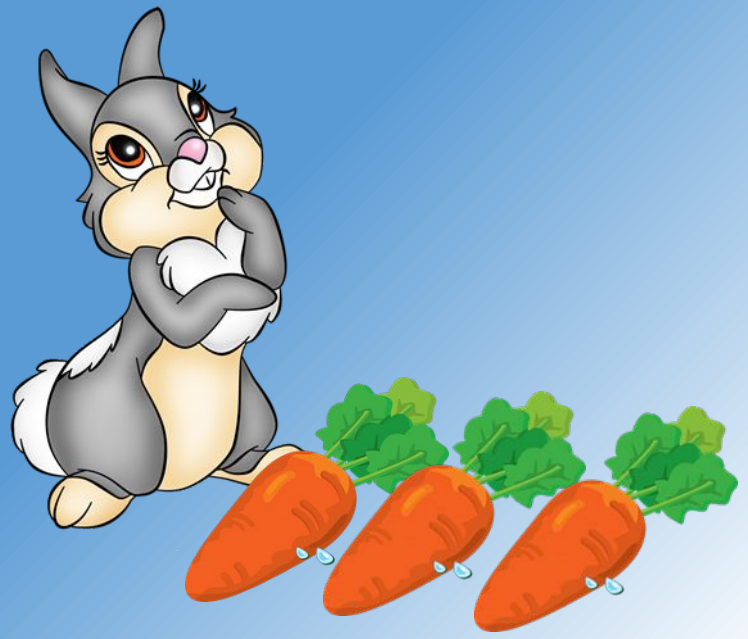
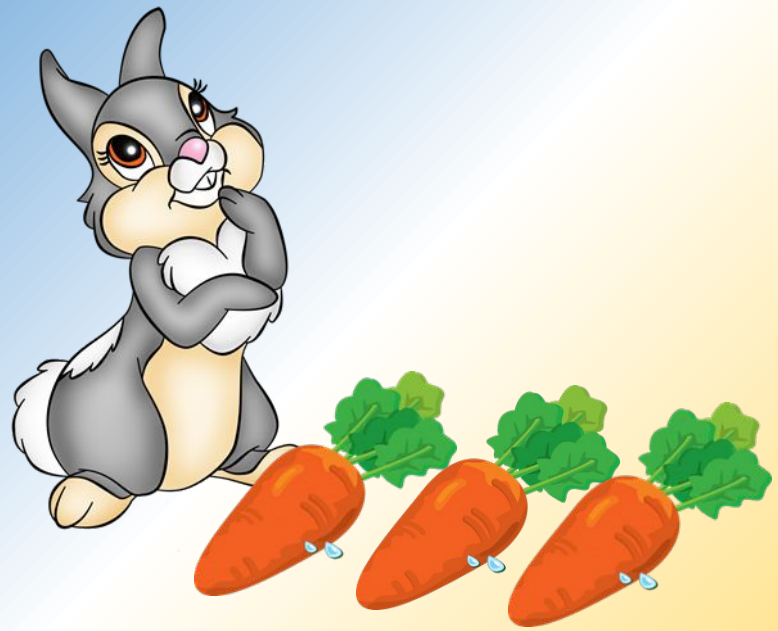
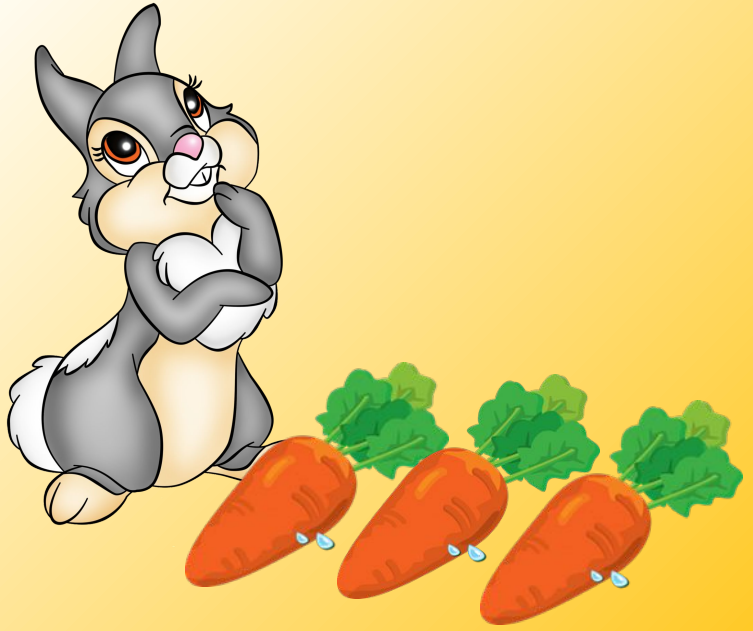

$$15 : 5 = 3$$

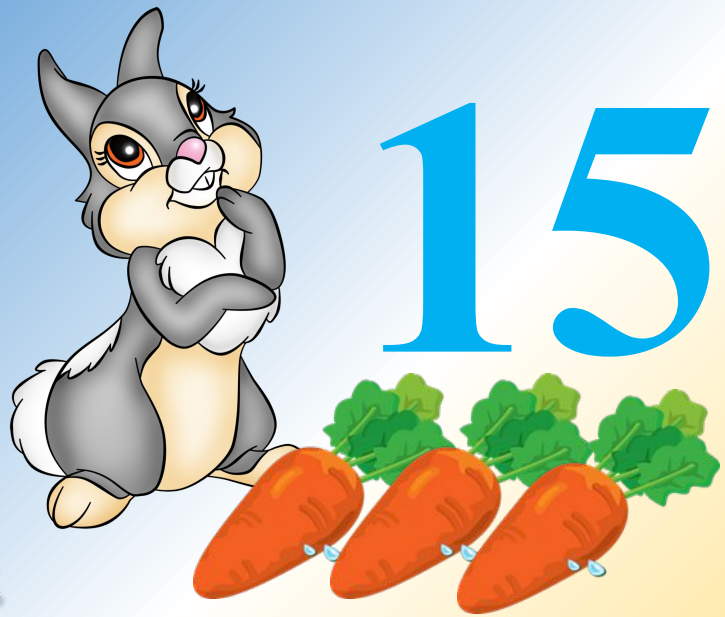
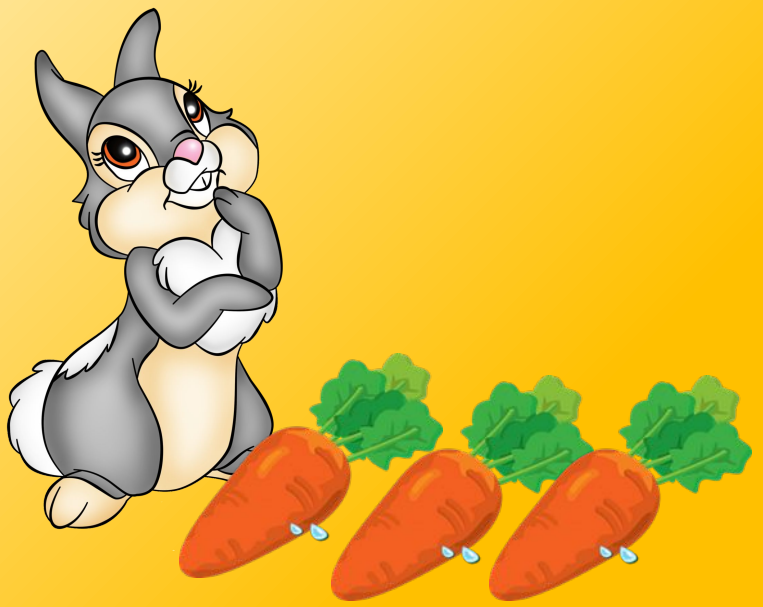

ЗАДАЧА:

15 МОРКОВОК РАЗДАЛИ ПОРОВНУ 5 КРОЛИКАМ. СКОЛЬКО МОРКОВОК У КАЖДОГО КРОЛИКА?

ОТВЕТ: 3 морковки.

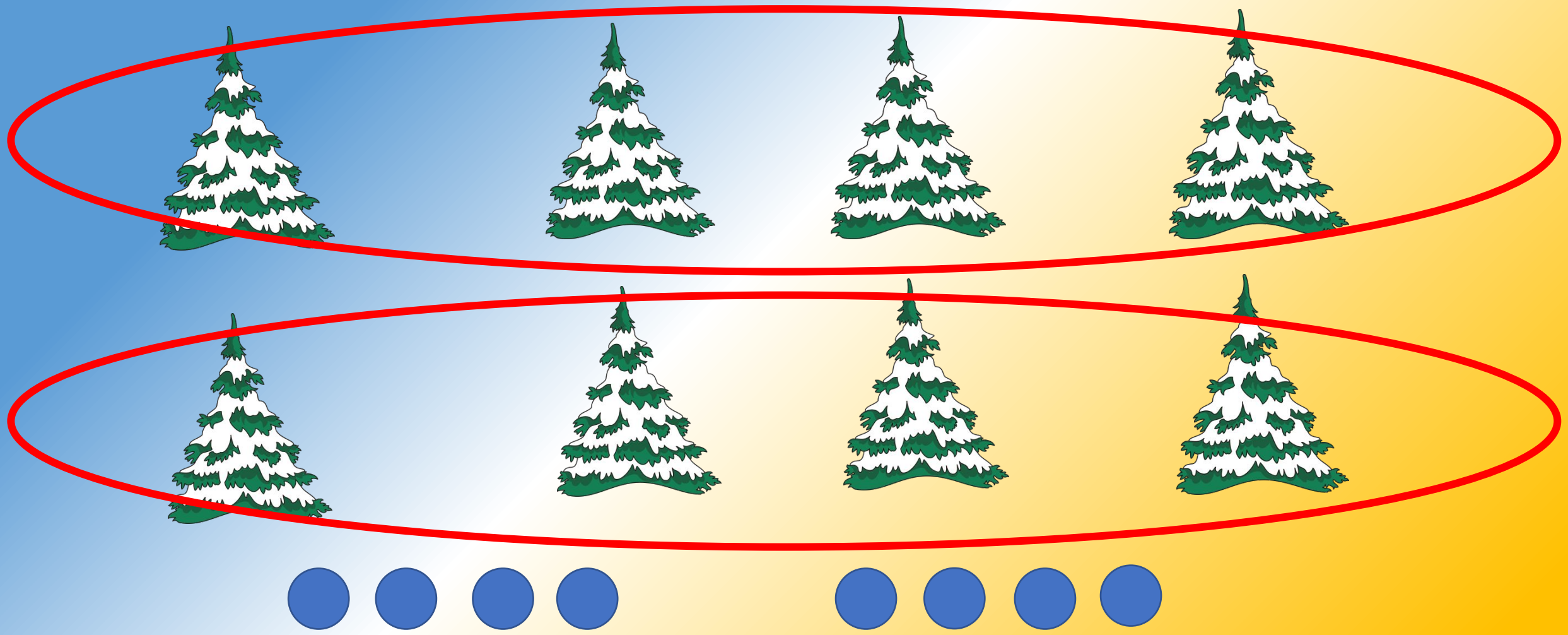

$$8 : 2 = 4$$

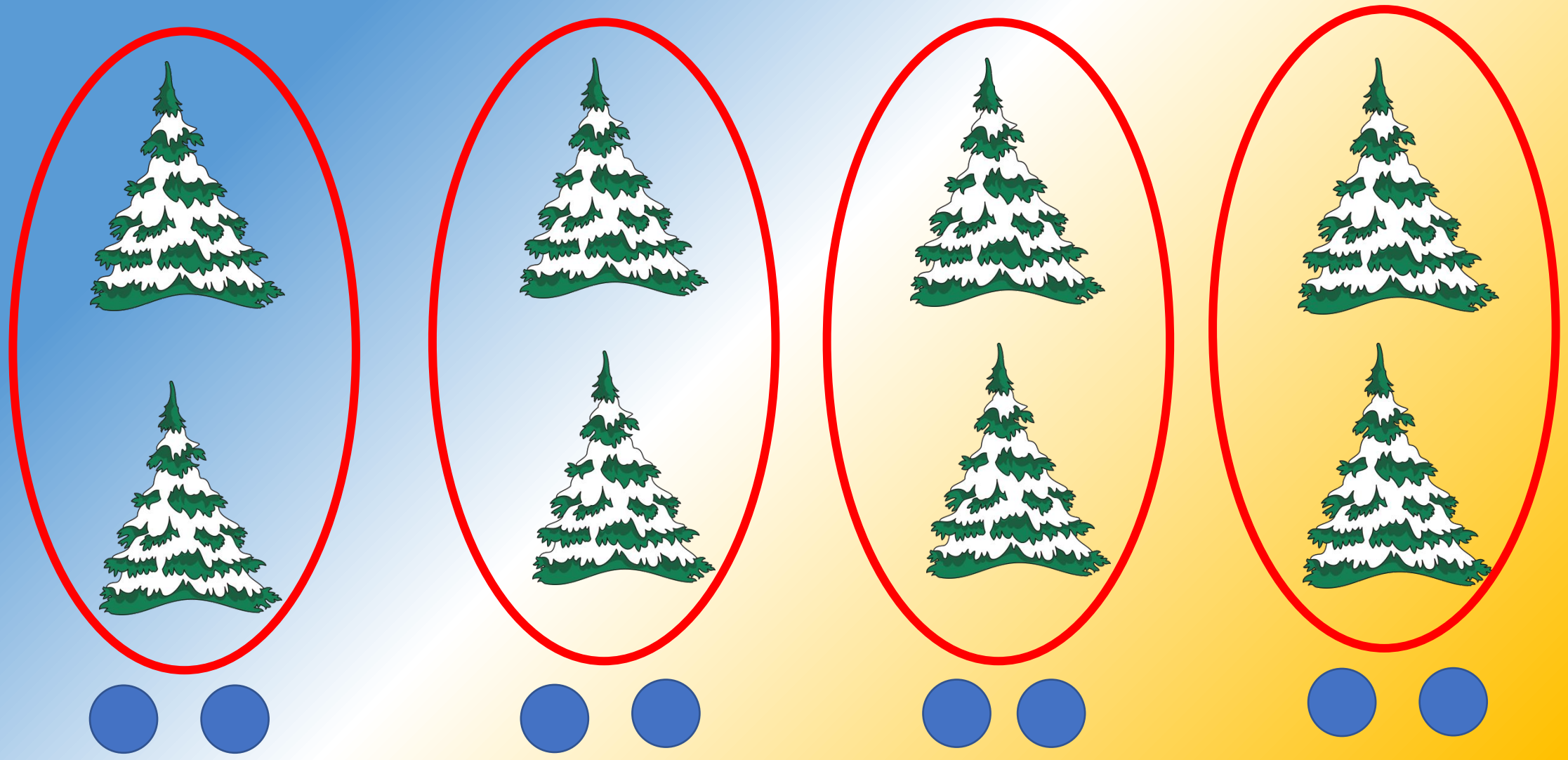

$$8 : 2 = 4$$

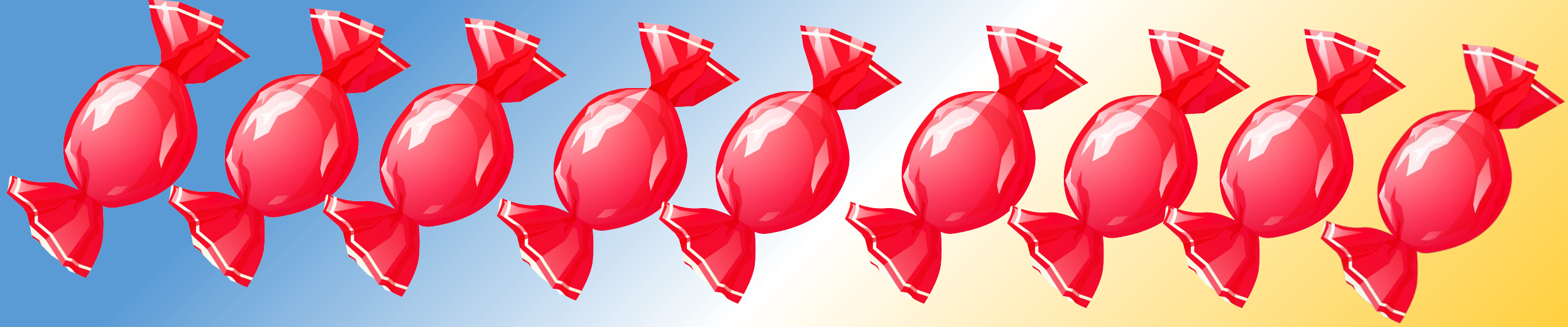

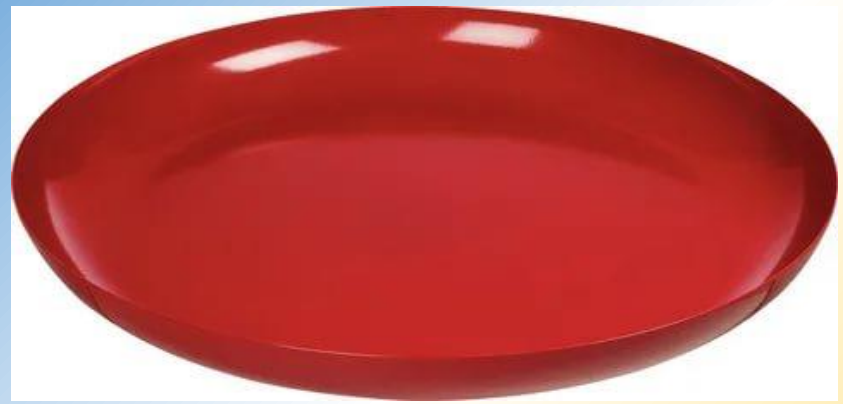

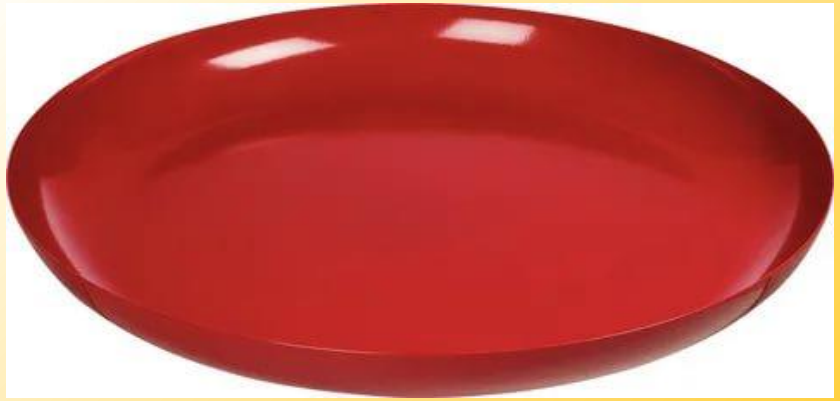

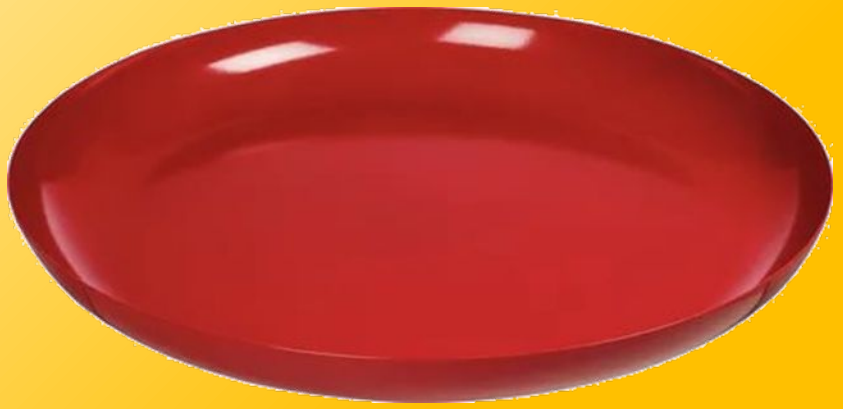

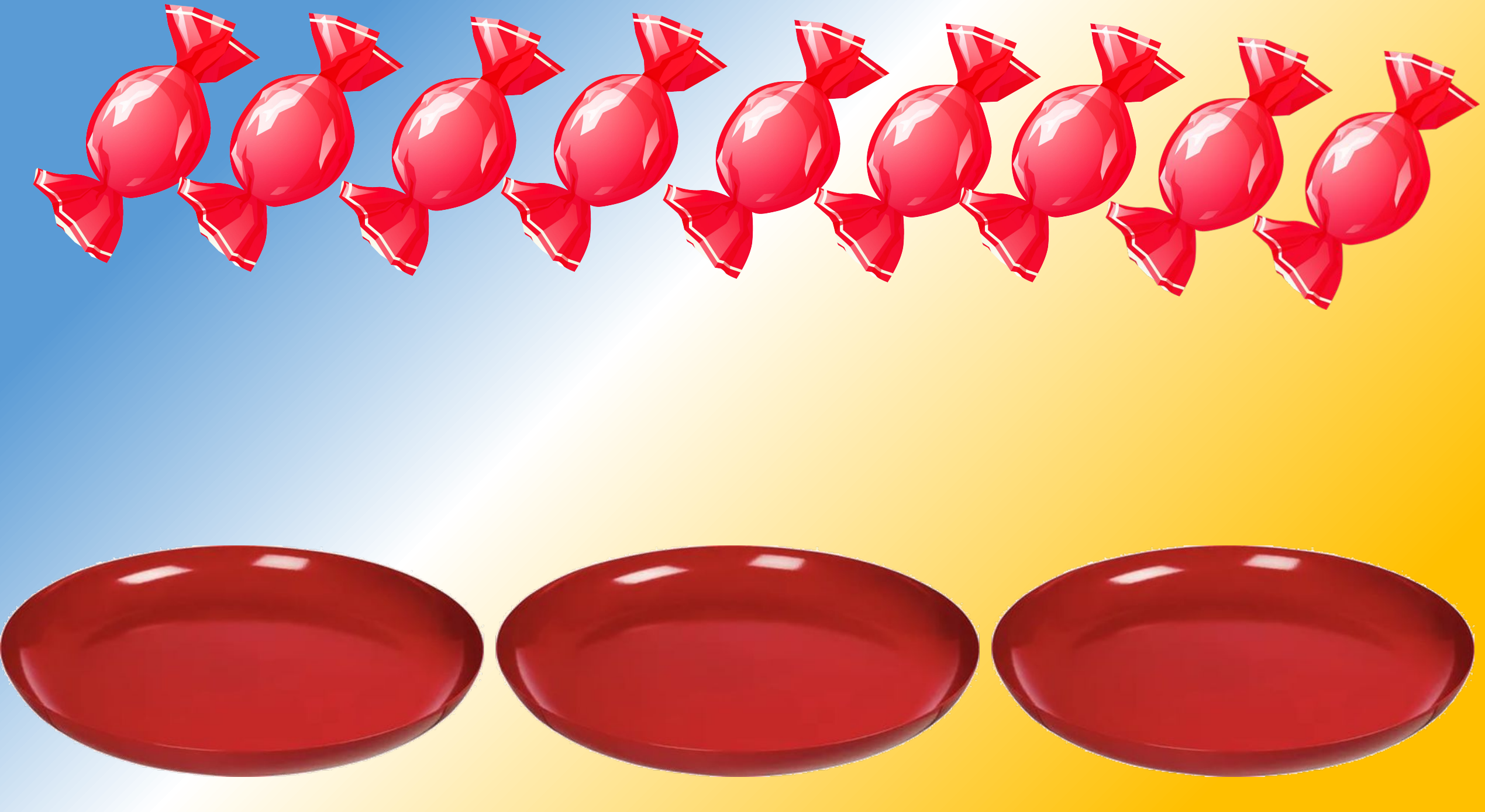

9 разделить на 3 получится 3

$$9 : 3 = 3$$