ЗДРАВСТВУЙТЕ!

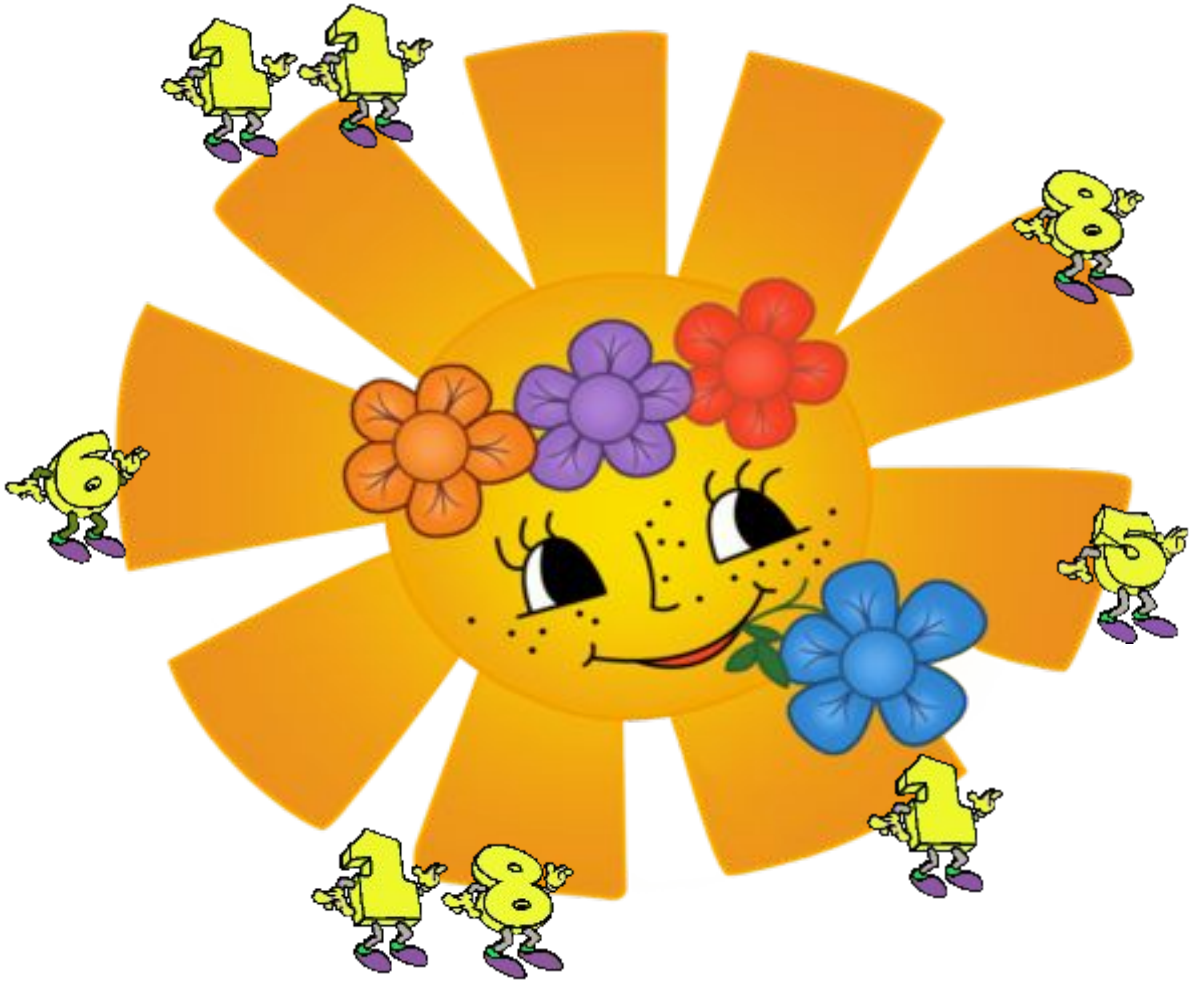

ТЕМА УРОКА

«Сложение однозначных чисел с переходом через десяток вида □ + 8, □ +9»

Модель числа.

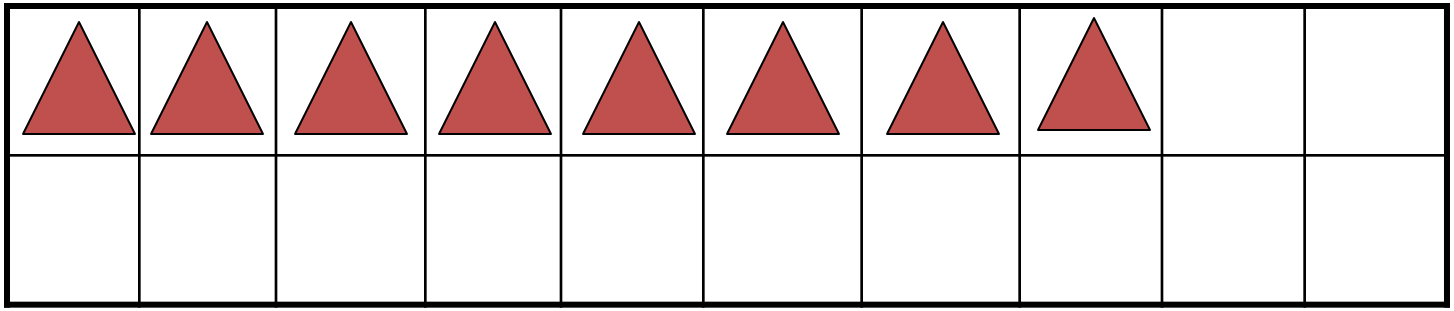

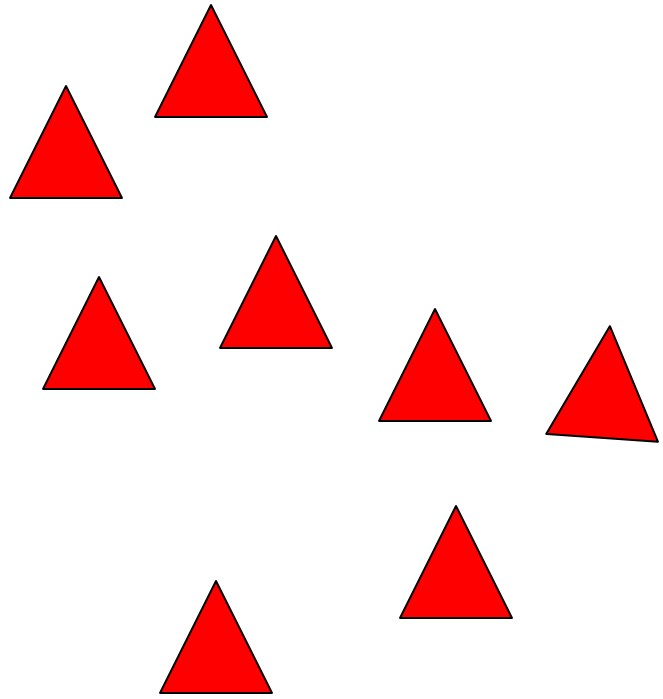

8 + 8 =

2 6

Модель числа.

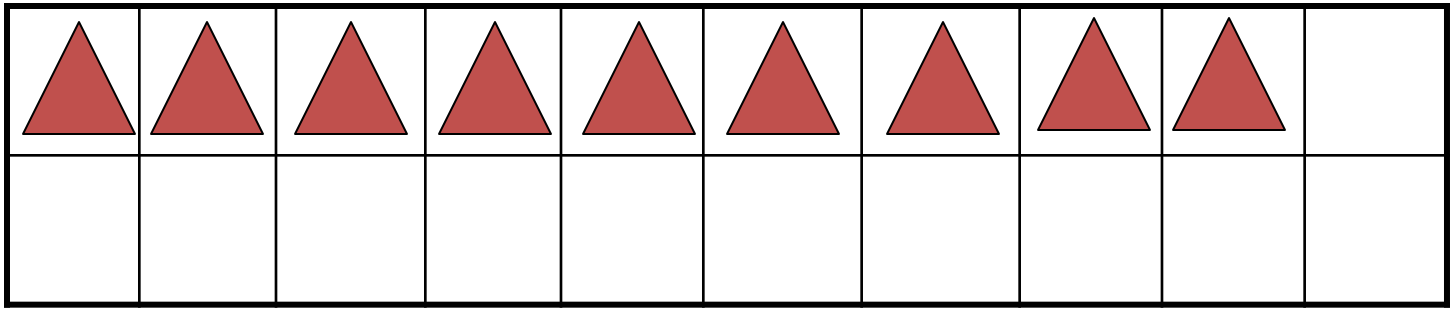

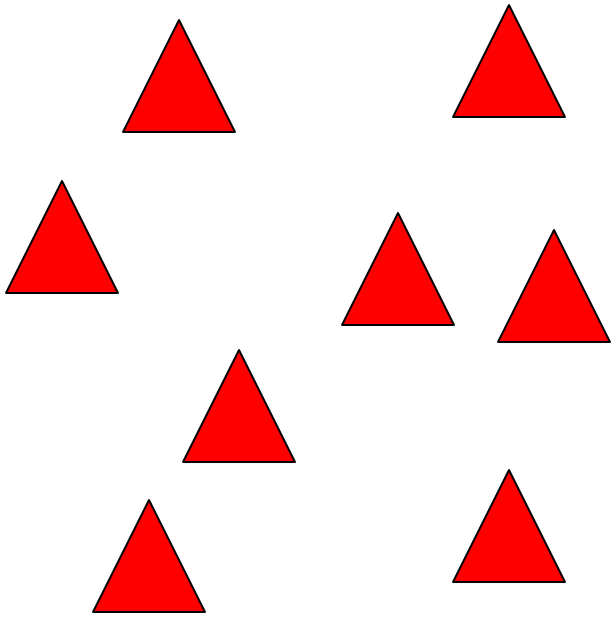

9 + 8 =

1 7

Модель числа.

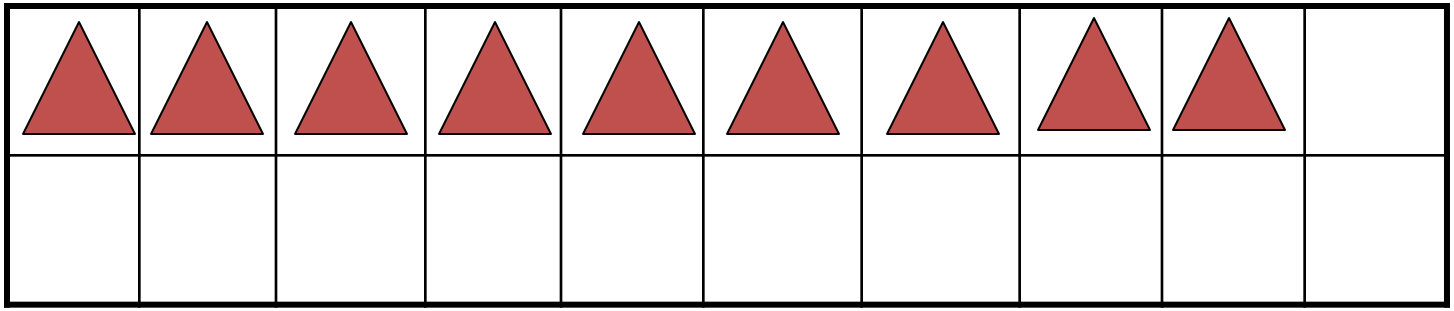

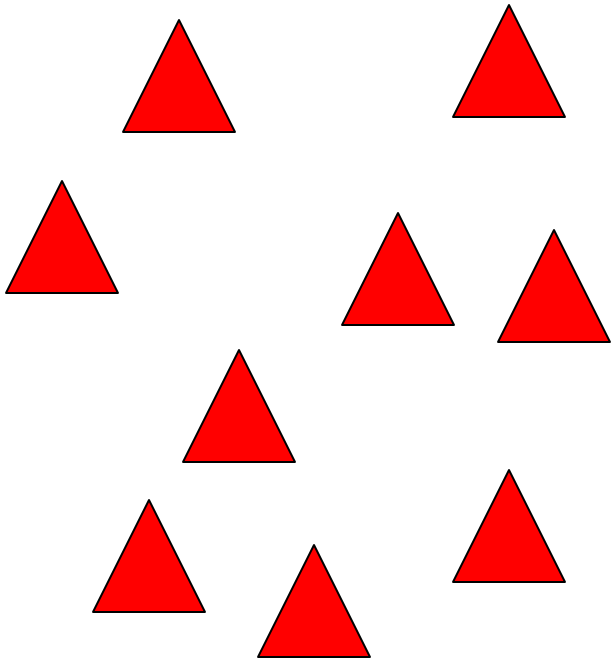

9 + 9 =

1 8

Оцени свою работу на уроке

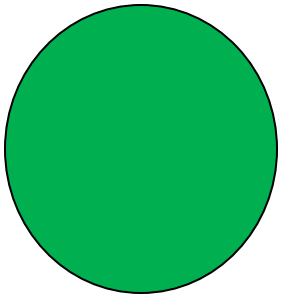

- я всё понял, могу идти дальше

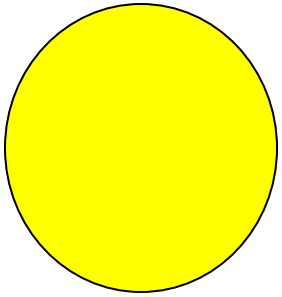

- внимание, я ещё ошибаюсь

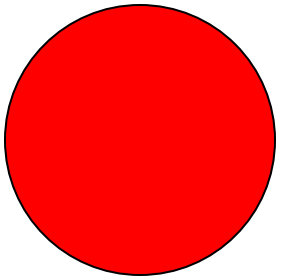

- мне нужна помощь учителя или одноклассников

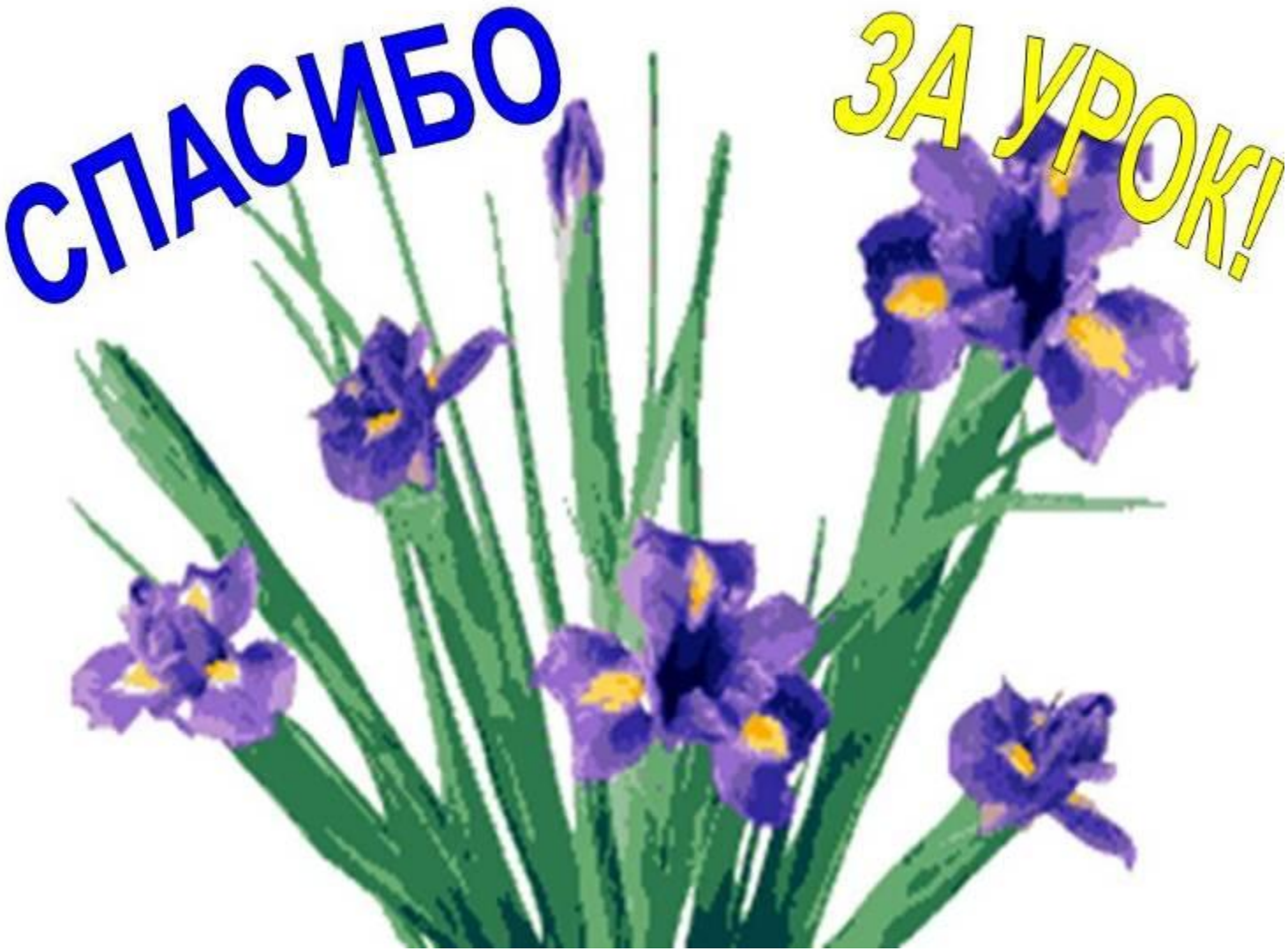
СПАСИБО
ЗА УРОК!