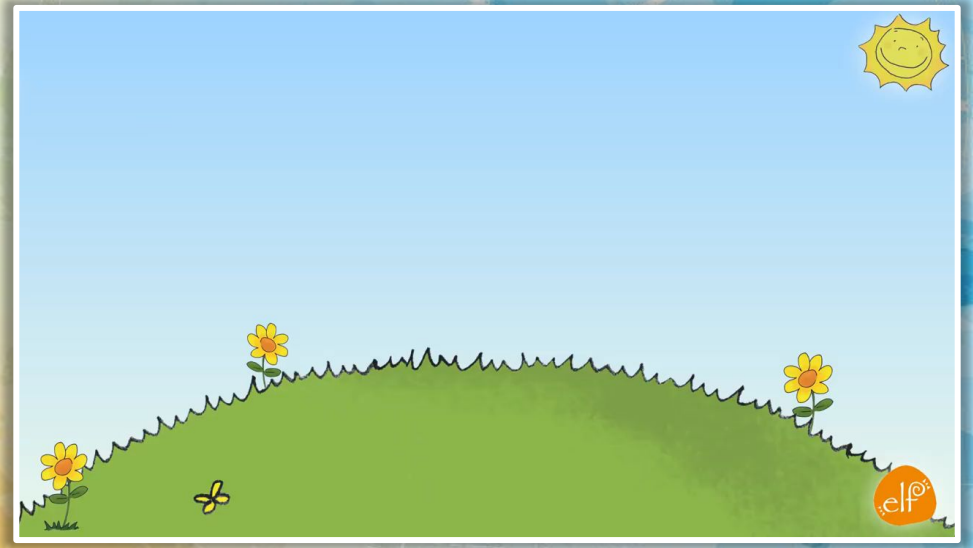

IrinaPapakhi

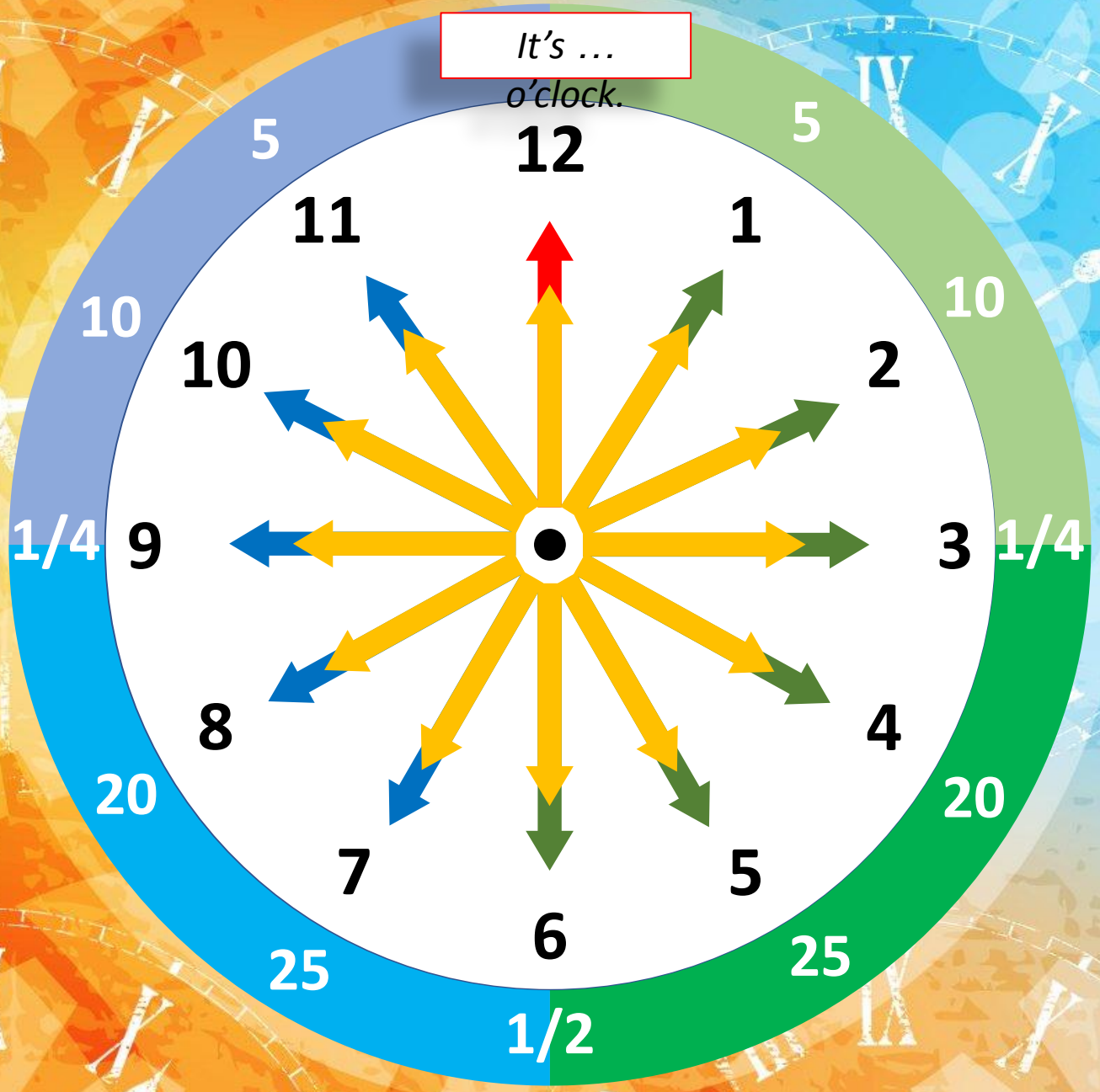

HOURS		
1	2	3
4	5	6
7	8	9
10	11	12

MINUTES		
1	2	3
4	5	6
7	8	9
10	11	12

Irina Papaini

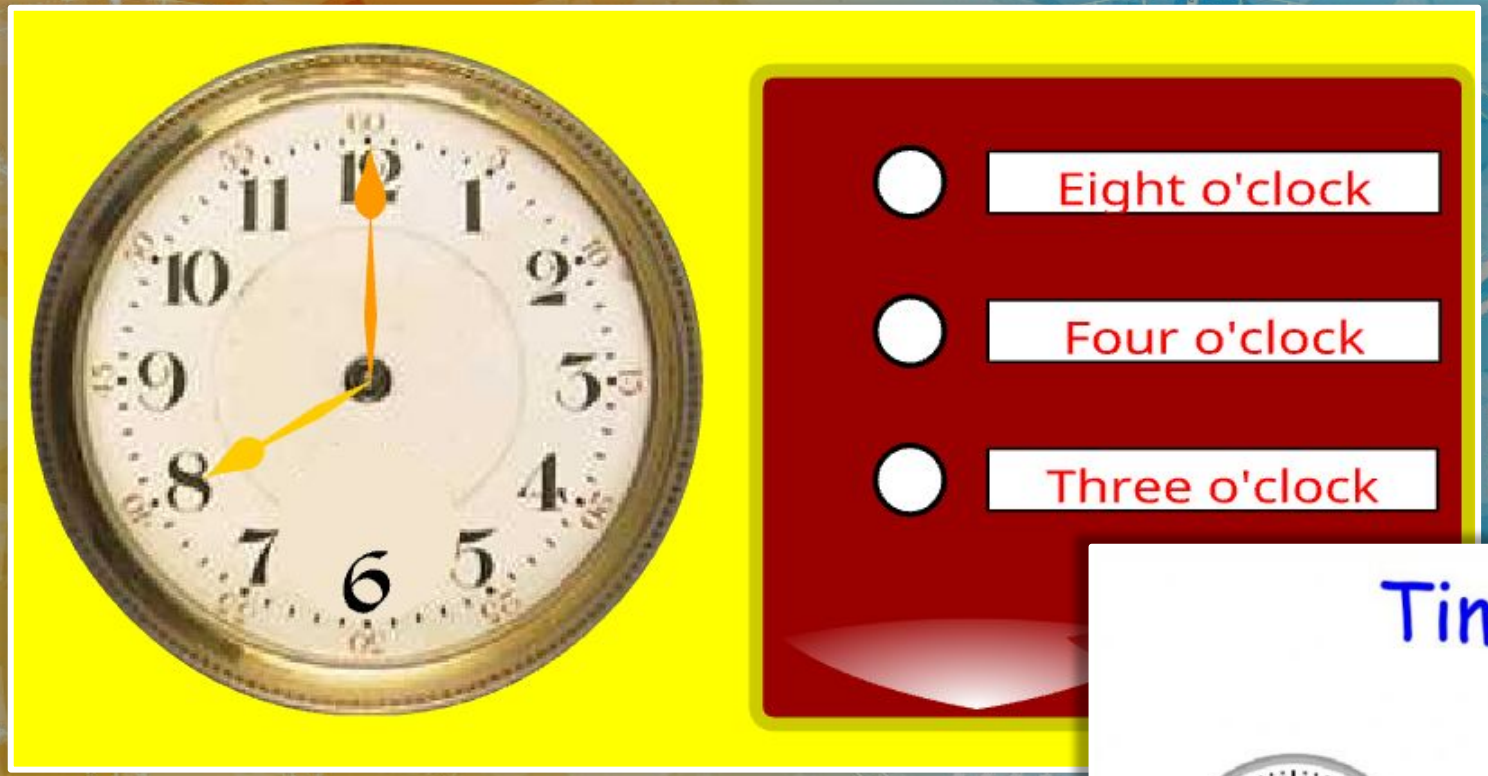
Eight o'clock
Four o'clock
Three o'clock

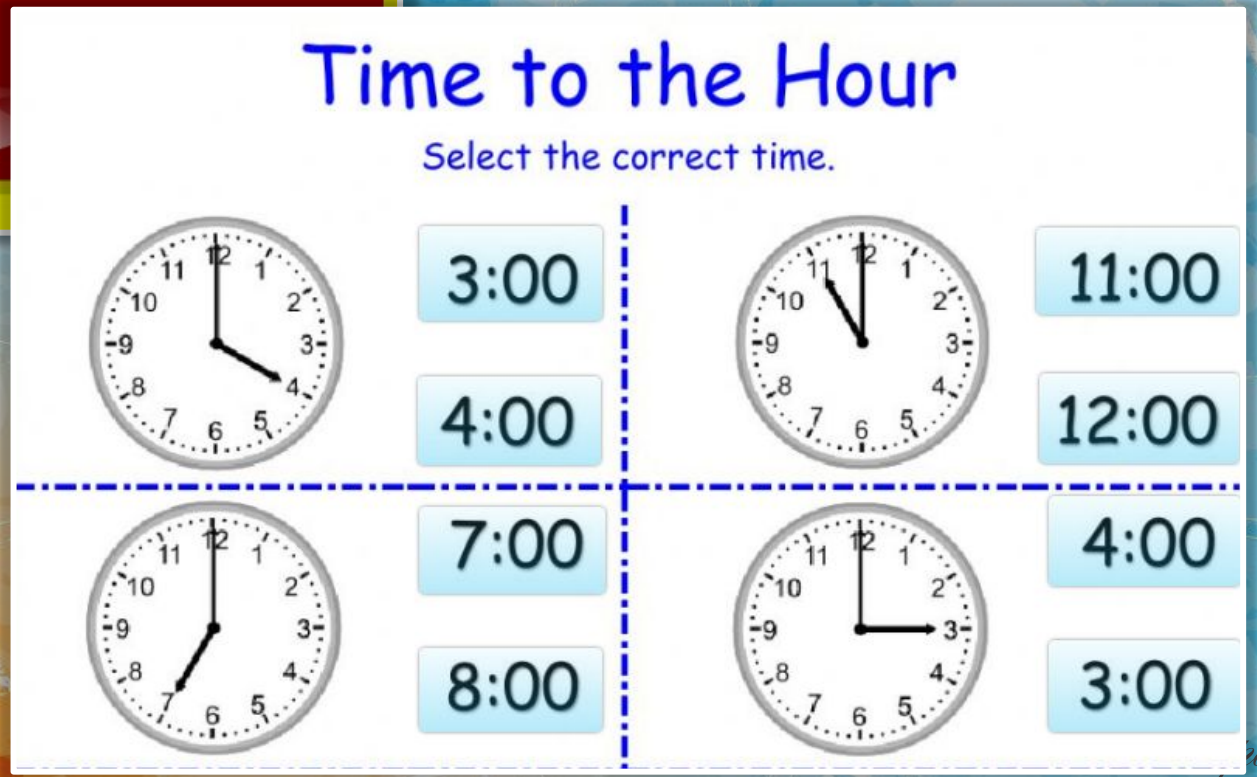
Time to the Hour
Select the correct time.
3:00
4:00
11:00
12:00
7:00
8:00
4:00
3:00

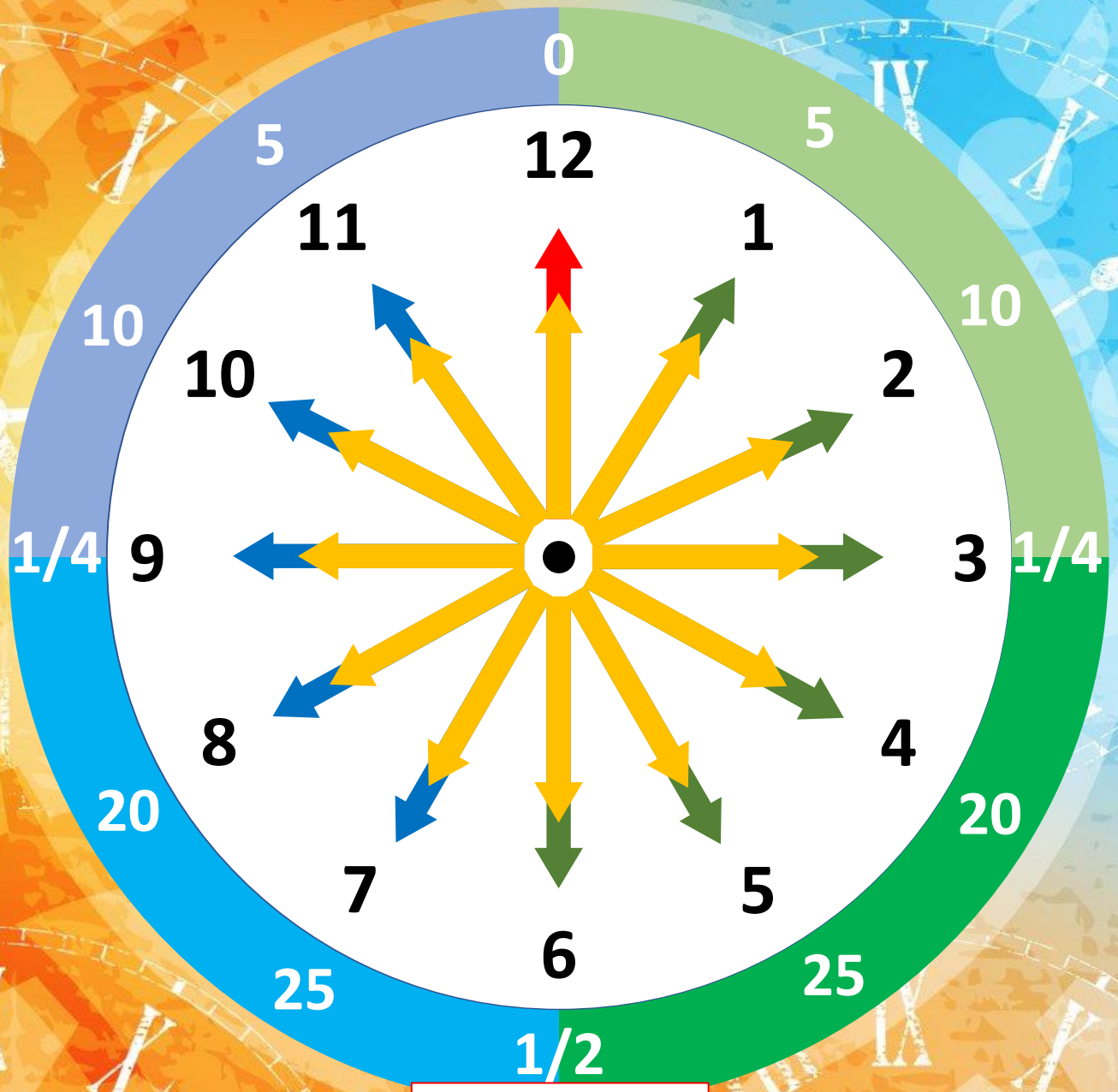

It's half past …

HOURS		
1	2	3
4	5	6
7	8	9
10	11	12

MINUTES		
1	2	3
4	5	6
7	8	9
10	11	12

Irina Papaini

It's half past **five.**

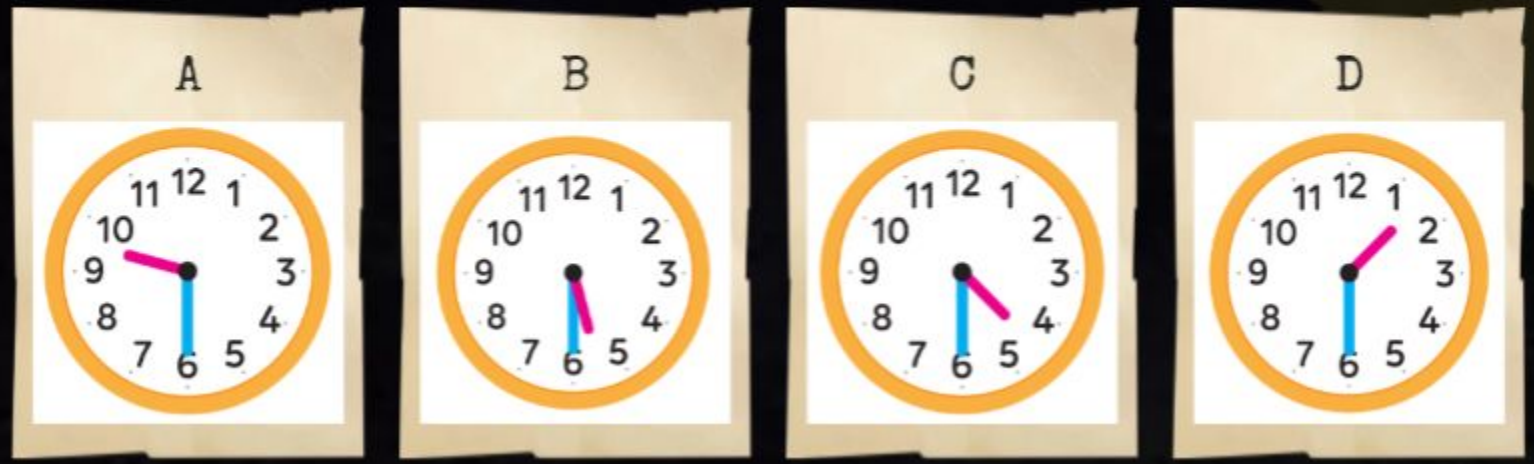

IrinaPapakhi

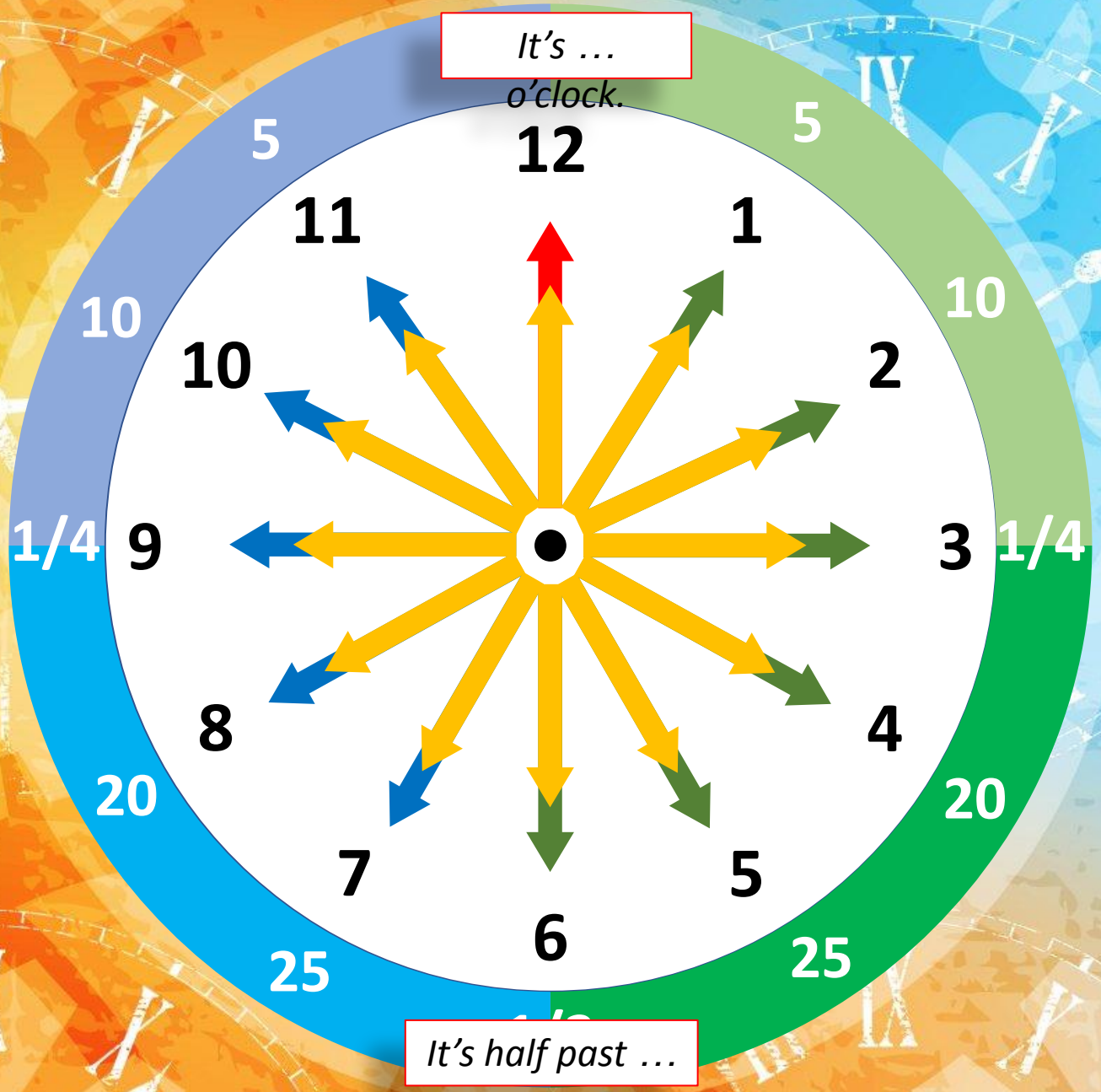

HOURS		
1	2	3
4	5	6
7	8	9
10	11	12

MINUTES		
1	2	3
4	5	6
7	8	9
10	11	12

Irina Papaini

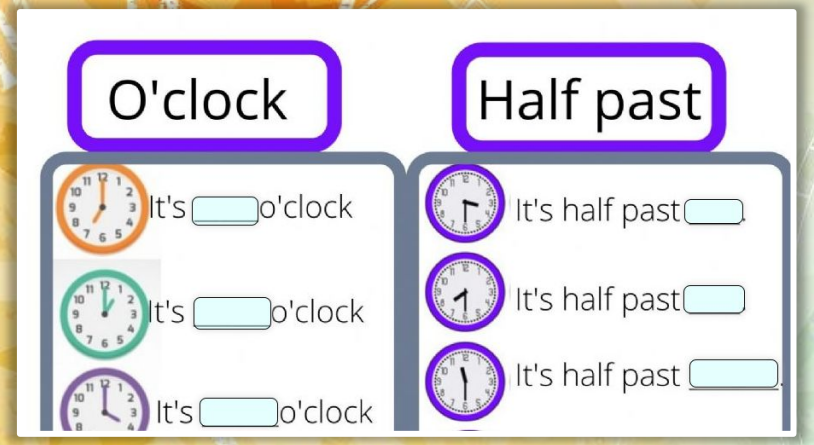

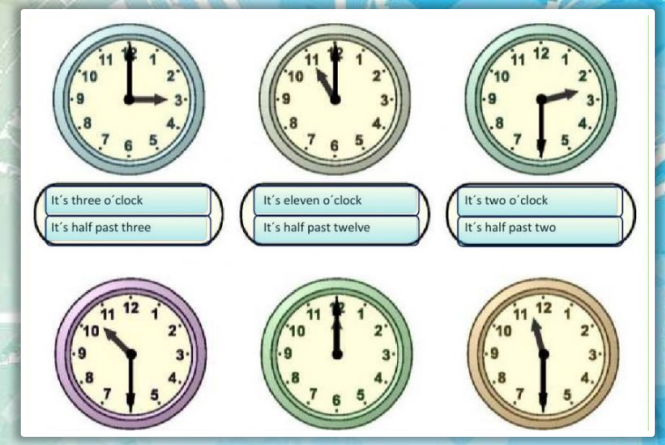

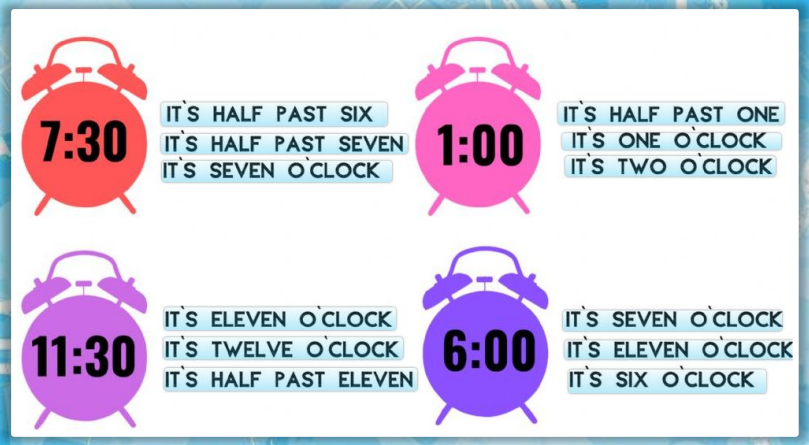

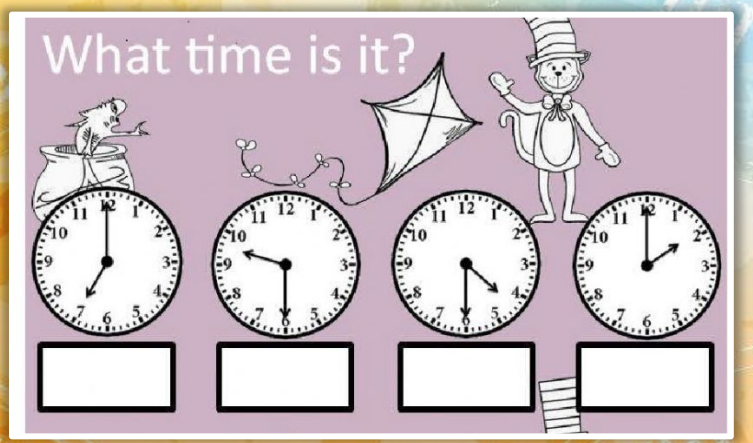

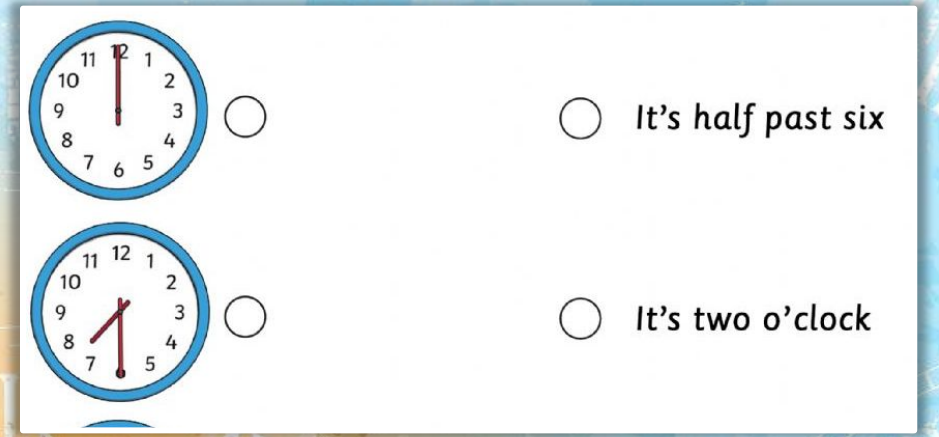

IrinaPapakhi

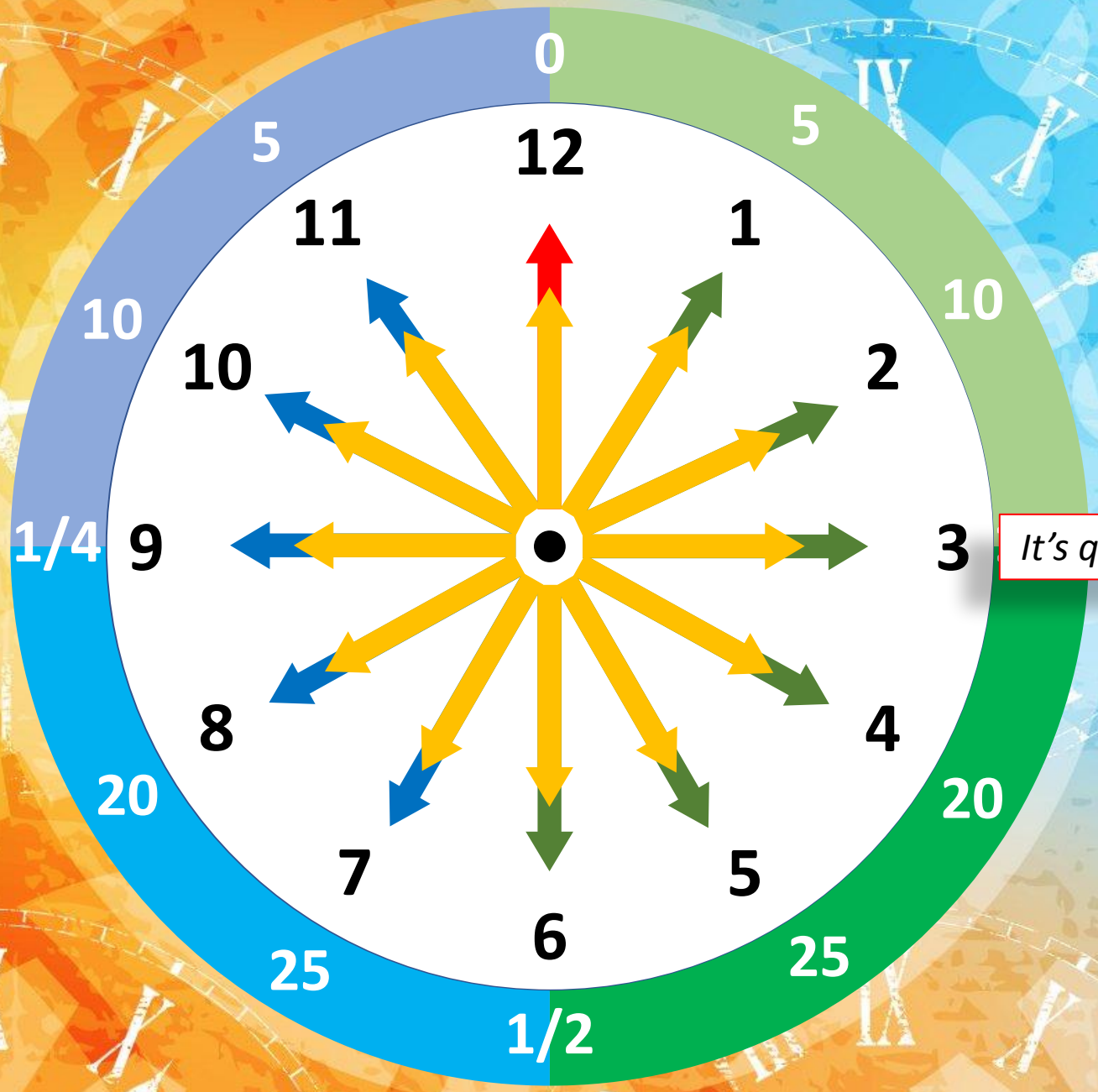

It's quarter past …

HOURS		
1	2	3
4	5	6
7	8	9
10	11	12

MINUTES		
1	2	3
4	5	6
7	8	9
10	11	12

Irina Papaini

Look, listen and choose

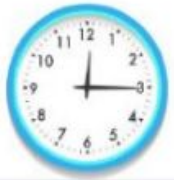

quarter past one

quarter past two

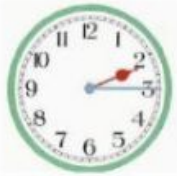

quarter past four

quarter past two

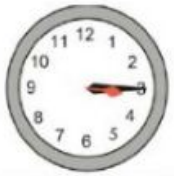

quarter past three

quarter past one

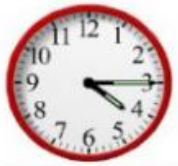

quarter past three

quarter past four

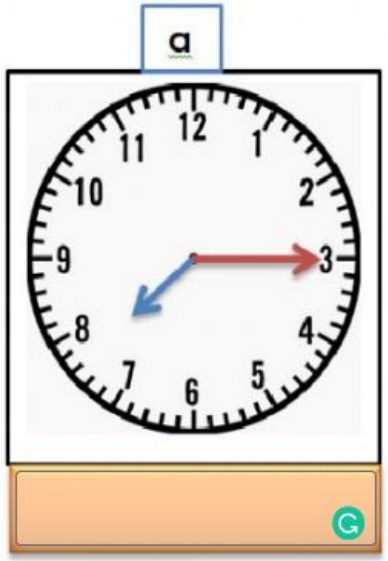

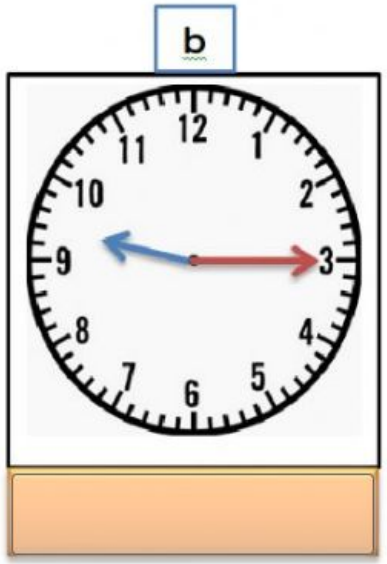

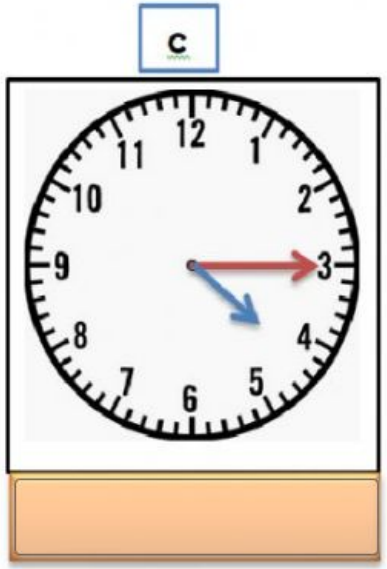

IrinaPapakhi

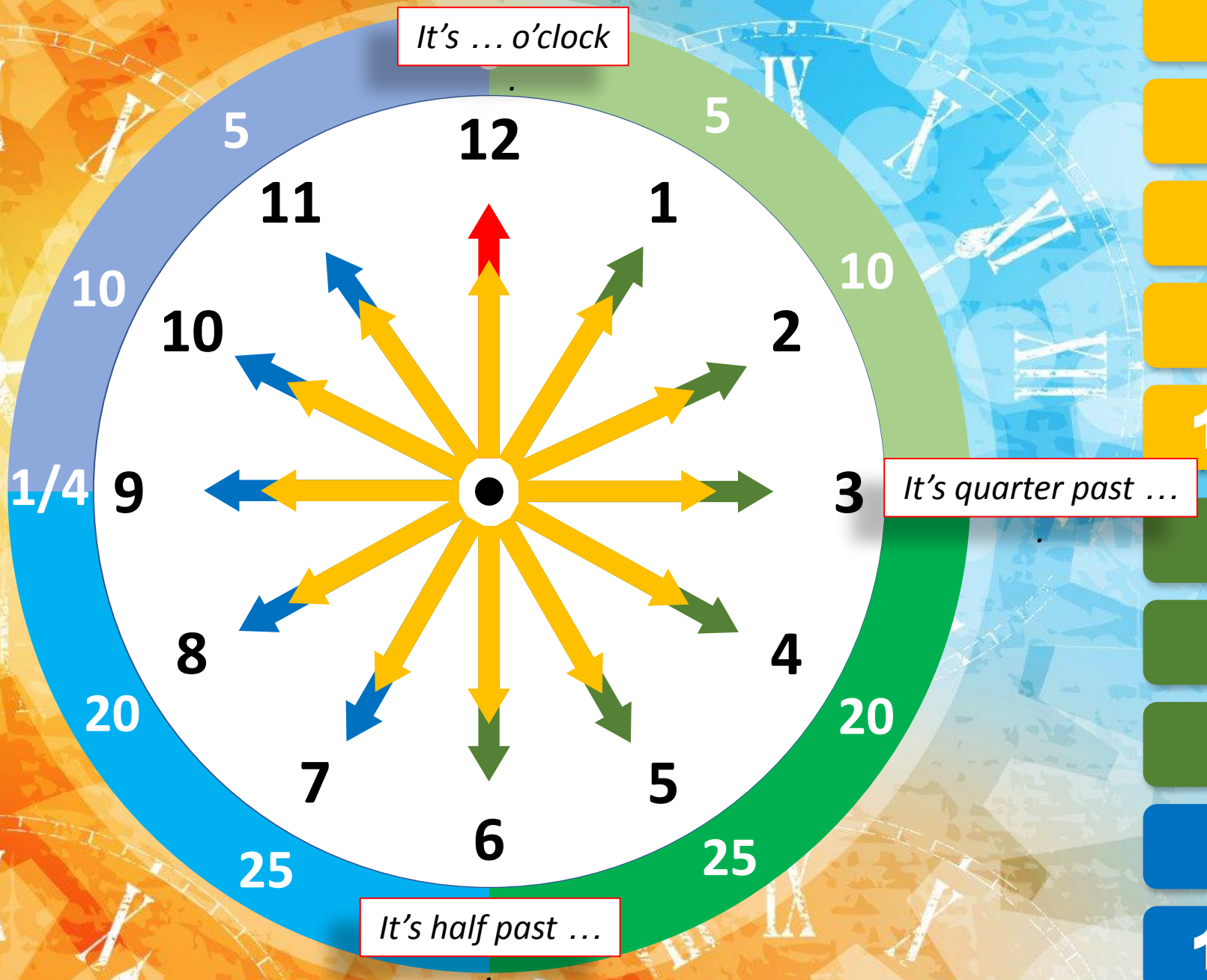

HOURS		
1	2	3
4	5	6
7	8	9
10	11	12

MINUTES		
1	2	3
4	5	6
7	8	9
10	11	12

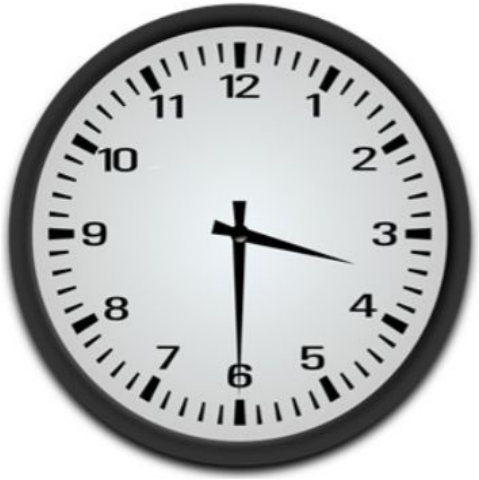

Irina Papaini

A 3 o'clock

B half past three

C a quarter past three

IrinaPapakhi

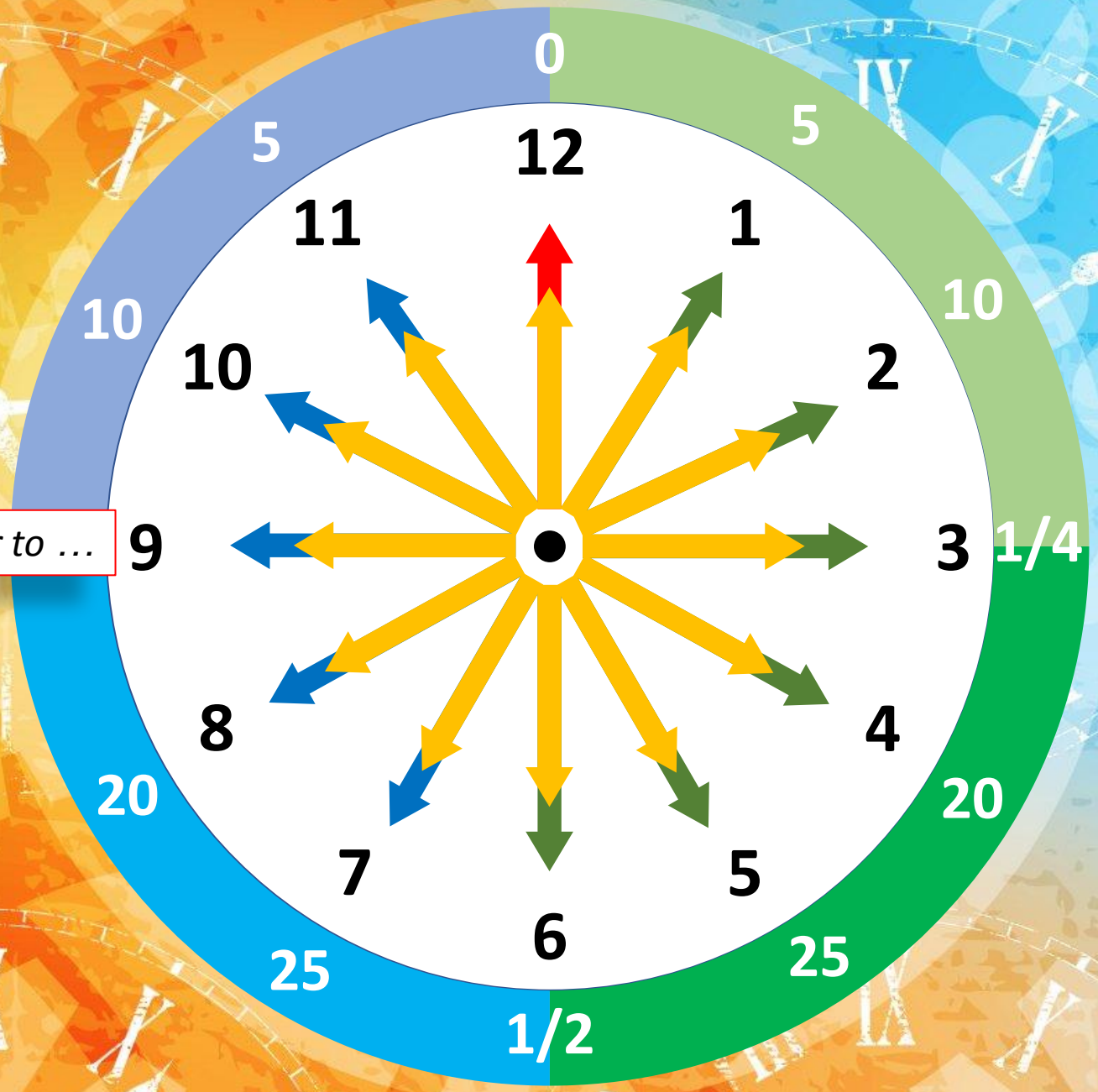

It's quarter to …

HOURS		
1	2	3
4	5	6
7	8	9
10	11	12

MINUTES		
1	2	3
4	5	6
7	8	9
10	11	12

Irina Papaini

It's quarter to six.

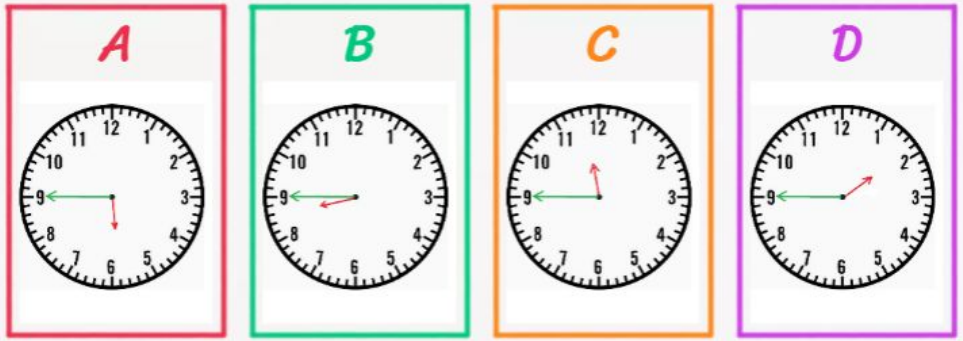

It's quarter to five.	It's quarter to three.	It's quarter to two.	It's quarter to six.	It's quarter to seven.	It's quarter to ten.
It's quarter to eleven.	It's quarter to twelve.	It's quarter to one.	It's quarter to eight.	It's quarter to four.	It's quarter to nine.

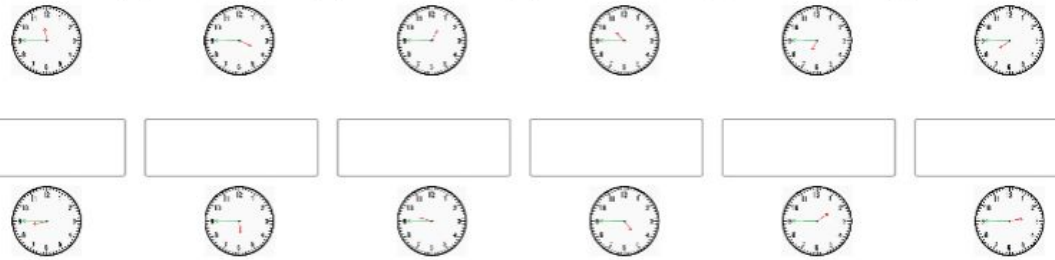

IrinaPapakhi

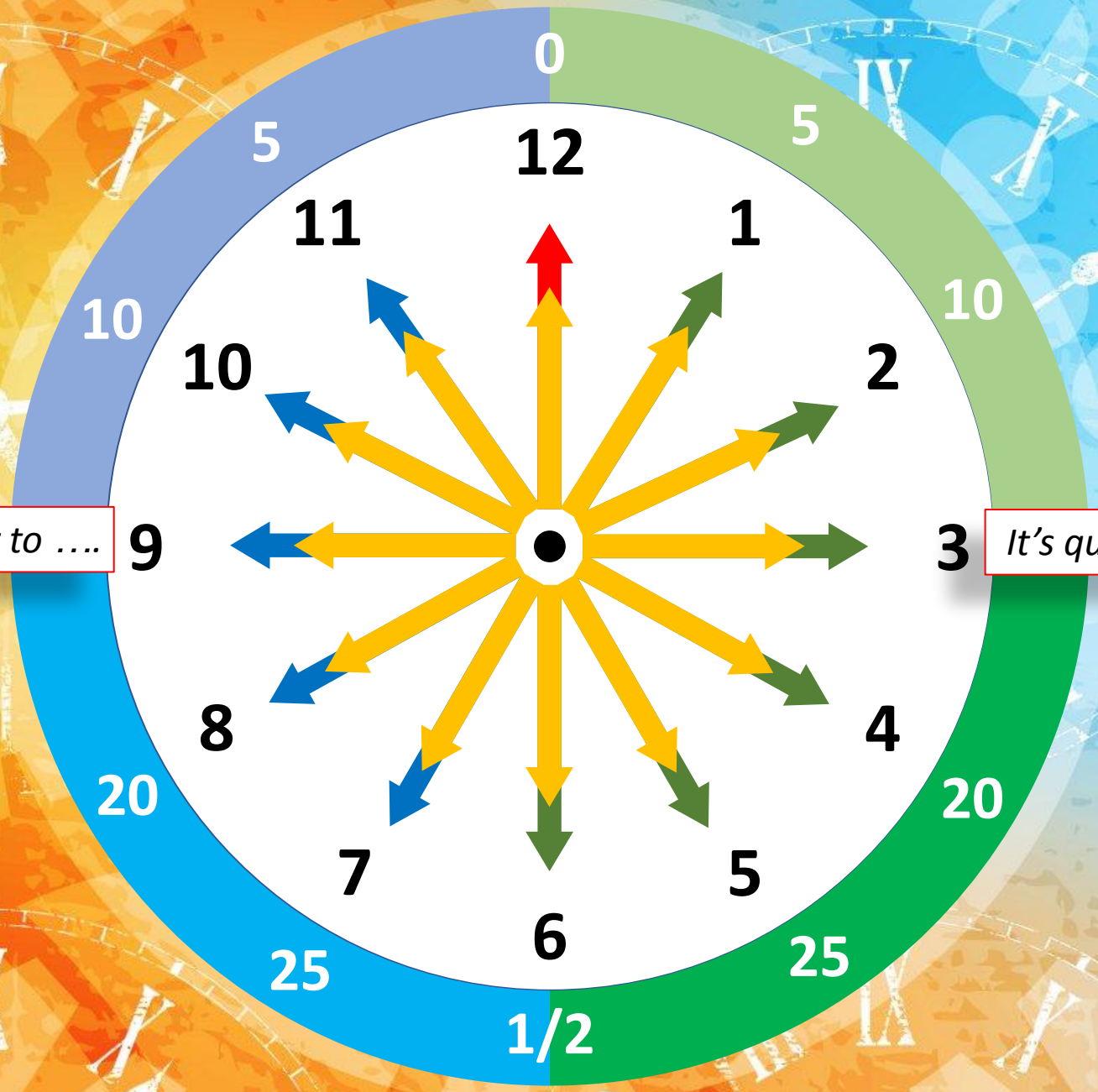

It's quarter to ….

It's quarter past …

HOURS

1	2	3
4	5	6
7	8	9
10	11	12

MINUTES

1	2	3
4	5	6
7	8	9
10	11	12

Irina Popova

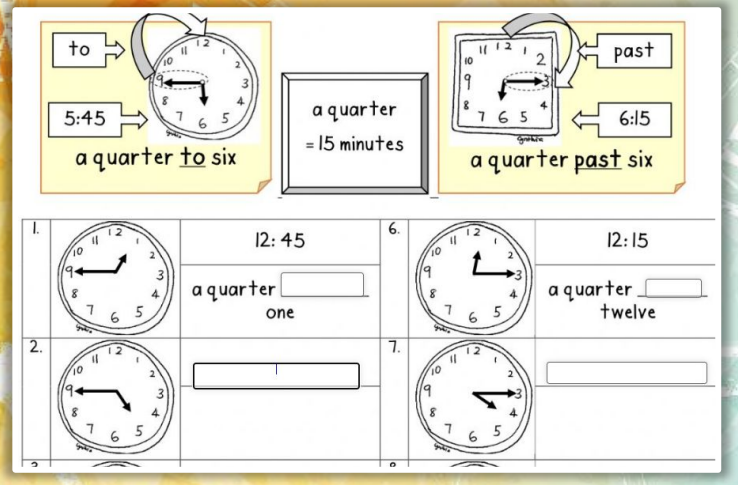

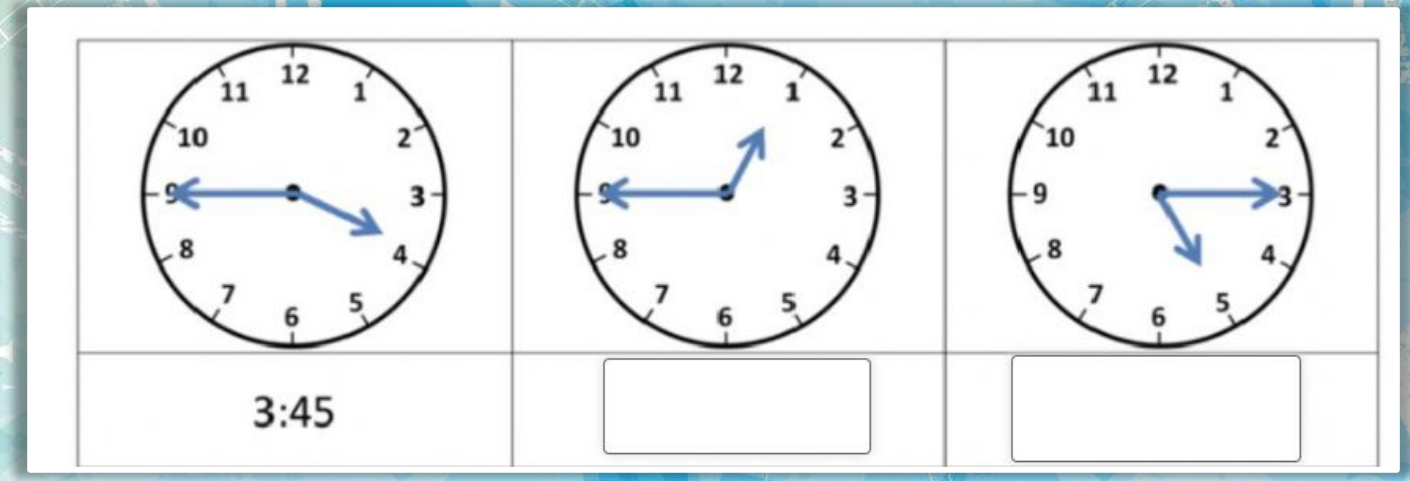

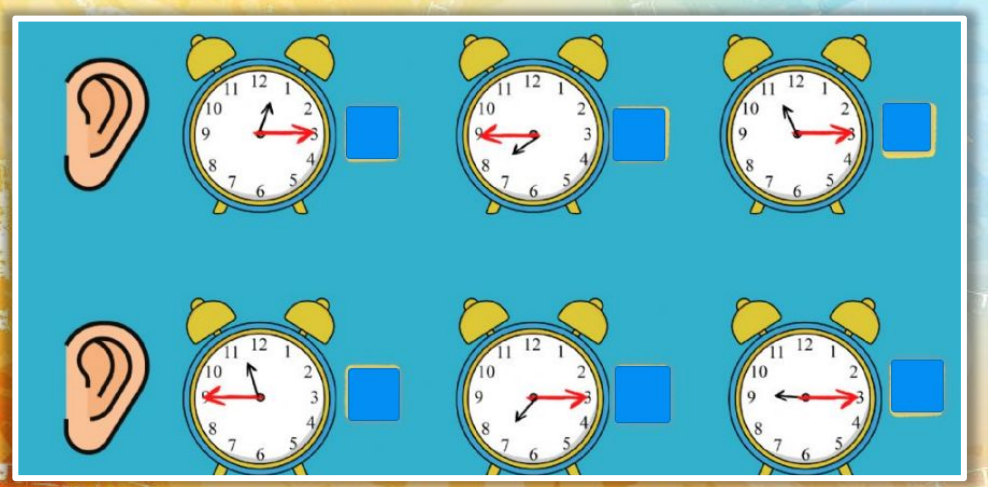

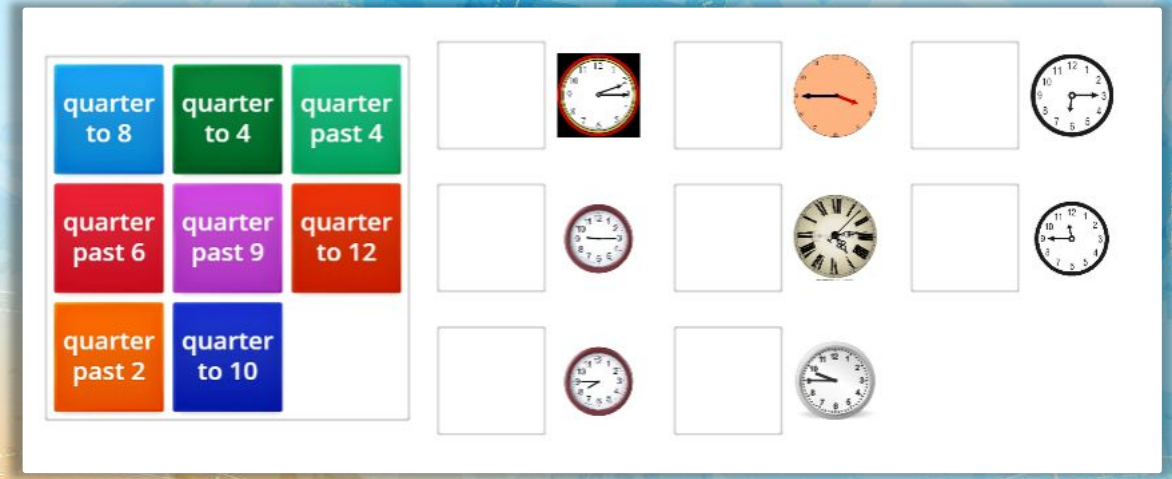

IrinaPapakhi

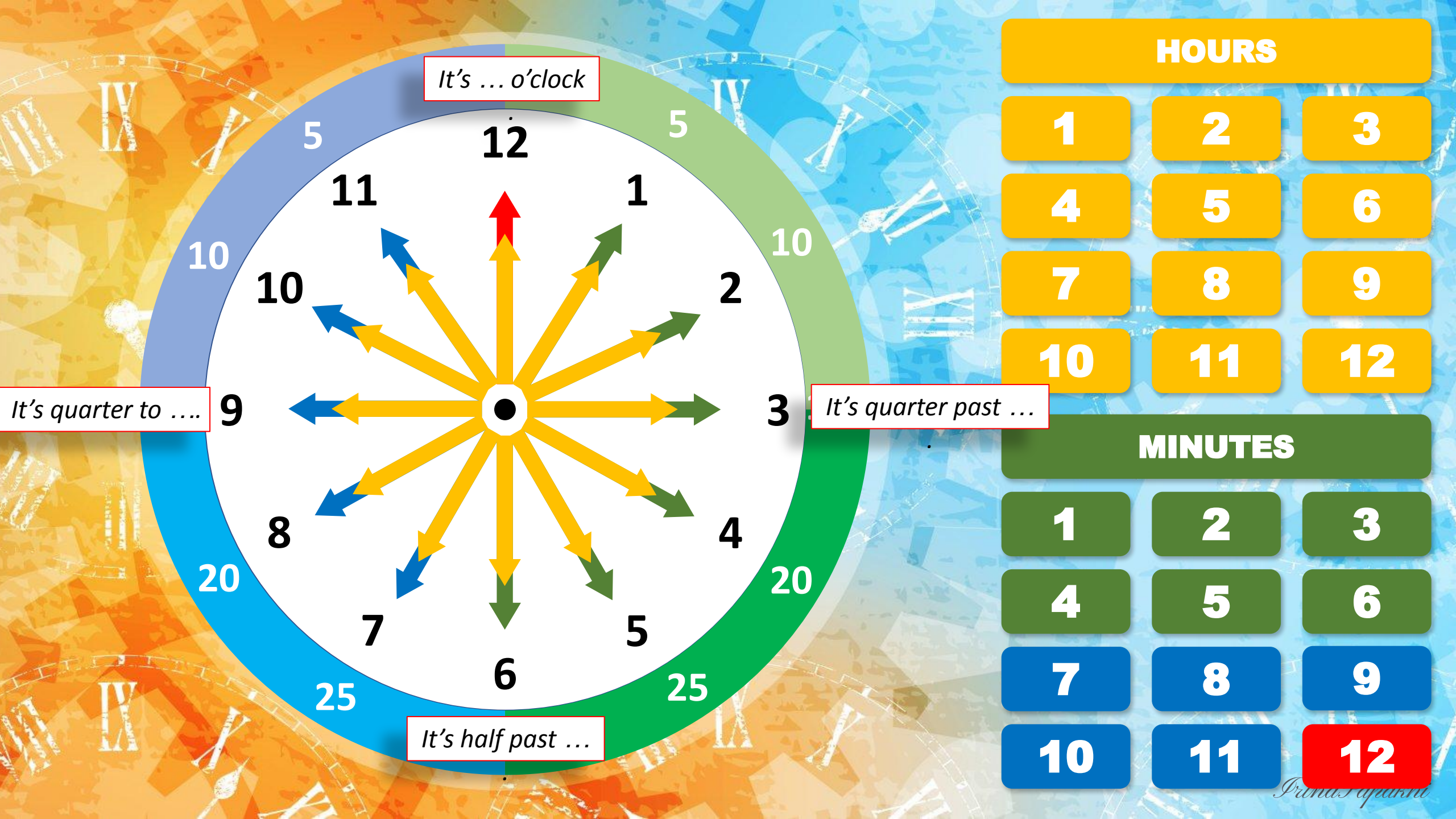
It's … o'clock
It's quarter to ….
It's quarter past …
It's half past …
12
1
2
3
4
5
6
7
8
9
10
11
5
10
20
25
HOURS
1 2 3
4 5 6
7 8 9
10 11 12
MINUTES
1 2 3
4 5 6
7 8 9
10 11 12

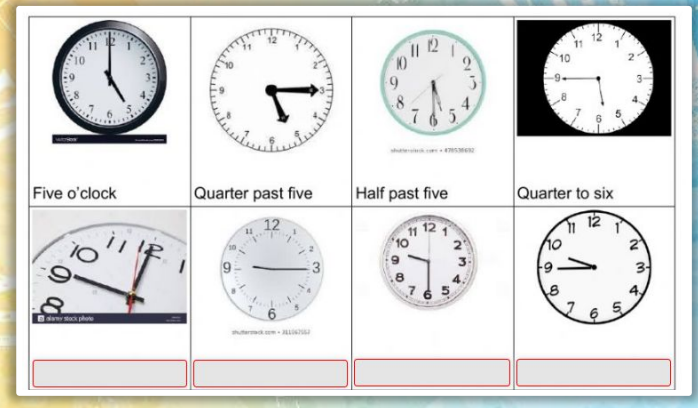

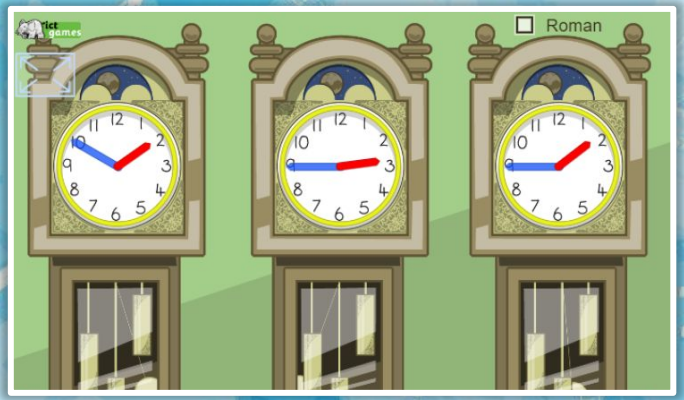

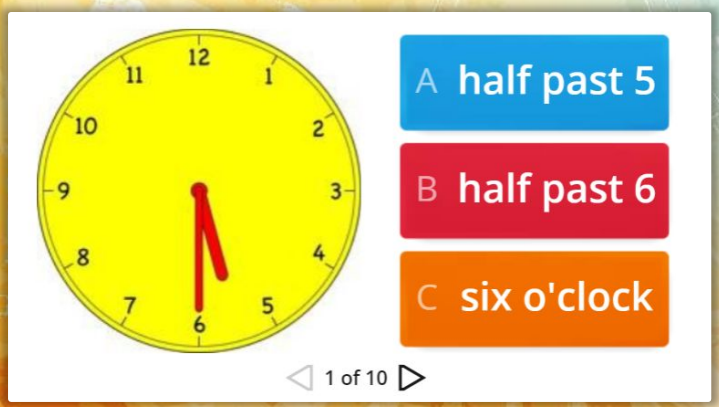

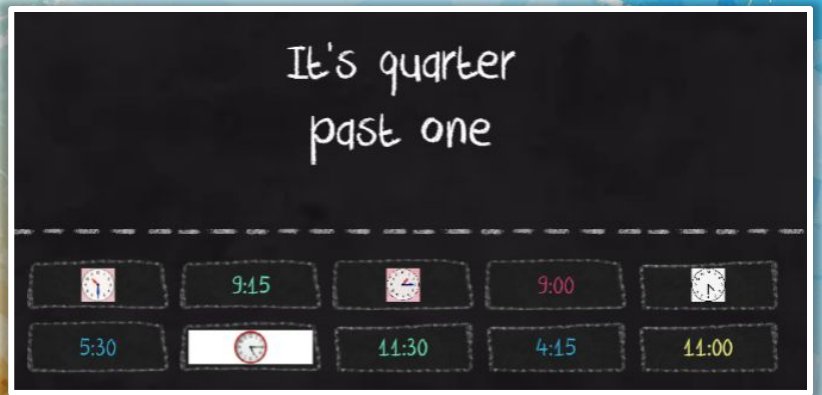

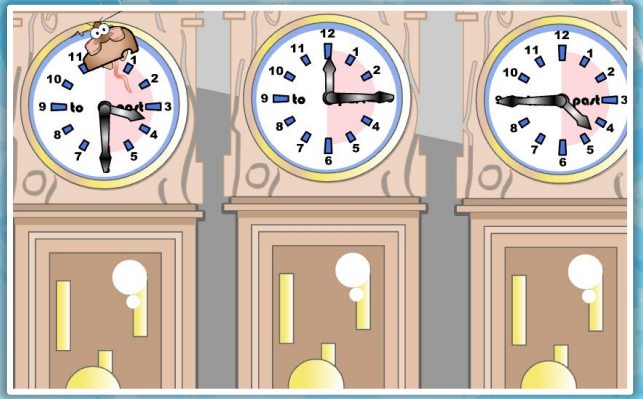

IrinaPapakhi

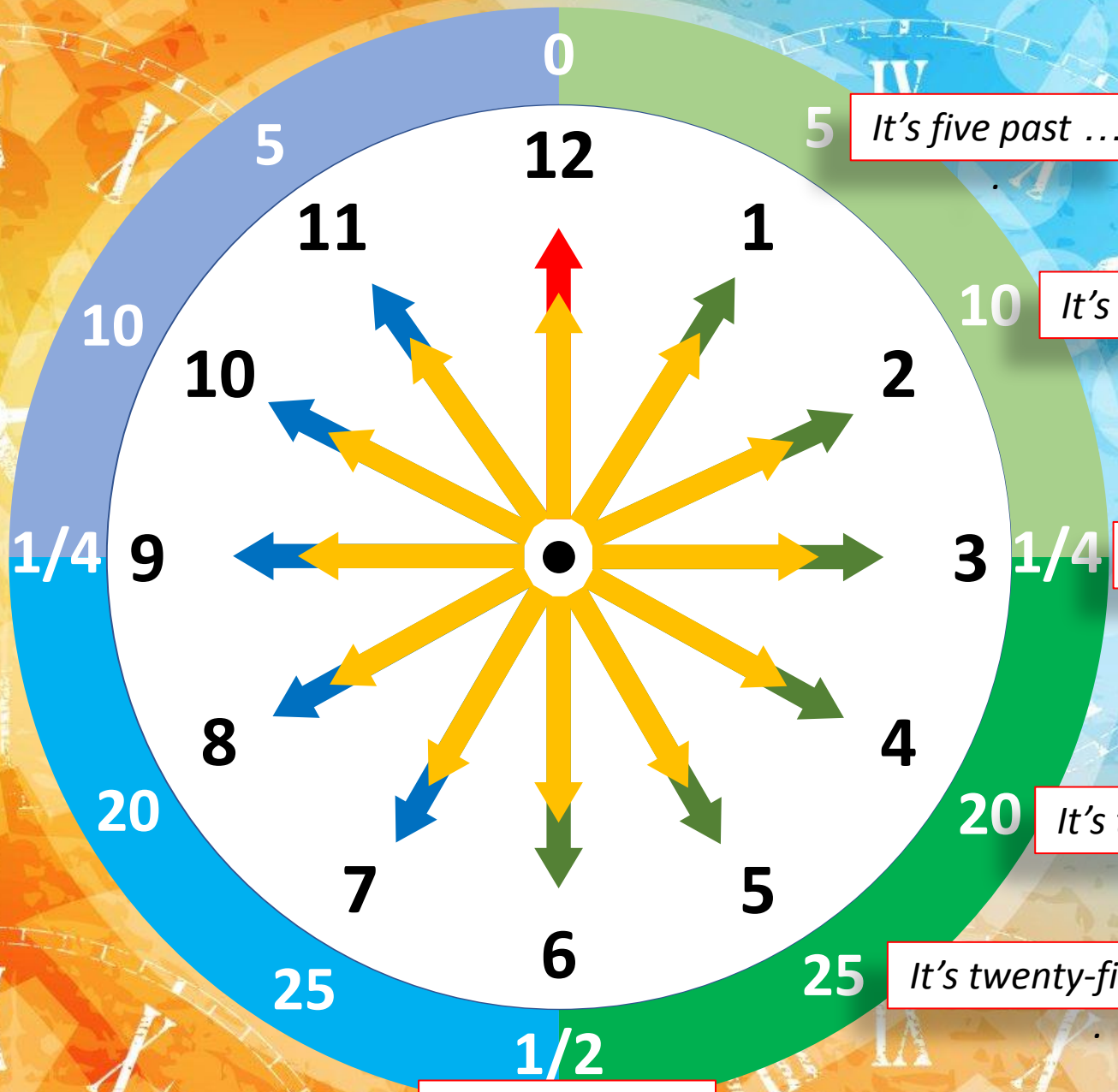

It's five past …

It's ten past …

It's quarter past …

It's twenty past …

It's twenty-five past …

It's half past …

HOURS		
1	2	3
4	5	6
7	8	9
10	11	12

MINUTES		
1	2	3
4	5	6
7	8	9
10	11	12

Irina Papaini

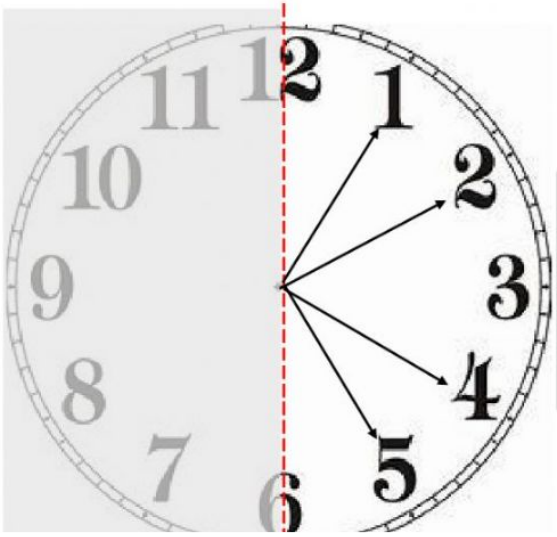

Using “past”

12:05	5 past 12
12:10	10 past 12
12:20	20 past 12
12:25	25 past 12

It is five past ten.	It is quarter past eight.	It is half past six.	It is half past two
It is twenty past three.	It is twenty-five six.	It is ten past four.	

	3:20		8:15		10:05
	4:10		6:25		
	6:30		2:30		

IrinaPapakhi

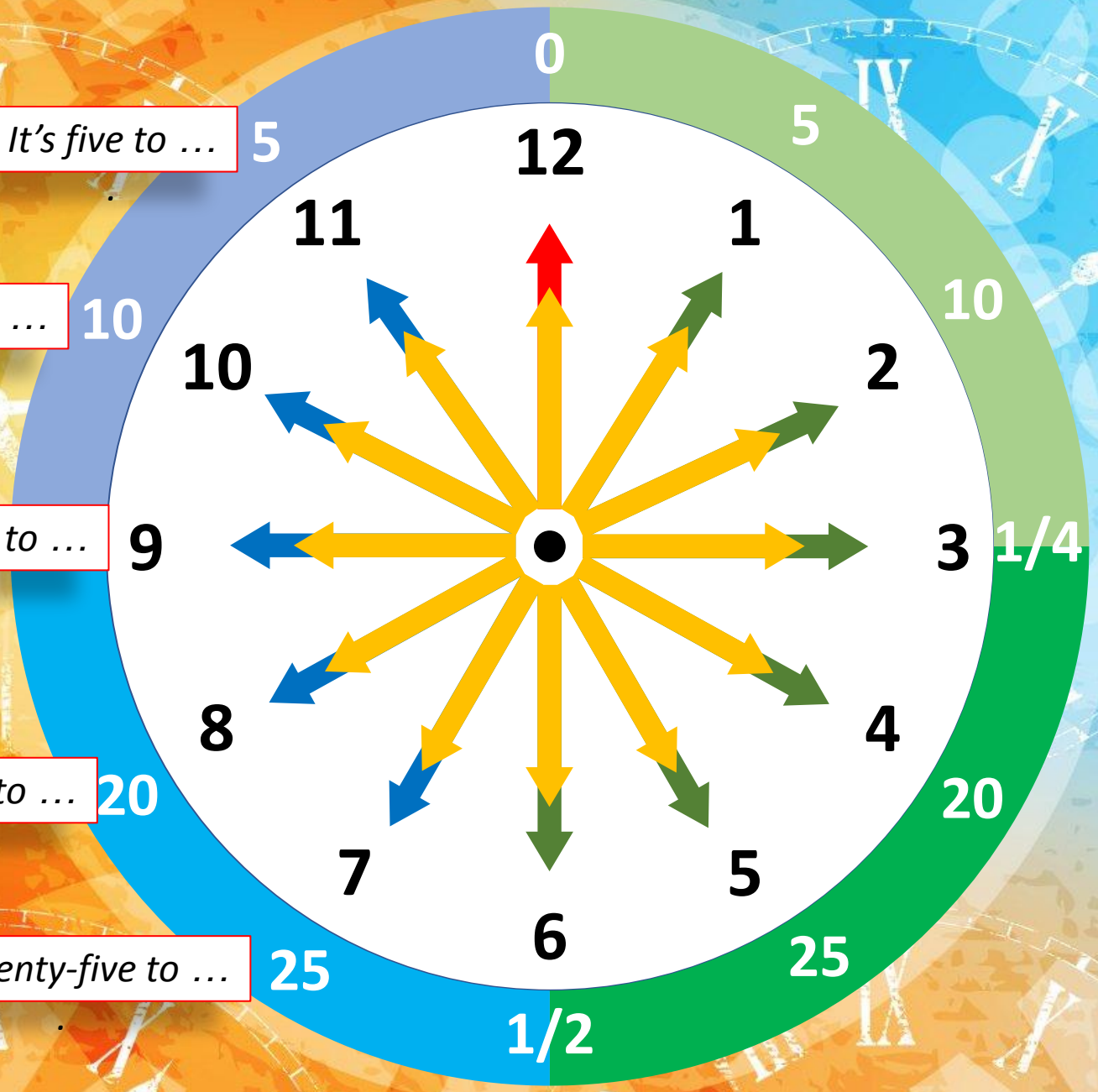

It’s five to …

It’s ten to …

It’s quarter to …

It’s twenty to …

It’s twenty-five to …

HOURS		
1	2	3
4	5	6
7	8	9
10	11	12

MINUTES		
1	2	3
4	5	6
7	8	9
10	11	12

Irina Papaini

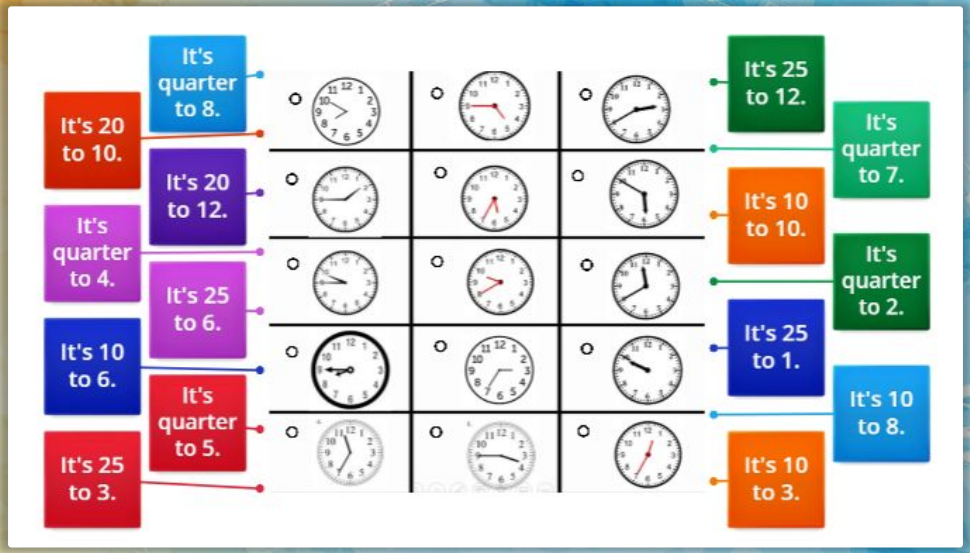

4:45	7: 45	6: 45	2:35	1:45	12:35	11:35	5: 35
9:40	11:40	2:45	2:50	9:50	5: 50	7:50	

	It's 20 to 10.		It's 25 to 3.
	It's 20 to 12.		It's 25 to 6.
	It's quarter to 7.		It's 25 to 1.
	It's 10 to 3.		It's quarter to 5.
	It's 25 to 12.		It's 10 to 6.
	It's quarter to 2.		It's quarter to 8.
	It's 10 to 10.		It's quarter to 3.
	It's 10 to 8.		

11:40

IrinaPapakhi

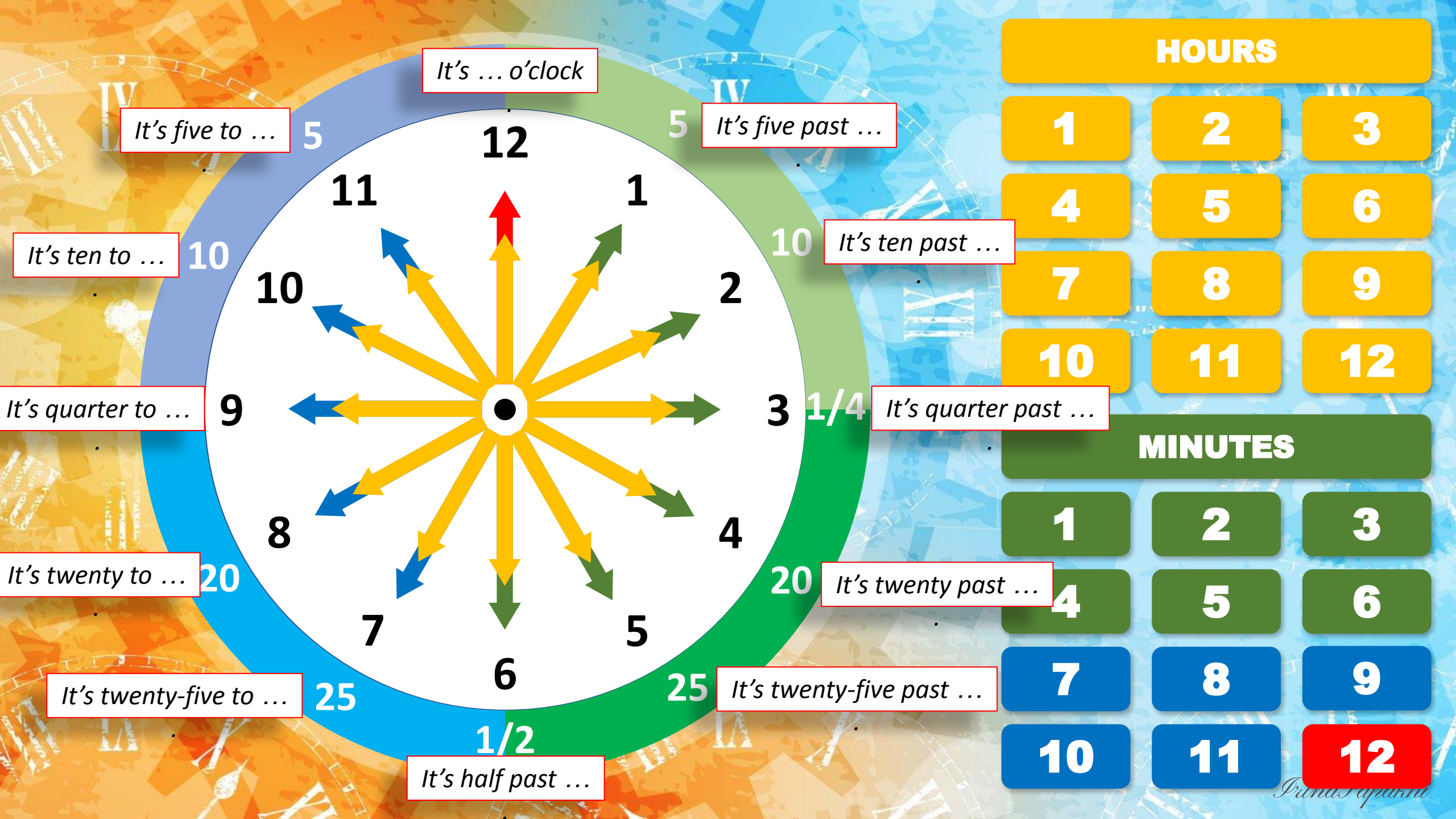
It's … o'clock
It's five to …
5
It's five past …
5
It's ten to …
10
It's ten past …
10
It's quarter to …
It's quarter past …
1/4
It's twenty to …
20
It's twenty past …
20
It's twenty-five to …
25
It's twenty-five past …
25
1/2
It's half past …
12
1
2
3
4
5
6
7
8
9
10
11
HOURS
1 2 3
4 5 6
7 8 9
10 11 12
MINUTES
1 2 3
4 5 6
7 8 9
10 11 12

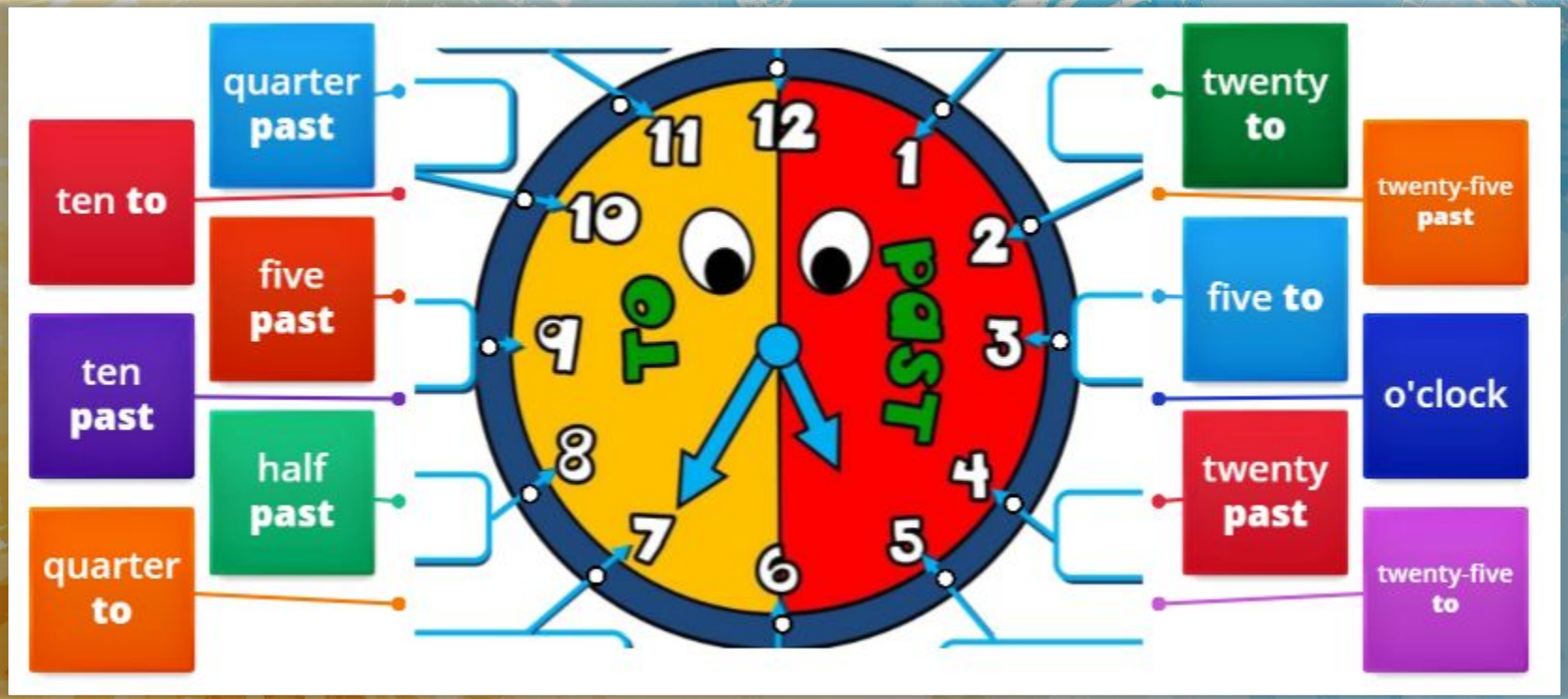

IrinaPapakhi

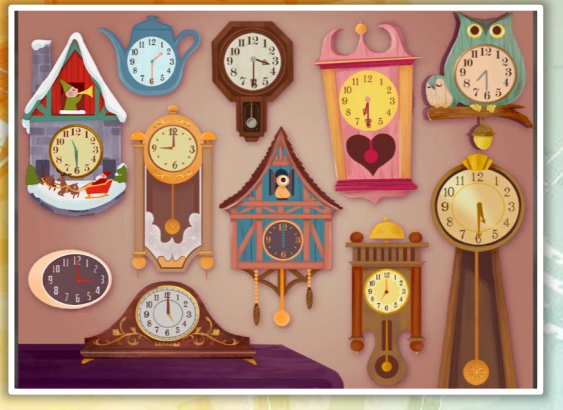

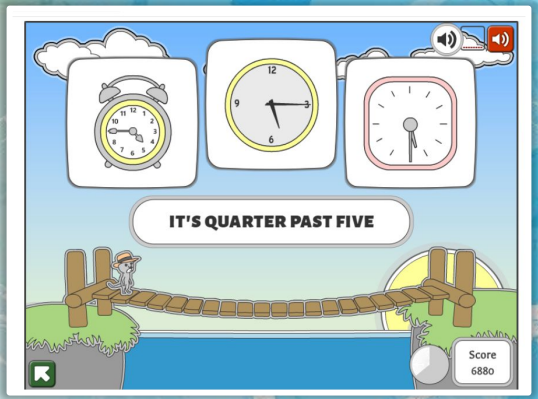

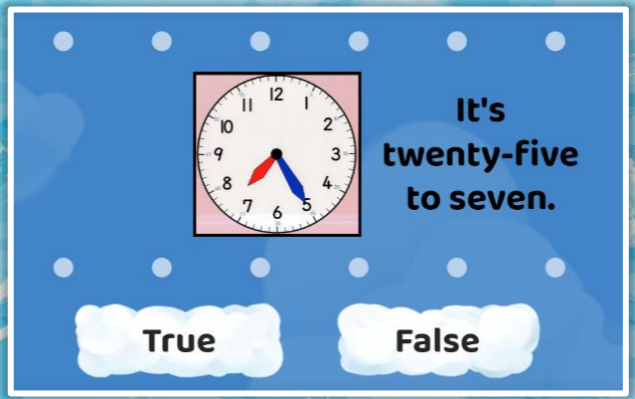

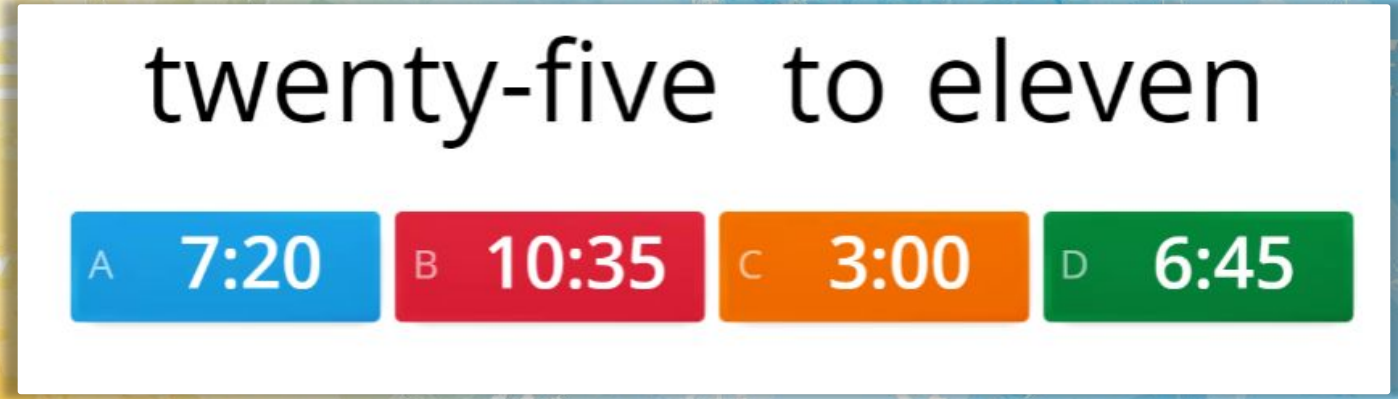

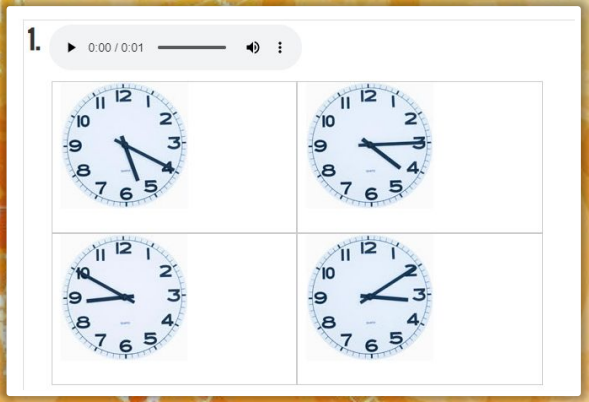

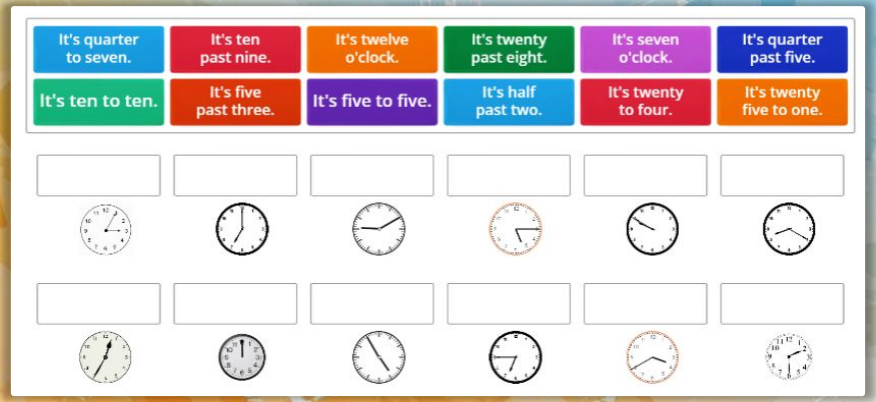

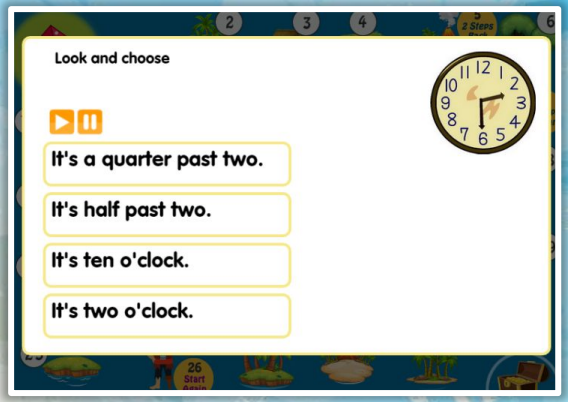

IrinaPapakhi